Loeblein Physics clicker questions

- Vector Addition 2-9
- Faraday Lab 10-15
- Forces & Motion 16-23
- Masses and Springs 24-31
- Waves on a string 32-47
- Energy Skate Park 48-75
- Projectile 76-86
- Sound 87-105
- The Moving Man 106-124
- Lady Bug Revolution 125-132
- Fourier 133-134
- Ramp-Force&Motion 135-141
- Geometric Optics 142-153
- Electric Field hockey & Charges and Fields 154-163

•Maze Game164-168
•Pendulum 169-176
•Balloons and Buoyancy 177-189
•Ladybug Motion 2D 190-198
•Calculus Grapher 199-209
•Gas Properties and States of Matter 210-219
•Circuit Construction Kit 220-240
•Faraday Law- magnets and induction 241-248
•Gravity and Orbits 249-252
• Balloons/Static Electricity & Travoltage 253-261
•Wave Interference 262-270
•Resonance 271-276
•Under Pressure (Fluid Pressure Flow – Pressure tab) 277- 286
•Density 287-295

Vector addition Activity

Learning Goals: Students will be able to

•Explain vector representations in their own words

•Convert between the of angular form of vectors and the component form

Add vectors.

Trish Loeblein phet.colorado.edu

1.

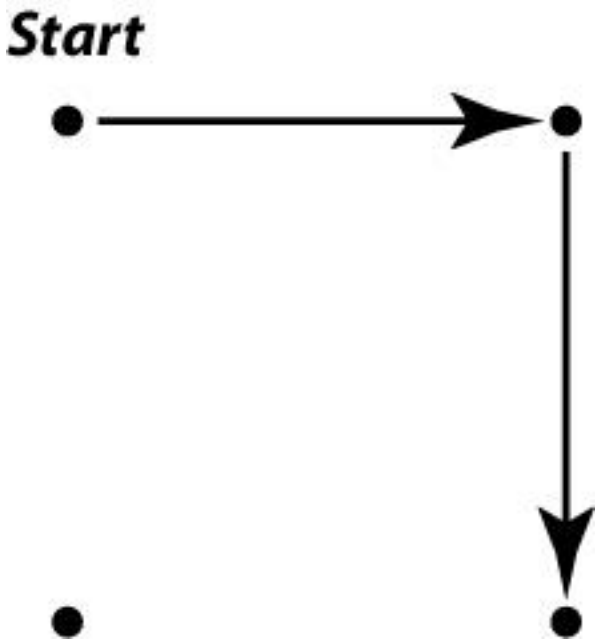

For one hour, you travel east in your car covering 100 km .Then travel south 100 km in 2 hours. You would tell your friends that your average speed was

A. 47 km/hr
B. 67 km/hr
C. 75 km/hr
D. 141 km/hr
E. 200 km/hr

2.

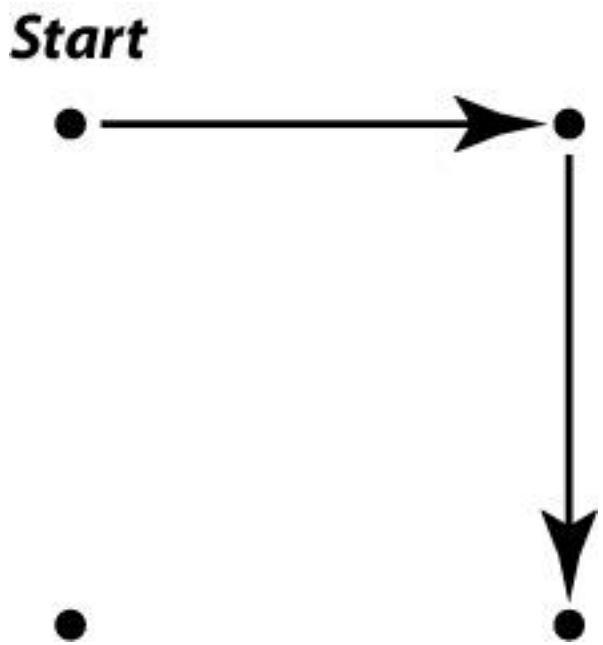

For one hour, you travel east in your car covering 100 km .Then travel south 100 km in 2 hours. You would tell your friends that your average velocity was

A. 47 km/hr
B. 67 km/hr
C. 75 km/hr
D. 141 km/hr
E. 200 km/hr

3.

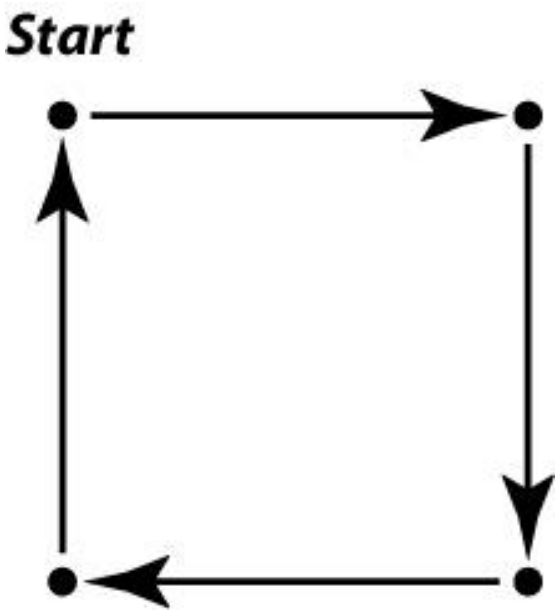

You have already traveled east in your car 100 km in 1 hr and then south 100 km in 2 hrs. To get back home, you then drive west 100 km for 3 hours and then go north 100 km in 4 hours. You would say your average velocity for the total trip was

A. 20 km/hr

B. 40 km/hr

C. 60 km/hr

D. 100 km/hr

E. None of the above

4.

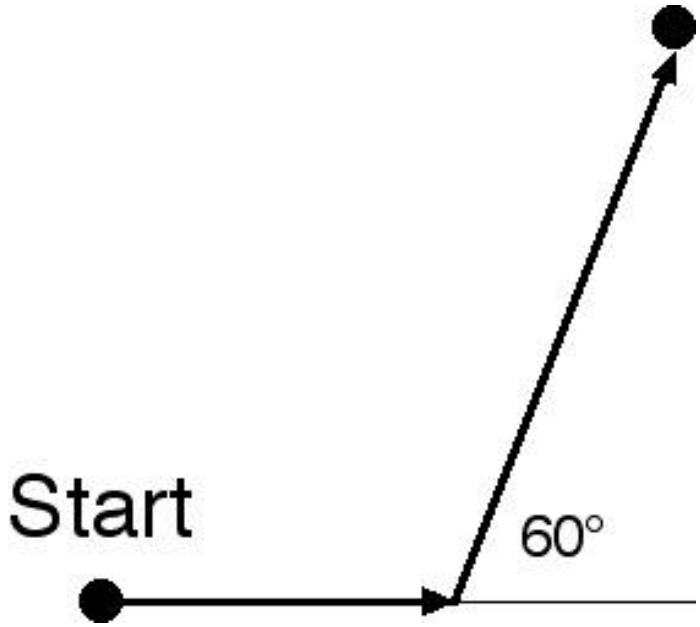

You fly east in an airplane for 100 km. You then turn left 60 degrees and travel 200 km. How far east of the starting point are you? (approximately)

A. 100 km

B. 150 km

C. 200 km

D. 300 km

E. none of the above

5.

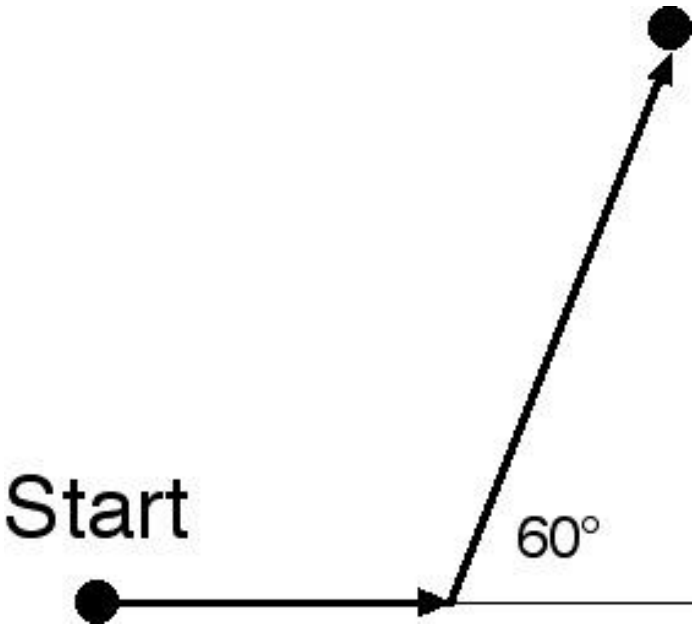

You fly east in an airplane for 100 km. You then turn left 60 degrees and fly 200 km. How far north of the starting point are you? (approximately)

A. 100 km

B. 130 km

C. 170 km

D. 200 km

E. none of the above

6.

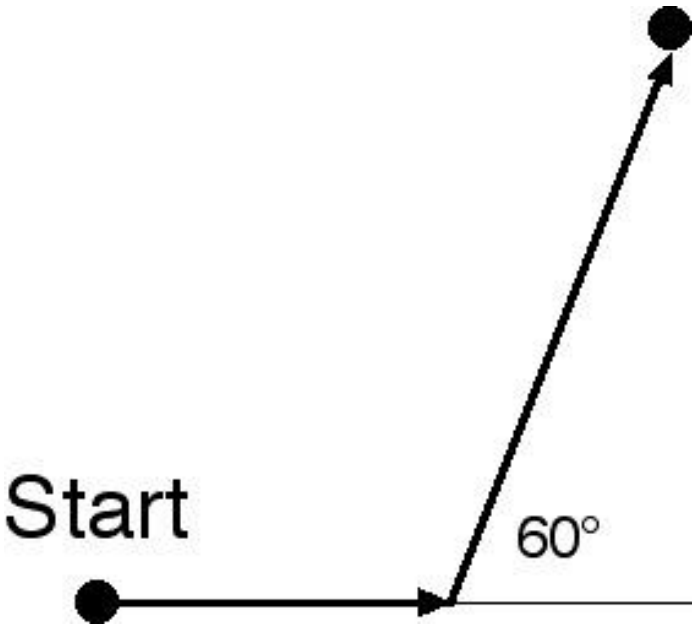

You fly east in an airplane for 100 km. You then turn left 60 degrees and fly 200 km. How far from the starting point are you? (approximately)

A. 170 km

B. 200 km

C. 260 km

D. 300 km

E. 370 km

7.

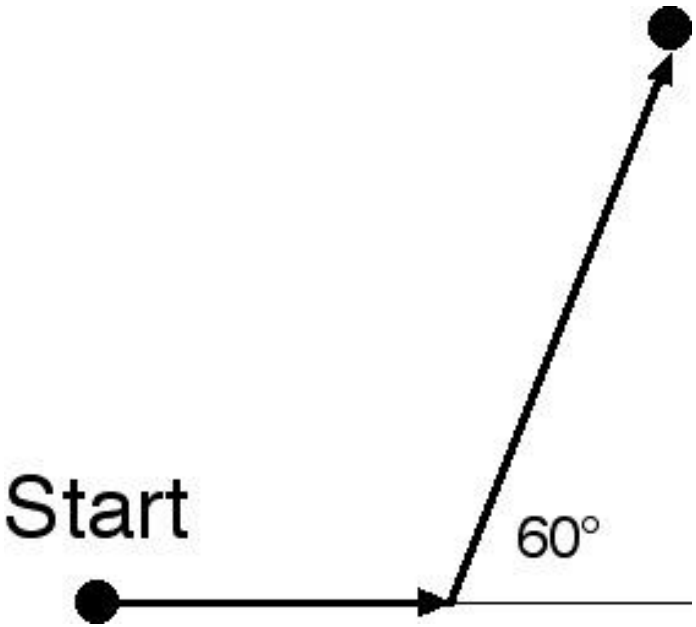

You fly east in an airplane for 100 km. You then turn left 60 degrees and fly 200 km. In what direction are you from the starting point?

A. South of west

B. Directly southwest

C. Directly northeast

D. North of east

E. None of the above

Faraday Lab Activity

Trish Loeblein phet.colorado.edu

Learning Goals:

- Students will be able to:
- Identify equipment and conditions that produce induction
- Compare and contrast how both a light bulb and voltmeter can be used to show characteristics of the induced current
- Predict how the current will change when the conditions are varied.

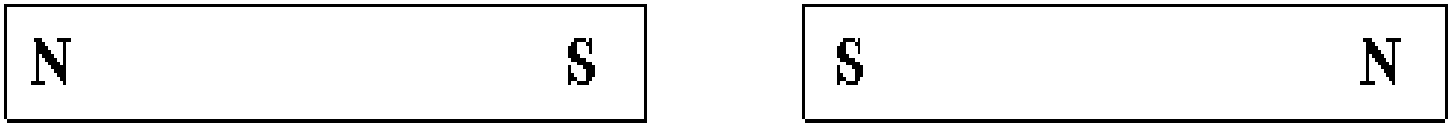

Two bar magnets are brought near each other as shown. The magnets...

A) attract

B) repel

C) exert no net force on each other.

Forces & Motion
Activity 1

Trish Loeblein phet.colorado.edu

- Learning Goals: Students will be able to
- Predict, qualitatively, how an external force will affect the speed and direction of an object's motion
- Explain the effects with the help of a free body diagram
- Explain the difference between static friction, kinetic friction and friction force. *This goal is not addressed in the student directions, but is part of the post-lesson.*

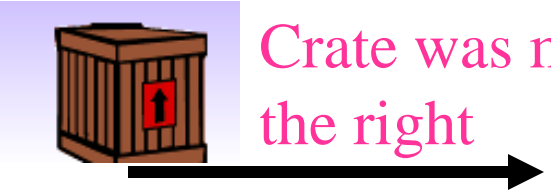

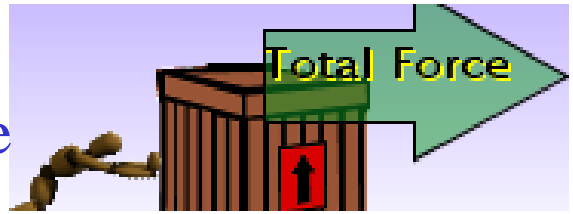

Crate was moving to the right

Then, the guy pushed the crate

1. If the total force acts in the same direction as the crate is sliding, the crate

A. slows down

B. speeds up

C. remains at same speed

D. slows down, changes direction and then speeds up going the other way

E. remains at same speed, but changes direction

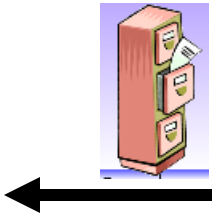

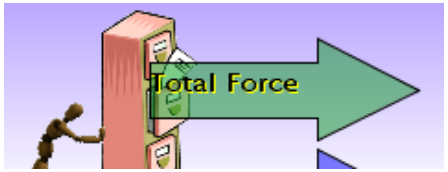

Cabinet was moving to the left

Then, the guy pushed the cabinet

2. If the total force acts in the opposite direction as the cabinet is sliding, the cabinet would

A. slow down

B. speed up

C. remain at same speed

D. slow down, change direction and then speed up going the other way

E. remain at same speed, but change direction

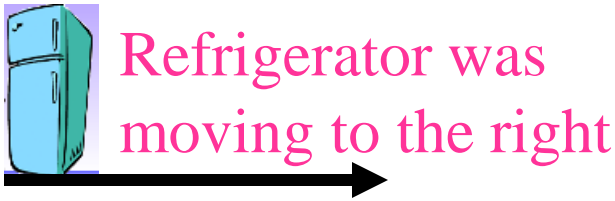

Then, the guy pushed the refrigerator

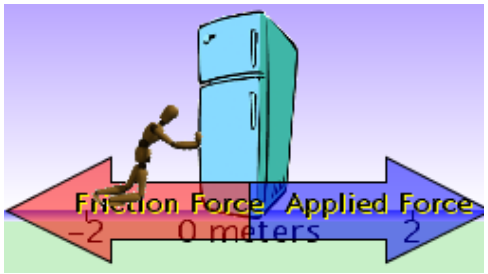

3. If there is zero total force acting on on the refrigerator, the refrigerator would

A. slow down

B. speed up

C. remain at same speed

D. slow down, change direction and then speed up going the other way

E. remain at same speed, but change direction

Forces & Motion
Activity 2

Trish Loeblein phet.colorado.edu

Learning Goals:

- Students will be able to:
- Use free body diagrams to draw position, velocity, acceleration and force graphs and vice versa
- Explain how the graphs relate to one another.
- Given a scenario or a graph, sketch all four graphs

1.

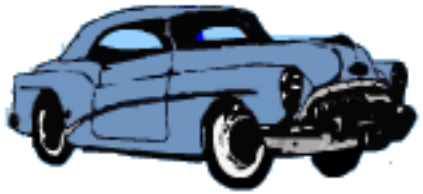

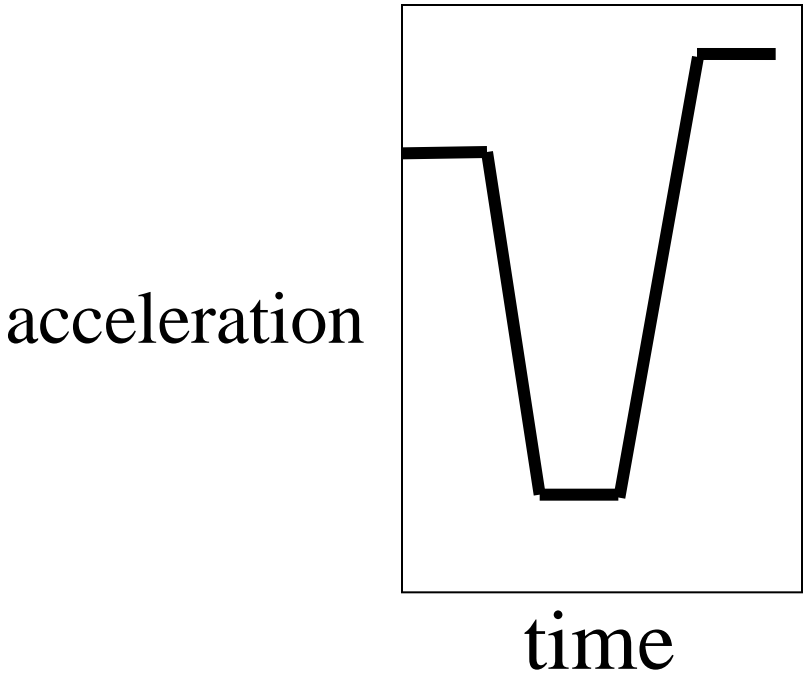

A car is traveling along a road. Its acceleration is recorded as a function of time.

1.

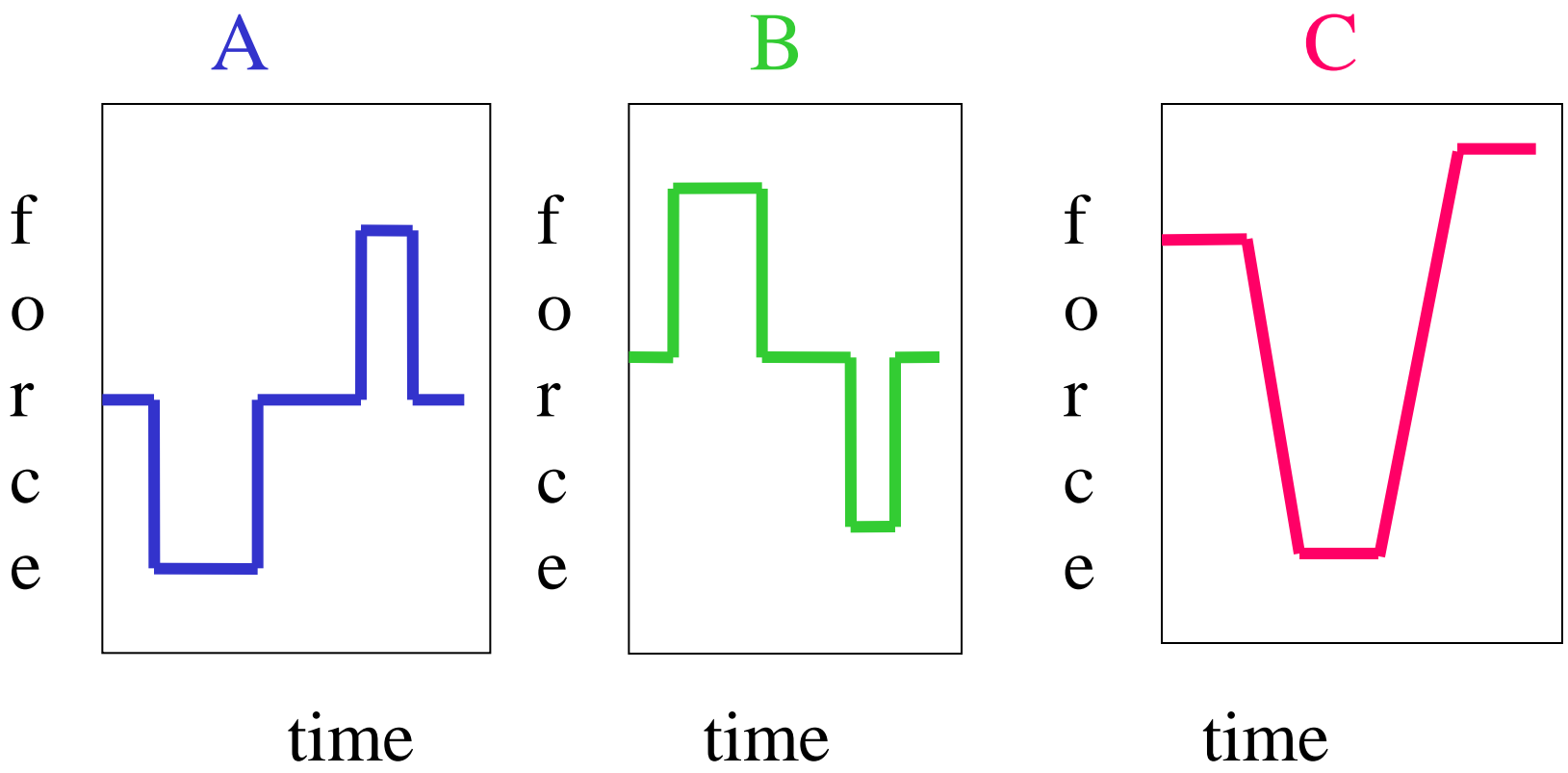

Which **<u>Total</u> force-time** graph would best match the scenario?

2. A cabinet is speeding up as it slides right across the room. Which of the following is a possible free body diagram?

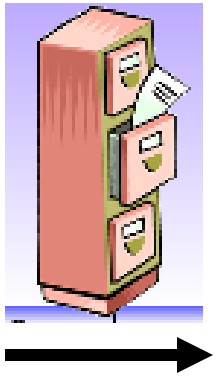

A

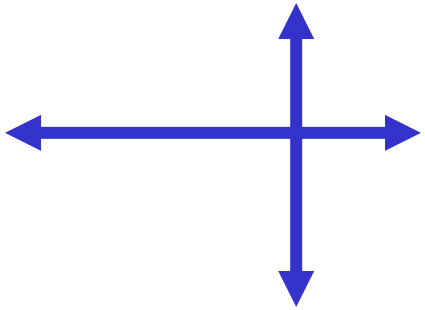

B

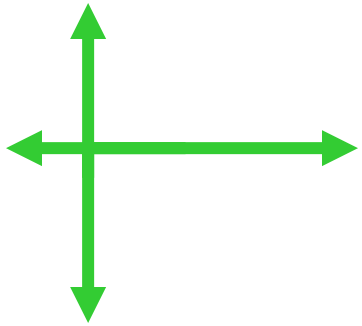

C

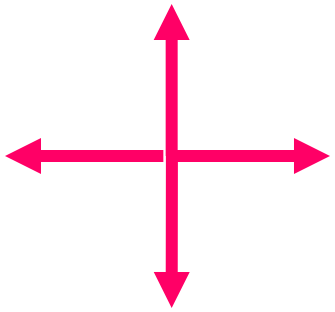

3.

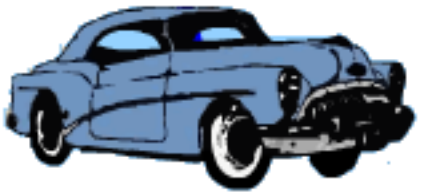

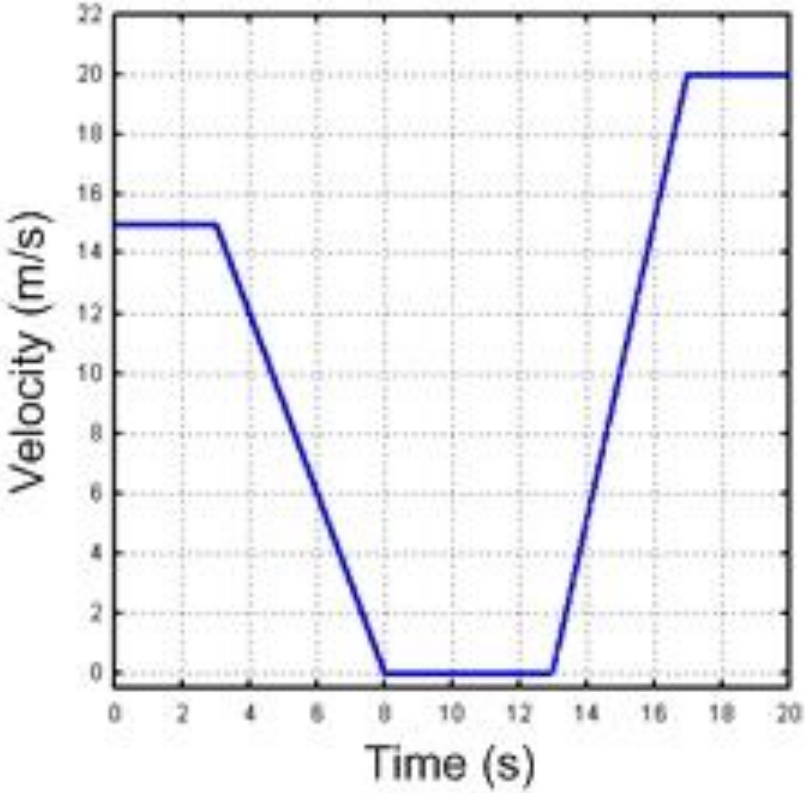

A car is traveling along a road. Its velocity is recorded as a function of time.

3. Which would be the **Total force-time** graph?

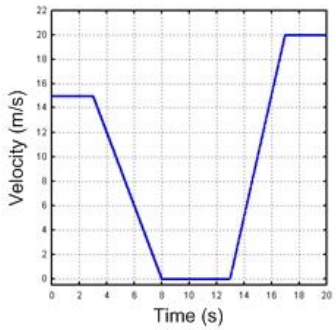

A

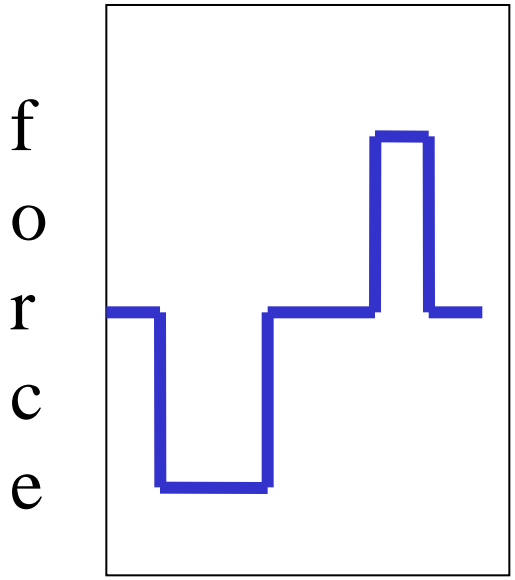

B

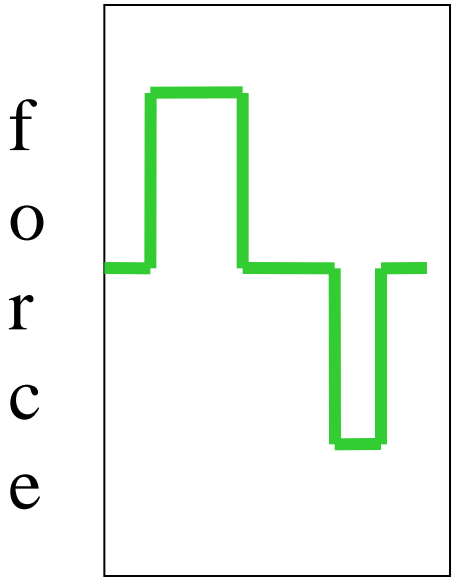

C

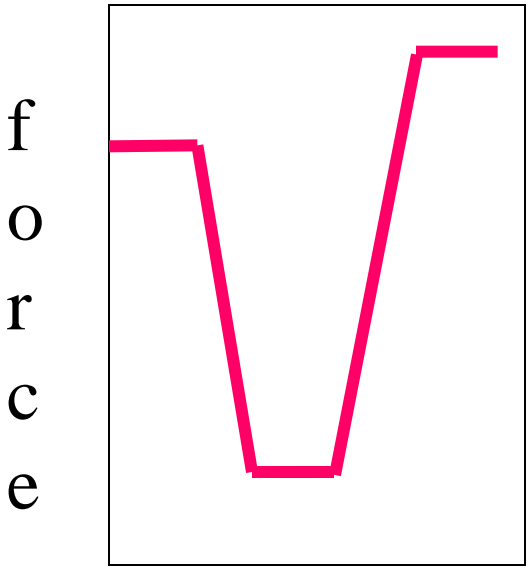

4.

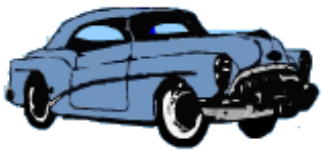

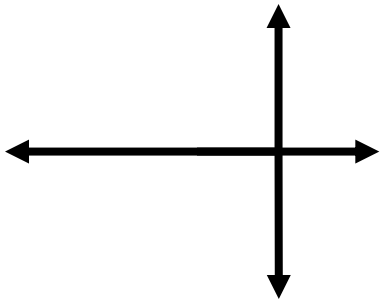

A car is moving towards the right. Then a force is applied and the free body diagram looks like this

Force diagram

Draw what you think the ***position-time*** graph would look like.

4. Which ***position-time*** graph best matches your idea?

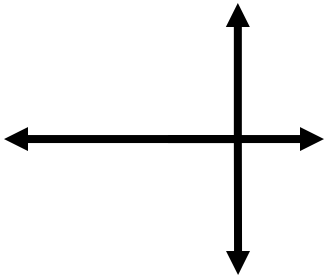

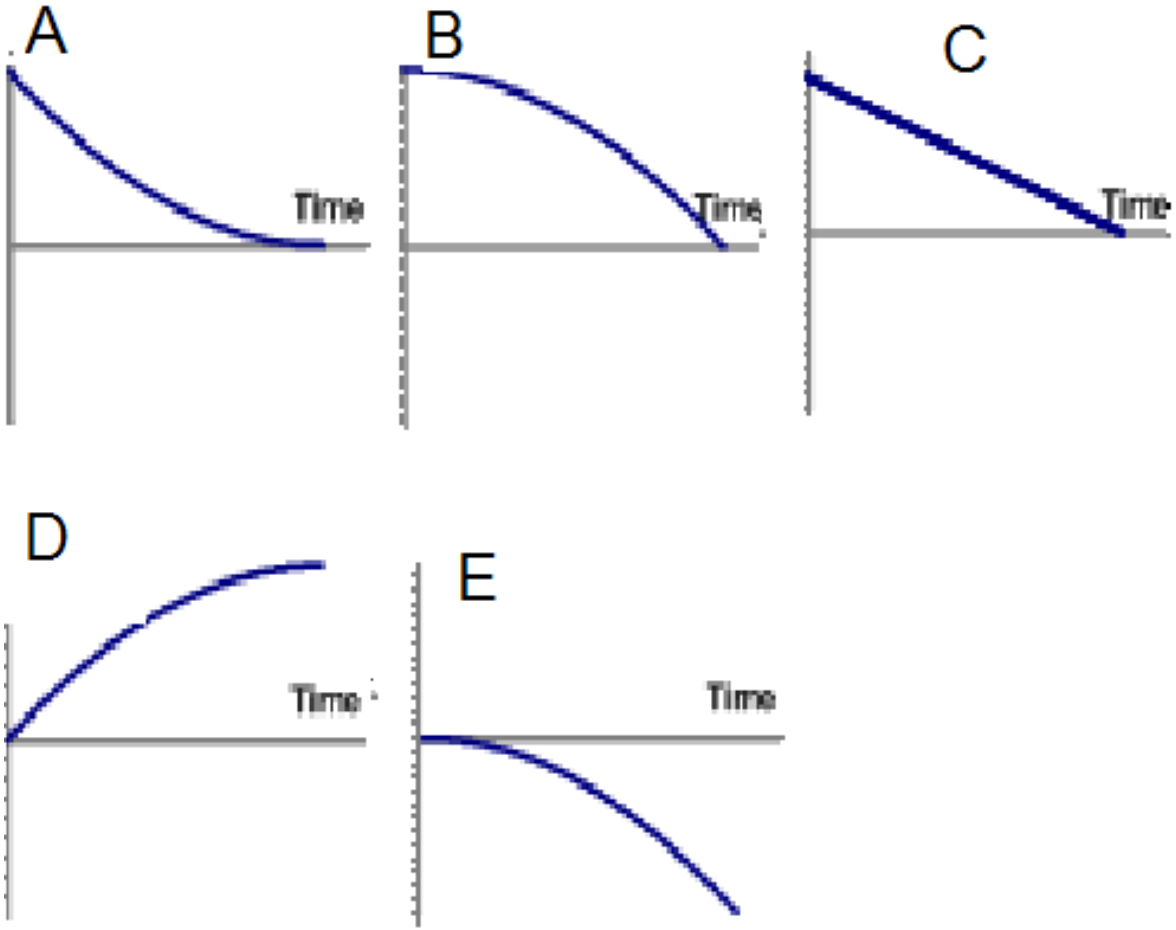

Masses and Springs: Conservation of Energy Activity

Learning Goals: Students will be able to explain the Conservation of Mechanical Energy concept using kinetic, elastic potential, and gravitational potential energy.

Trish Loeblein phet.colorado.edu

1. The main difference between kinetic energy, KE, and gravitational potential energy, PE_g, is that

A. KE depends on position and PE_g depends on motion

B. KE depends on motion and PE_g depends on position.

C. Although both energies depend on motion, only KE depends on position

D. Although both energies depend position, only PE_g depends on motion

2. Joe raised a box above the ground. If he lifts the same box twice as high, it has

A. four times the potential energy

B. twice the potential energy

C. there is no change in potential energy.

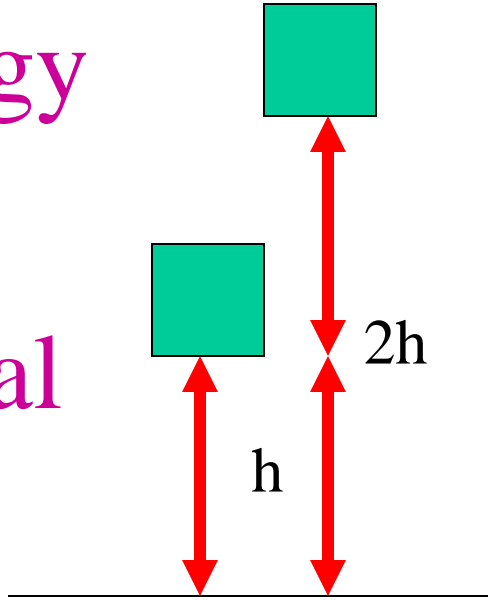

3.

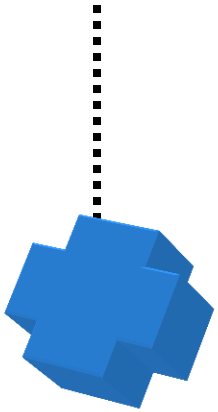

As any object free falls, the gravitational potential energy

A. vanishes

B. is immediately converted to kinetic energy

C. is converted into kinetic energy gradually until it reaches the ground

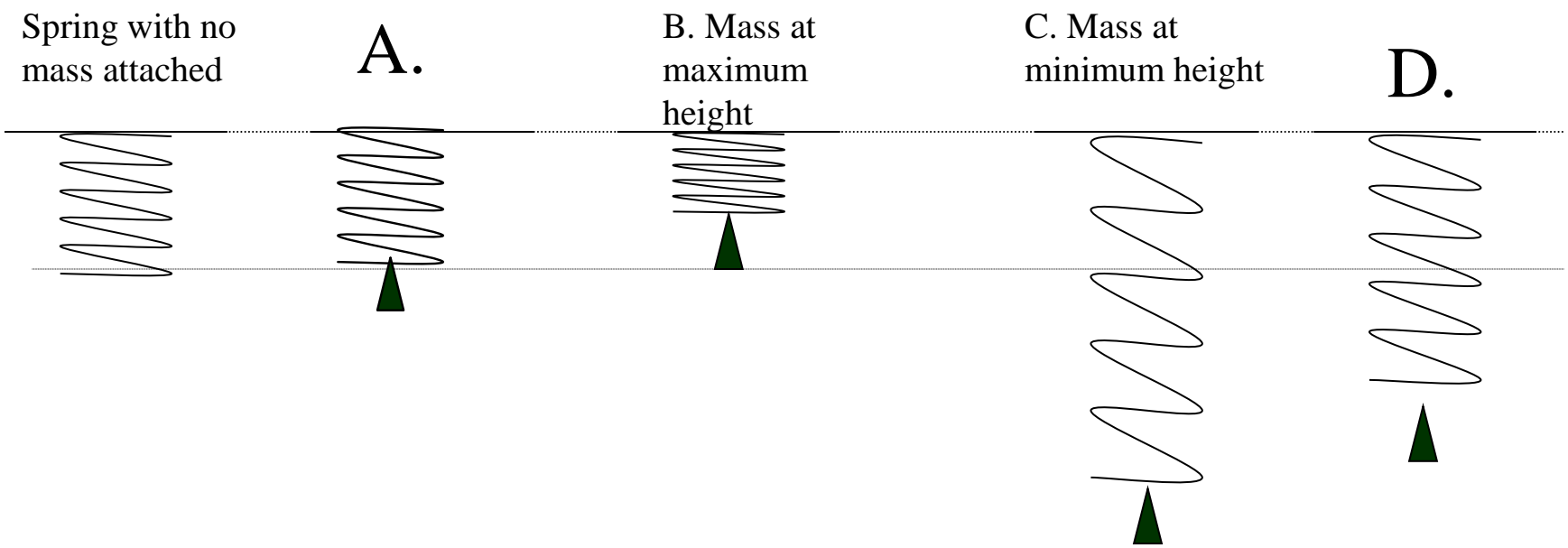

A spring is hanging from a fixed wire as in the first picture on the left. Then a mass is hung on the spring and allowed to oscillate freely (with no friction present). Answers A-D show different positions of the mass as it was oscillating.

5. Where does the spring have maximum elastic potential energy?

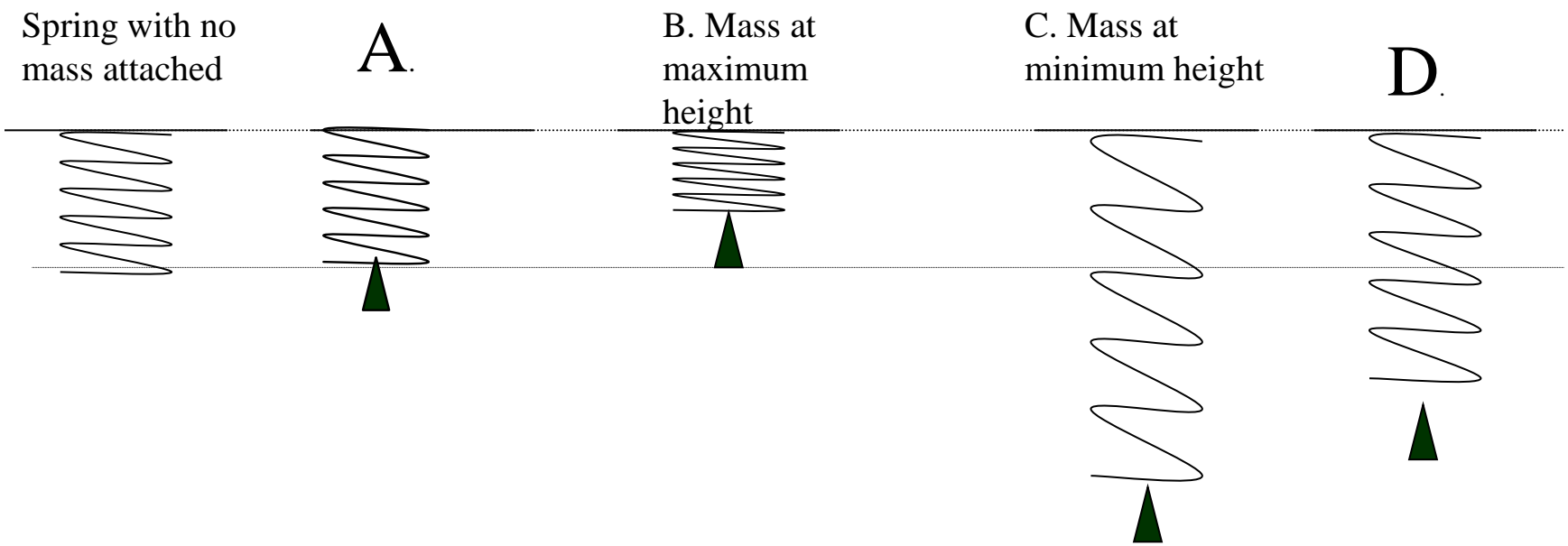

A spring is hanging from a fixed wire as in the first picture on the left. Then a mass is hung on the spring and allowed to oscillate freely (with no friction present). Answers A-D show different positions of the mass as it was oscillating.

6. Where is the gravitational potential energy the least?

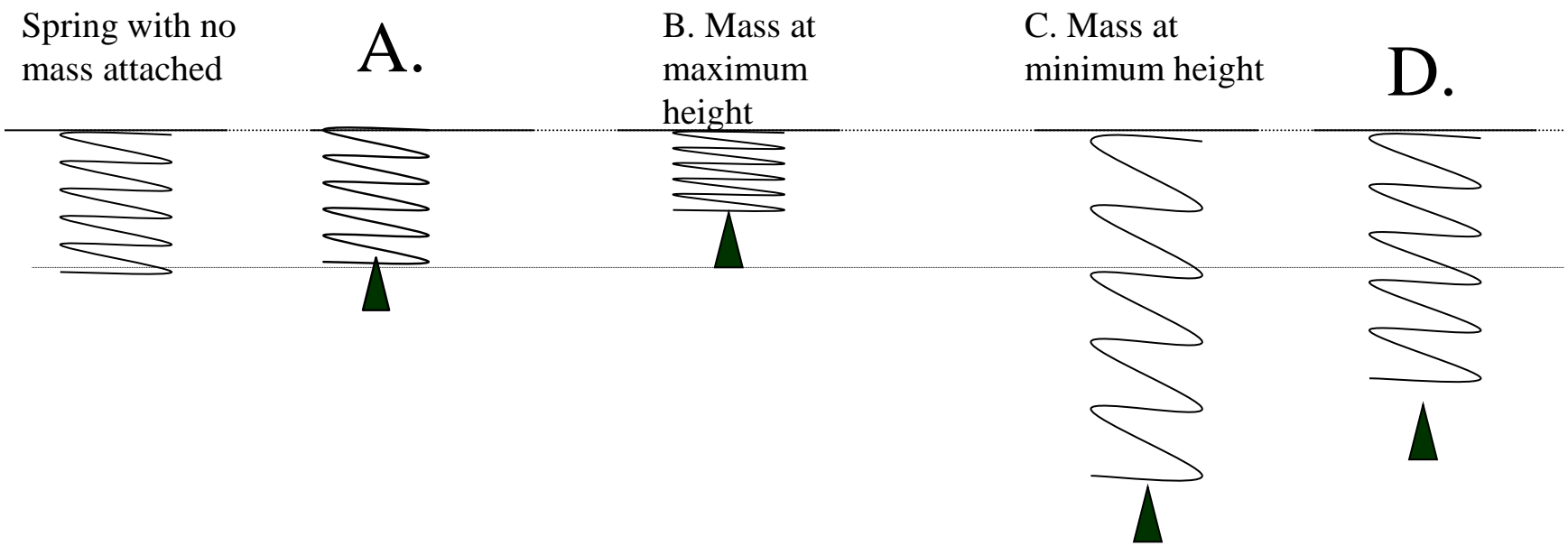

A spring is hanging from a fixed wire as in the first picture on the left. Then a mass is hung on the spring and allowed to oscillate freely (with no friction present). Answers A-D show different positions of the mass as it was oscillating.

7. Where is the kinetic energy zero?

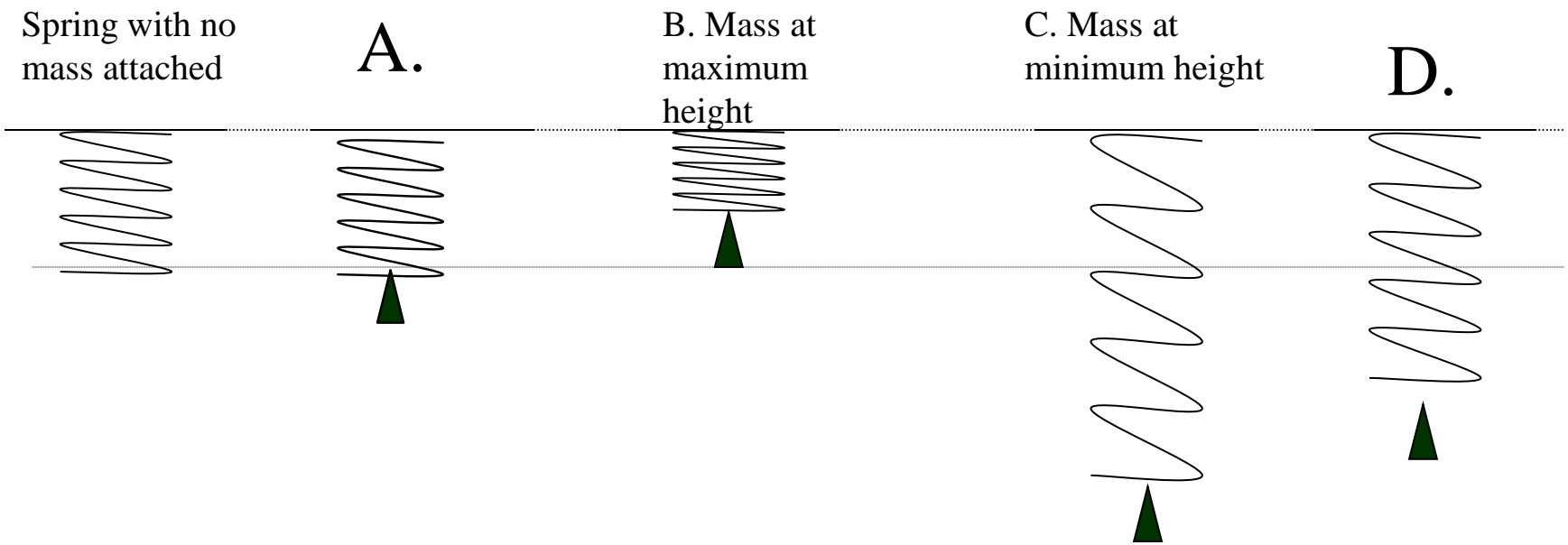

A spring is hanging from a fixed wire as in the first picture on the left. Then a mass is hung on the spring and allowed to oscillate freely (with no friction present). Answers A-D show different positions of the mass as it was oscillating.

8. Where is the elastic potential energy zero?

Waves on a String Activity

Trish Loeblein phet.colorado.edu

Learning Goals: Students will be able to discuss wave properties using common vocabulary and they will be able to predict the behavior of waves through varying medium and at reflective endpoints.

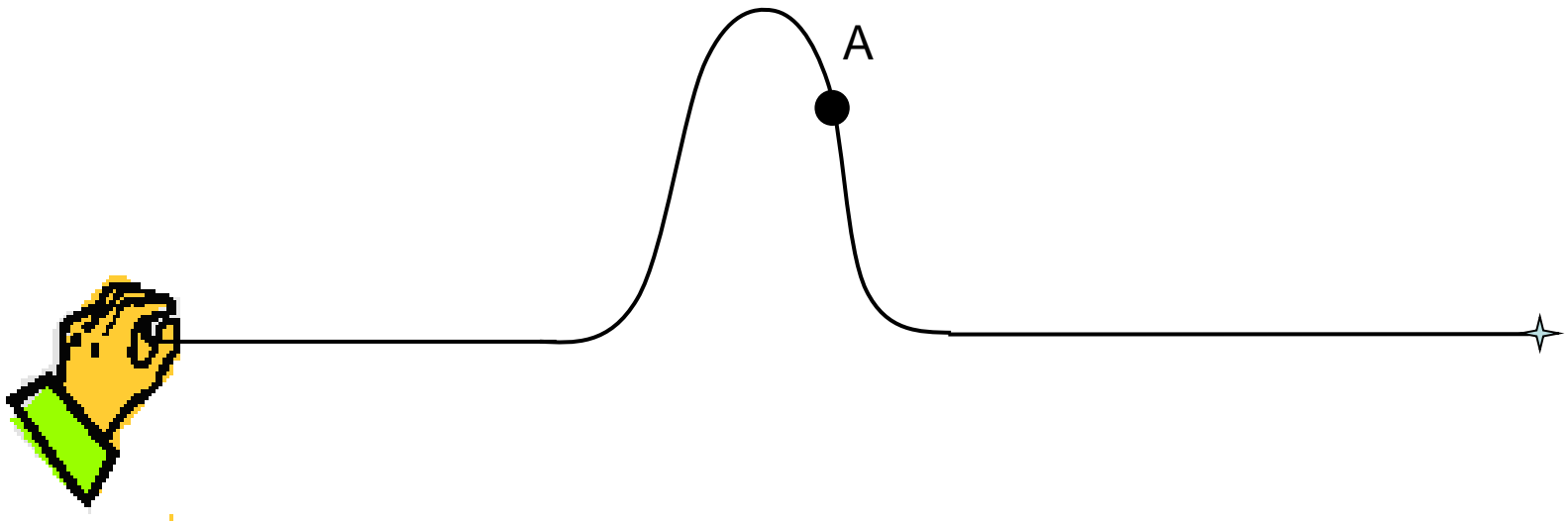
A

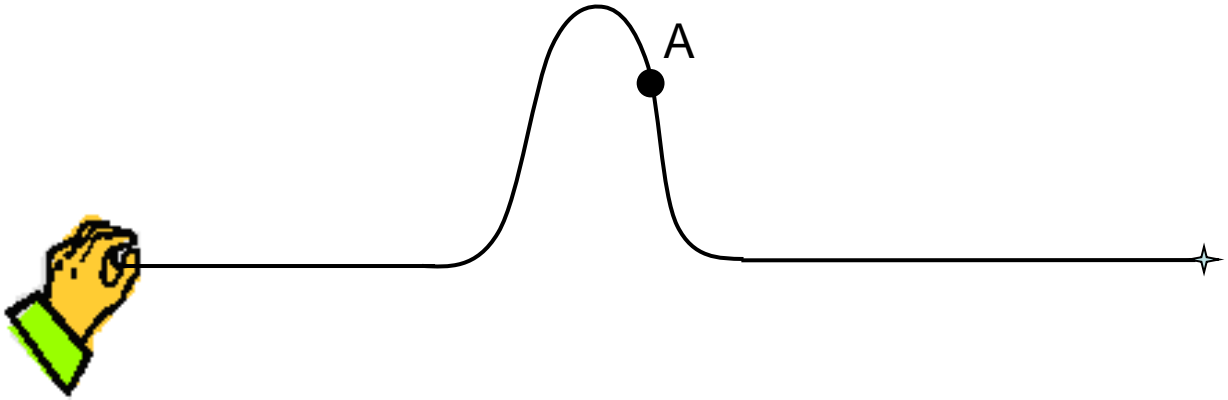

1. If you advance the movie one frame, the knot at point A would be

A. in the same place

B. higher

C. lower

D. to the right

E. to the left

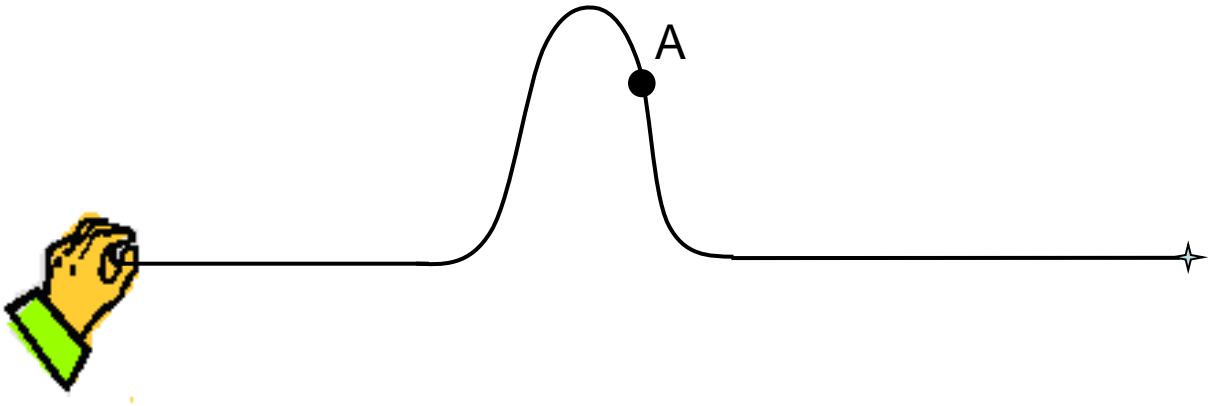

2. If the person generates a new pulse like the first but more quickly, the pulse would be

A. same size

B. wider

C. narrower

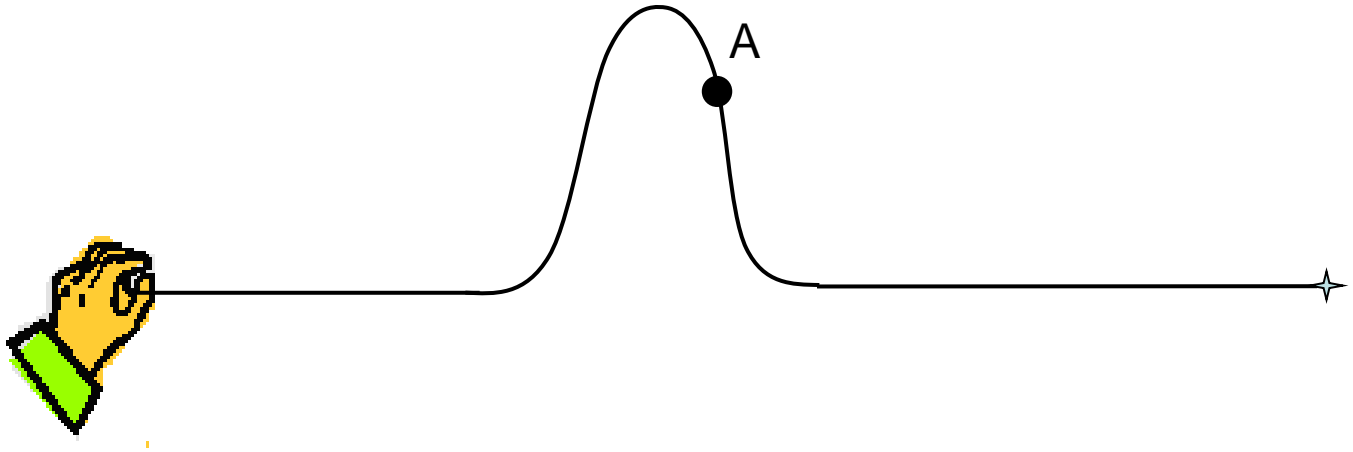

3. If the person generates another pulse like the first but he moves his hand further, the pulse would be

A. same size

B. taller

C. shorter

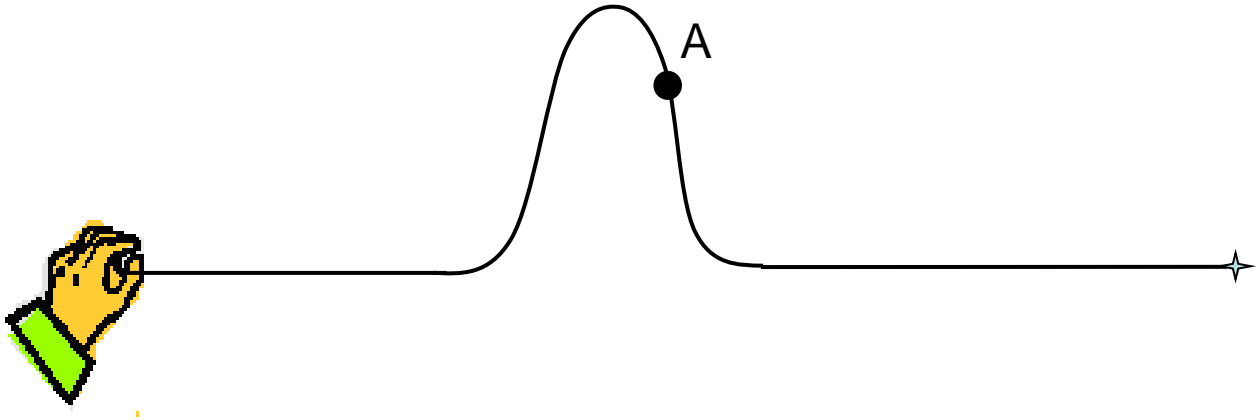

4. If the person generates another pulse like the first but the rope is tightened, the pulse will move

A. at the same rate

B. faster

C. slower

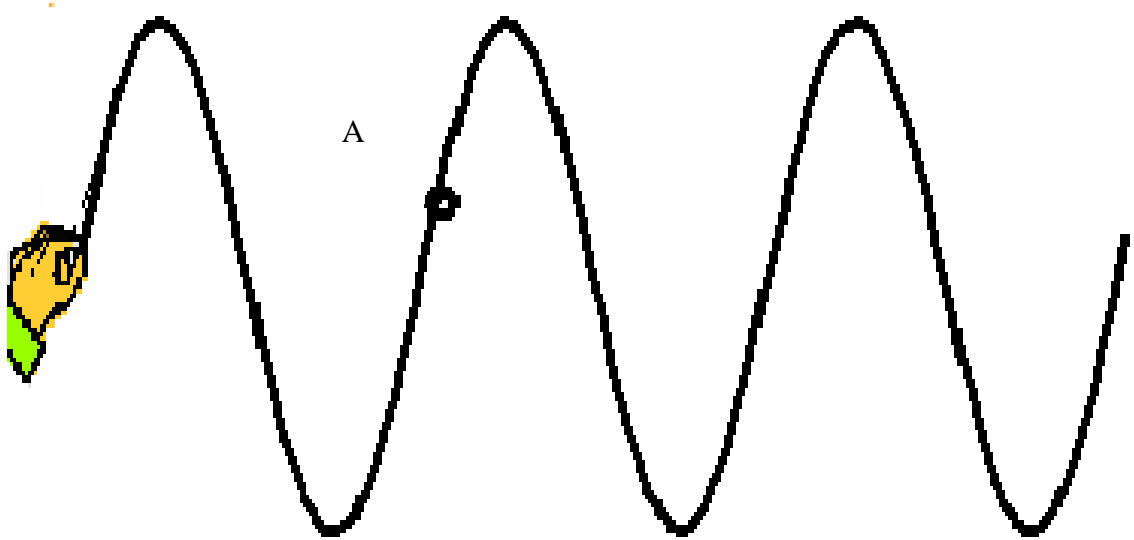
A

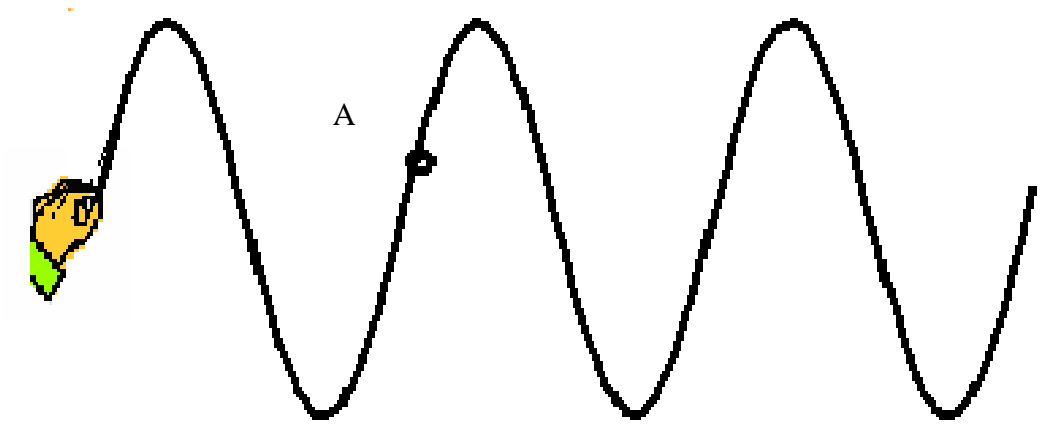

5. If you advance the movie one frame, the knot at point A would be

A. in the same place

B. higher

C. lower

D. to the right

E. to the left

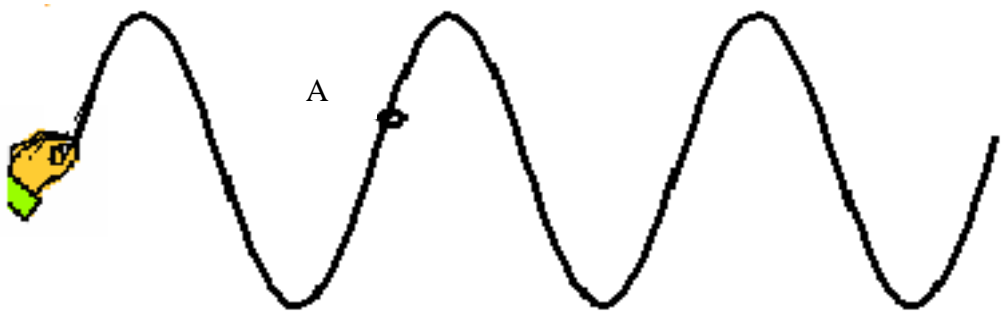

6. If you advance the movie one frame, the pattern of the waves will be _____relative to the hand.

A. in the same place
B. shifted right
C. shifted left
D. shifted up
E. shifted down

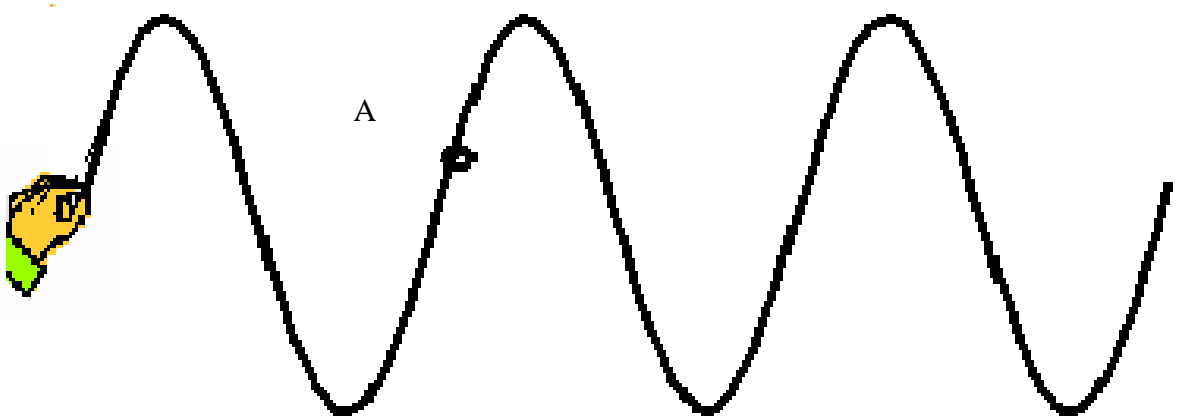

7. If the person starts over and moves his hand more quickly, the peaks of the waves will be

A. the same distance apart

B. further apart

C. closer together

If you lower the frequency of a wave in a string you will

A. lower its speed.
B. increase its wavelength.
C. lower its amplitude.
D. shorten its period.

The pulse on the left is moving right, the pulse on the right is moving left. What do you see when the pulses overlap?

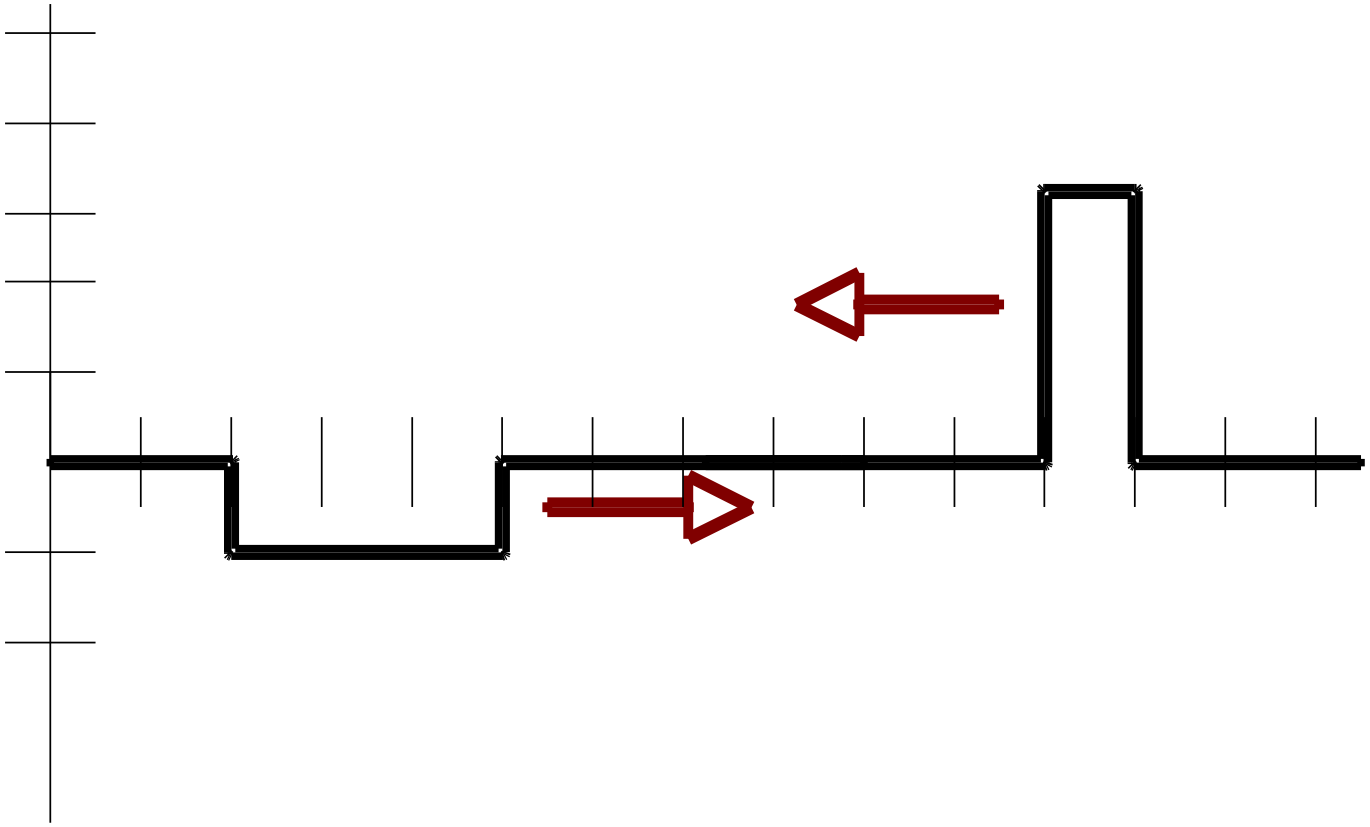

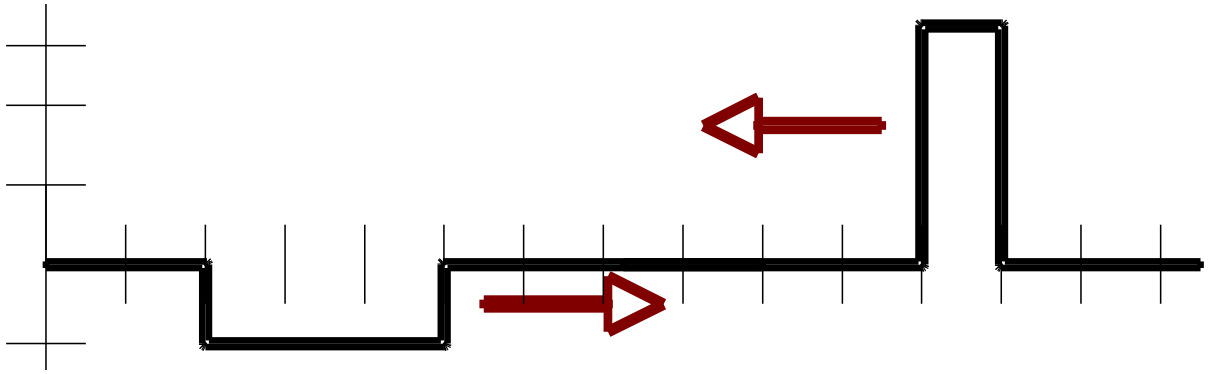

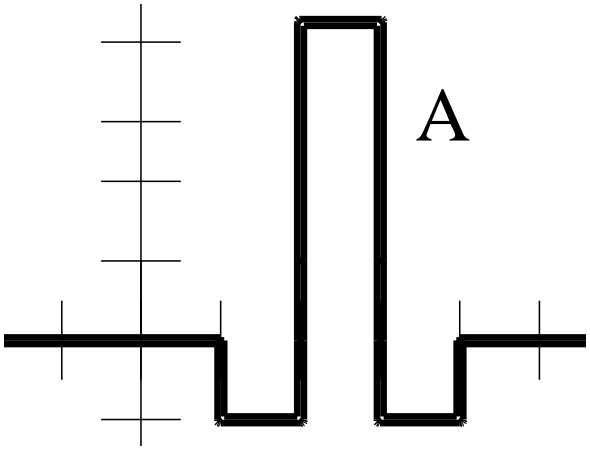

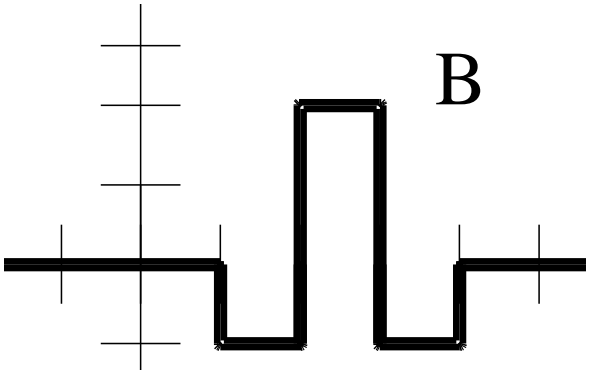

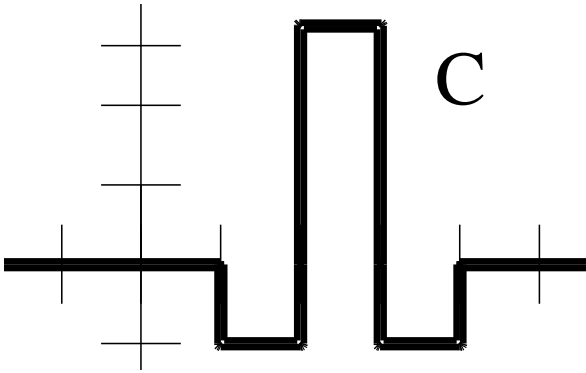

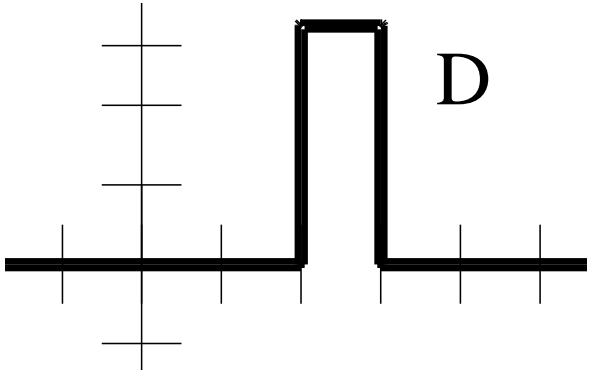

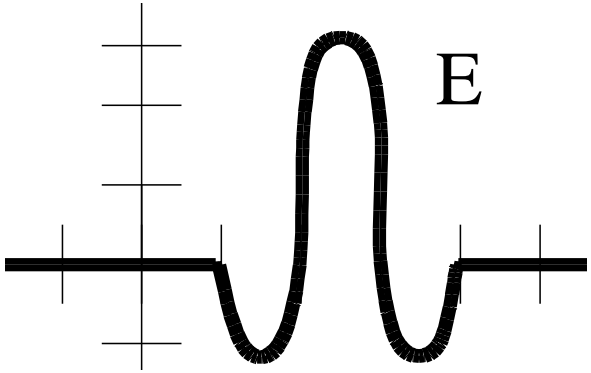

Rest of question

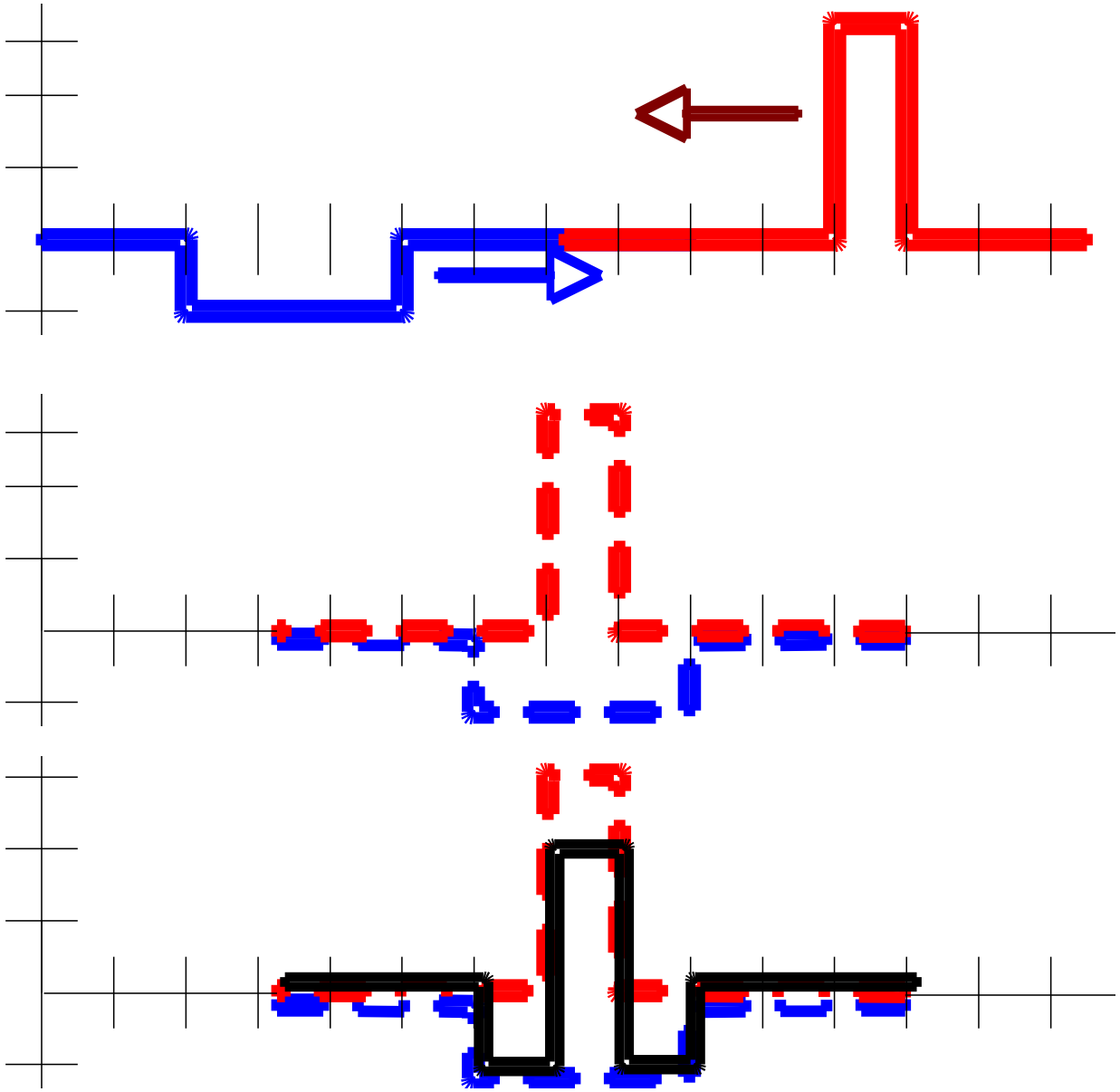

B

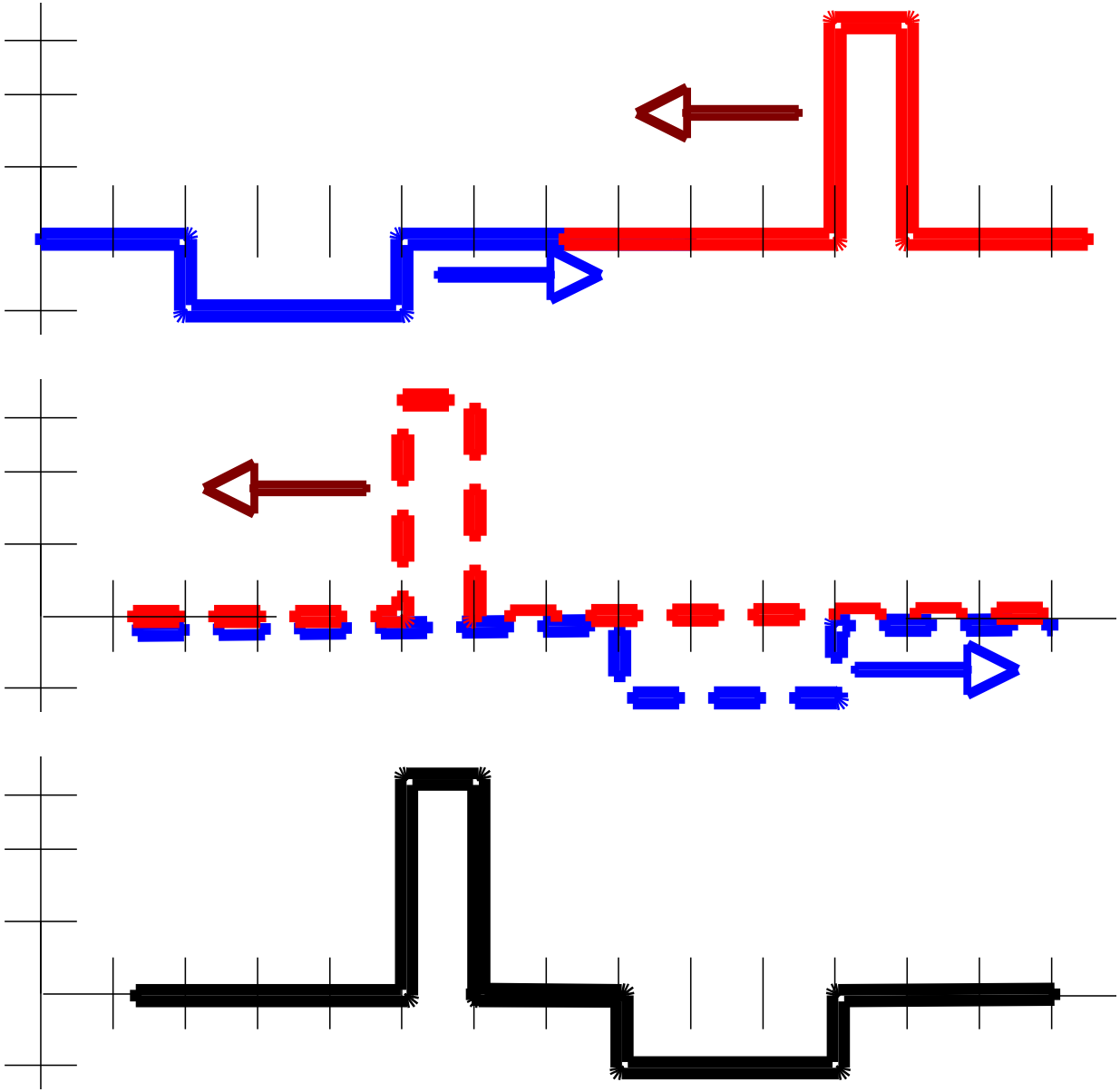

After interacting

Adapted from CQ from Pollock University of Colorado

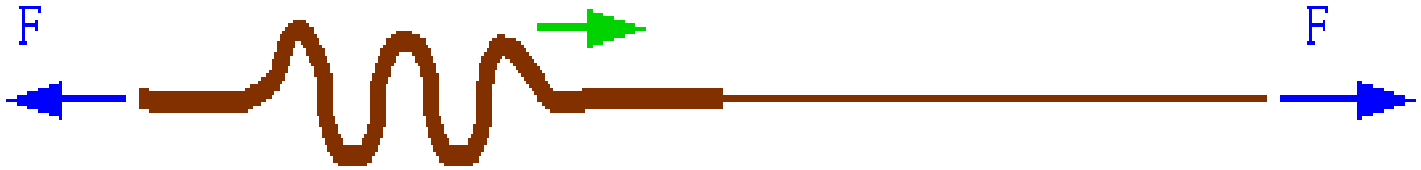

A periodic wave is made to travel from a thick string into a thin string held at the same tension.

As the wave passes the join the wave's

A. frequency increases.

B. frequency decreases.

C. wavelength increases.

D. wavelength decreases.

Skate Park activities 1-4

I have written a series of activities and here are the learning goals for all four. Each activity can be downloaded from the Teaching Ideas section of the PhET website.

Activity 1: Introduction to Conservation of Mechanical Energy

- Explain the Conservation of Mechanical Energy concept using kinetic and gravitational potential energy.
- Design a skate park using the concept of Mechanical energy

Activity 2: Relating Graphs, Position and Speed (no time graphs)

- Describe Energy -Position, -Bar, and -Pie Charts from position or selected speeds. *My thoughts about "selected" are zero, maximum, ½ max, etc*

1. Explain how changing the Skater affects the situations above. *The simulation treats all the objects the same (the same contact area and center of mass is one the track), so changing the type only changes the mass.*
2. Explain how changing the surface friction affects the situations above.

- Predict position or estimate of speed from Energy -Position, -Bar, and -Pie Charts
- Look at the position of an object and use the Energy -Position, -Bar, and -Pie charts to predict direction of travel or change in speed. *By "change in speed" I mean increasing or decreasing if for example the graph shows increasing PE, decreasing KE etc.*

Activity 3: Calculating Speed and Height (no time graphs)

Students will be able to

- Calculate speed or height from information about a different position.
- Describe how different gravity fields effect the predictions.
- Describe how changing the PE reference effects the predictions. *I decided to leave this goal out of the students' directions and either discuss it with the class or omit it.*

Activity 4: Calculations with Conservation of Mechanical Energy using time graphs

Students will be able to use **Energy-Time** graphs to… at a given time.

- Estimate a location for the Skater on a track.
- Calculate the speed or height of the Skater
- Predict energy distribution for tracks with and without friction.

Trish Loeblein phet.colorado.edu

1.

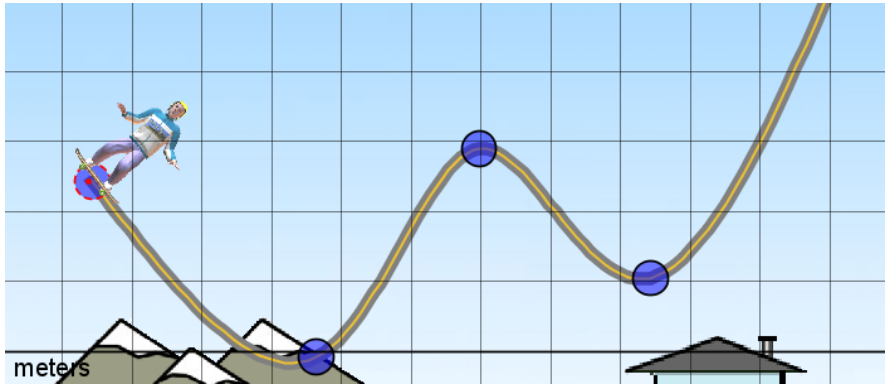

Do you think the Skater will make it over the first hump?

(No friction on the track)

A. No, because his potential energy will be converted to thermal energy

B. No, because he doesn't have enough potential energy

C. Yes, because all of his potential energy will be converted to kinetic energy

D. Yes, because some of his energy will be potential and some kinetic

2.

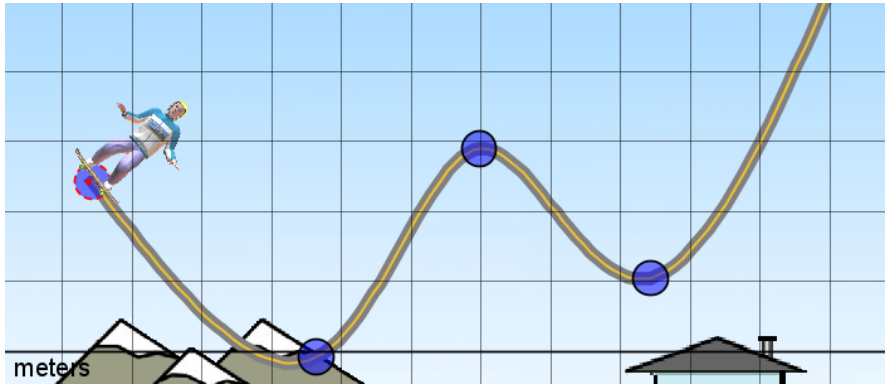

Do you think the Skater will make it over the first hump?

(lots of track friction)

A. No, because his potential energy will be converted to thermal energy

B. No, because he doesn't have enough potential energy

C. Yes, because all of his potential energy will be converted to kinetic energy

D. Yes, because some of his energy will be potential and some kinetic

3.

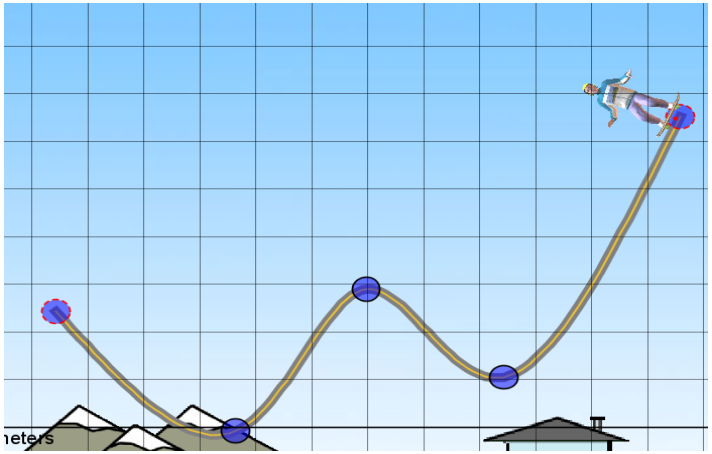

Do you think the Skater will make it over the first hump?

(No friction on the track)

A. No, because his potential energy will be converted to thermal energy

B. No, because he doesn't have enough potential energy

C. Yes, because all of his potential energy will be converted to kinetic energy

D. Yes, because some of his energy will be potential and some kinetic

4.

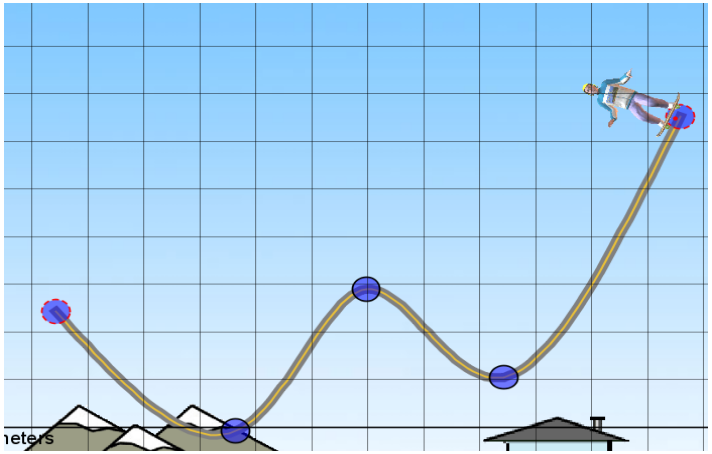

Do you think the Skater will make it over the first hump?

(lots of track friction)

A. No, because his potential energy will be converted to thermal energy

B. Yes, if not too much energy is converted to thermal

C. Yes, because all of his potential energy will be converted to kinetic energy

D. Yes, because some of his energy will be potential and some kinetic

5.

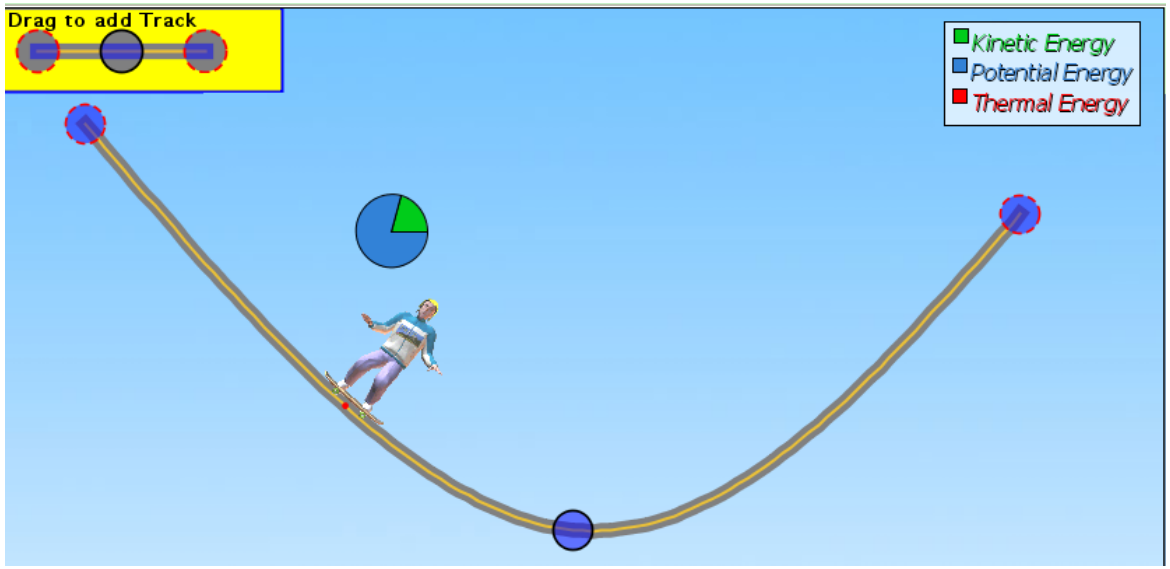

In the next moment, the KE piece of the pie gets larger, then

A. The Skater is going up hill (left)
B. The Skater is going down hill (right)
C. There is no way to tell

6.

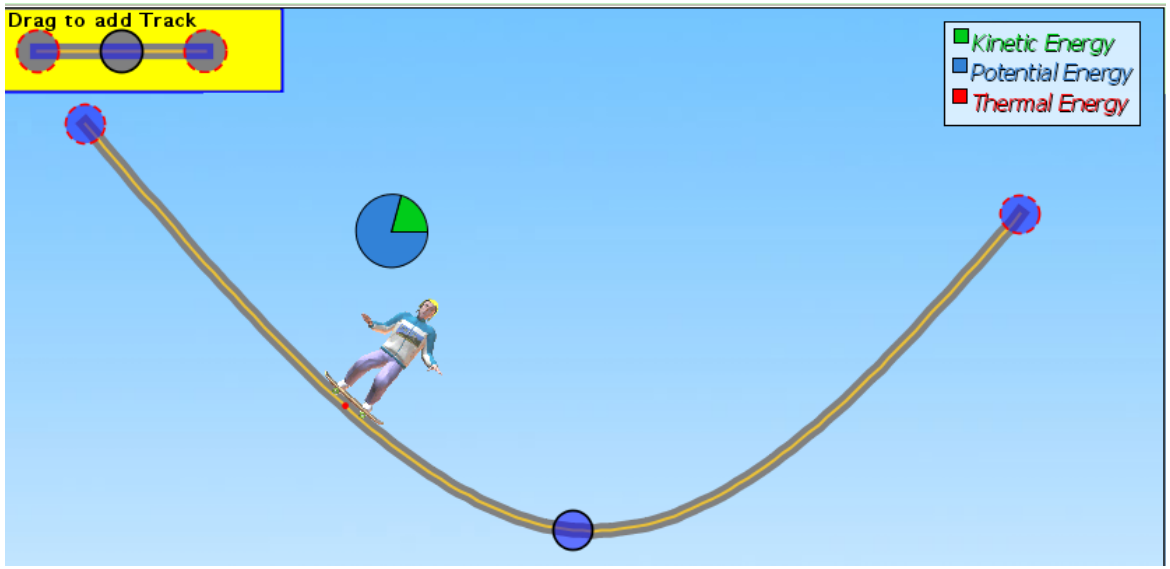

In the next moment, the KE piece of the pie gets larger, then

A. The PE part stays the same

B. The PE part gets larger too

C. The PE part gets smaller

D. There is no way to tell

7.

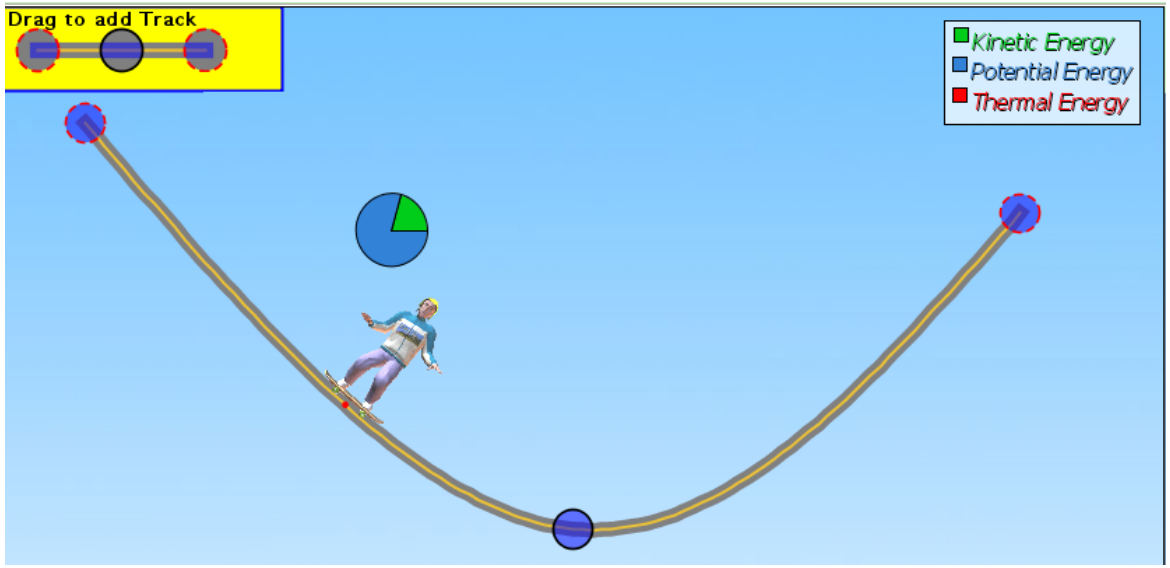

In the next moment, the KE piece of the pie gets larger, then

A. The Skater will be going faster

B. The Skater will be going slower

C. There is no way to tell

1.

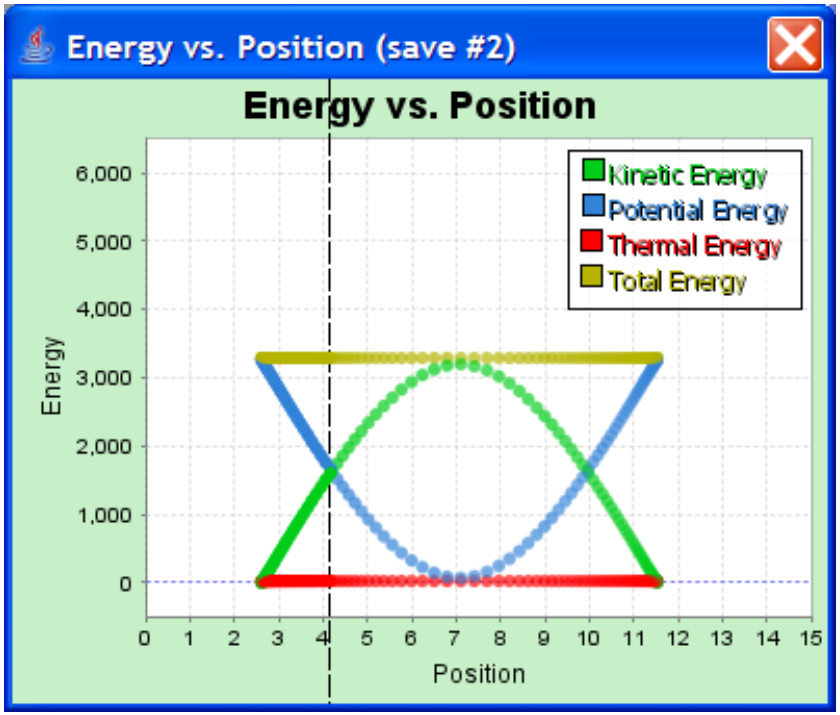

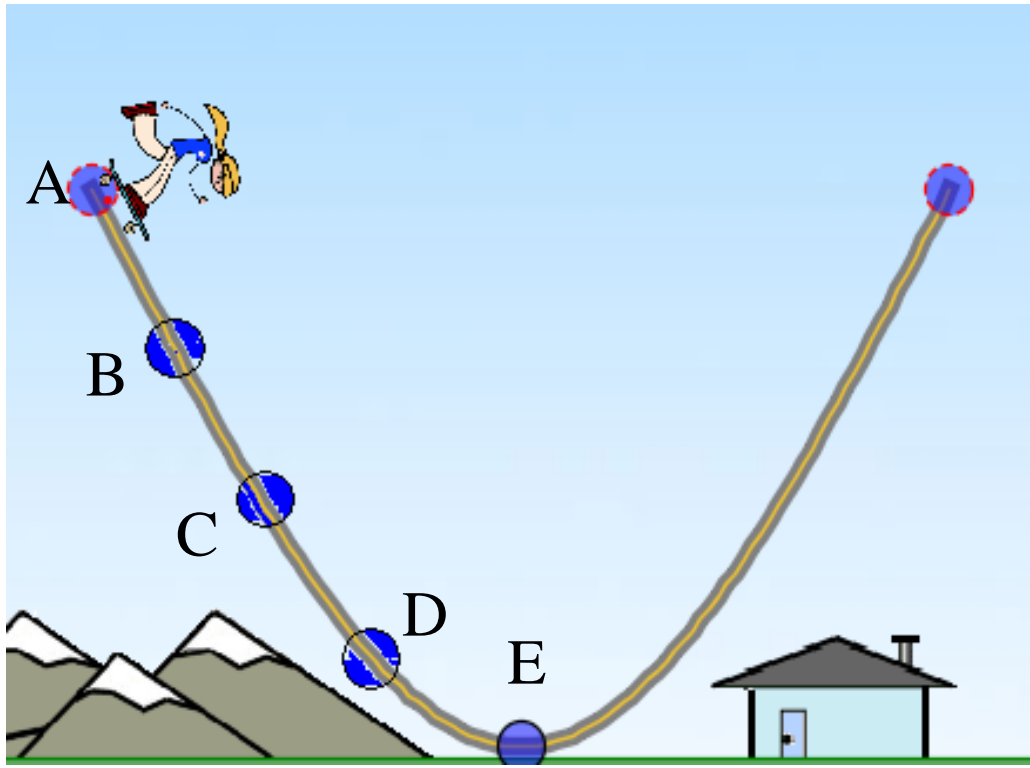

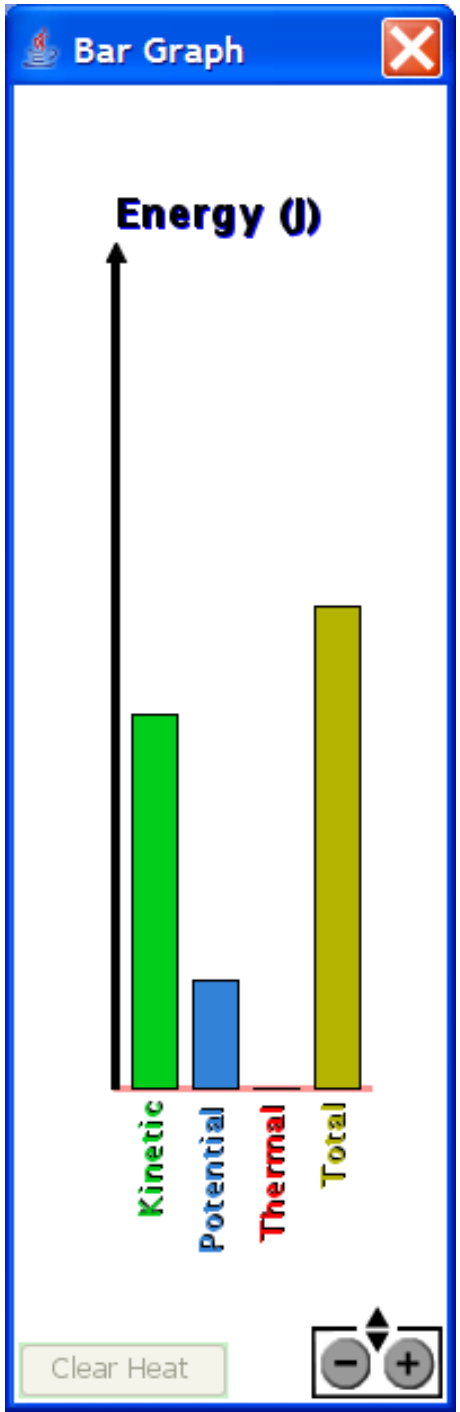

The dotted line on the chart shows the energy of the Skater, where could she be on the track?

2.

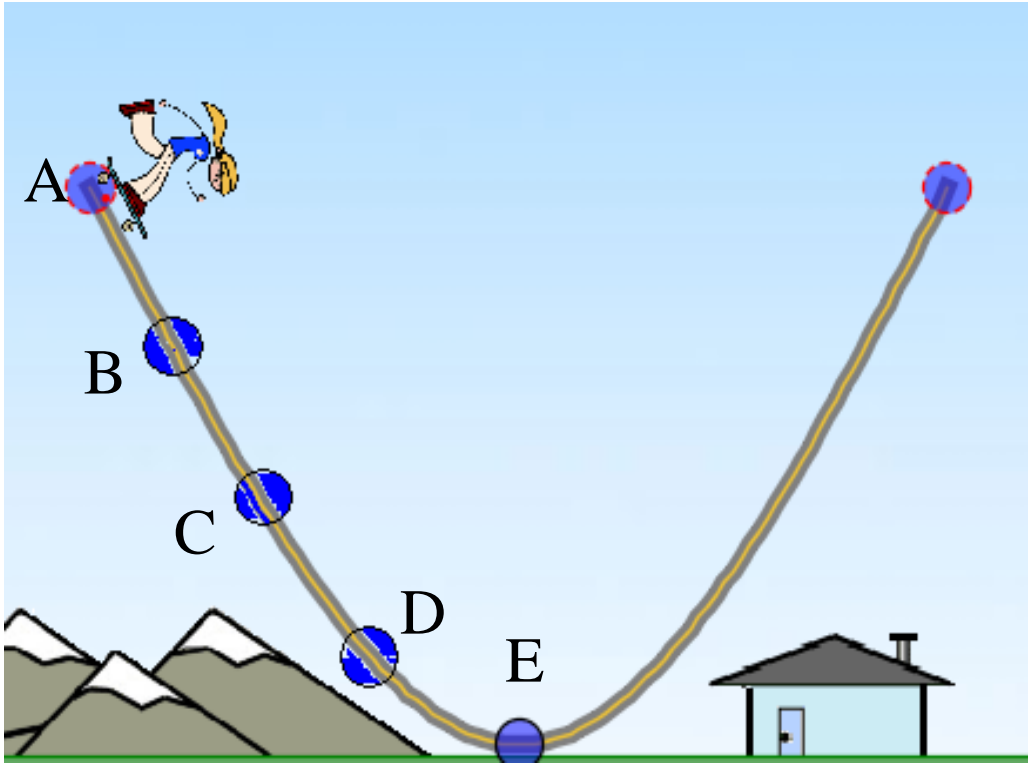

The bar graph shows the energy of the Skater, where could she be on the track?

3.

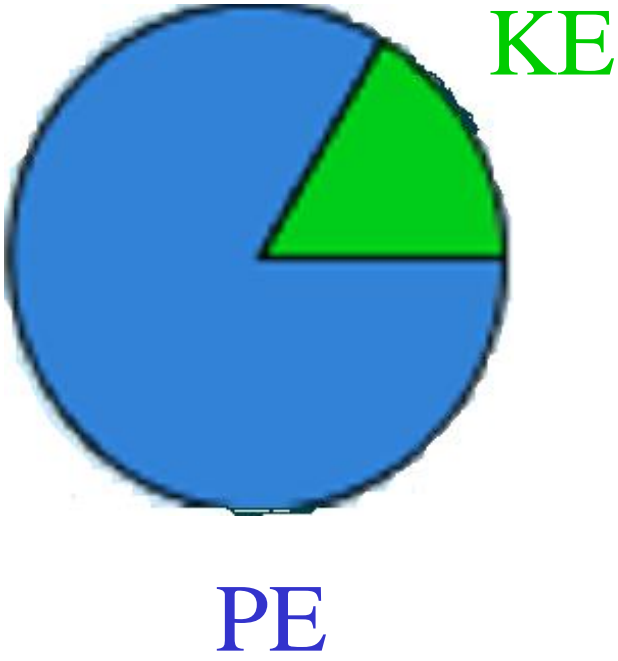

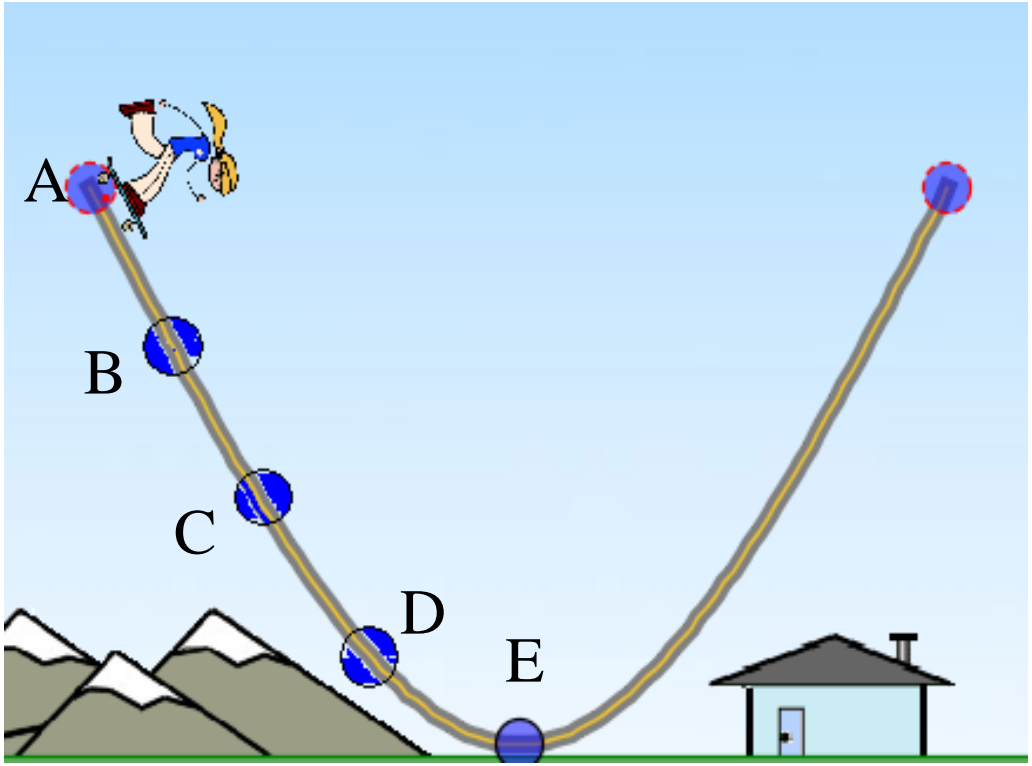

The pie graph shows the energy of the Skater, where could she be on the track?

4. If the ball is at point 4, which chart could represent the ball's energy?

PE KE

A. 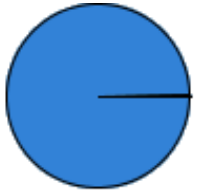

B. 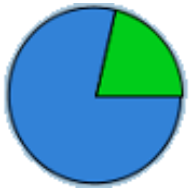

C. 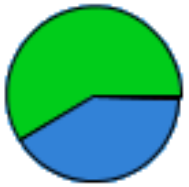

D. 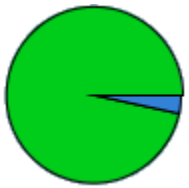

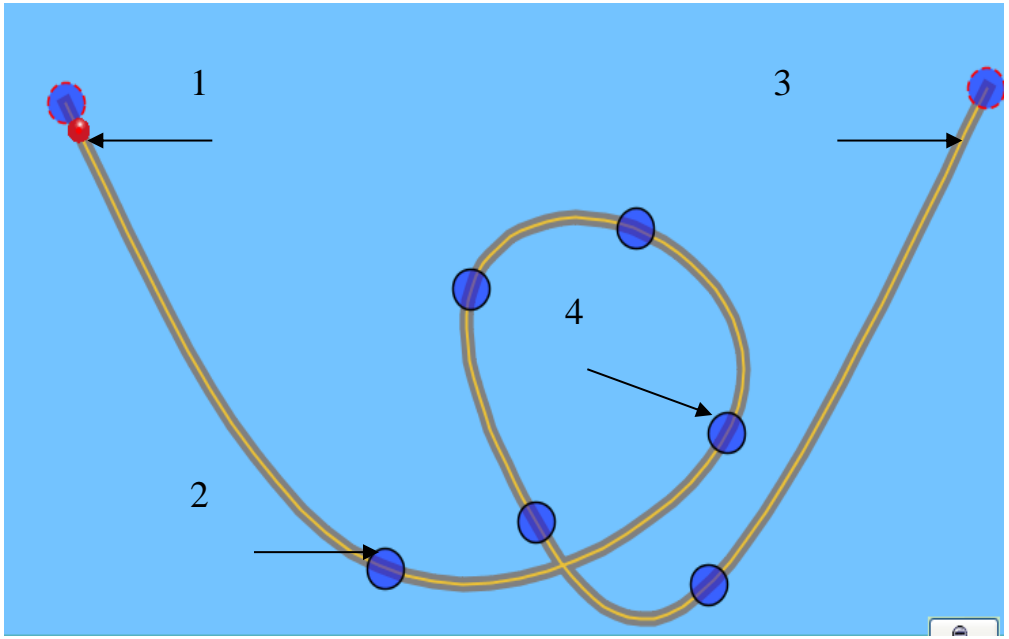

5.

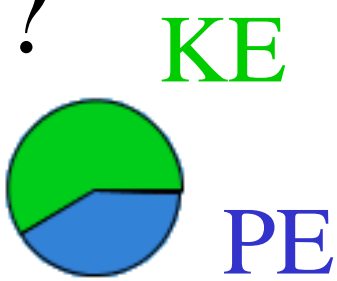

If a heavier ball is at point 4, how would the pie chart change?

A. No changes

B. The pie would be larger

C. The PE part would be larger

D. The KE part would be larger

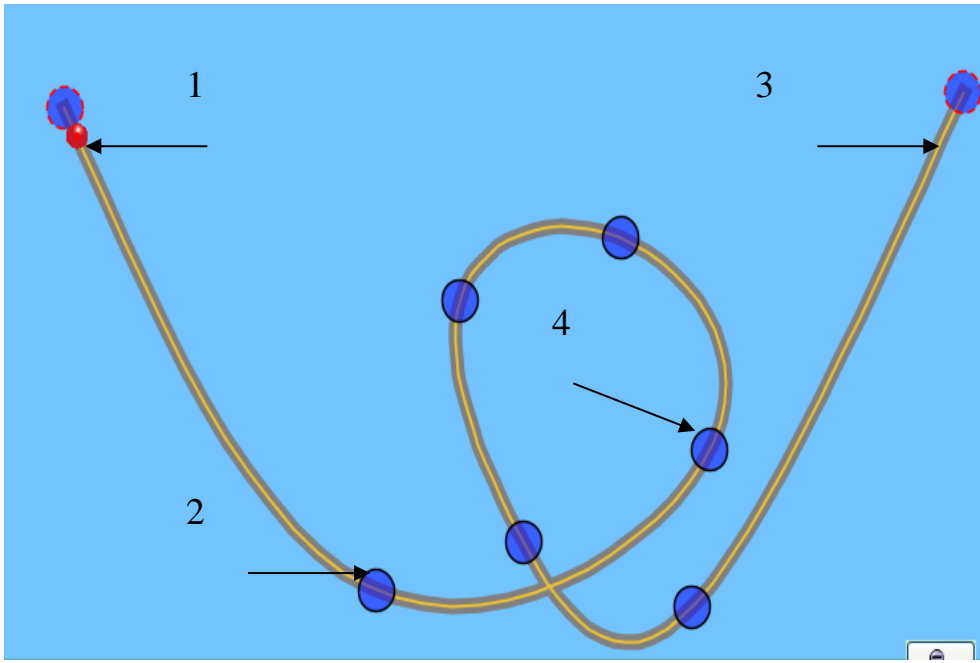

6. As the ball rolls from point 4, the KE bar gets taller. Which way is the ball rolling?

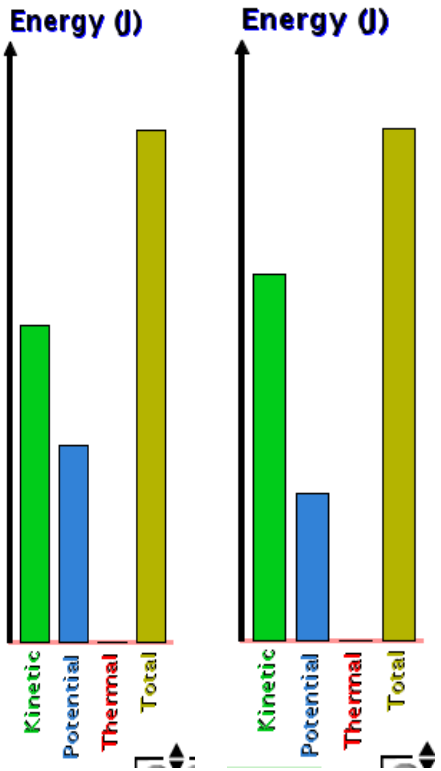

At 4 Next step

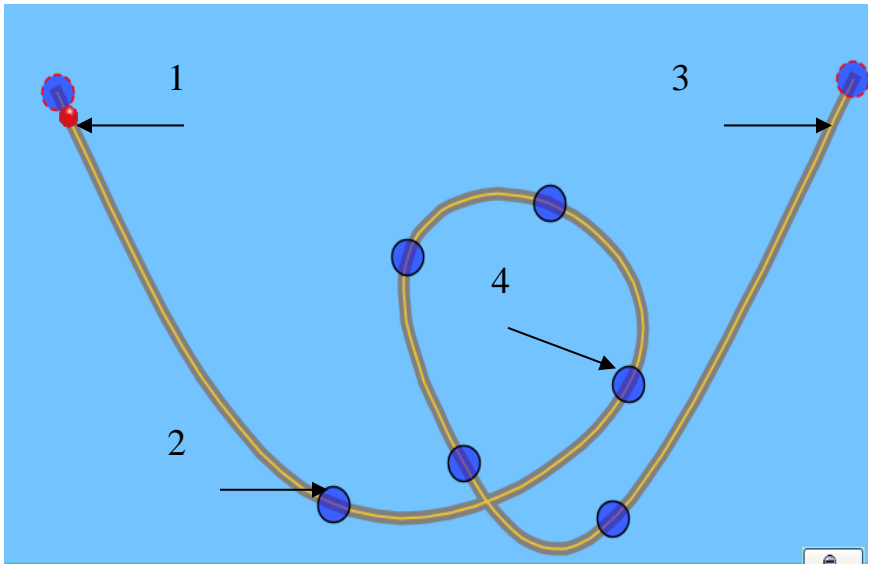

A. Up

B. Down

C. not enough info

7.

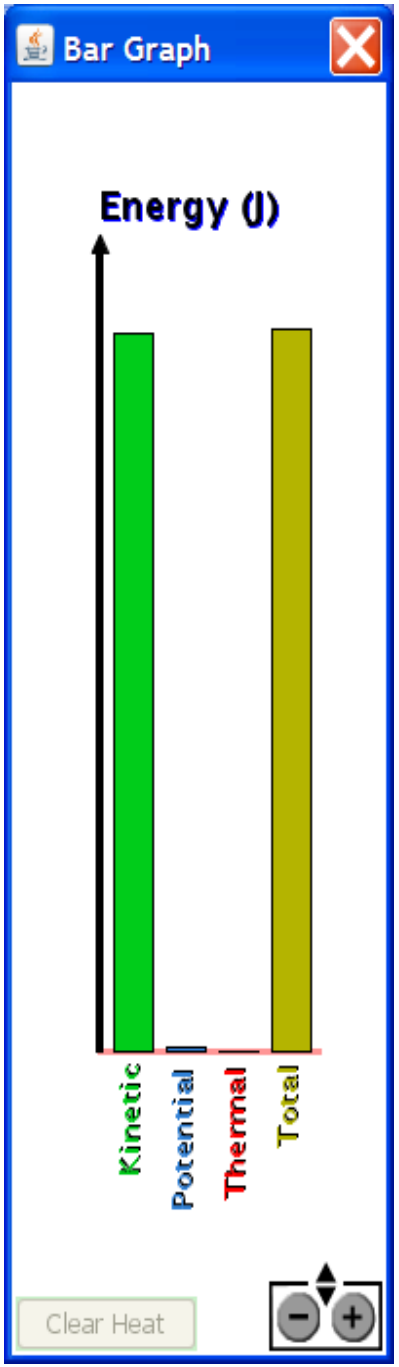

The Energy chart of a boy skating looks like this →

How would you describe his speed?

A. He is at his maximum speed

B. He is stopped

C. He is going his average speed

D. He is going slow

E. He is going fast

8.

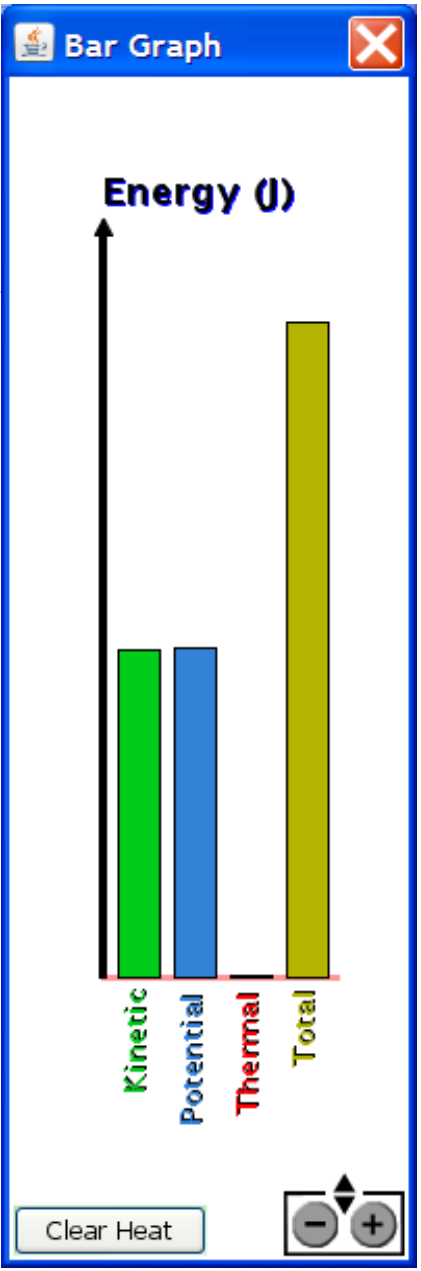

The Energy chart of a boy skating looks like this →

How would you describe his speed?

A. He is at his maximum speed

B. He is stopped

C. He is going his average speed

D. He is going slow

E. He is going fast

9.

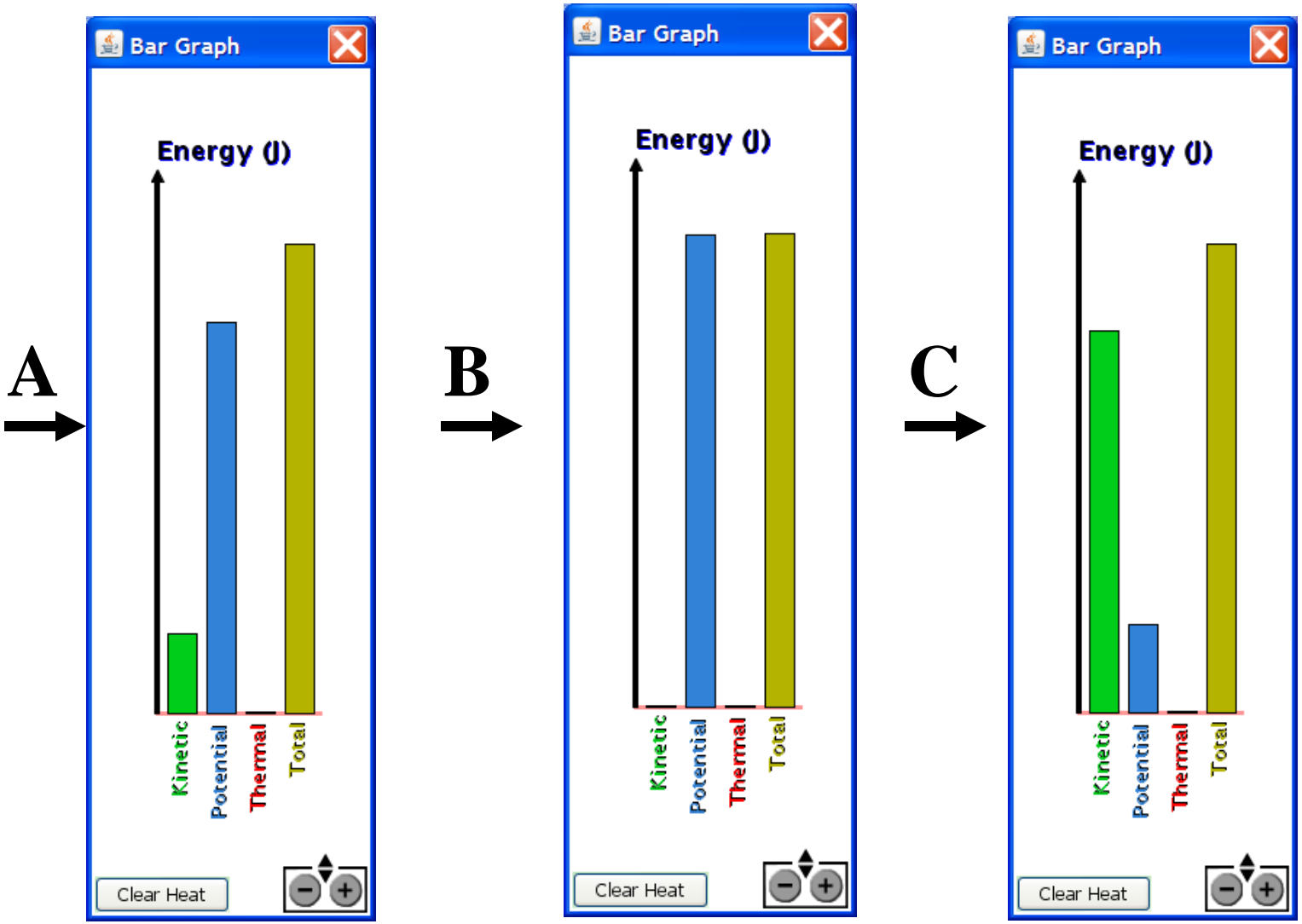

Select a letter for each: stopped, slow and fast

10.

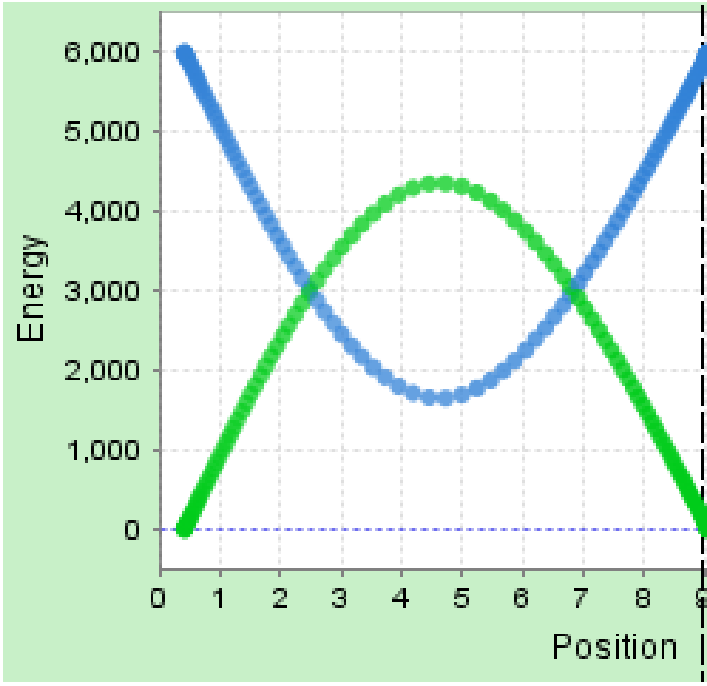

Sketch this energy position graph. Label where the 5 spots, A-E, could be

Energy vs Position

PE KE

A. He is going his maximum speed

B. He is stopped

C. He is going his average speed

D. He is going slow

E. He is going fast

Energy Skate Park 4

Learning Goals:

Students will be able to use **Energy-Time** graphs to… at a given time.

- Estimate a location for the Skater on a track.
- Calculate the speed or height of the Skater *Friction and frictionless.*
- Predict energy distribution for tracks with and without friction.

By Trish Loeblein updated July 2008

The Friction concepts are not addressed in these clicker questions. Some screen images are included, but it would be better to have the sim running. I have used tracks that are the default or under Track menu for easy reproduction.

1. What will the speed of the 75kg Skater be at 2 seconds?

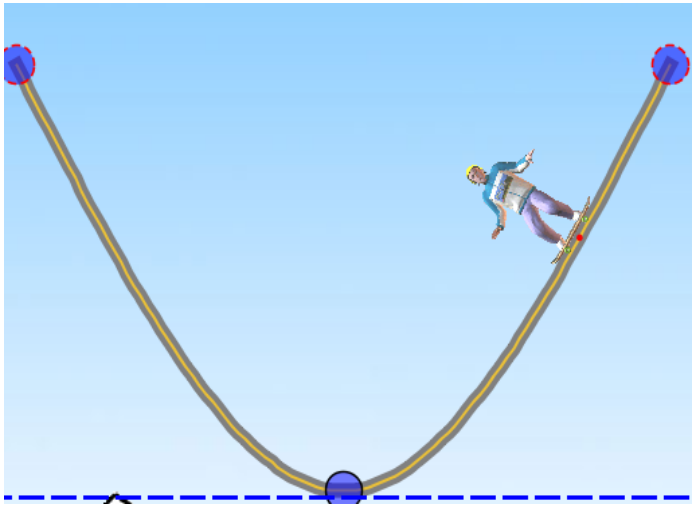

PE = 0 at dotted line

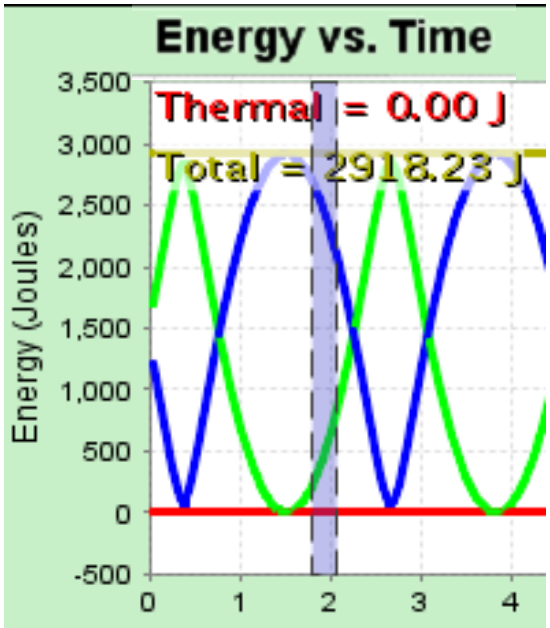

Total =2918 J

KE=509 J

PE=2408 J

A. 14m/s B. 8.8m/s C. 8.0m/s D. 3.7m/s

Comments for question 1: This is the default track with the PE line moved up to the track

KE= $1/2mv^2$

$509=1/2*75*v^2$

$$v = \sqrt{\frac{509*2}{75}} = 3.7m/s$$

14 is no sqrt

8 uses PE

8.8 uses Total E

2.

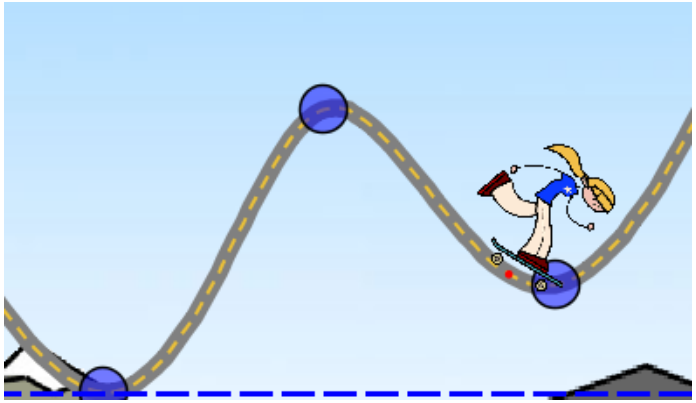

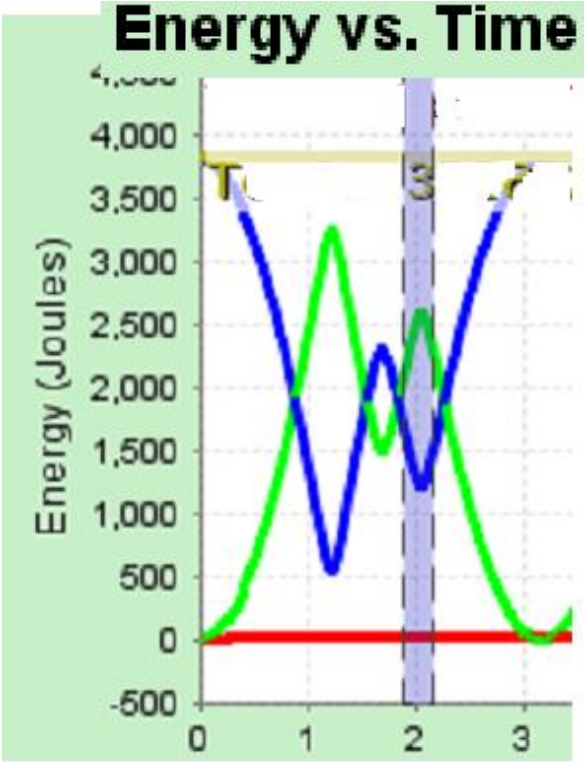

At what height is the 60kg Skater at 2 seconds?

Total =3829 J

KE=2429 J

PE=1365 J

A. 6.5m B. 4.2m C. 2.3m D. 1.9m

Comments for question 2: I used the Double well roller coaster track with the Skater changed to the girl and I moved the PE line to the bottom of the first well. Then I started from the “Return Skater” position.

Comments about #3. I would show the slide, have the students make a drawing and then show the options on the next slide.

$$h = \frac{PE}{mg} = \frac{1365}{60 * 9.81} = 2.3m$$

6.5 uses Total E, 4.2 uses KE, 1.9 uses mass of 75,

3.

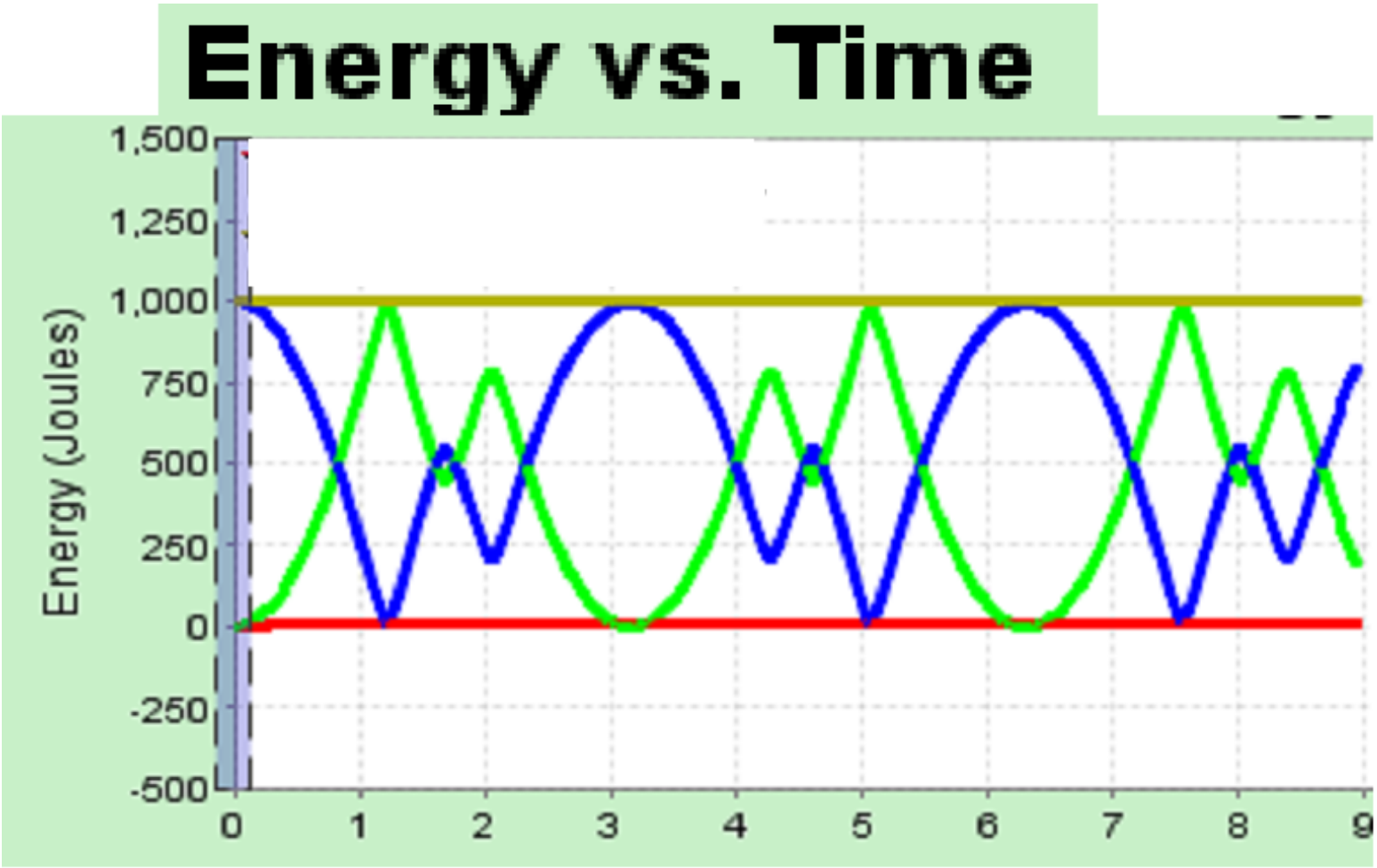

Draw what you think the energy graph look like at 10 seconds.

3.

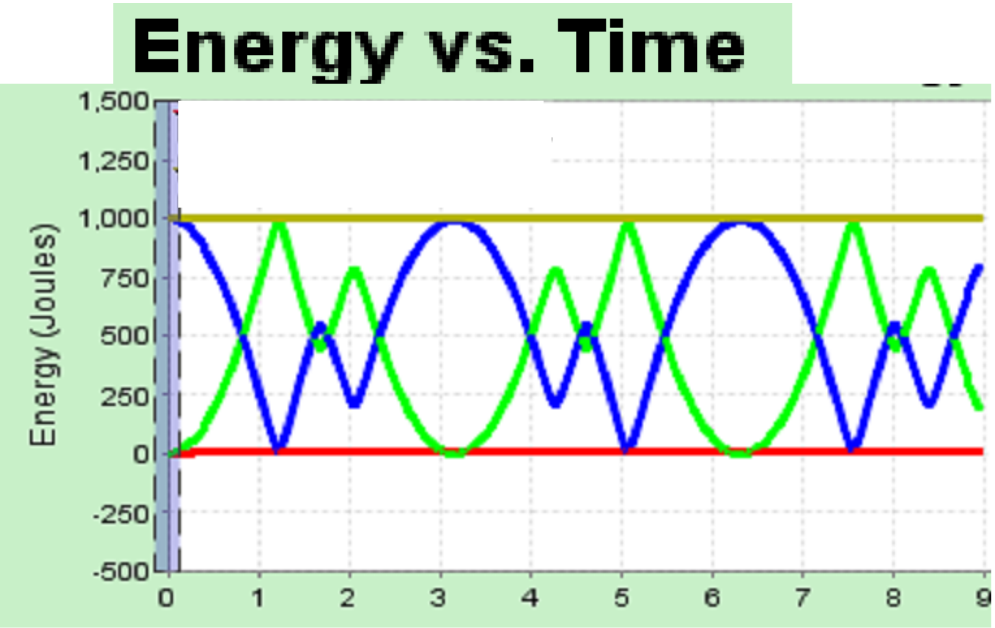

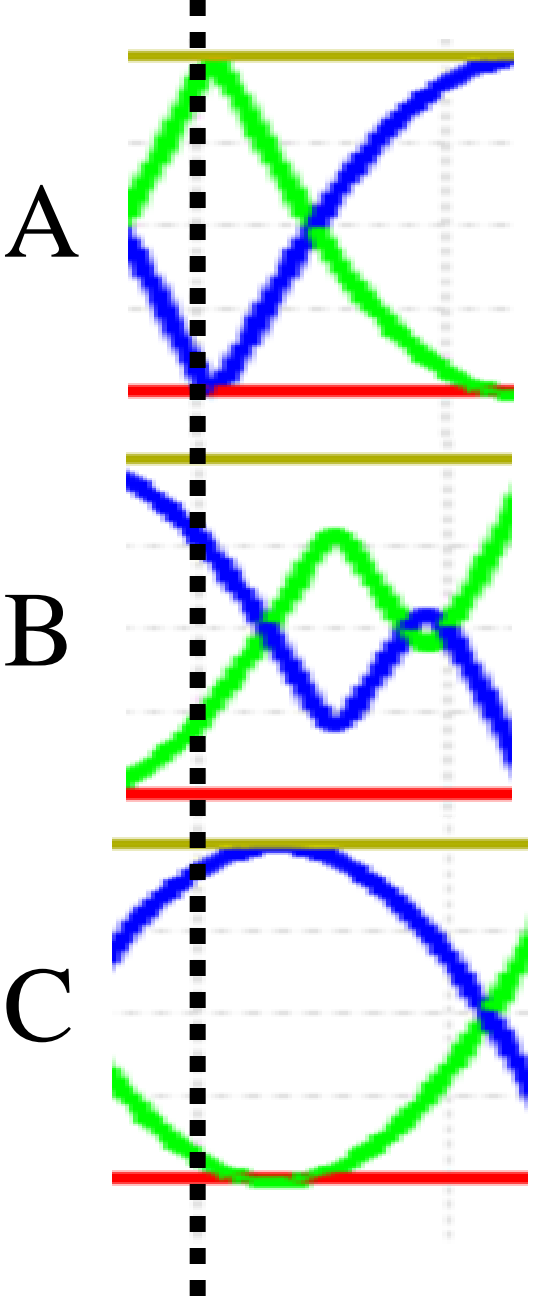

The energy graph at 10 s:

10

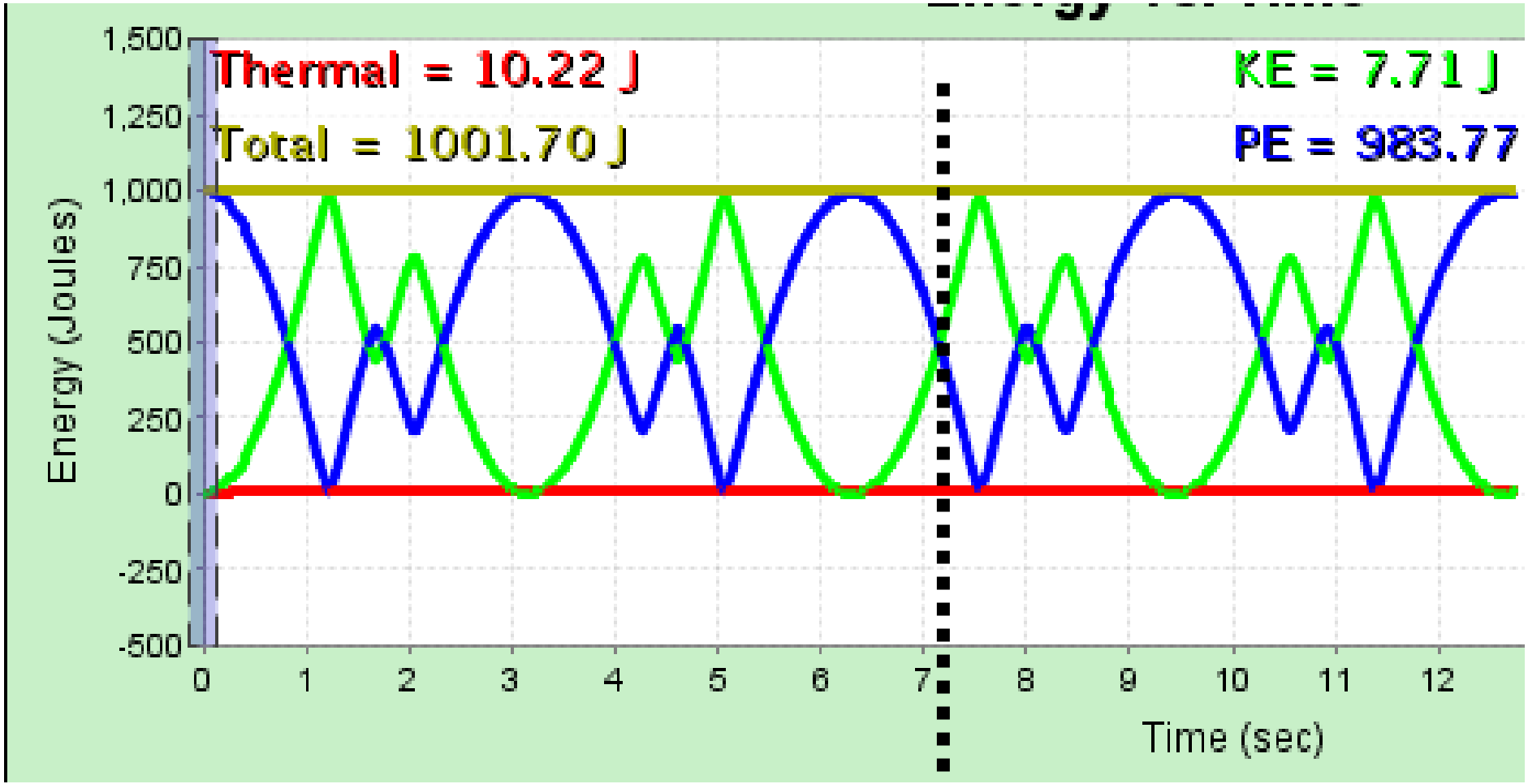

Comments and answer to 3: I used the double well roller coaster again with a ball at 18 kg for #3 and #4

4.

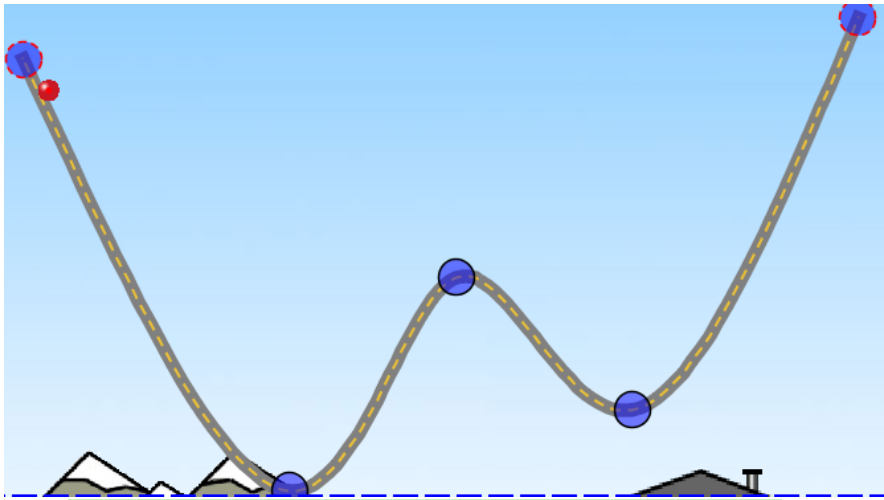

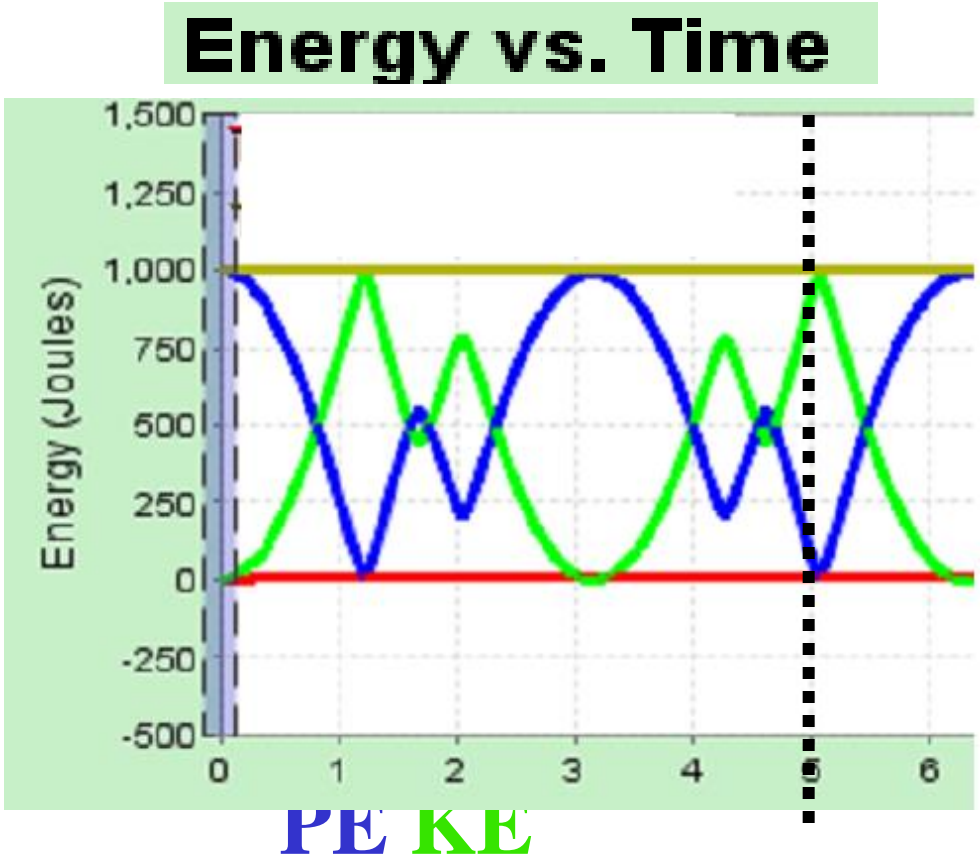

What might the ball be doing at 5 seconds?

A. Going left to right at the lower dip
B. Going right to left at the lower dip
C. Going left to right at the higher dip
D. Going right to left at the higher dip

Answer to 4

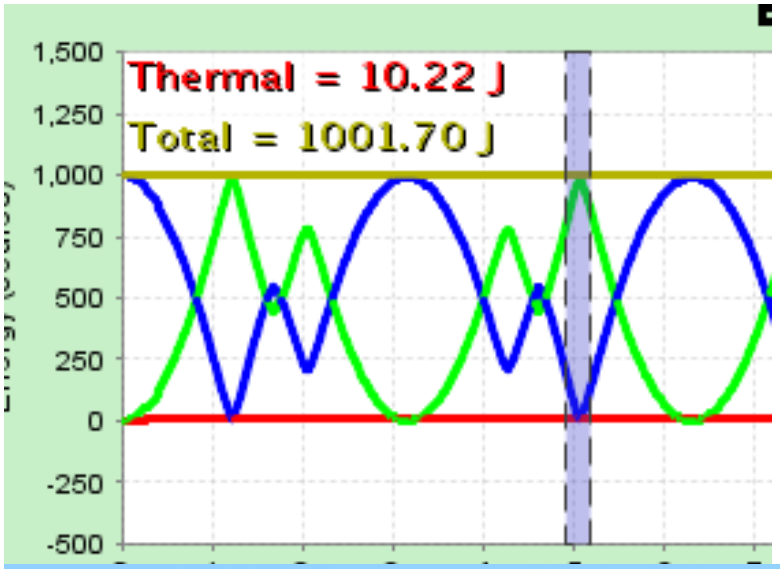

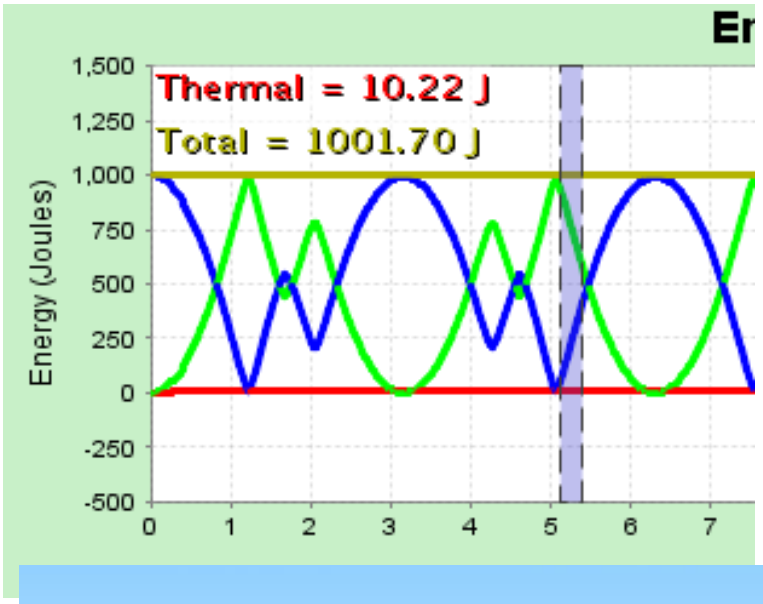

Thermal = 10.22 J
Total = 1001.70 J
1,500
1,250
1,000
750
500
250
0
-250
-500

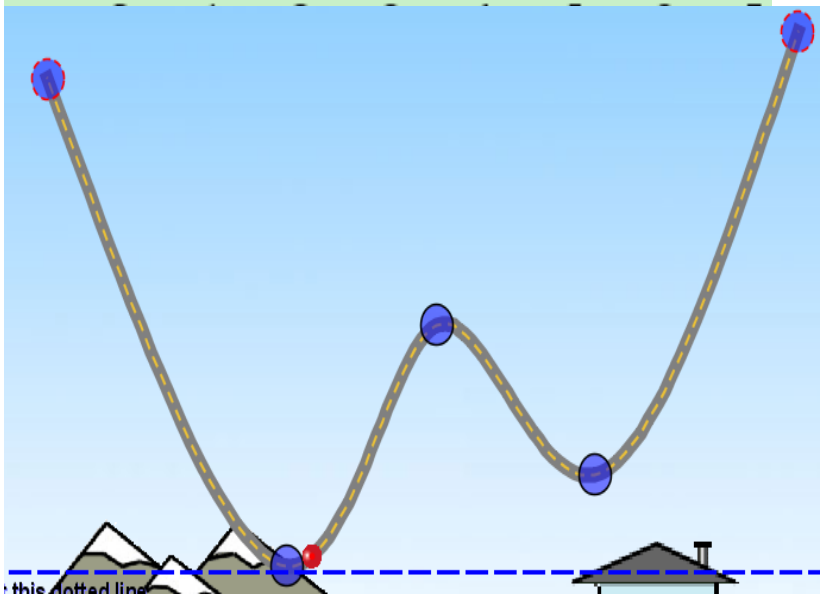

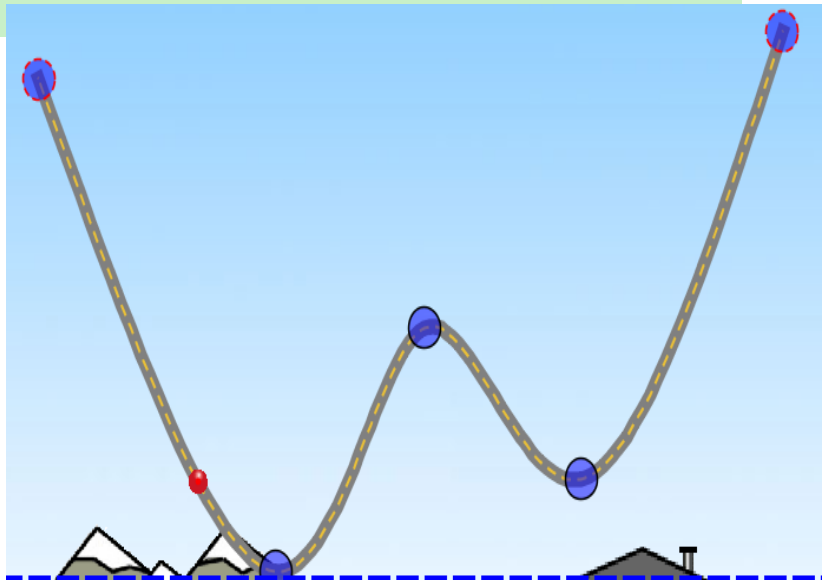

Thermal = 10.22 J
Total = 1001.70 J
Energy (Joules)
1,500
1,250
1,000
750
500
250
0
-250
-500
0
1
2
3
4
5
6
7

Projectile Motion Activity

Trish Loeblein

June 08

Download the lesson plan and student directions for the lab HERE

There are some screen shots included to illustrate answers, but it would be better to use the simulation during discussion.

phet.colorado.edu

Learning Goals

- Predict how varying initial conditions effect a projectile path

These are part of the lesson, but not addressed in the clicker questions:

- Use reasoning to explain the predictions.
- Explain projectile motion terms in their own words.
- Describe why using the simulation is a good method for studying projectiles.

1.

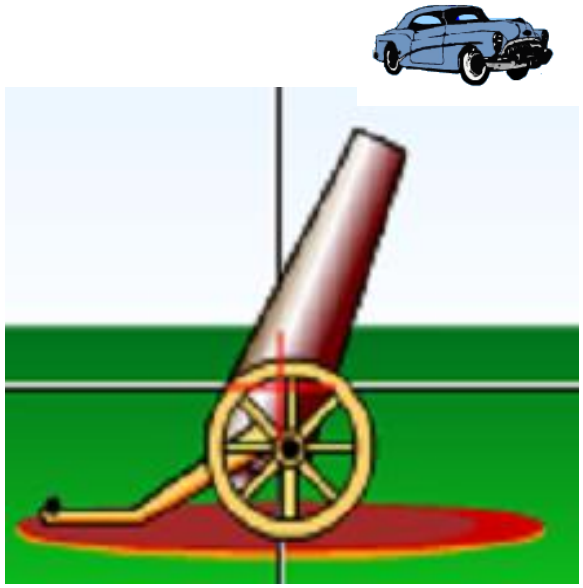

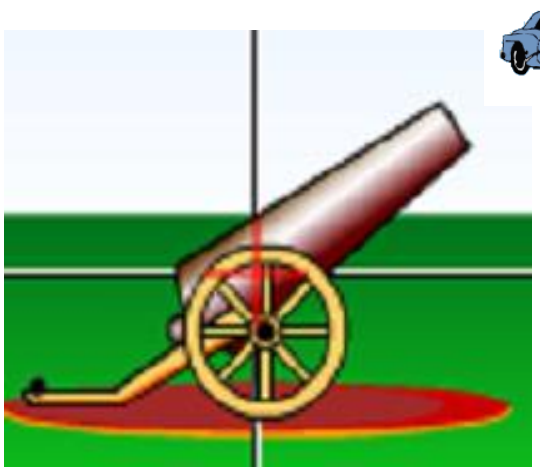

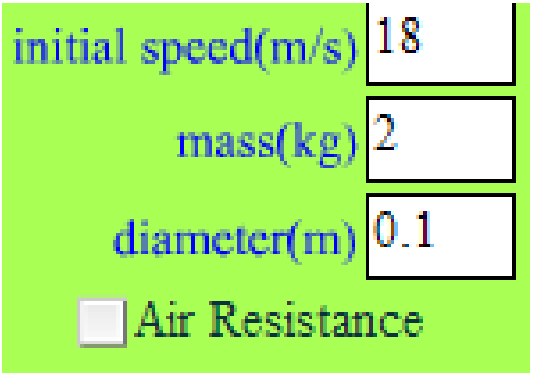

Which car will go farther?

A

B

C They will go the same distance

2.

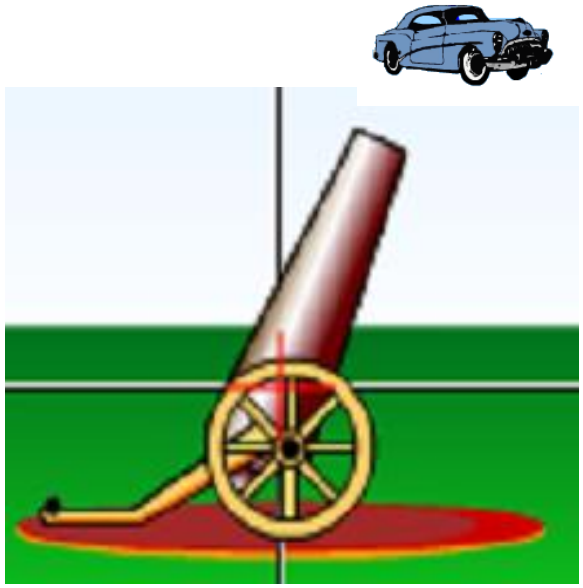

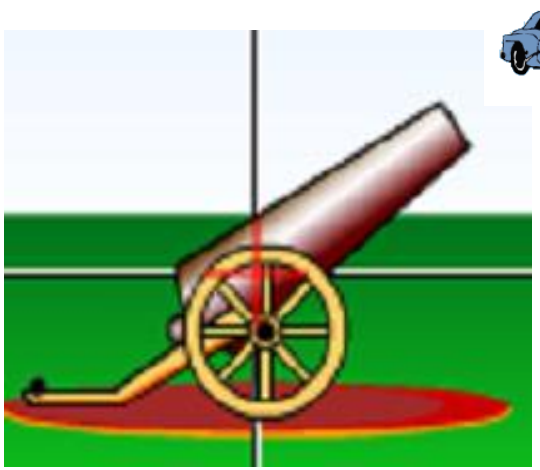

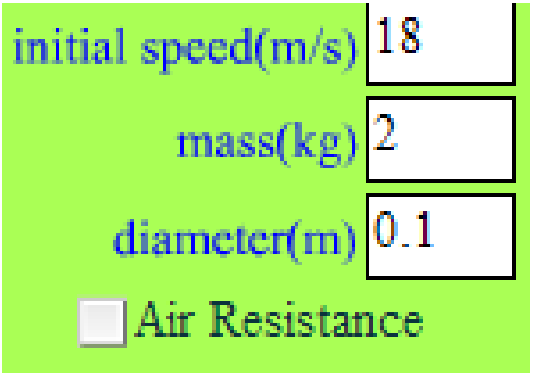

Which will be in the air longer?

A

B

C same time in air

3.

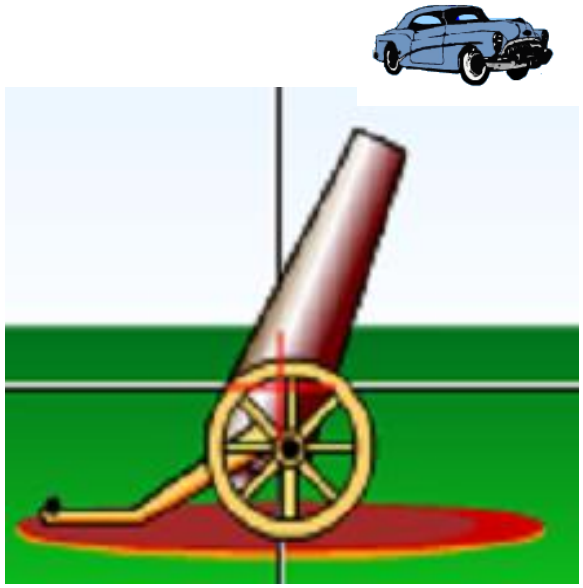

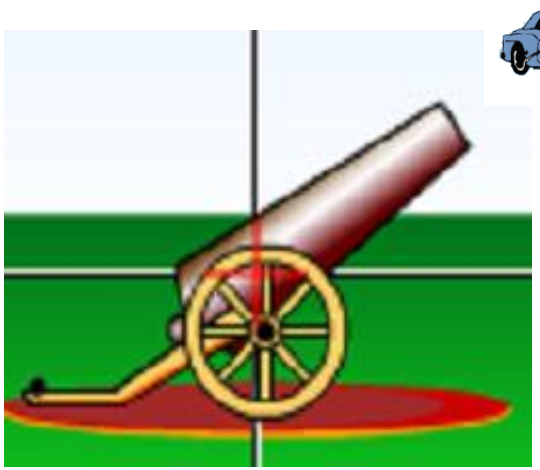

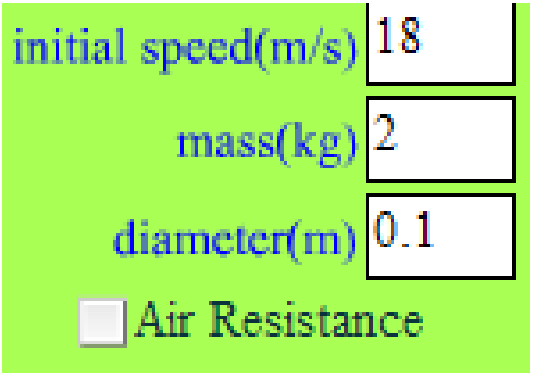

Which car will go higher?

A

B

C They will go the same height

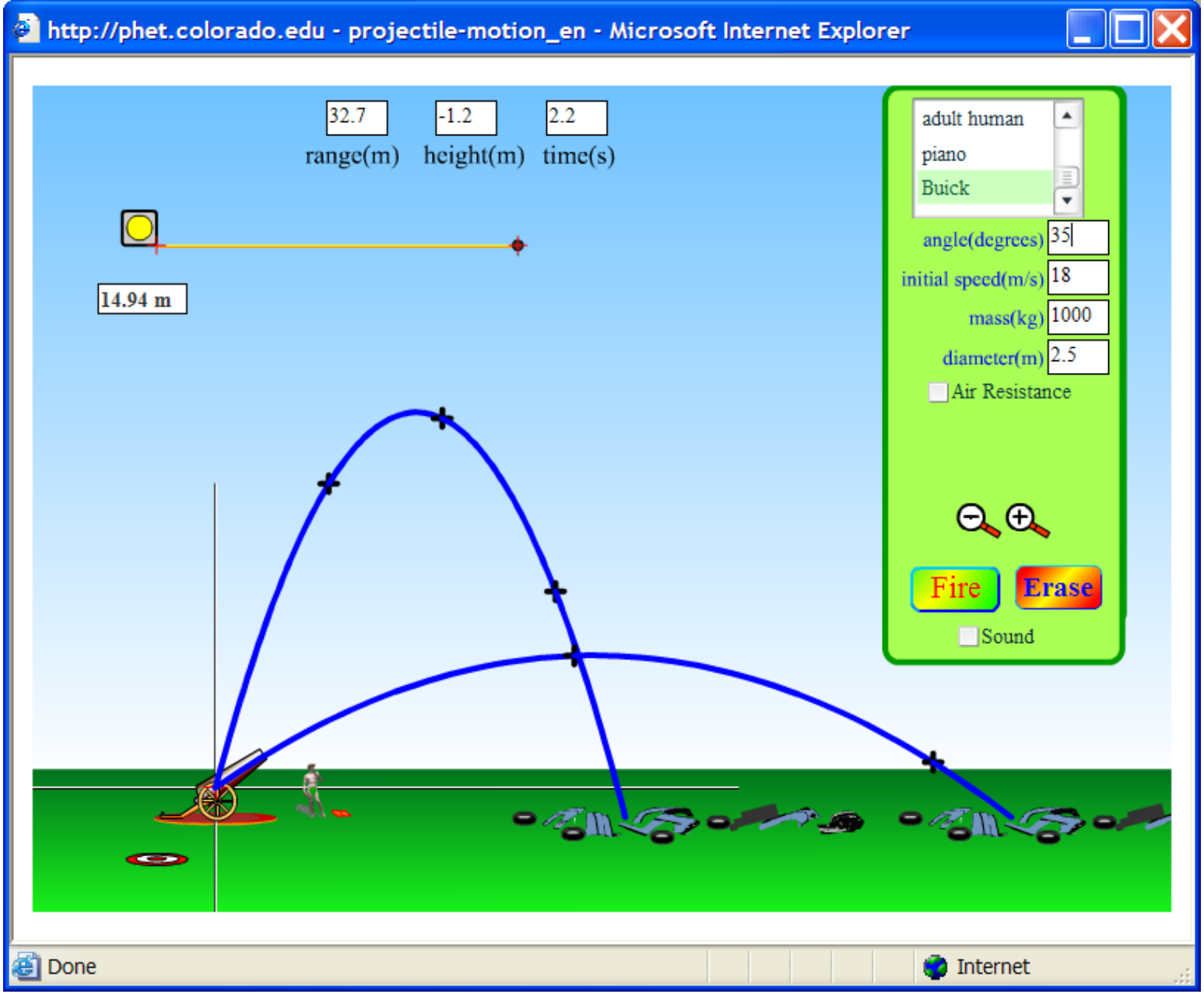

Time for 75 degrees 3.6 s, 35 degrees 2.2

4.

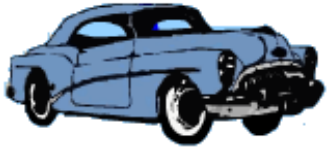

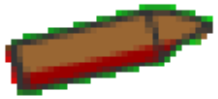

Which will go farther?

Buick

angle(degrees) 75

initial speed(m/s) 18

mass(kg) 1000

diameter(m) 2.5

Air Resistance

tankshell

angle(degrees) 75

initial speed(m/s) 18

mass(kg) 150

diameter(m) 0.15

Air Resistance

A

B

C They will go same distance

5.

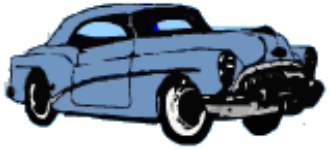

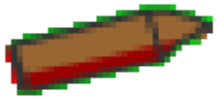

Which will go farther?

Buick

angle(degrees)	75
initial speed(m/s)	18
mass(kg)	1000
diameter(m)	2.5

√ Air Resistance

tankshell

angle(degrees)	75
initial speed(m/s)	18
mass(kg)	150
diameter(m)	0.15

√ Air Resistance

A

B

C They will go same distance

6.

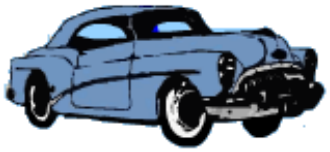

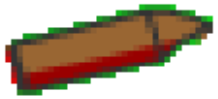

Which will go higher?

Buick

angle(degrees) 75

initial speed(m/s) 18

mass(kg) 1000

diameter(m) 2.5

√ Air Resistance

tankshell

angle(degrees) 75

initial speed(m/s) 18

mass(kg) 150

diameter(m) 0.15

√ Air Resistance

A

B

C They will go same height

7.

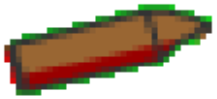

Which will go farther?

tankshell

angle(degrees)	75
initial speed(m/s)	18
mass(kg)	150
diameter(m)	0.15

√ Air Resistance

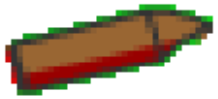

tankshell

angle(degrees)	75
initial speed(m/s)	18
mass(kg)	150
diameter(m)	10

√ Air Resistance

A

B

C They will go same distance

Results 4-7 Small vs large object
Red paths have air resistance

Without air resistance no difference

Shell drag .05

Buick drag 1.3

Shell

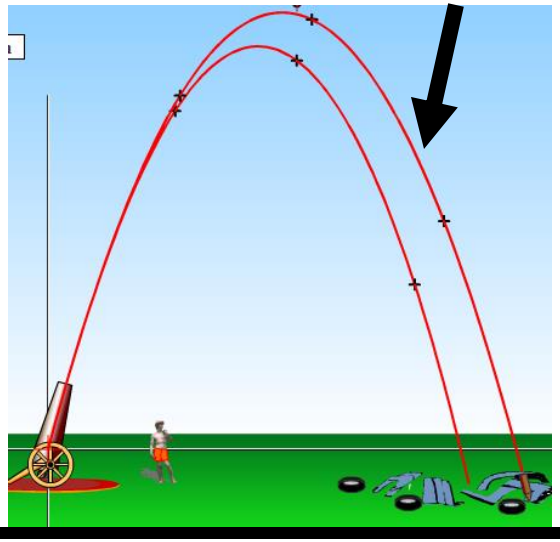

Buick shown

(Shell has identical paths)

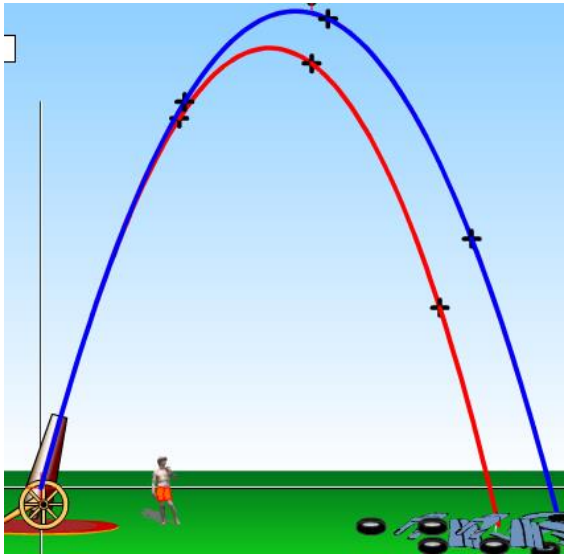

Small Shell

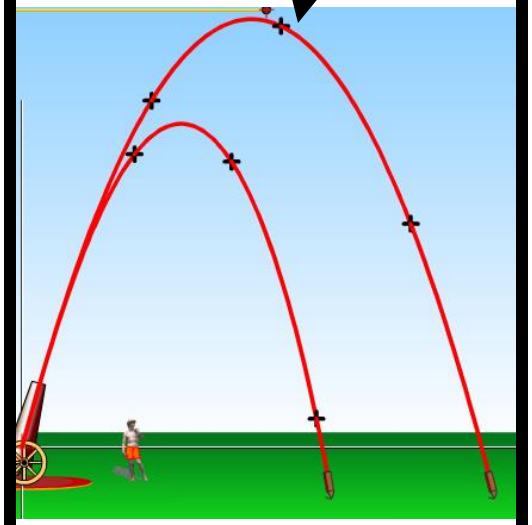

Sound Activity

I used questions 1-8 with the sound activity and the rest on the next day.

Learning Goals: Students will be able to

- **Explain how different sounds are modeled, described, and produced.**

Design ways to determine the speed, frequency, period and wavelength of a sound wave model.

1.

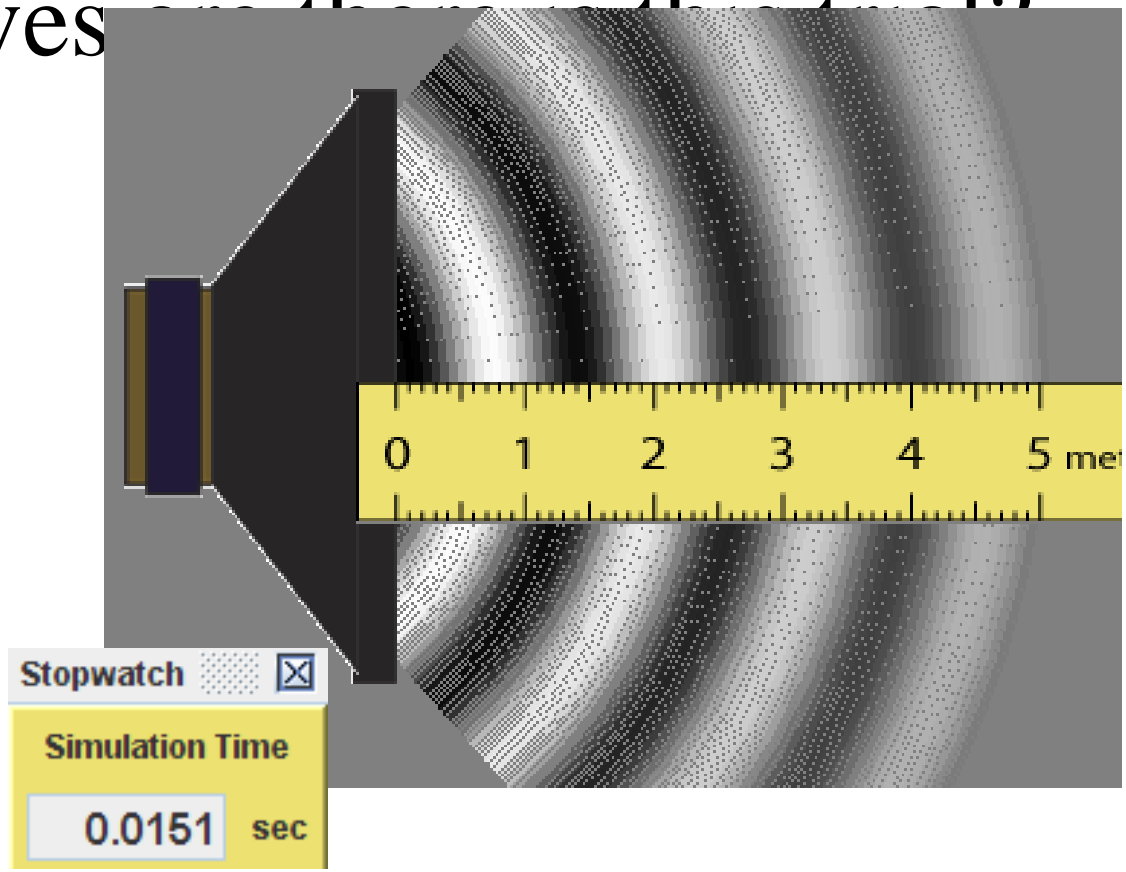

A student started the speaker by clicking on the stopwatch. How many sound waves are there in this trial?

A. 3

B. 5

C. 4

D. 8

2.

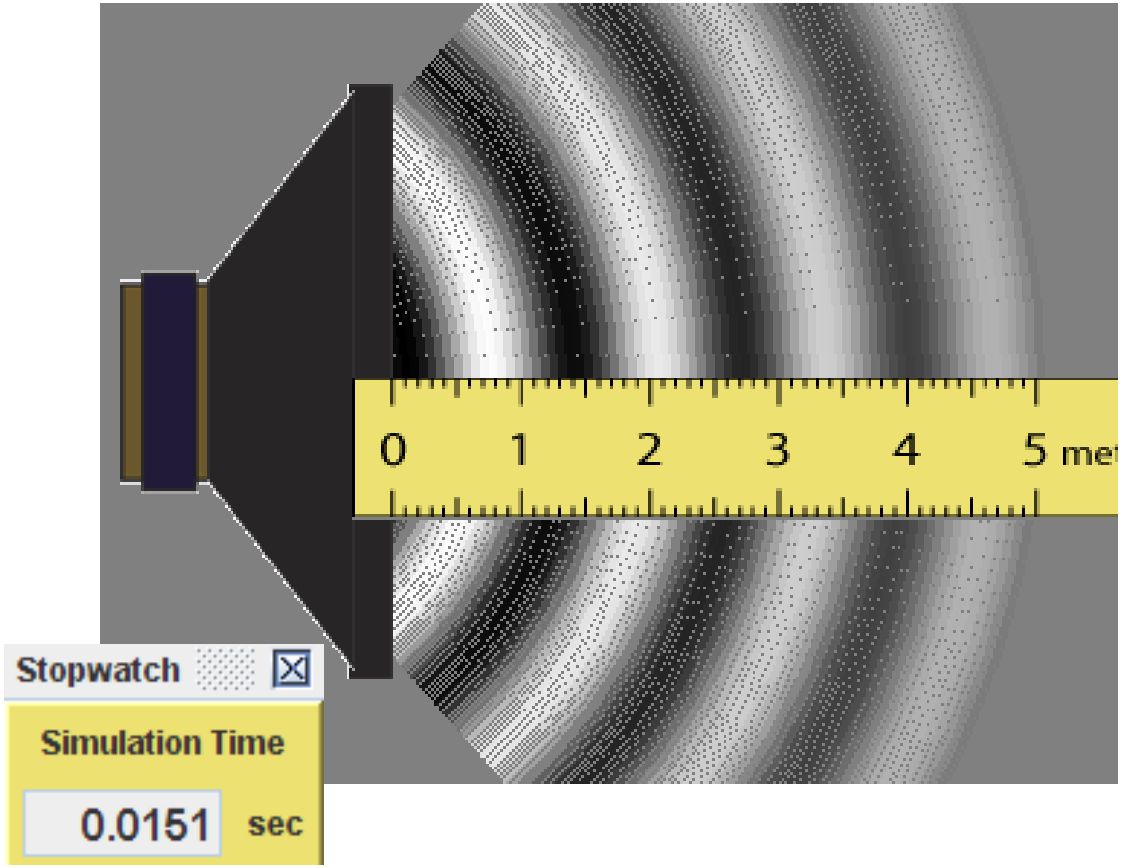

What is the speed of the sound waves shown here?

A. 300 m/s

B. 330 m/s

C. 0.0030 m/s

D. 66 m/s

3.

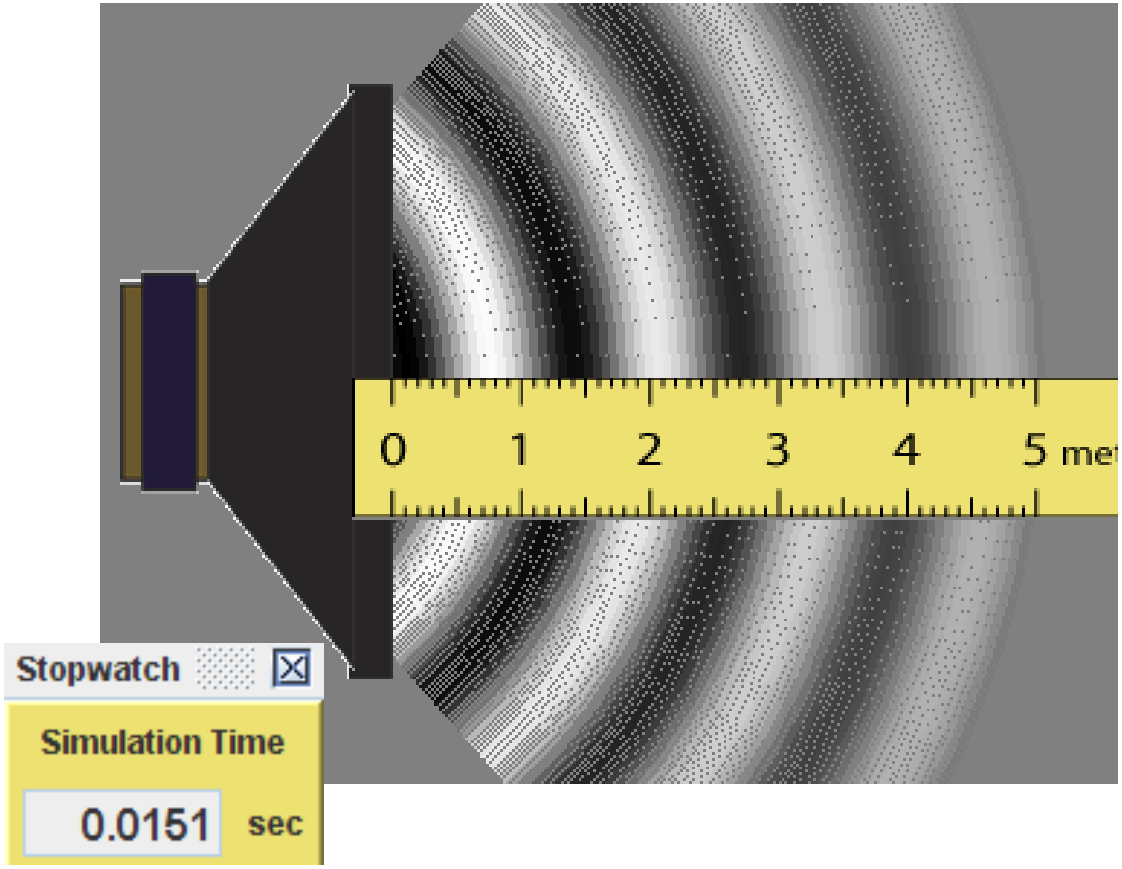

What is the frequency of the sound waves shown here?

A. 0.0037 hz

B. 66 hz

C. 260 hz

D. 300 hz

E. 330 hz

4. What is the period of the sound waves shown here?

A. 0.0151 s

B. 0.0037 s

C. 260 s

D. 300 s

E. 330 s

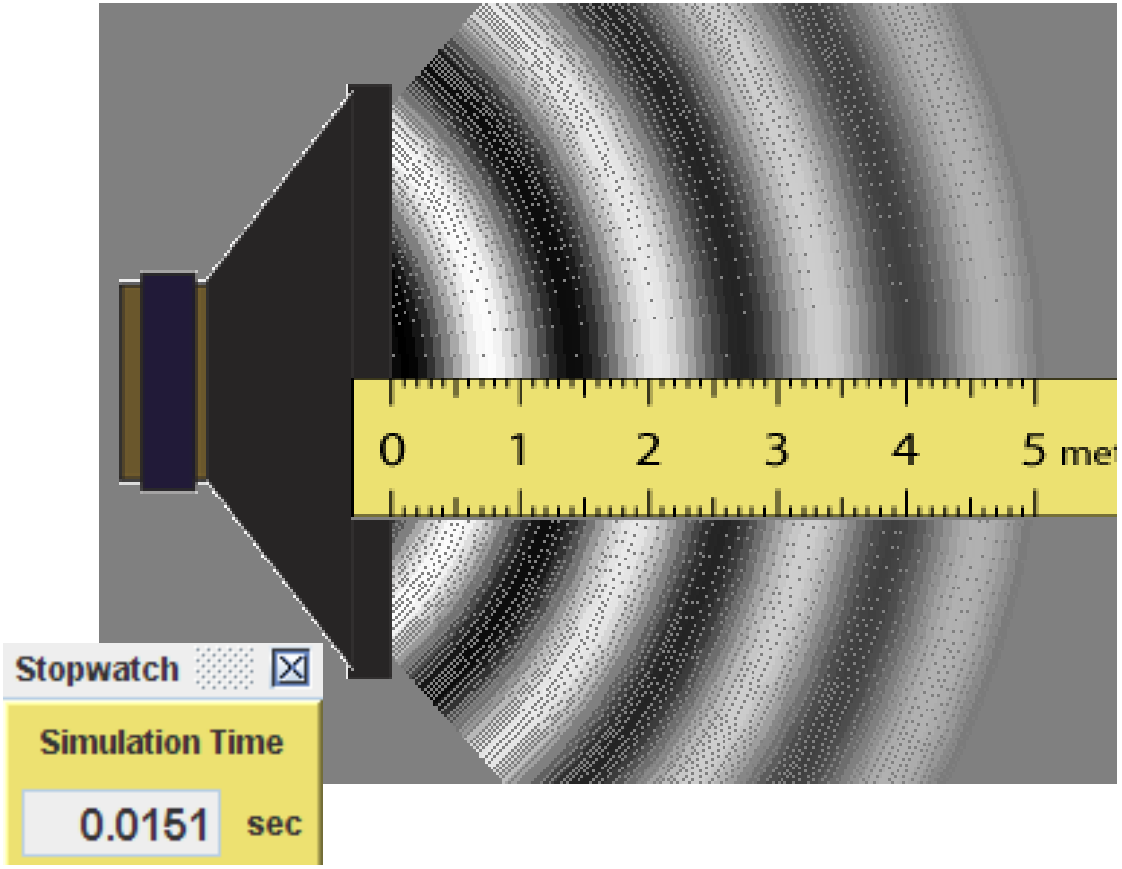

5. What is the wavelength of the sound waves shown here?

A. 5 m

B. 1.3 m

C. 1 m

D. 0.71 m

E. 300 m

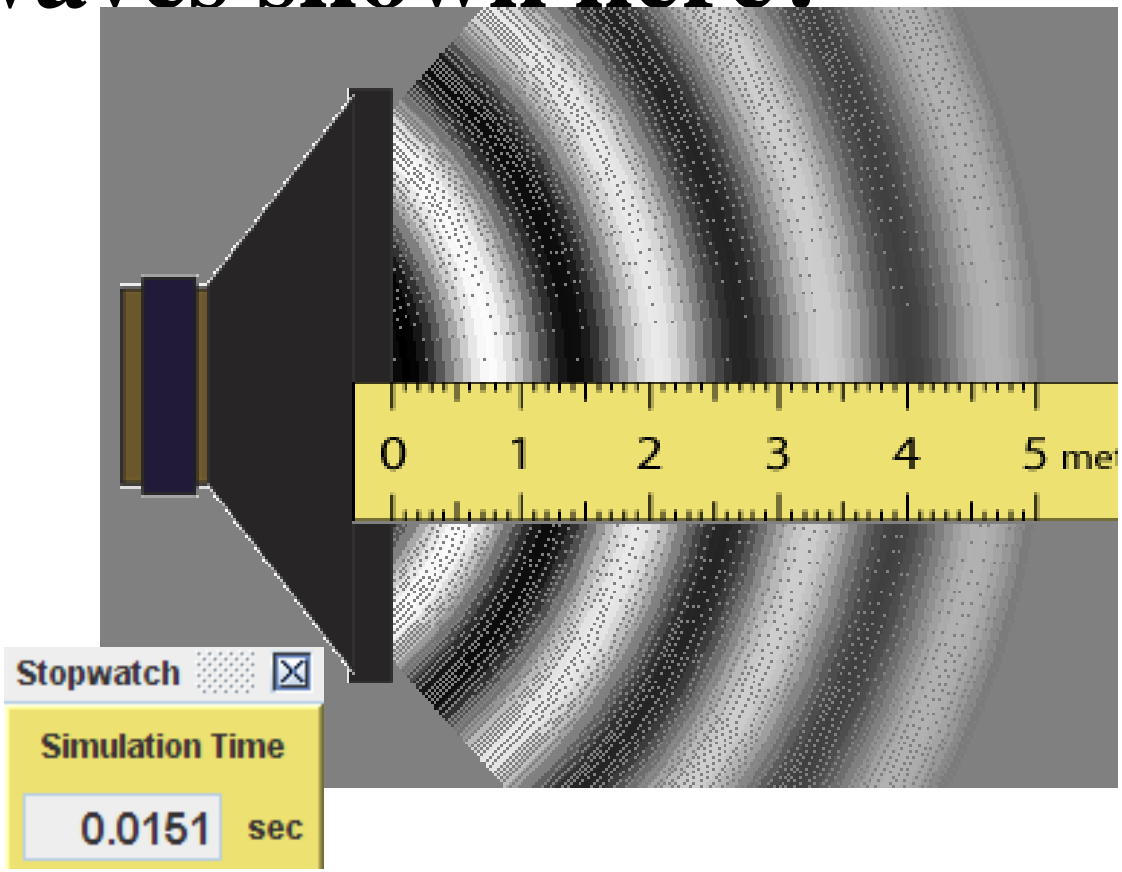

6.

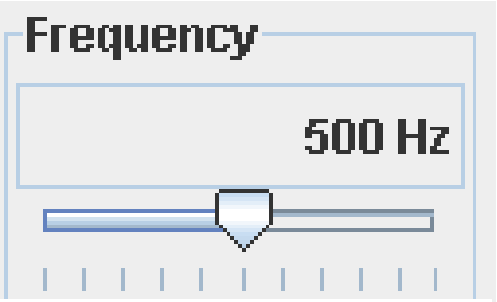

If your lab partner moved the frequency slider to the left so that it changed from 500 to 250 the period would be

A. twice as big
B. 1/2 as big
C. Stays the same
D. 1/4 times as big
E. Not enough information to decide

7.

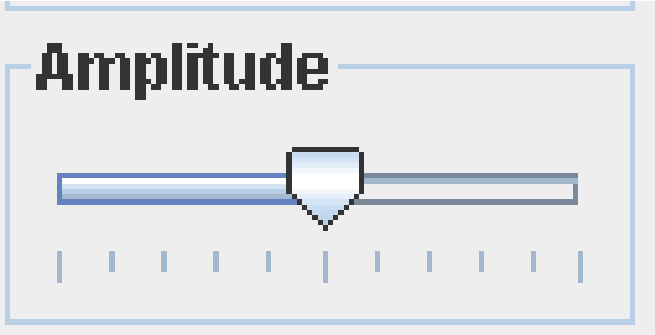

If you moved the slider to the far right, doubling the amplitude, the period would be…

A. twice as big
B. 1/2 as big
C. Stays the same
D. 1/4 times as big
E. Not enough information to decide

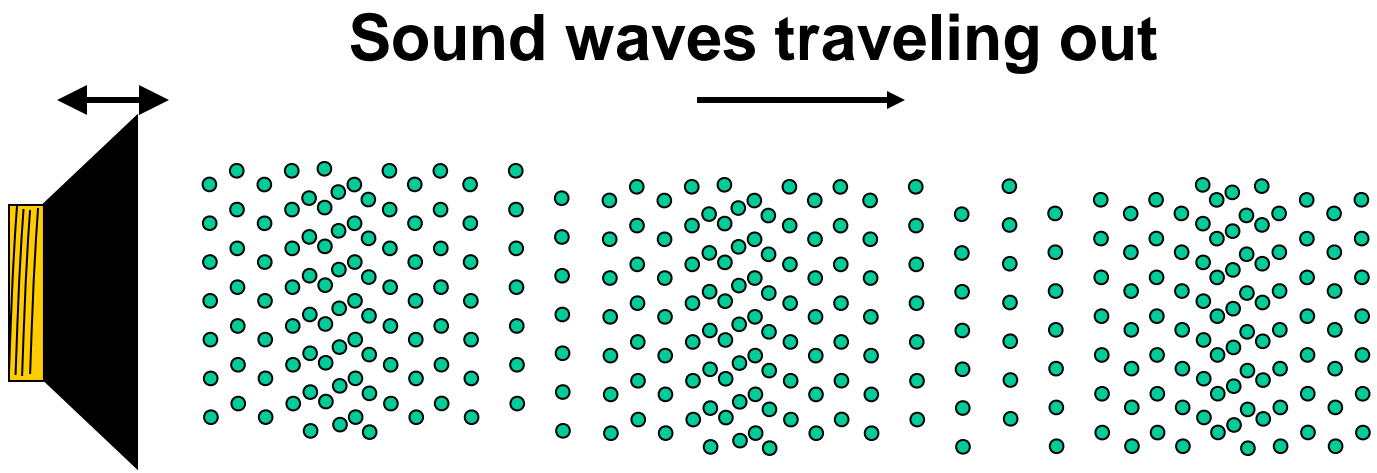

8. If the speaker vibrates back and forth at 200 Hz how much time passes between each time it produces a maximum in pressure?

a. 0.2 seconds
b. 0.200 seconds
c. 0.005 seconds
d. 0.02 seconds
e. 0.05 seconds

9.

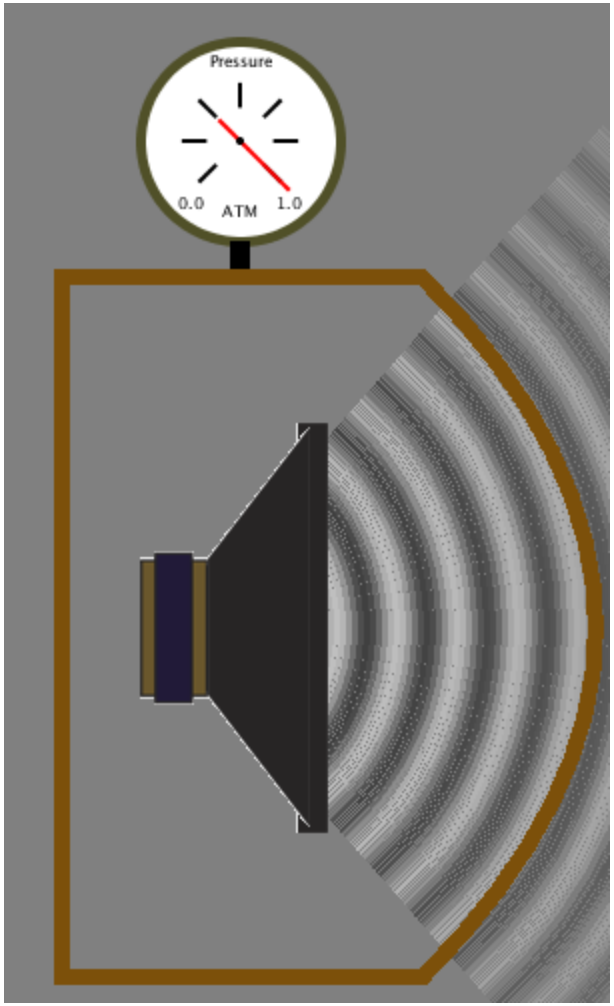

A speaker is playing a constant note. What happens to the sound when you

1) put a solid, thick glass jar over it and
2) pump the air out from the jar.

A) 1 => hardly any difference
2 => hardly any difference

B) 1=> hardly any difference
2 => much quieter

C) 1=> noticeably quieter
2 => hardly any MORE quiet

D) 1=> noticeably quieter
2=> much quieter still (near silence)

E) None of these/something else/??

Adapted From Pollock at CU 1240 course at University of Colorado

10.

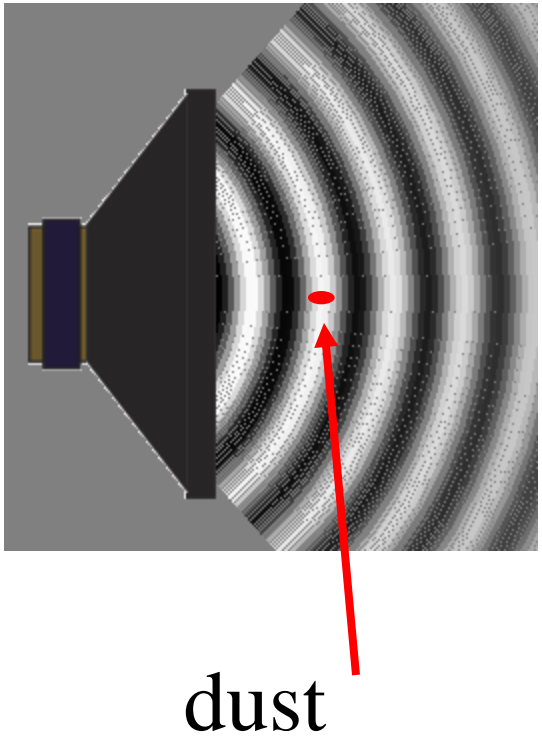

If you could put a dust particle in front of the speaker. Which choice below shows the *motion* of the dust particle?

A) ↕ (up and down)

B) → (steadily to the right)

C) ↔ (left and right)

D) (no motion)

E) 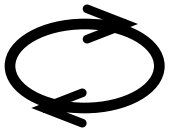 (circular path)

11.

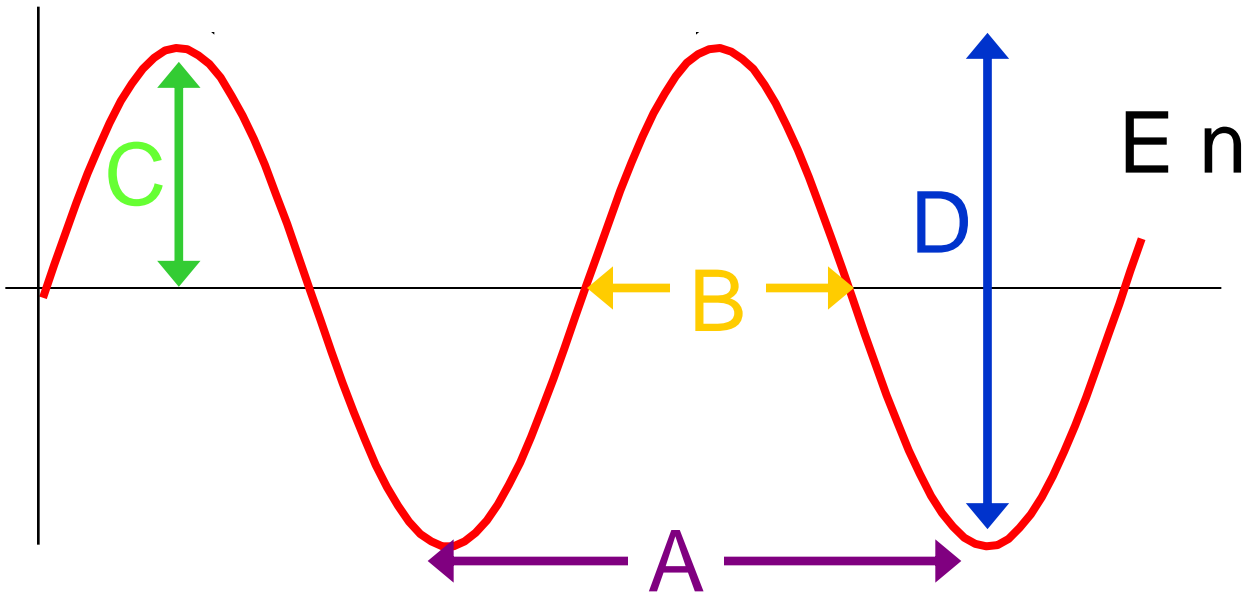

The picture shows "displacement as a function of location along a string"

What is the wavelength ("λ")?

E none of these

Remember X axis is **position** not time

12.

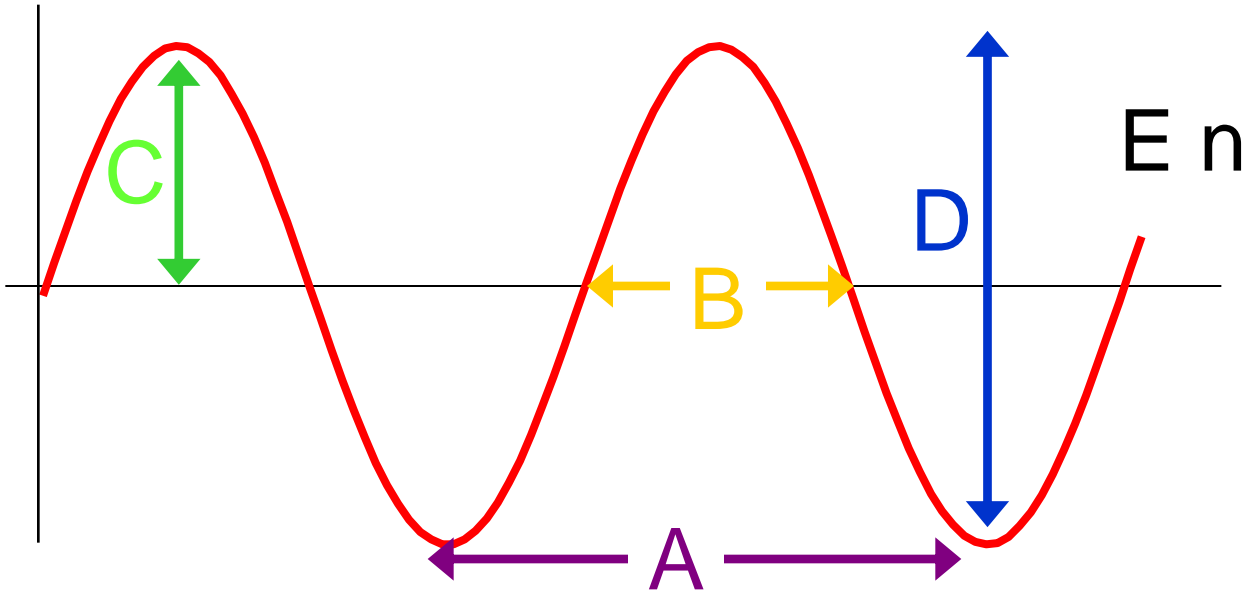

The picture shows "displacement as a function of location along a string"

What is the amplitude?

E none of these

Remember X axis is **position** not time

13.

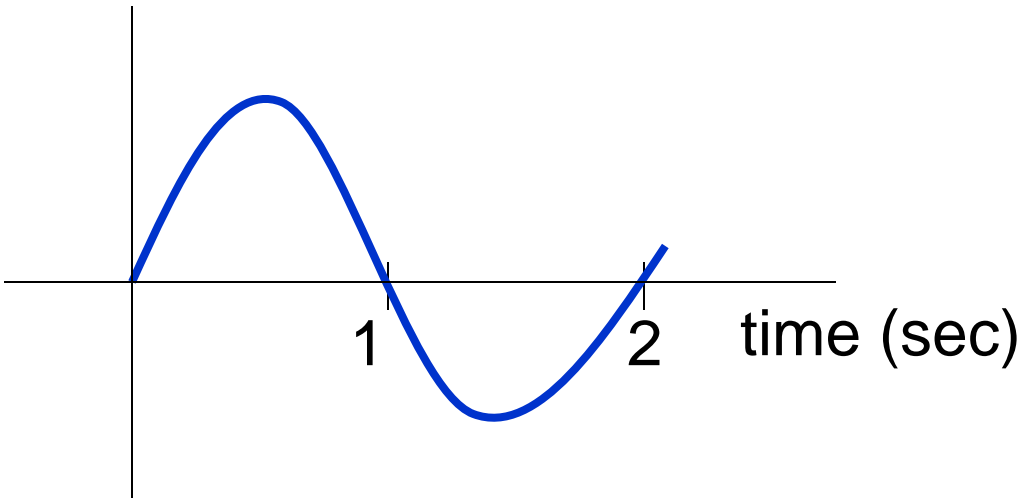

Looking at the following waveform, what is the period? assume it repeats itself over and over

A.1 sec
B. 2 sec
C. 1 m/s
D. 2 m/s
E.Not enough information

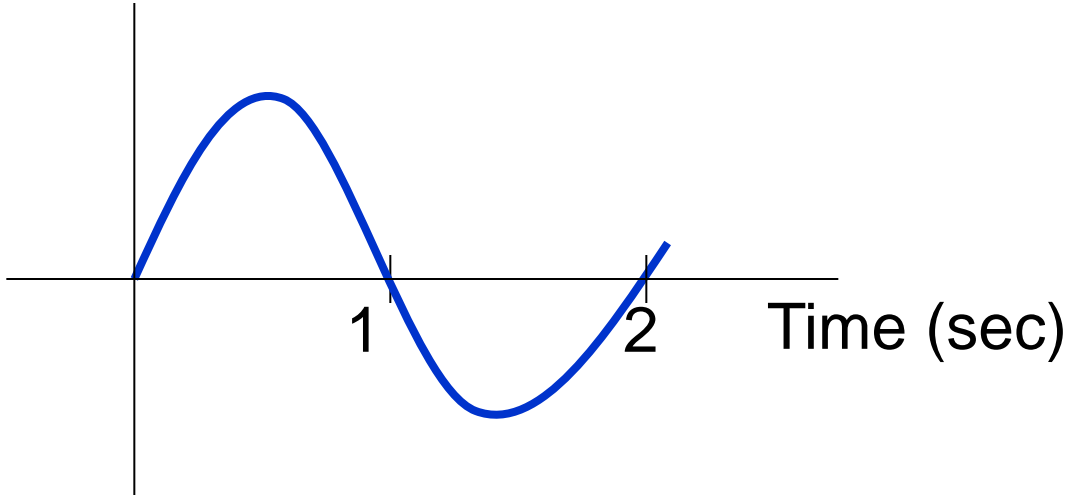

14 Looking at that same wave, what is its speed?

A. 1/2 m/s
B. 2 m/s
C. 5 m/s
D. 20 m/s
E. Not enough information

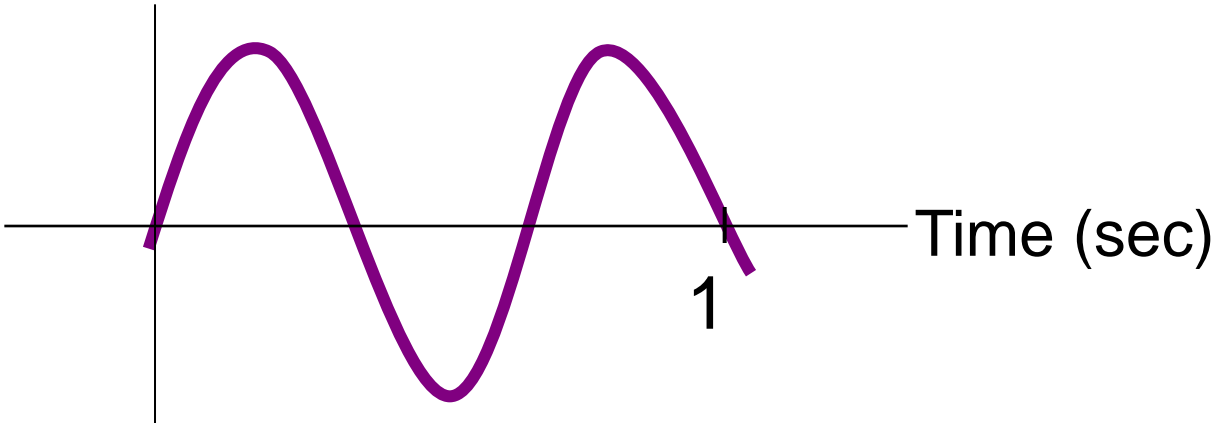

15 The wavelength, λ, is 10 m. What is the speed of this wave?

A) 1 m/s
B) just under 7 m/s
C) 10 m/s
D) 15 m/s
E) None of the above/not enough info/not sure

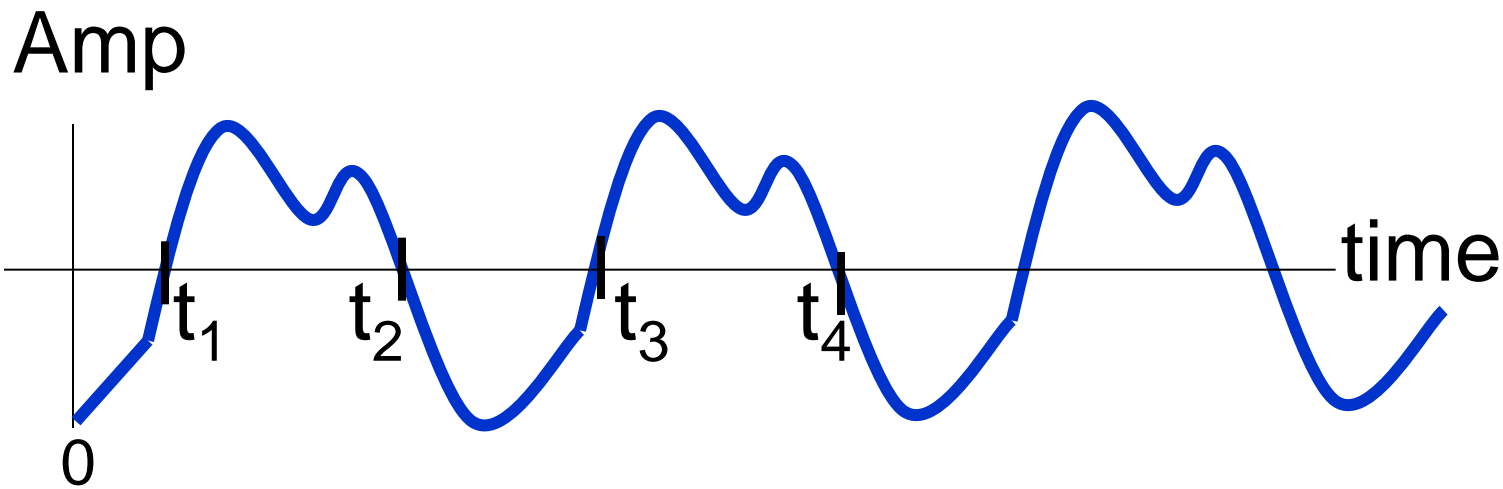

16 What is the period of this wave?

a) t_1

b) t_2

c) t_2-t_1

d) t_3-t_1

e) None of the above

17 Which one of the following is most likely to be *impossible*?

A. Transverse waves in a gas
B. Longitudinal waves in a gas
C. Transverse waves in a solid
D. Longitudinal waves in a solid
E. They all seem perfectly possible

18. To increase the volume of a tone at 400 Hz heard by the listener, the speaker must oscillate back and forth more times each second than it does to produce the tone with lower volume.

A. True B. False

The Moving Man Activity

Trish Loeblein phet.colorado.edu

Learning goals: Students will be able to accurately interpret and draw position, velocity and acceleration graphs for common situations and explain their reasoning.

1.

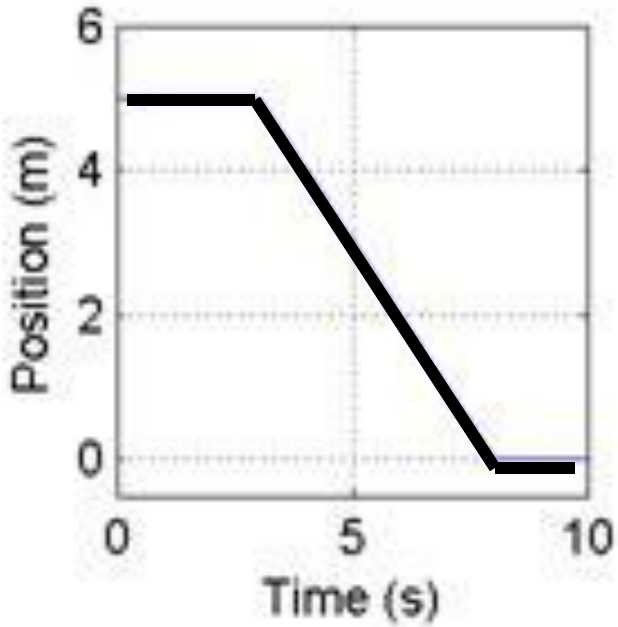

Below is a graph of a balls motion. Which of the following gives the best interpretation of the ball's motion?

a. The ball moves along a flat surface. Then it moves forward down a hill, and then finally stops.

b. The ball doesn’t move at first. Then it moves forward down a hill and finally stops.

c. The ball is moving at constant velocity. Then it slows down and stops.

d. The ball doesn’t move at first. Then it moves backwards and then finally stops.

e. The ball moves along a flat area, moves backwards down a hill and then it keeps moving.

2. Draw a ***velocity-time*** graph would best depict the following scenario?

A man starts at the origin, walks back slowly and steadily for 6 seconds. Then he stands still for 6 seconds, then walks forward steadily about twice as fast for 6 seconds.

2 Which velocity time graph best depicts the scenario?

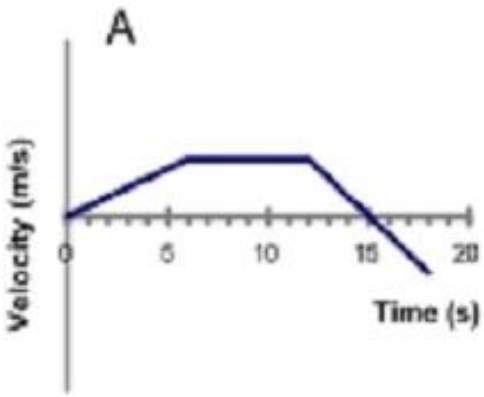

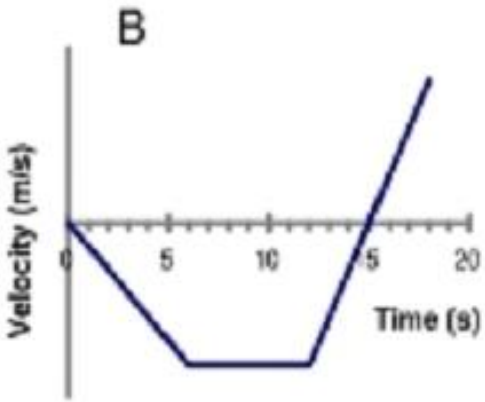

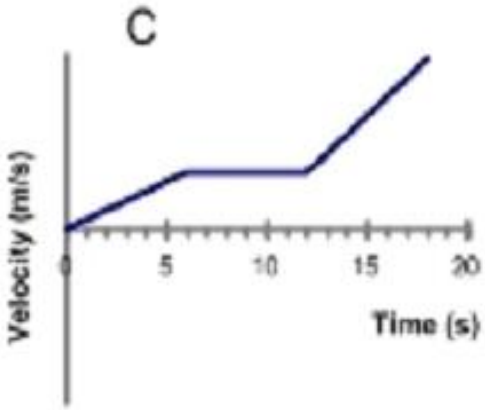

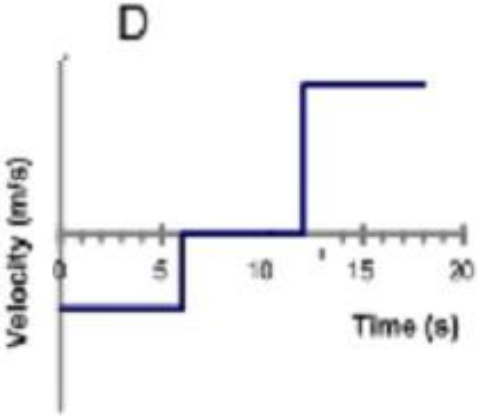

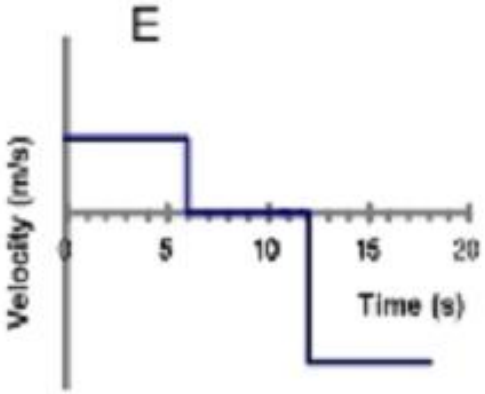

3. For the same scenario as # 2, which ***position-time*** graph best depicts the motion?

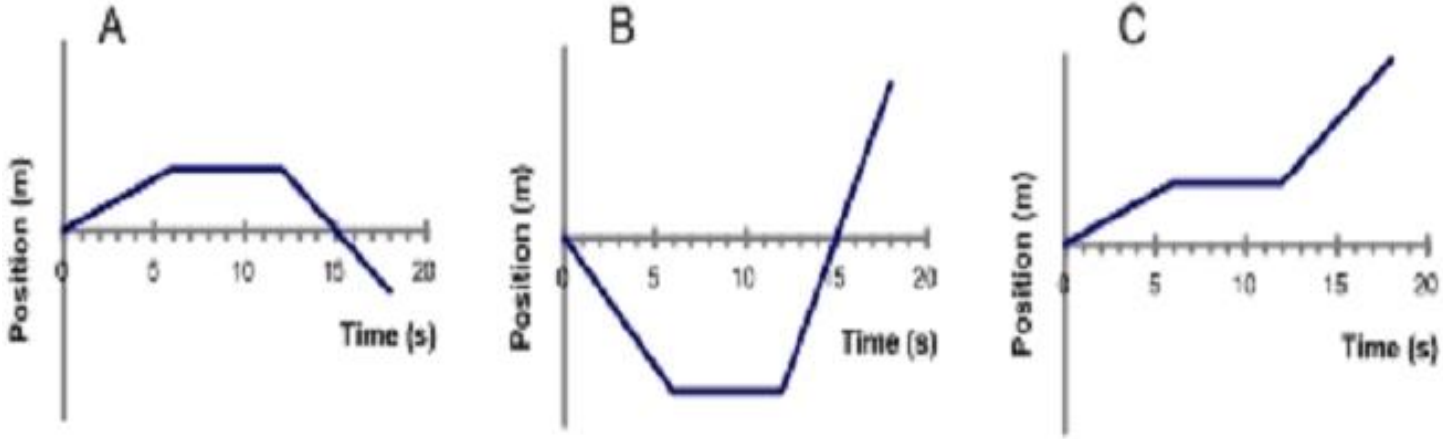

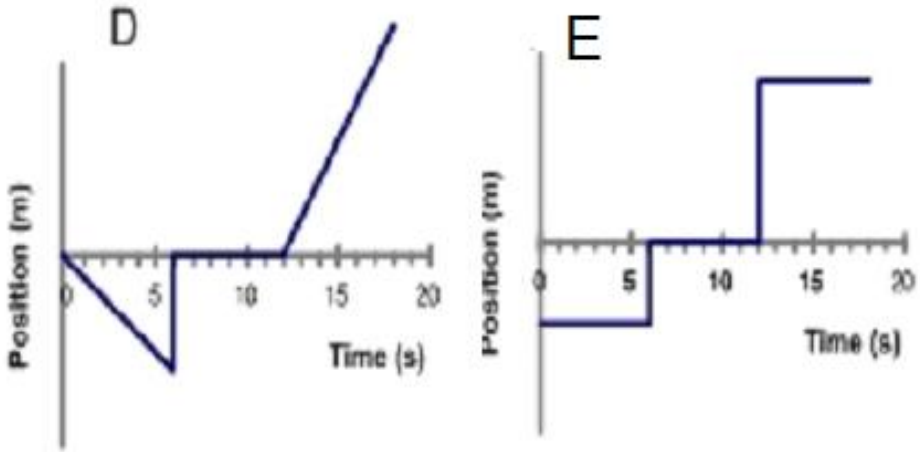

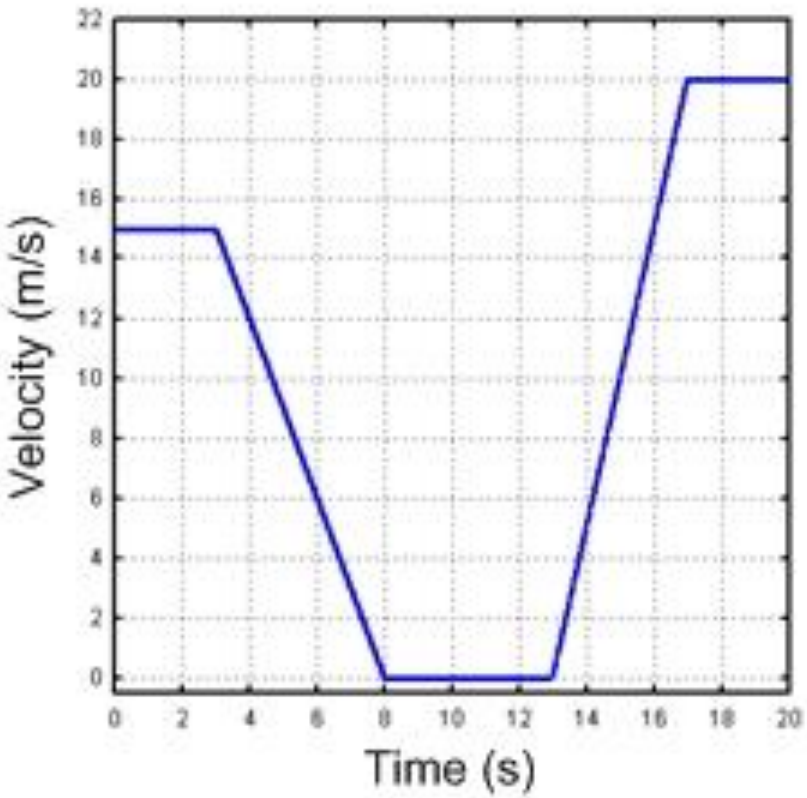

4 A car is traveling along a road. Its velocity is recorded as a function of time and is shown in the graph below.

5. Which of the following ***position-time*** graphs would be consistent with the motion of

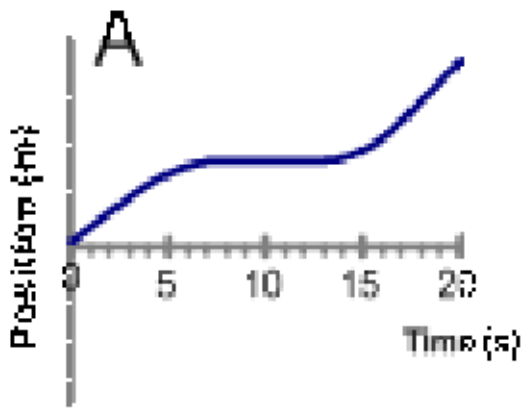

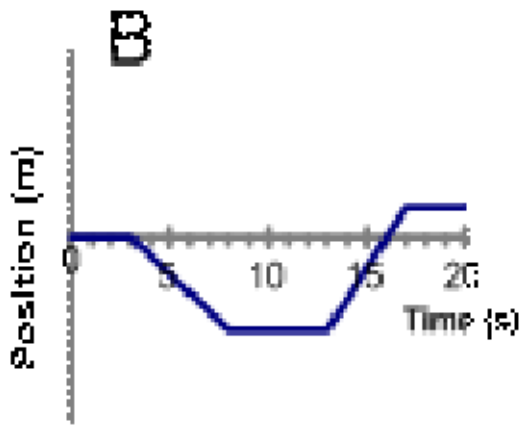

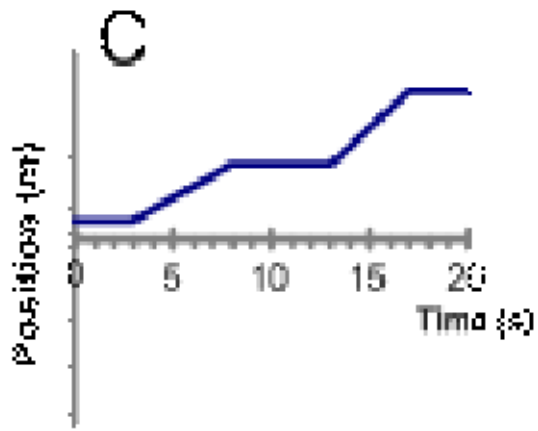

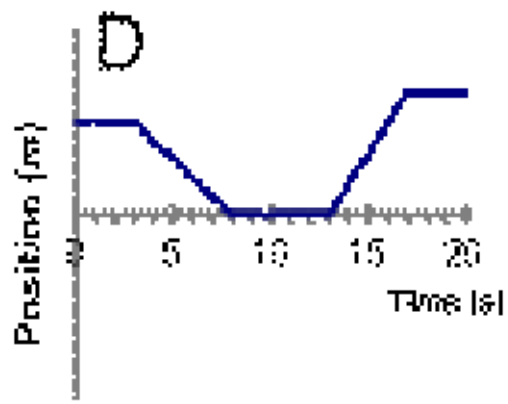

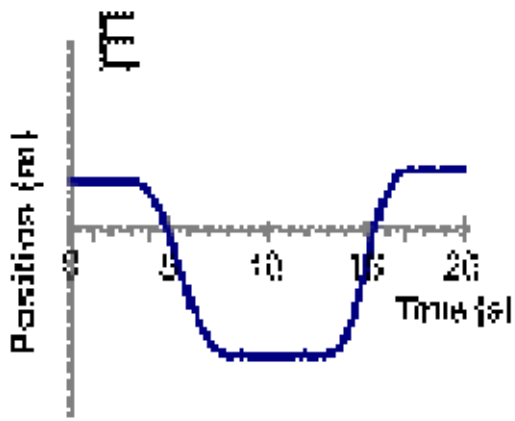

6.

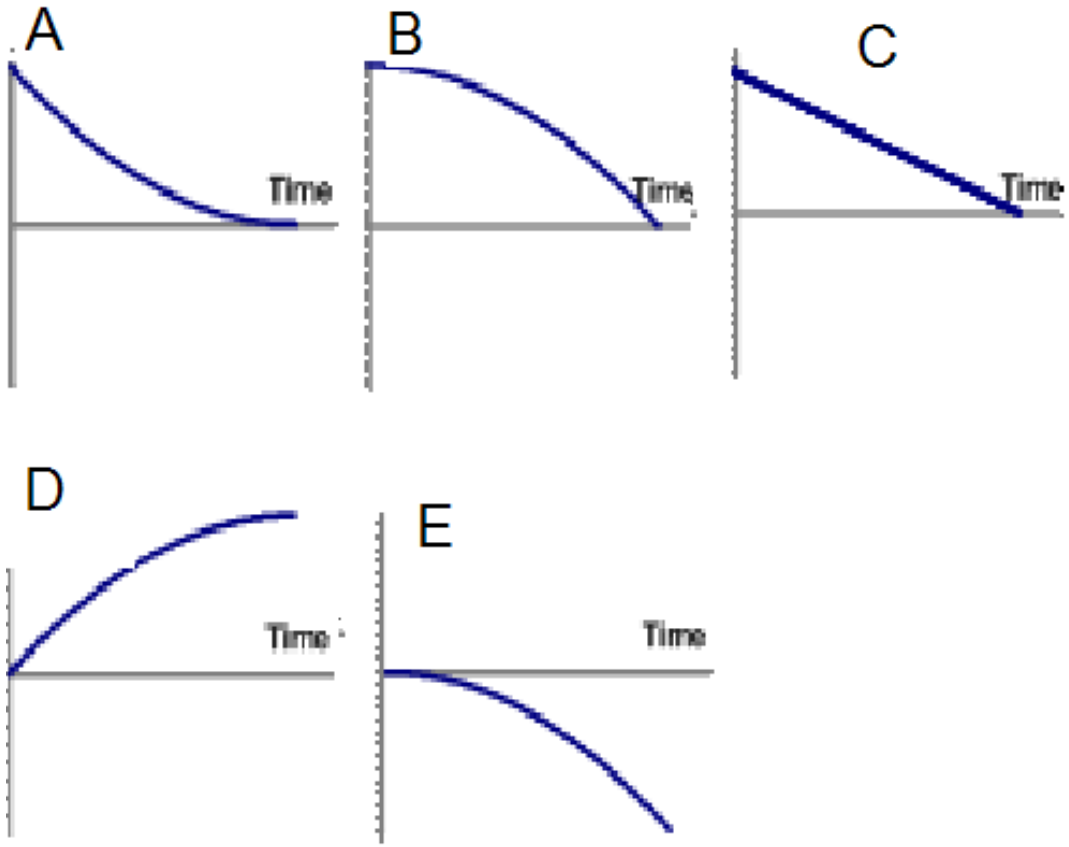

A car is moving forward and applying the break. Which ***position-time*** graph best depicts this motion?

Stopping Distance. Consider two cars, a 700kg Porsche and a 600kg Honda Civic. The Porsche is speeding along at 40 m/s (mph) and the Civic is going half the speed at 20 m/s. If the two cars brake to a stop with the same constant acceleration, lets look at whether the amount of time required to come to a stop or the distance traveled prior to stopping is influenced by their initial velocity.

Using Moving man

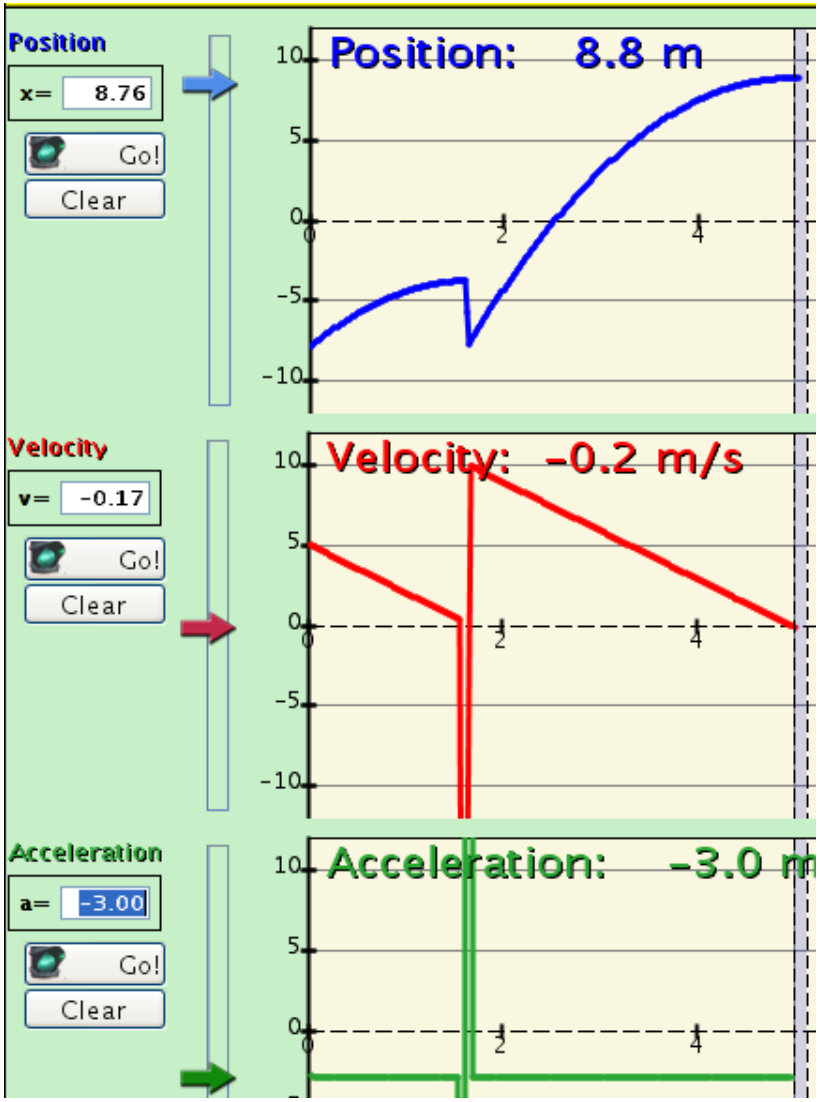

Select the accelerate option and set the initial velocity, initial position, and an acceleration rate so that the walking man's motion will emulate that of the car stopping with constant acceleration.

7. If you double the initial walking speed, the amount of time it takes to stop

A. is six times longer
B. is four times longer
C. is two times longer
D. does not change
E. is half as long

8. If you double the initial walking speed, the man walks … before coming to a stop.

A. Half the distance
B. four times farther
C. three times farther
D. two times farther
E. The same distance

9. If you triple the initial walking speed, the walking man goes … before stopping.

A. one third as far
B. One ninth as far
C. three times farther
D. six times farther
E. nine times farther

Notes from Perkins' homework

While moving man is useful to answer this question, equations give us the same result.

Use Velocity = Initial velocity + acceleration x time
or acceleration = (change in velocity)/(time elapsed)
which is the same as (time elapsed) = (change in velocity)/acceleration.
So it will take 2 times as long to stop if the initial velocity is 2 times larger and the acceleration is the same.

distance traveled = (initial velocity) x time + (1/2 x acceleration x time x time)

10. If the acceleration is zero, the man must be standing still.

A. True

B. False

11. Velocity and acceleration are always the same sign (both positive or both negative).

A. True
B. False

12. If the speed is increasing, the acceleration must be positive.

A. True
B. False

Notes from Perkins' homework

A negative acceleration indicates that the acceleration points in the negative direction. Under these conditions, if the man is moving in the positive direction, the negative acceleration will be acting to slow him down (velocity and acceleration point in opposite directions). If the man is moving in the negative direction, the negative acceleration will be acting to speed him up (velocity and acceleration point in the same direction).

Adapted From Perkins at CU 1010 course at University of Colorado

Lady Bug Revolution Activity

Learning Goals Students will be able to:

1. Explain the kinematics' variables for rotational motion by describing the motion of a bug on a turntable. The variables are:
    - Angular displacement, speed, and acceleration
    - Arc length
    - Tangential speed
    - Centripetal and tangential acceleration

2. Describe how the bug's position on the turntable affects these variables.

Trish Loeblein phet.colorado.edu

Ladybug Revolution activity directions:

In this activity, you must include values that you measure **and** show sample calculations to support your answers to the questions. Include examples that use both bugs in different locations.

Sample calculations include:

Equation: PE=mgh

Substitution: PE = .50*9.81* 2

Answer with units: 9.81 J

1.

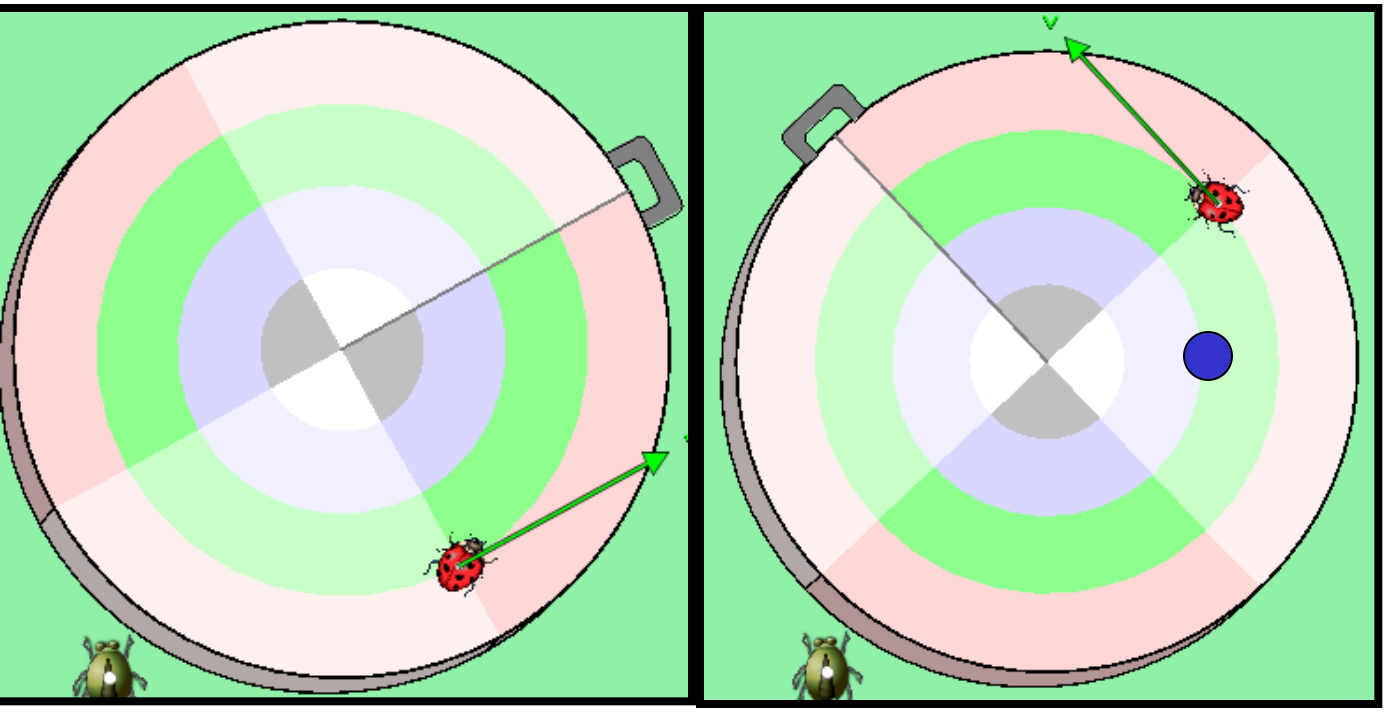

A bug is spinning on a platform with constant speed, what was the direction of acceleration at the blue point?

Beginning of test

End of test

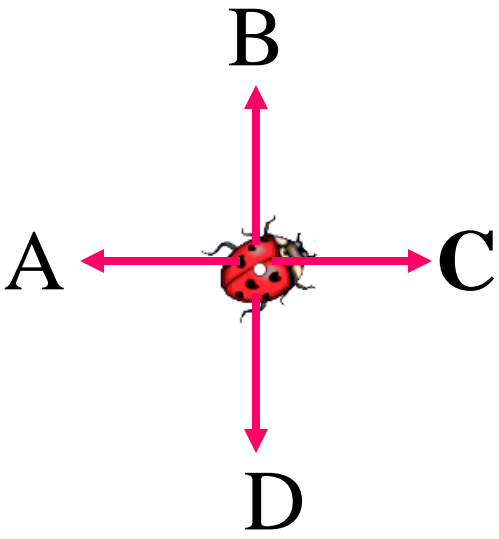

E none of these

Velocity is the green vector

Answer to previous slide

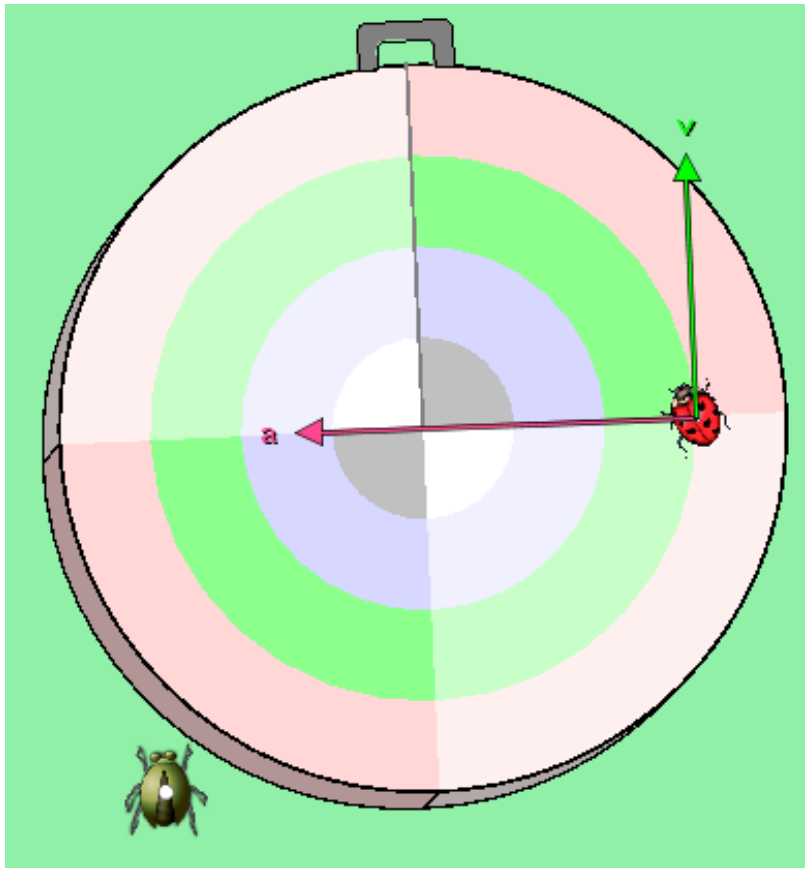

A: acceleration vector always points radially for constant speed

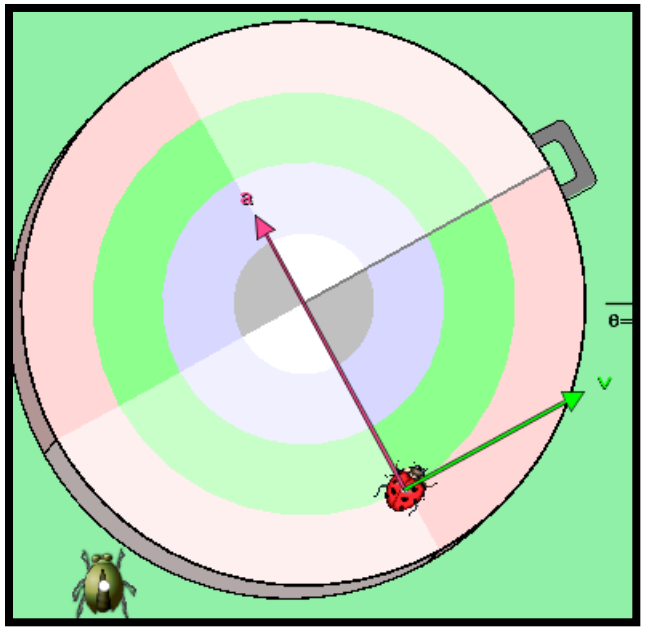

Beginning of test

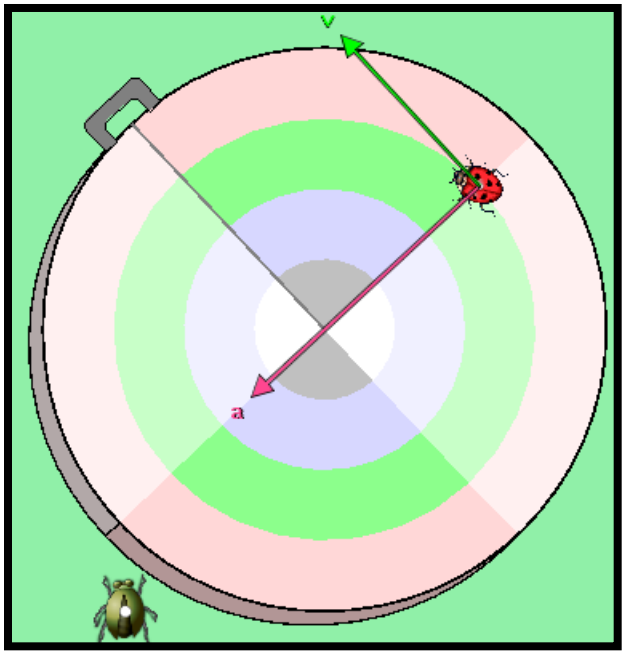

End of test

2. A bug is on a platform spinning clockwise & speeding up. Which best shows the bug's acceleration direction at this spot?

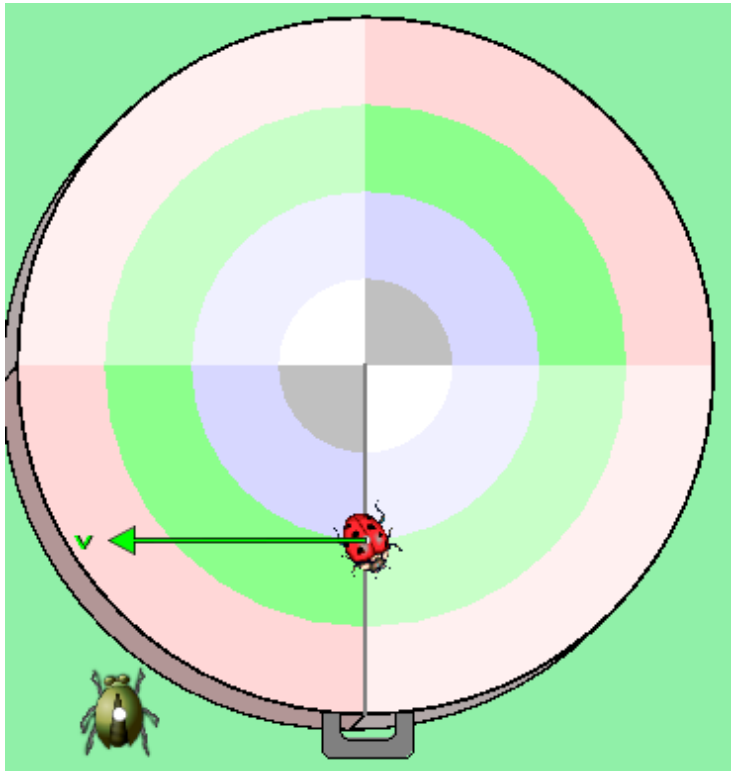

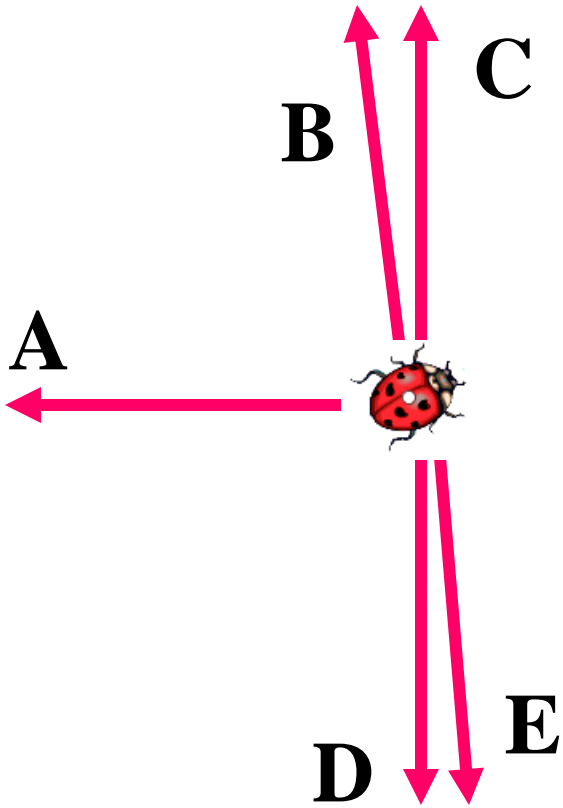

Answer to previous slide

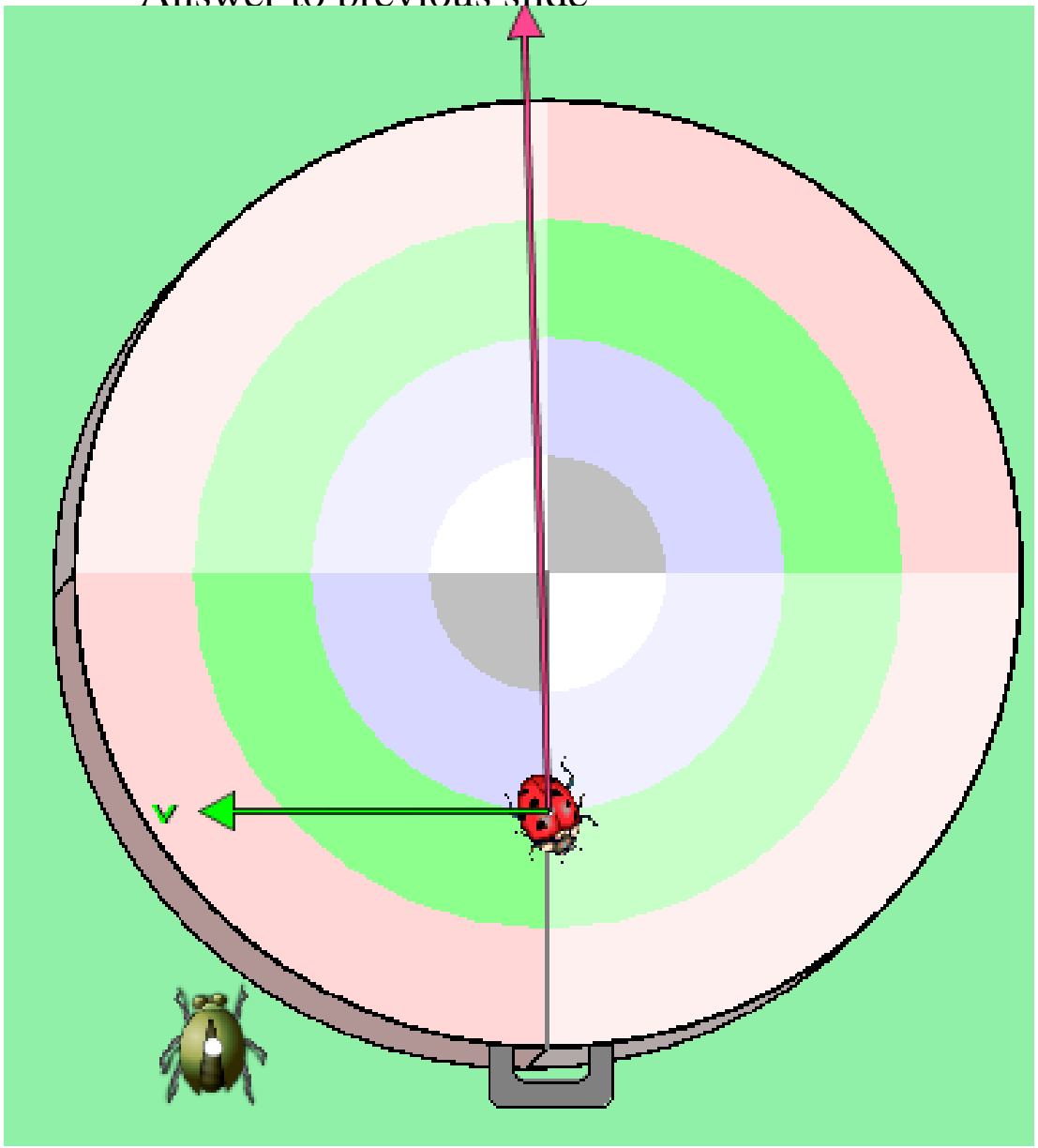

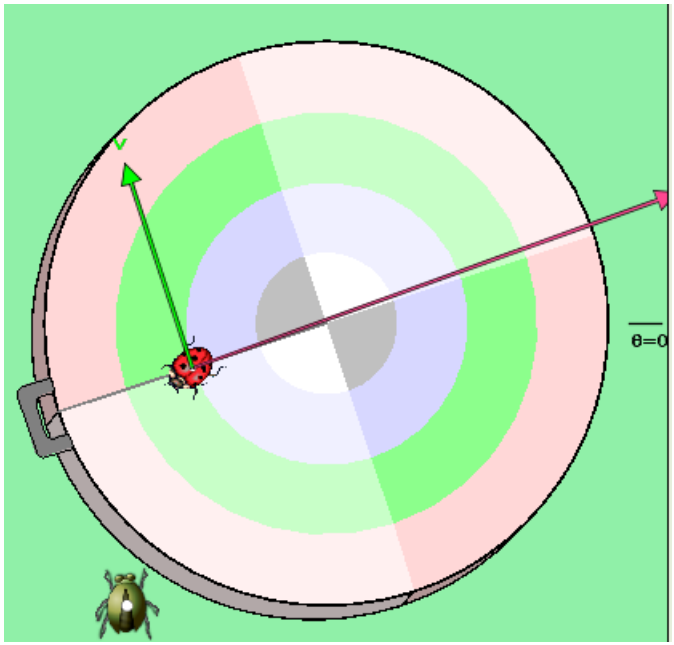

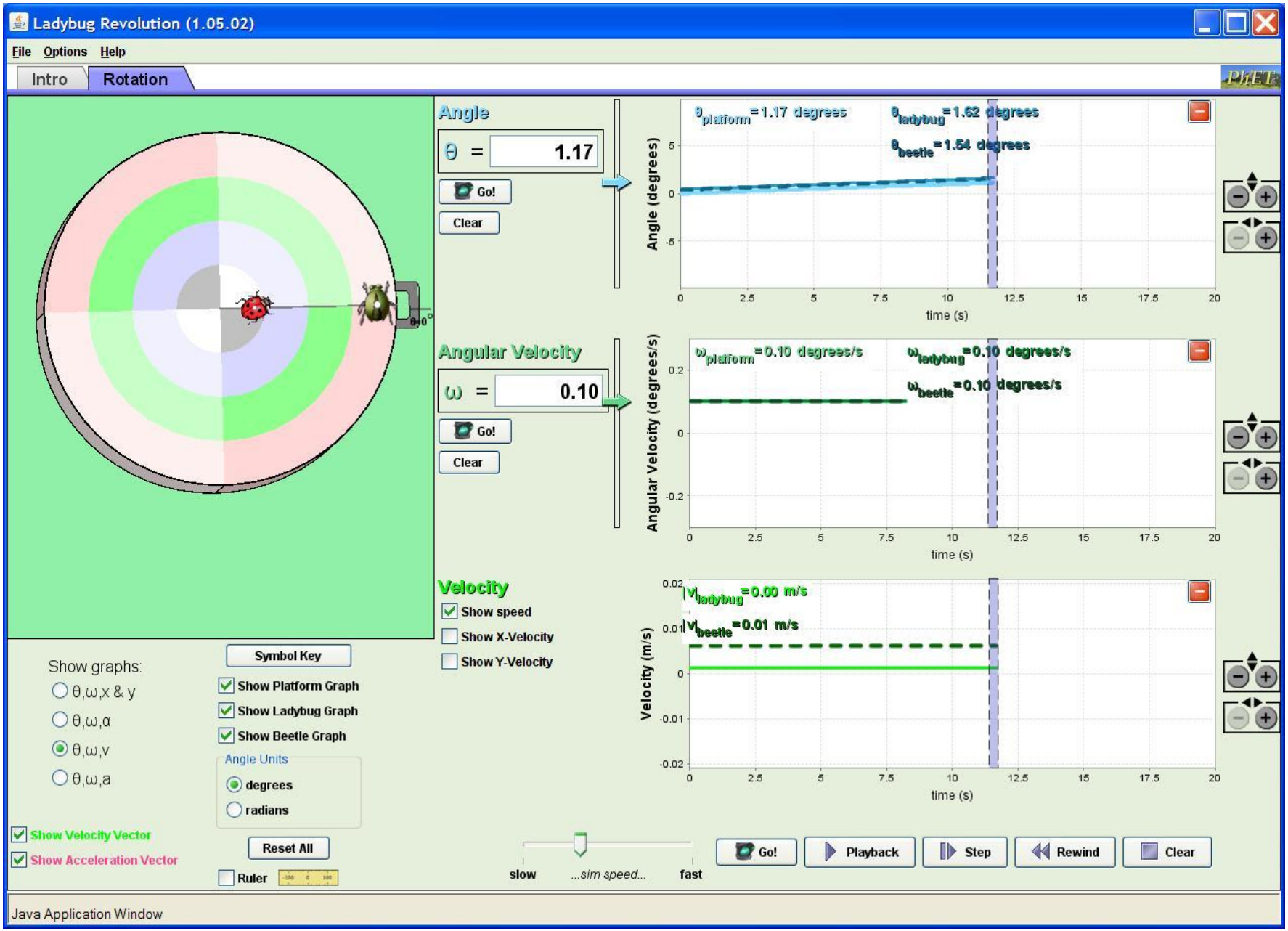

B: If the acceleration is constant and increasing, the vector will be not radial, but off to the same side of the radius as the velocity vector.

Ladybug Revolution (1.05.02)
File Options Help
Intro
Rotation
PhET
Angle
θ = 1.17
Go!
Clear
θplatform = 1.17 degrees
θladybug = 1.62 degrees
θbeetle = 1.54 degrees
Angle (degrees)
time (s)
Angular Velocity
ω = 0.10
Go!
Clear
ωplatform = 0.10 degrees/s
ωladybug = 0.10 degrees/s
ωbeetle = 0.10 degrees/s
Angular Velocity (degrees/s)
time (s)
Velocity
Show speed
Show X-Velocity
Show Y-Velocity
|v|ladybug = 0.00 m/s
|v|beetle = 0.01 m/s
Velocity (m/s)
time (s)
Show graphs:
θ,ω,x & y
θ,ω,α
θ,ω,v
θ,ω,a
Symbol Key
Show Platform Graph
Show Ladybug Graph
Show Beetle Graph
Angle Units
degrees
radians
Show Velocity Vector
Show Acceleration Vector
Reset All
Ruler
slow
...sim speed...
fast
Go!
Playback
Step
Rewind
Clear
Java Application Window

Fourier: Making Waves Activity

1 Wave Representation Learning Goals:

Students will be able to think about waves as a function of time, space or space-time and explain why waves might be represented in these different ways.

2 Superposition of Waves Learning Goals:

Students will be able to:

•Define harmonic, determine the relationship between the harmonics,

•Explain the relationship between harmonics and the corresponding wave function.

•Predict what happens when more than one wave is present.

Trish Loeblein phet.colorado.edu

1.

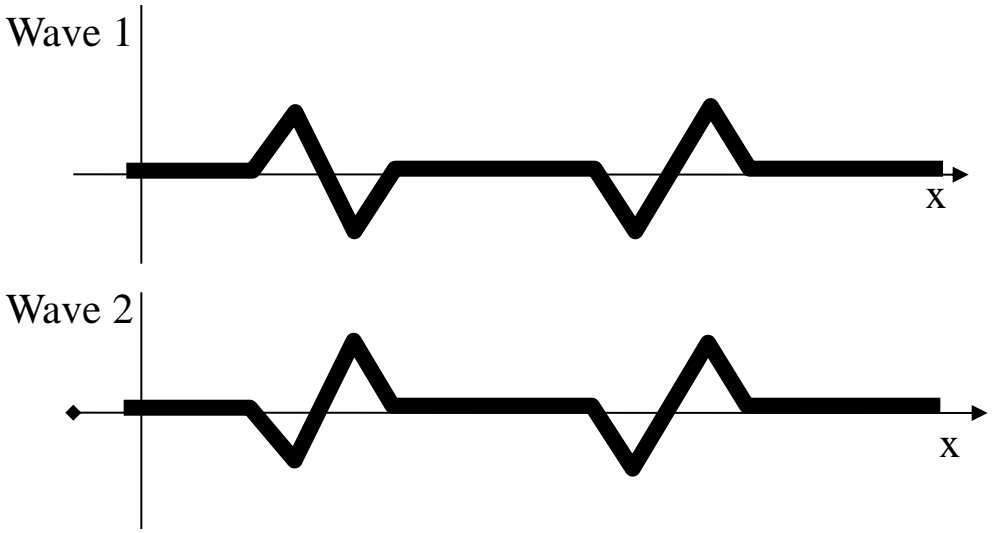

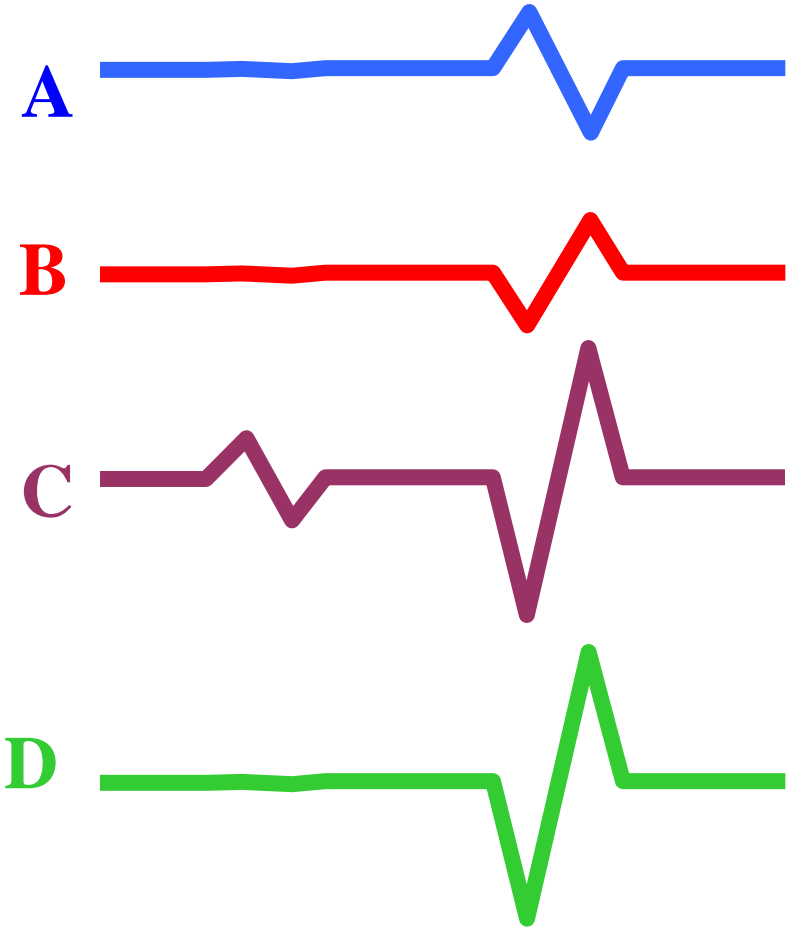

If these two waves were moving through water at the same time, what would the water look like?

Ramp- Force and Motion

Activity 1

If you want to make questions like I have where only one variable changes and you see what changes on the diagram: Play with the sim until you get a diagram you like. (you can go pass the spot) **Pause** the sim. Use the vertical bar to go back to a spot that you liked, then you can change variables (hit enter to make the change take place) and the changes will show on the diagram without having to run the sim.

Trish Loeblein phet.colorado.edu

1.

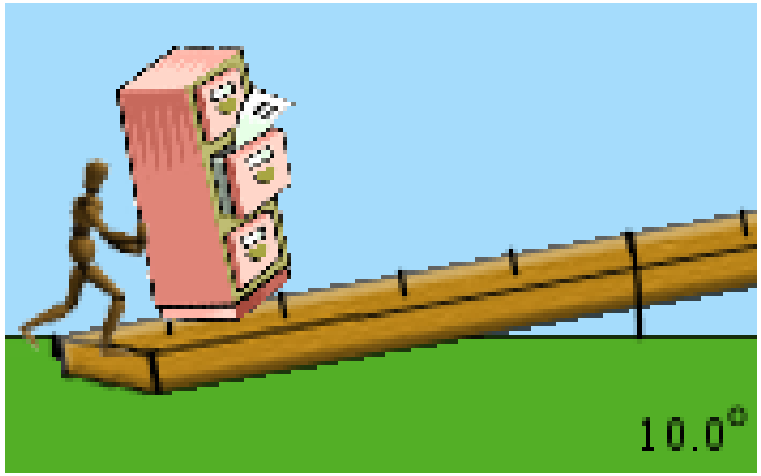

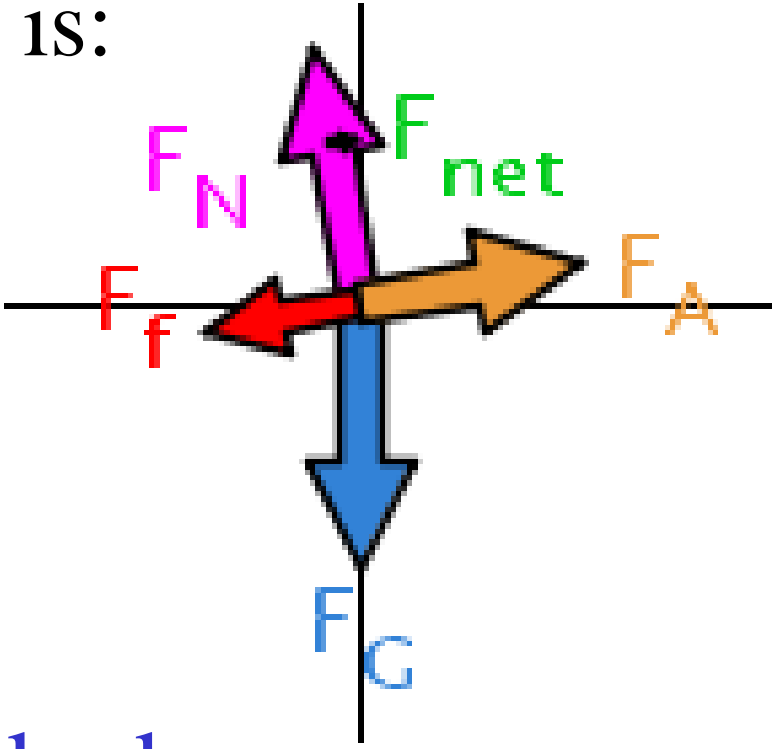

If the free body diagram for Betty pushing her file cabinet is: What will happen?

A. The cabinet will slide down

B. Betty will push it up the ramp

C. The cabinet won't move

2.

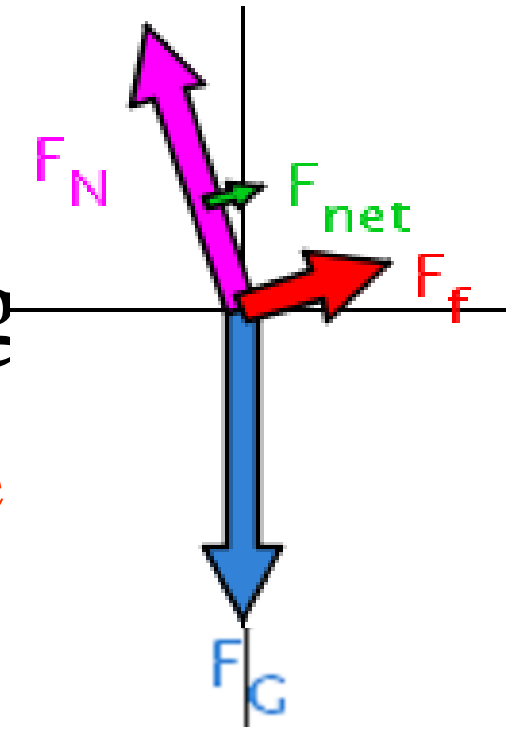

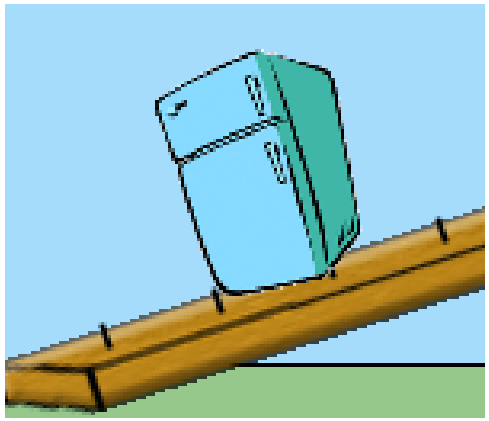

If this is the free body diagram for the fridge, what could be happening

A. Someone is pushing it up the ramp
B. It is sliding down the ramp going faster
C. It is sliding down the ramp going slower
D. It is sitting still

3.

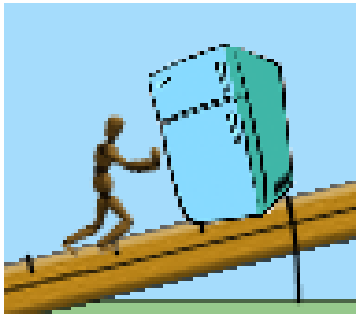

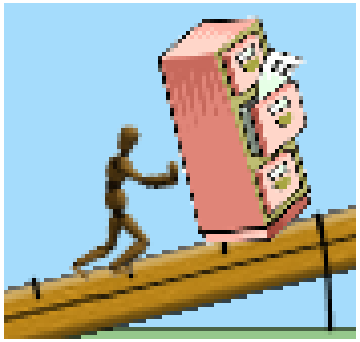

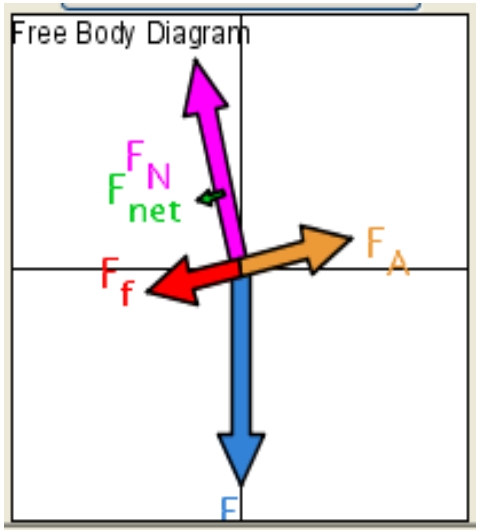

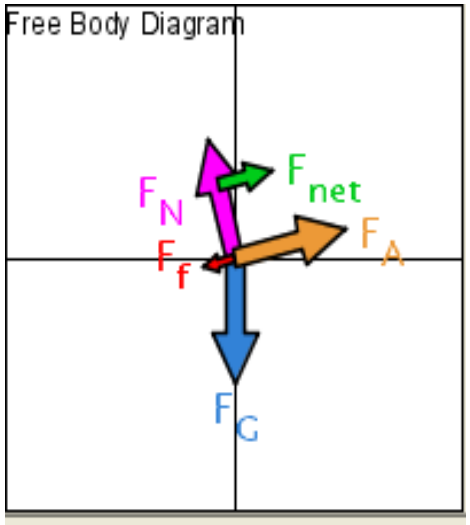

One of these diagrams is for a fridge (175 kg) and the other is for a file cabinet (100 kg). If all the conditions are the same, which is the fridge?

A B C no way to tell

4. Which diagram could show a box of books being lifted straight up?

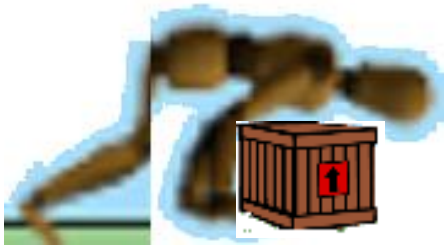

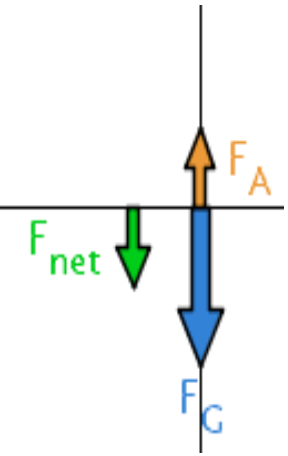

A

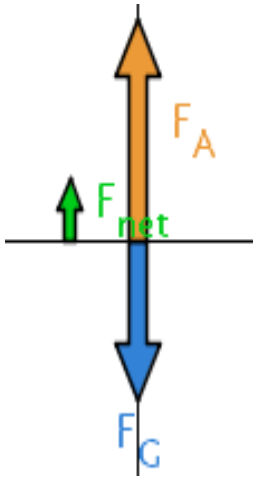

B

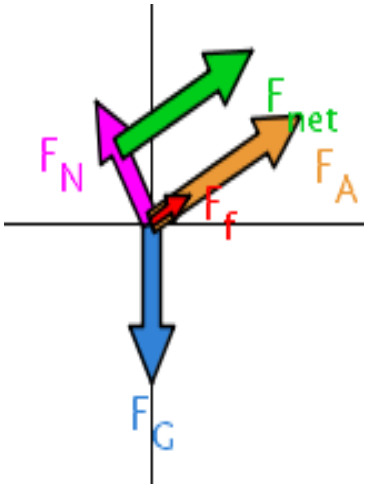

C

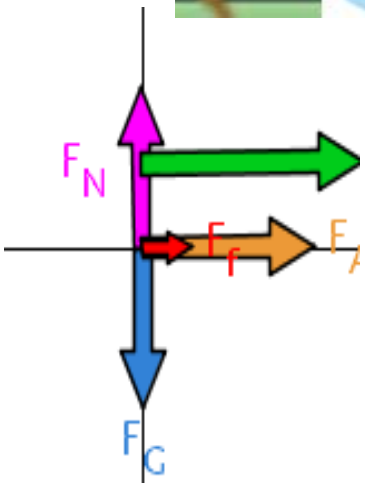

D

E no way to tell

5. Which would require less pushing force?

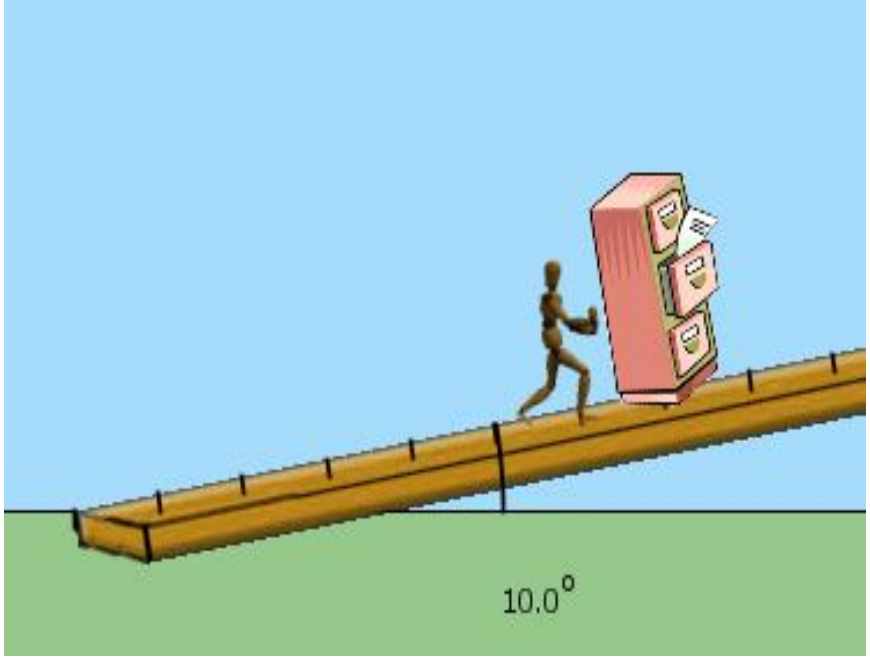

A

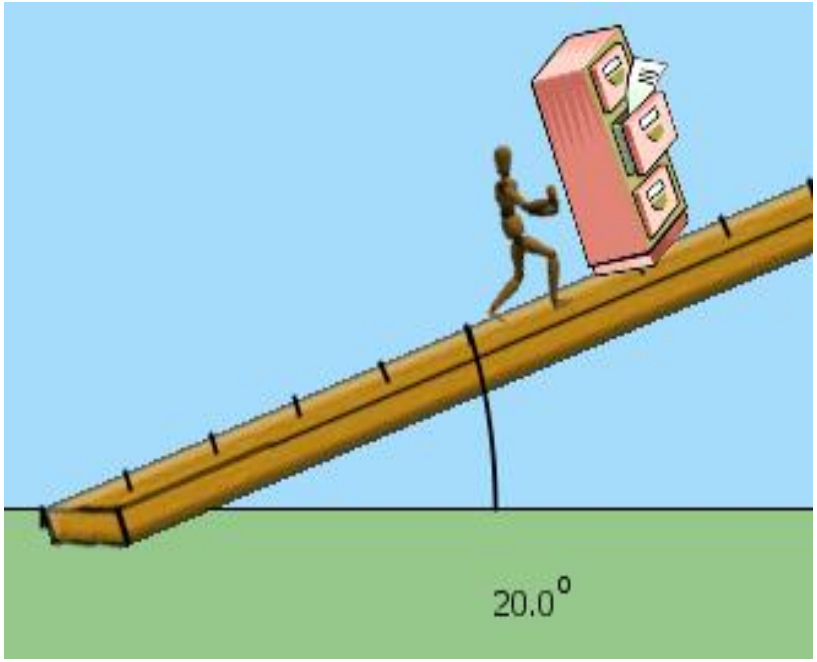

B

C no way to tell

6.

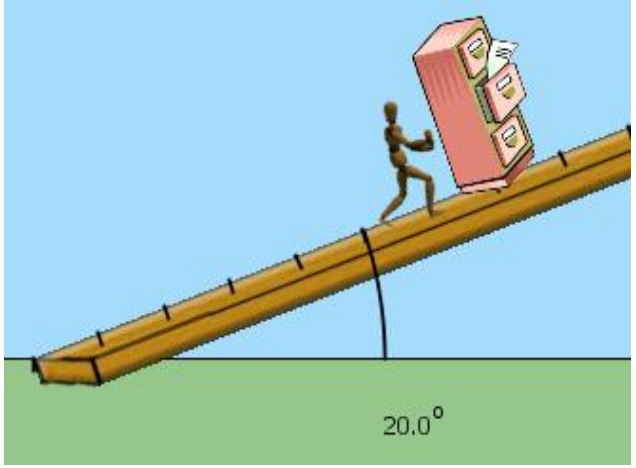

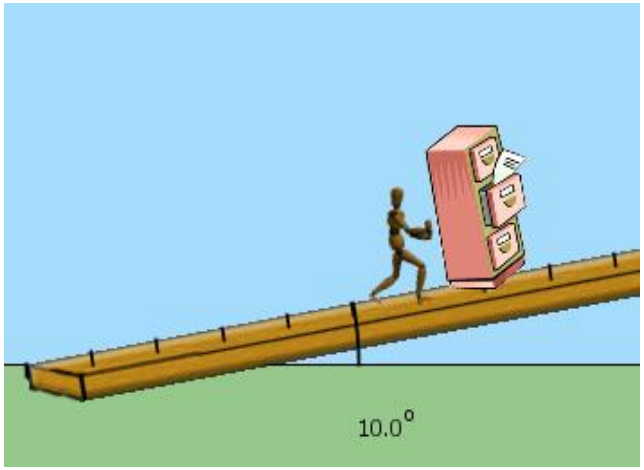

It could be easier to push on the 20º ramp, because

A. The friction force is less

B. The cabinet weighs less

C. It is easier to plant your feet

Geometric Optics Activity

Plane mirrors only

Learning Goals: Students will be able to explain

- How a converging lens makes images.
- How changing the lens effects where the image appears and how it looks

Trish Loeblein phet.colorado.edu

Where will the image appear?

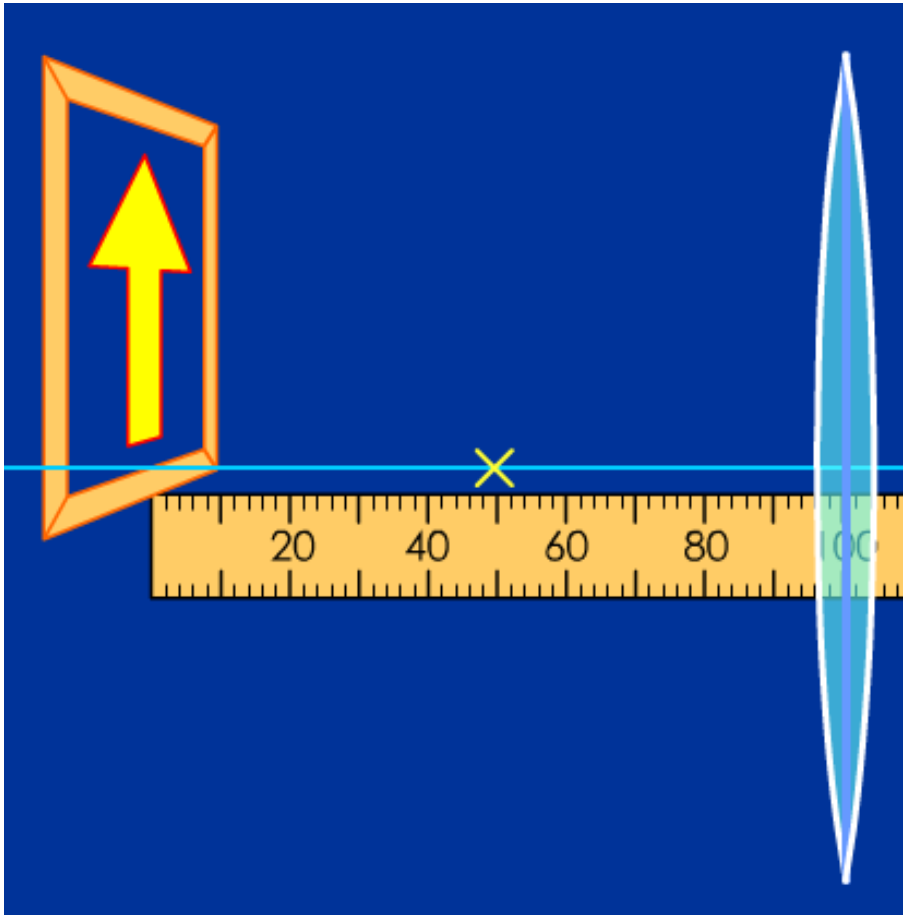

A. On the left, at the zero mark.

B. On the right, at the 150 mark.

C. On the right, at the 200 mark.

D. On the right, at the 300 mark.

How will the image look?

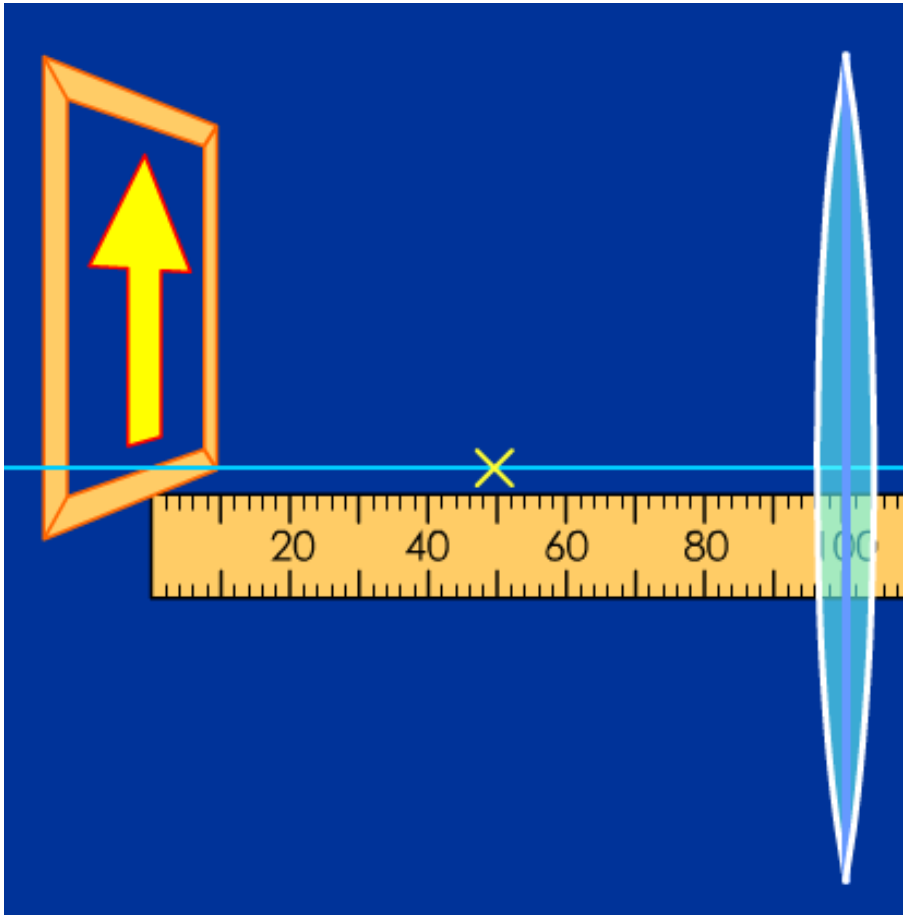

A. Same size ⇧

B. Smaller ⇧

C. Larger ⇧

D. Same size ⇩

E. Smaller ⇩

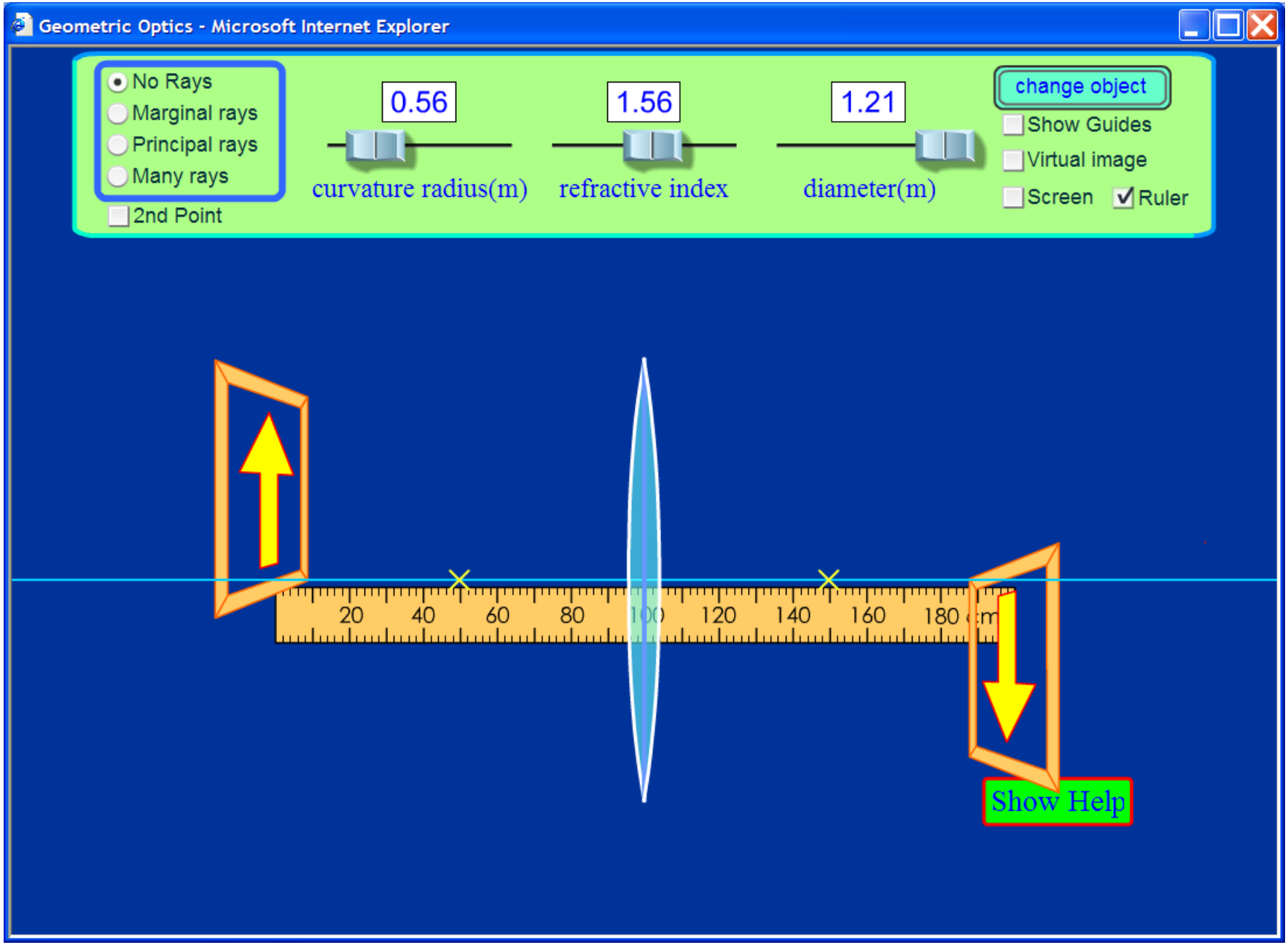
Geometric Optics - Microsoft Internet Explorer
No Rays
Marginal rays
Principal rays
Many rays
2nd Point
0.56
curvature radius(m)
1.56
refractive index
1.21
diameter(m)
change object
Show Guides
Virtual image
Screen
Ruler
20
40
60
80
100
120
140
160
180
cm
Show Help

Where will the image appear if the lens were concave?

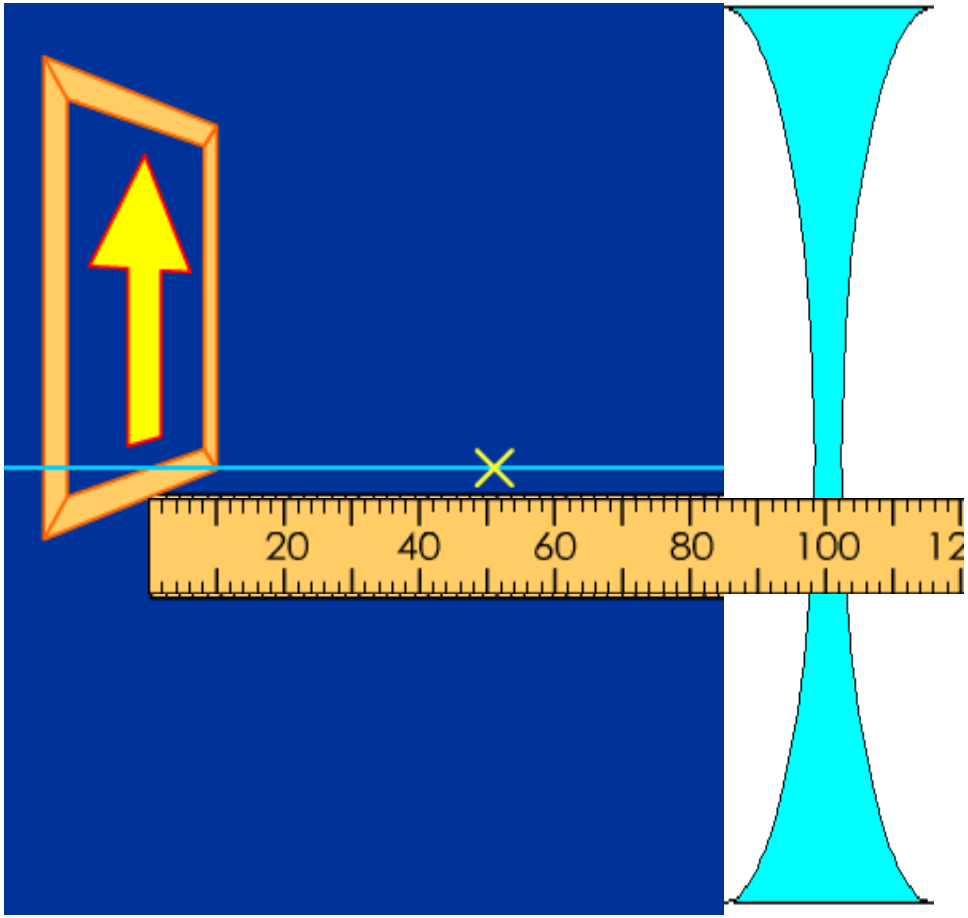

A. On the left, at the zero mark.

B. On the left, at the 67 mark.

C. On the left, at the 33 mark.

D. On the right, at the 200 mark.

How will the image look?

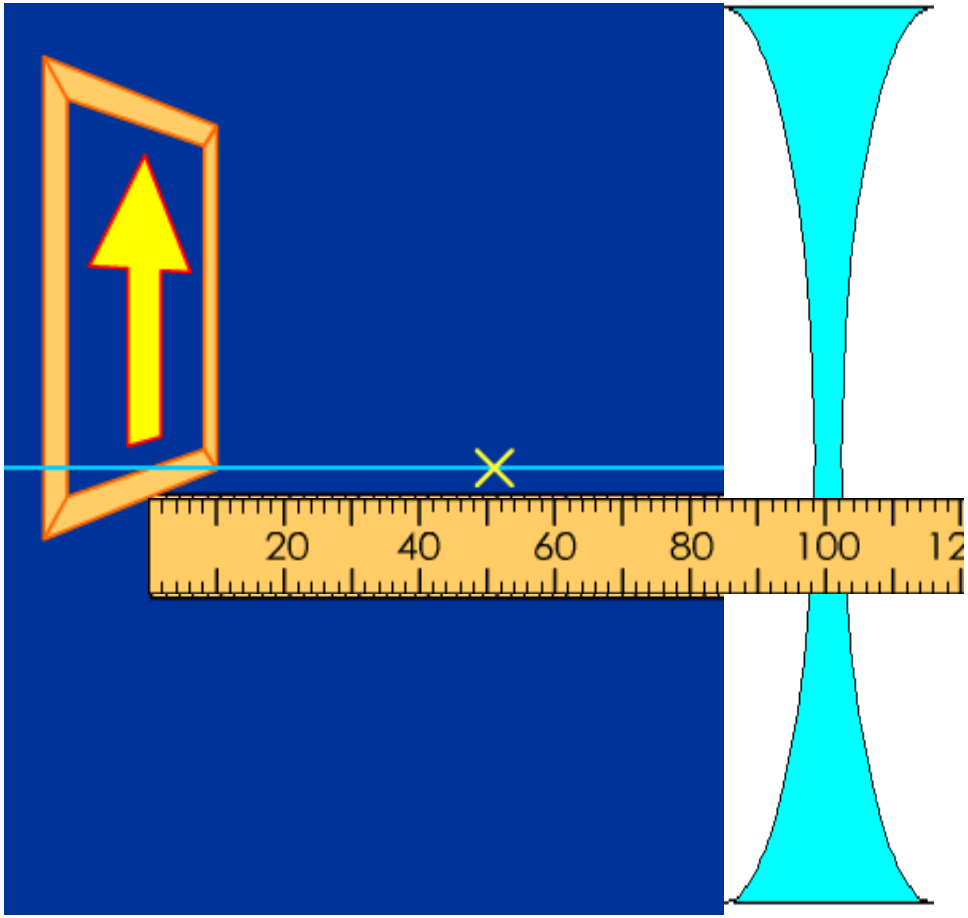

A. Same size ⇧

B. Smaller ⇧

C. Larger ⇧

D. Same size ⇩

E. Smaller ⇩

If the lens is made fatter in the middle, how will the image change?

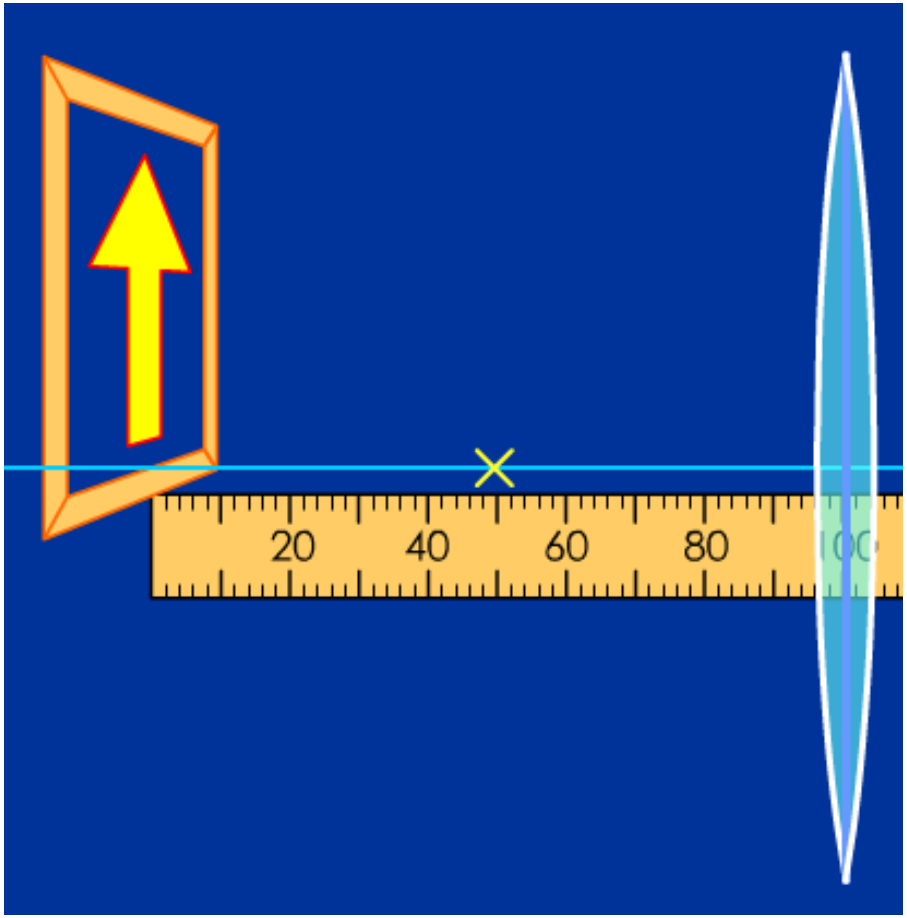

A. Larger, further away
B. Smaller, further away
C. Larger, closer
D. Smaller, closer

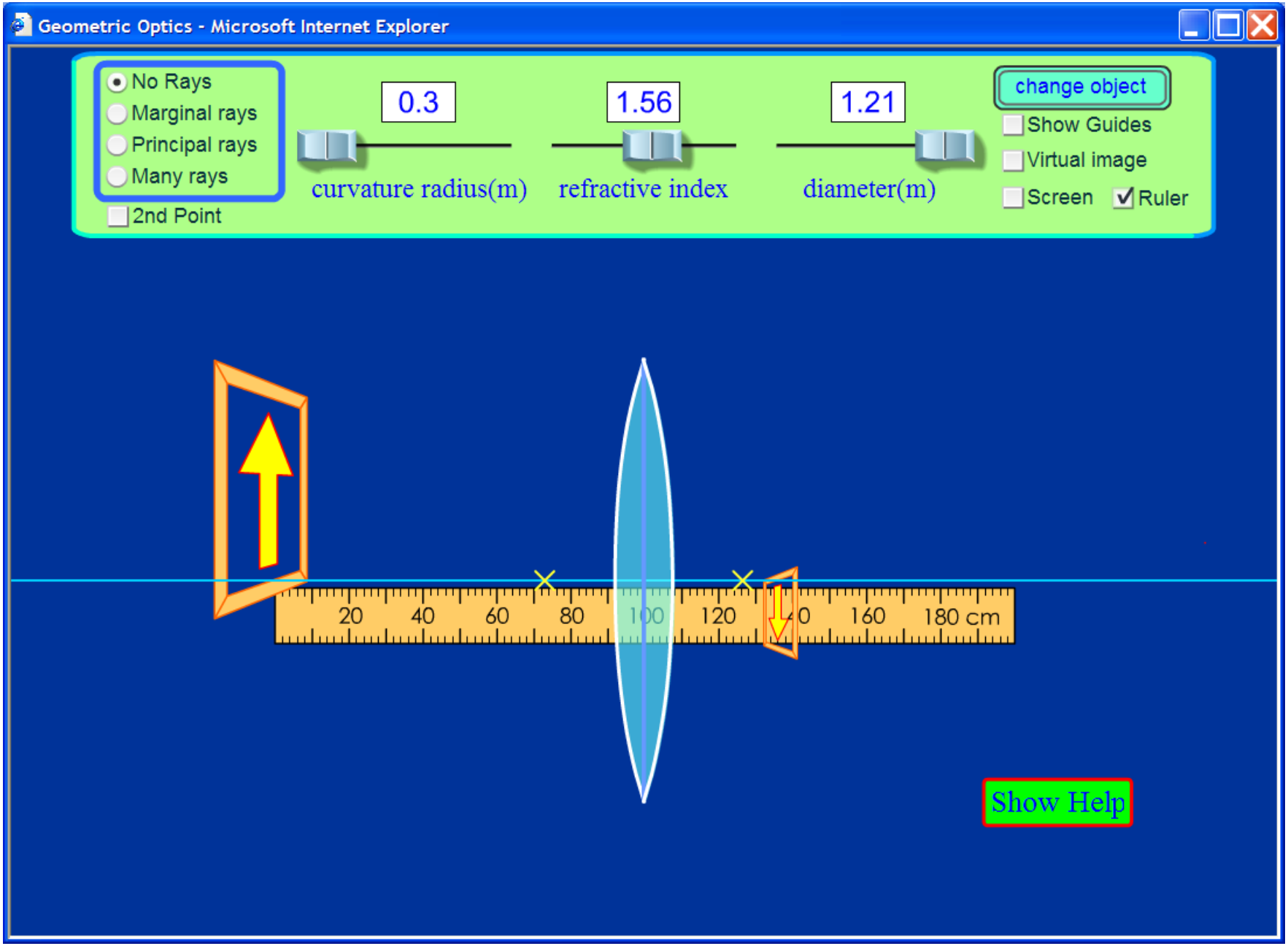
Geometric Optics - Microsoft Internet Explorer
No Rays
Marginal rays
Principal rays
Many rays
2nd Point
0.3
curvature radius(m)
1.56
refractive index
1.21
diameter(m)
change object
Show Guides
Virtual image
Screen
Ruler
20
40
60
80
100
120
160
180 cm
Show Help

If you replace the lens with a mirror, the image will be

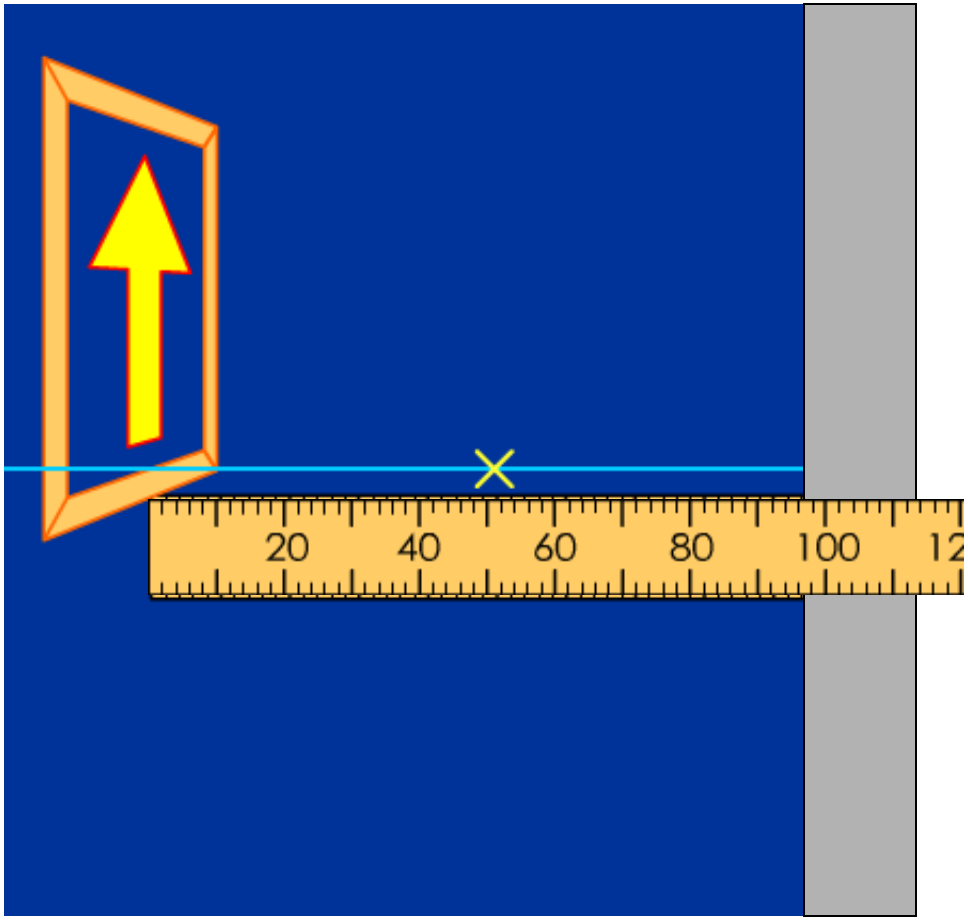

A. Same size ⇧

B. Smaller ⇧

C. Larger ⇧

D. Same size ⇩

E. Smaller ⇩

If you move the arrow towards the mirror, the image will be

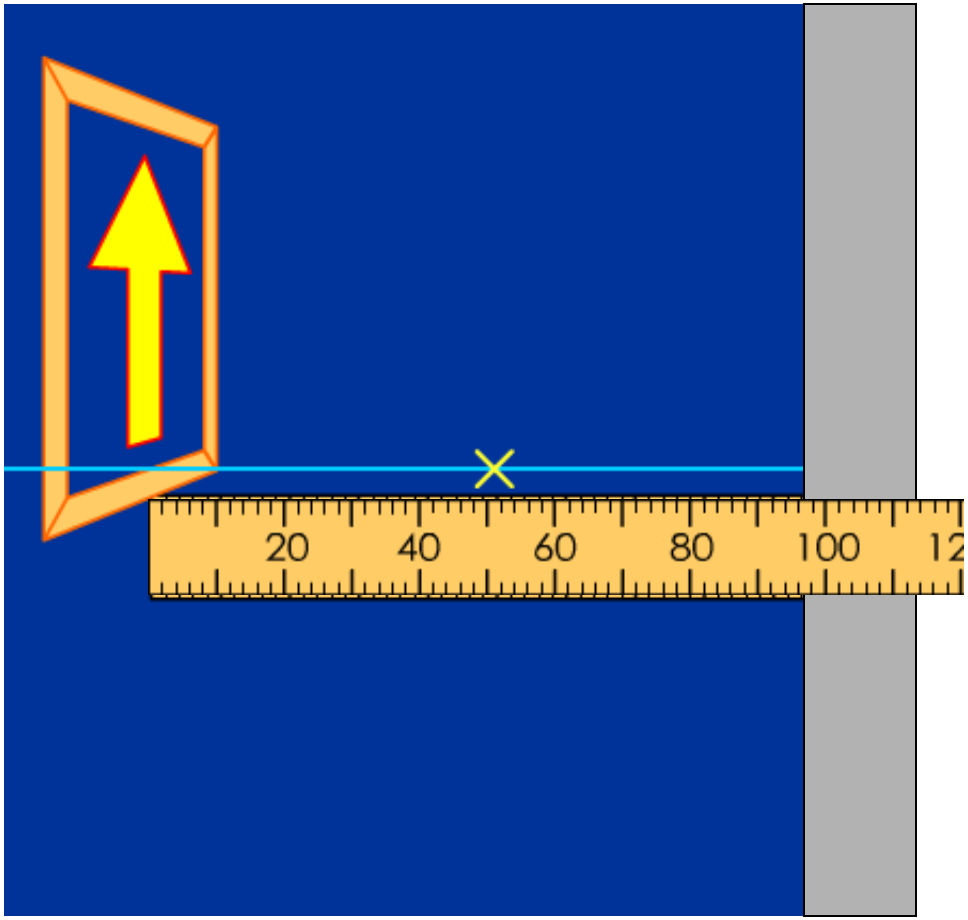

A. Same size ⇧

B. Smaller ⇧

C. Larger ⇧

D. Same size ⇩

E. Smaller ⇩

If the lens had a lower index of refraction, the image be

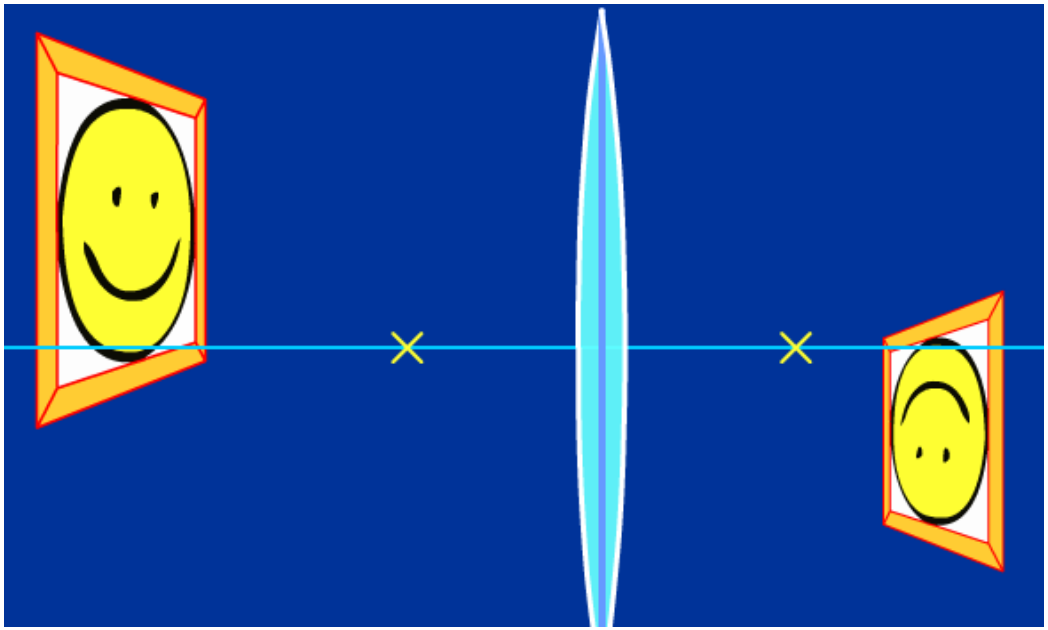

A. Same size 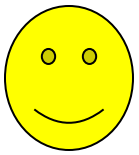

B. Smaller 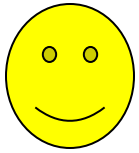

C. Larger 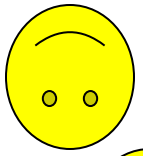

D. Same size 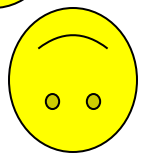

E. Smaller 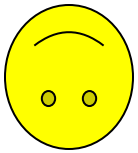

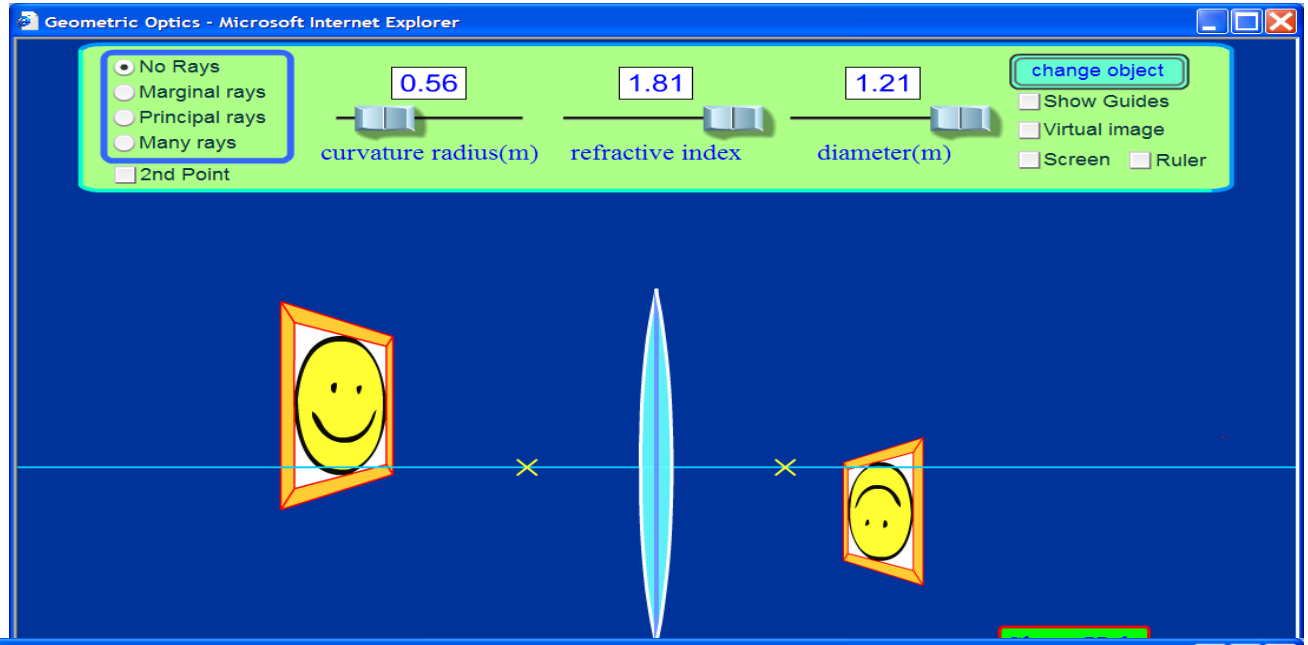
Geometric Optics - Microsoft Internet Explorer
No Rays
Marginal rays
Principal rays
Many rays
2nd Point
0.56
curvature radius(m)
1.81
refractive index
1.21
diameter(m)
change object
Show Guides
Virtual image
Screen
Ruler

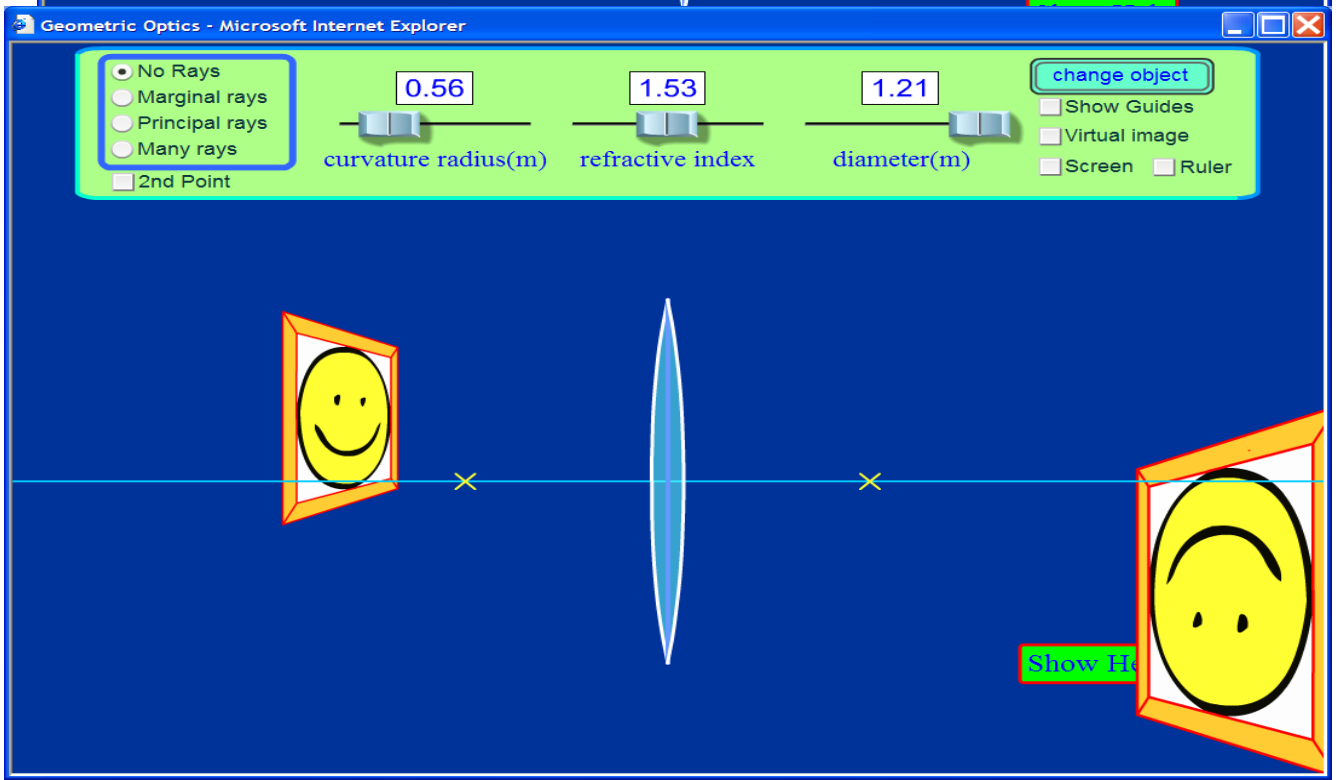
Geometric Optics - Microsoft Internet Explorer
No Rays
Marginal rays
Principal rays
Many rays
2nd Point
0.56
curvature radius(m)
1.53
refractive index
1.21
diameter(m)
change object
Show Guides
Virtual image
Screen
Ruler
Show H

Electric Field Hockey and Charges and Fields Activity

Learning Goals: Students will be able to

- Determine the variables that affect how charged bodies interact
- Predict how charged bodies will interact
- Describe the strength and direction of the electric field around a charged body.
- Use free-body diagrams and vector addition to help explain the interactions.

All but the last 2 questions are adapted from Perkins' homework for a PHYS1010 lecture on electric charges from CU Boulder. The assignment can be downloaded from the PhET Teaching Ideas pages.

Trish Loeblein phet.colorado.edu

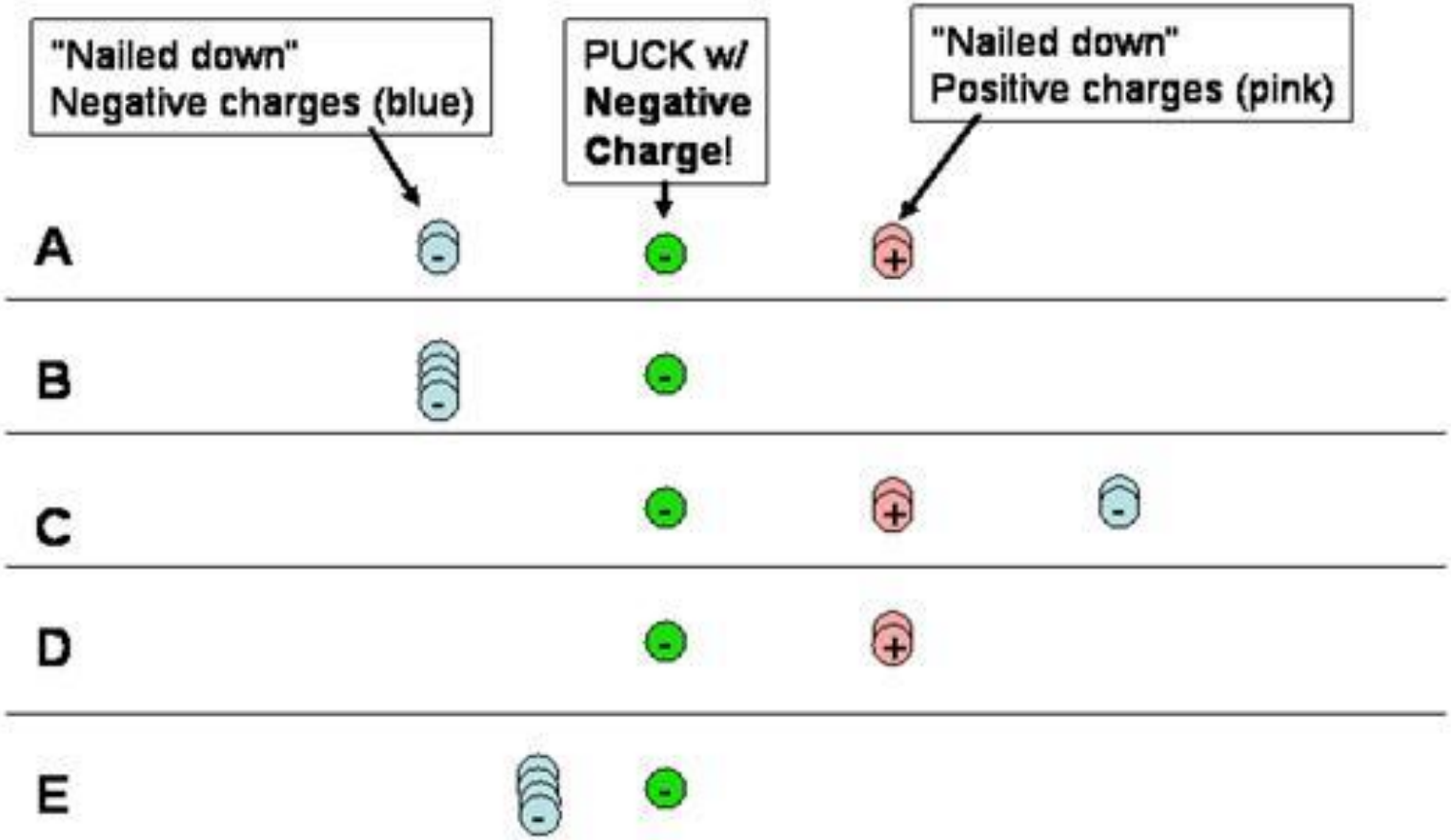

All of the pucks feel a force to the right.

A. True B. False

Original question from Perkins University of Colorado

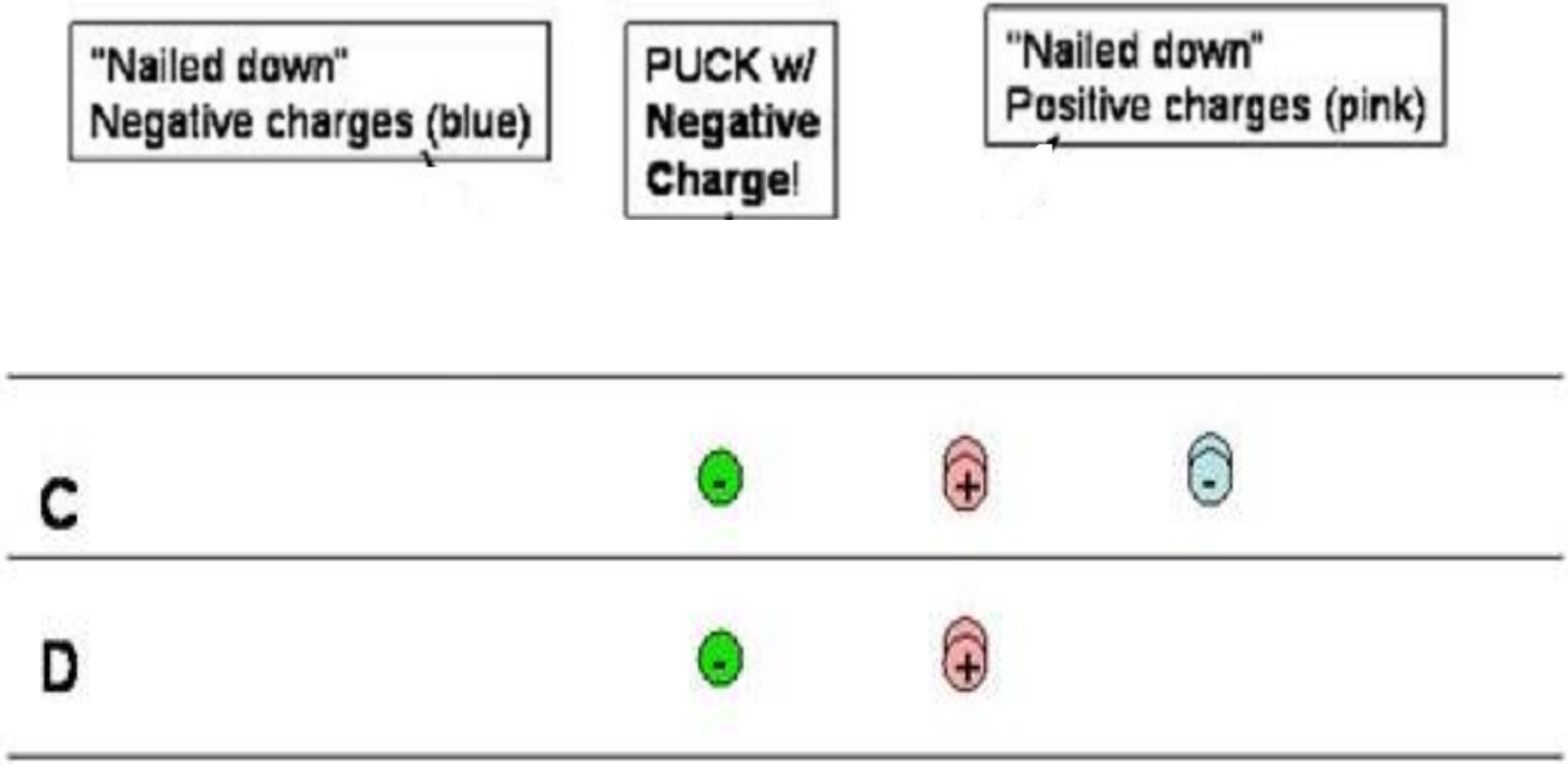

The puck in C feels a greater force to the right than the puck in D.

A. True B. False

Original question from Perkins University of Colorado

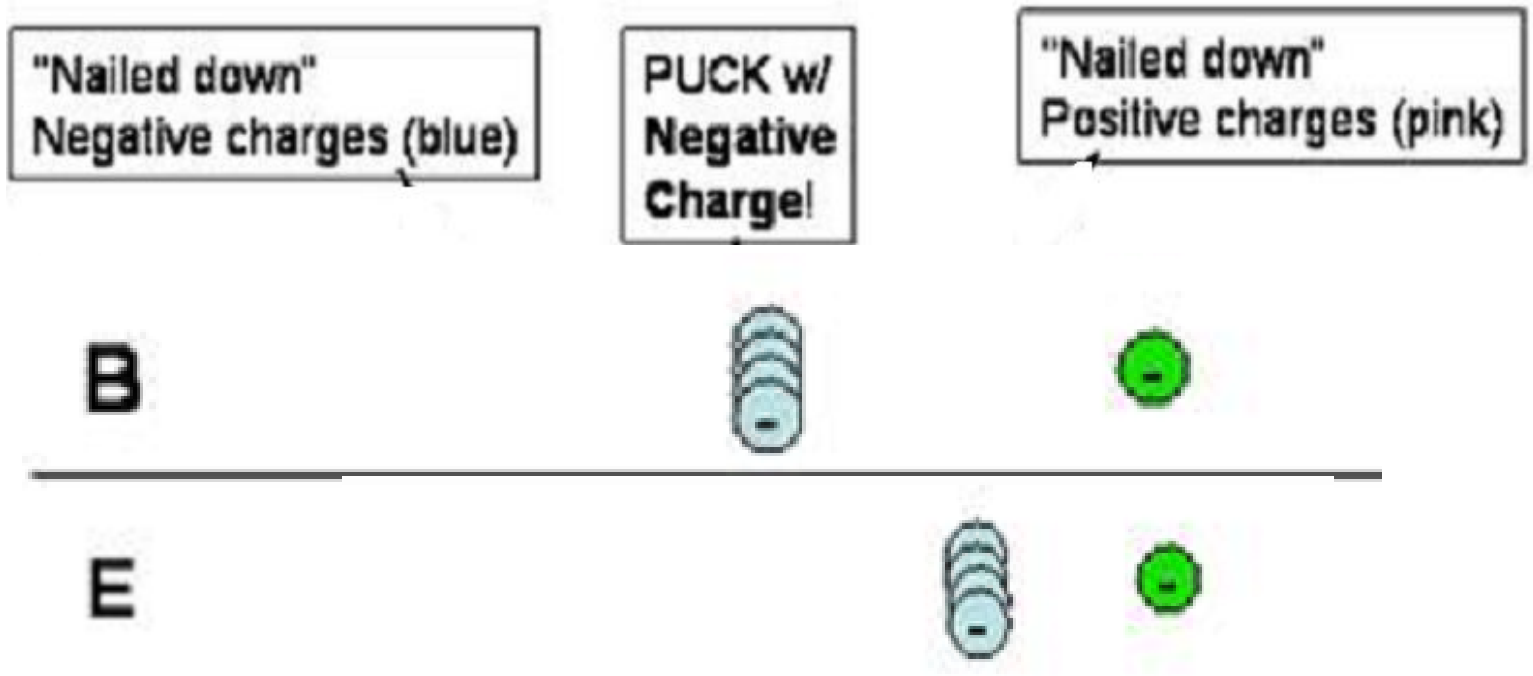

The puck in E feels a force to the right that is four times greater than that felt by the puck in B.

A. True B. False

Original question from Perkins University of Colorado

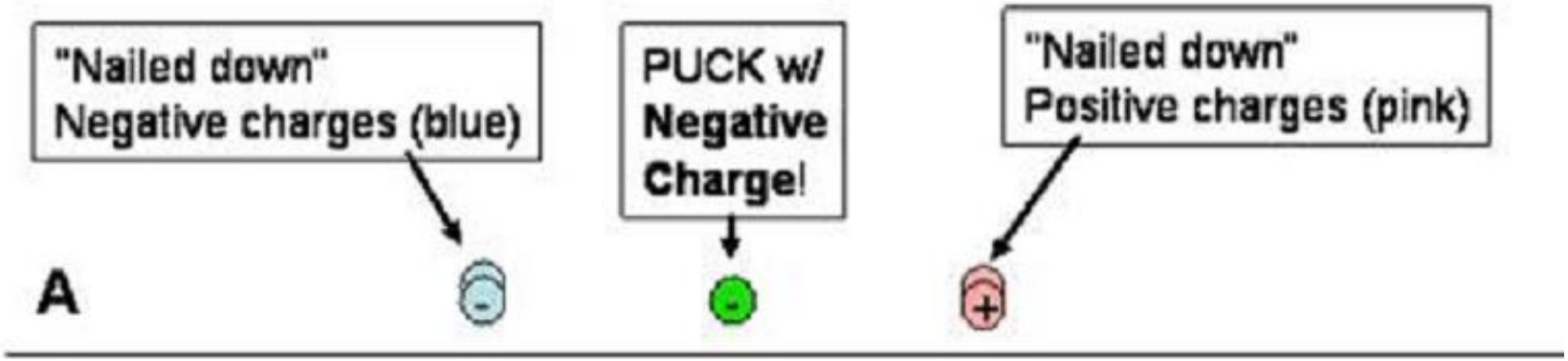

The net force on the puck in A is zero.

A. True B. False

Original question from Perkins University of Colorado

For which of these choices is puck most likely not to move?

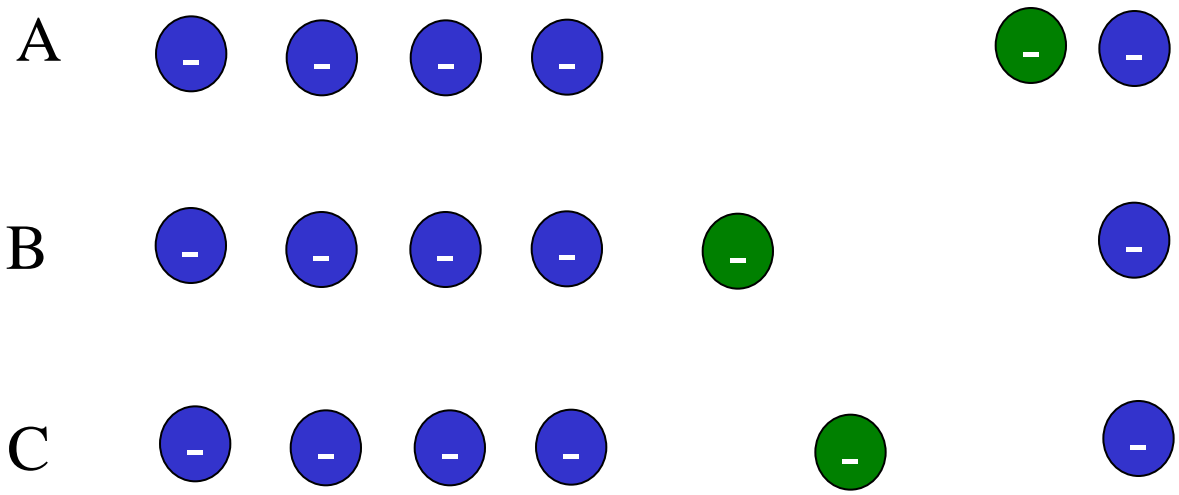

Original question from Perkins University of Colorado

Answer A Look at forces from each charge and add them up

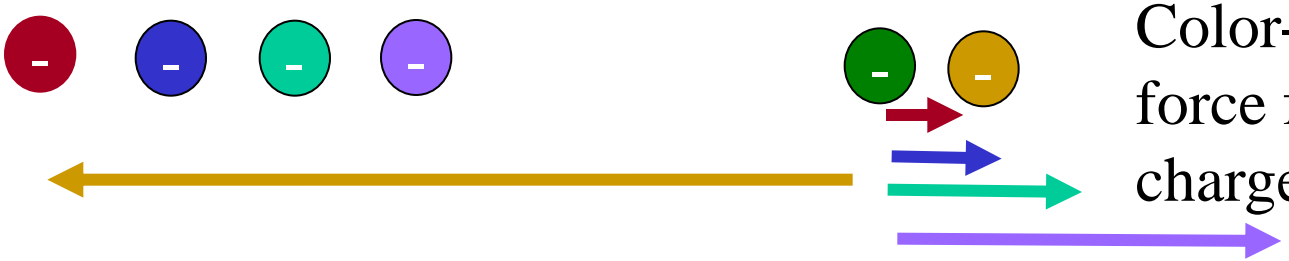

A

Color-code force from each charge.

Original question from Perkins University of Colorado

If we put bunch of electrons in a box. They will

a. clump together.

b. spread out uniformly across box.

c. make a layer on walls.

d. do something else.

Original question from Perkins University of Colorado

Which one would help explain why a charged balloon sticks to a wall.

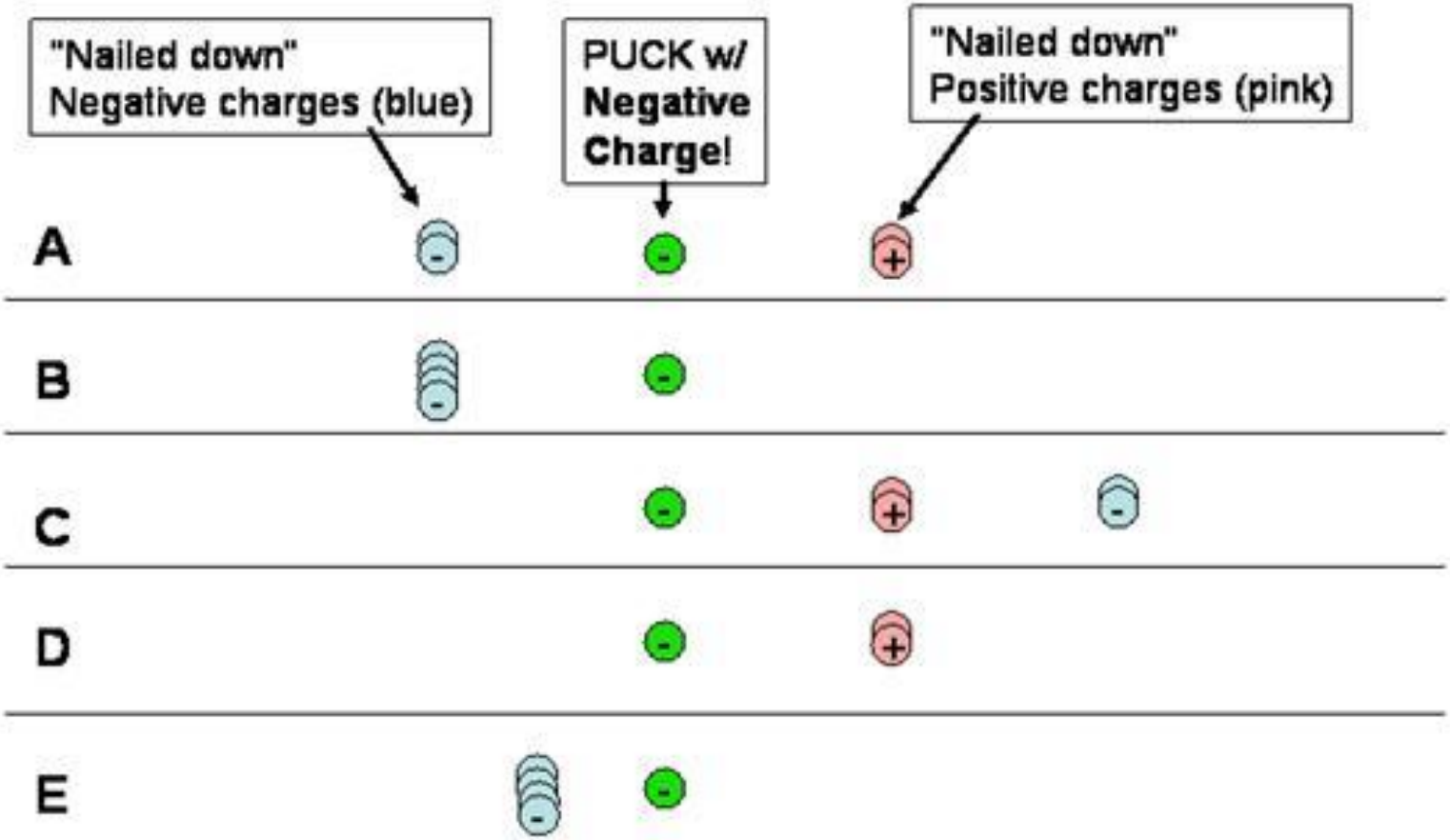

Original question from Perkins University of Colorado

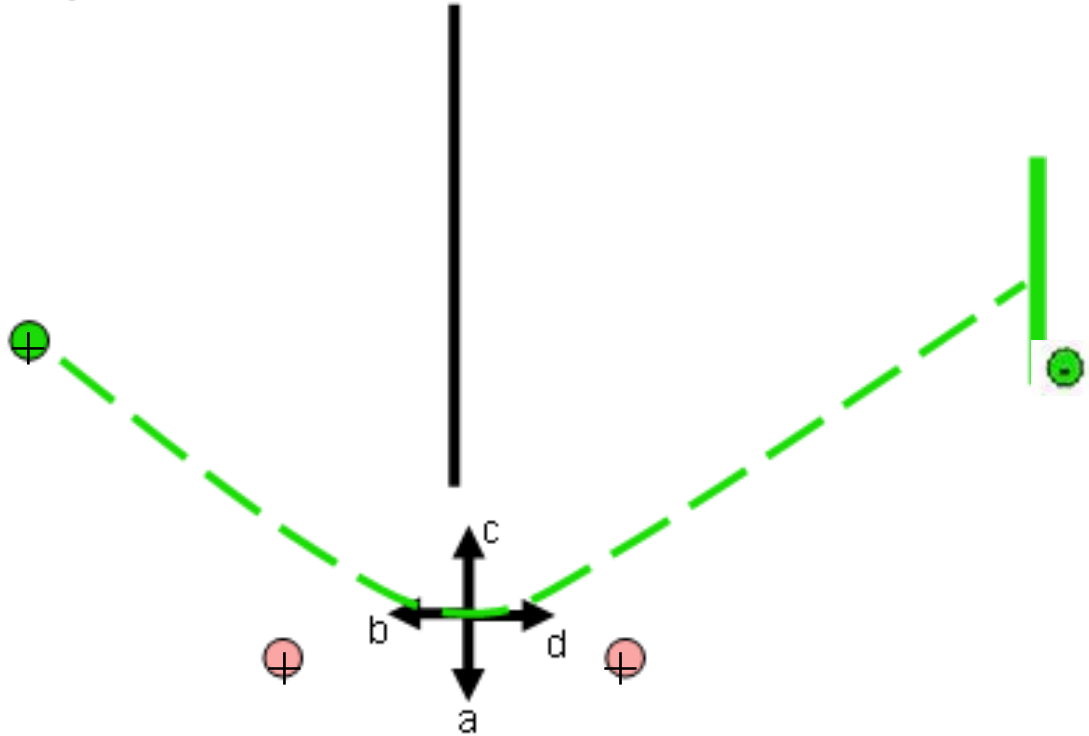

Which arrow best represents the direction of acceleration of the puck as it passes by the wall ?

Electric Hockey, Level 1

Original question from Perkins University of Colorado

Maze Game
Activity1

Learning Goals: Students will be able to

- Maneuver through the maze controlling position, velocity, or acceleration.

In activity, but not covered in clicker questions:

- Explain game strategies using physics principles.

Trish Loeblein phet.colorado.edu

1. Which one best shows where the red ball would be?

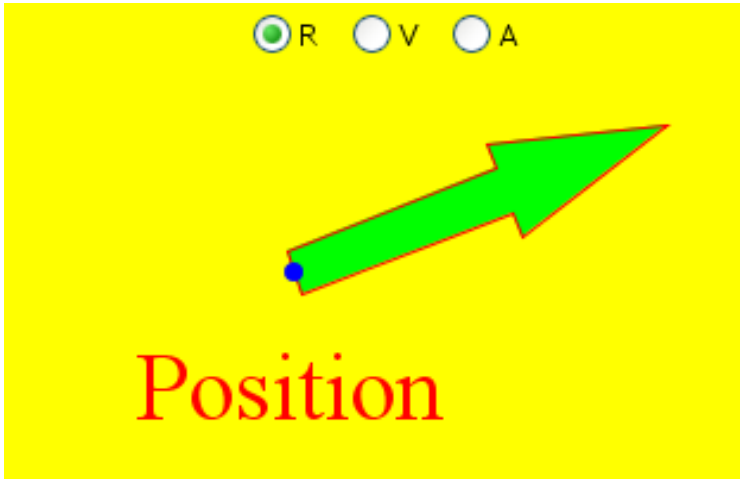

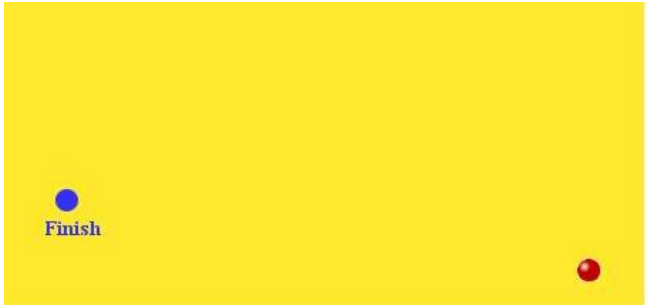

A

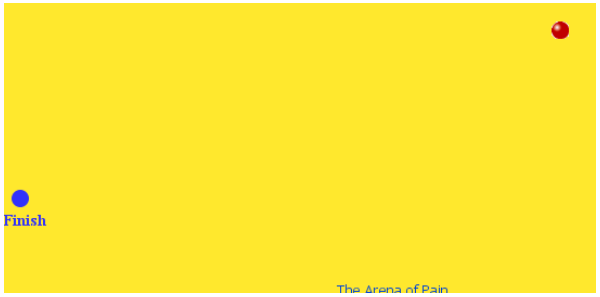

B

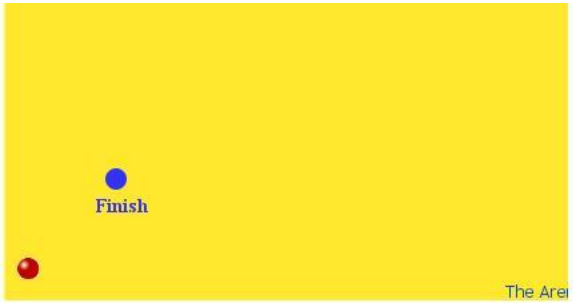

C

2.

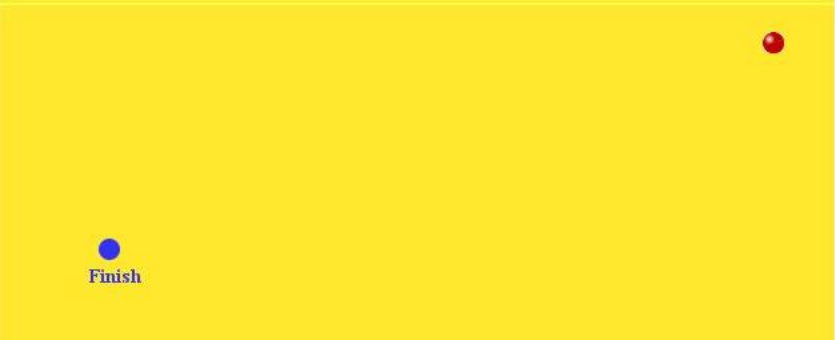

Which best describes how the red ball will move?

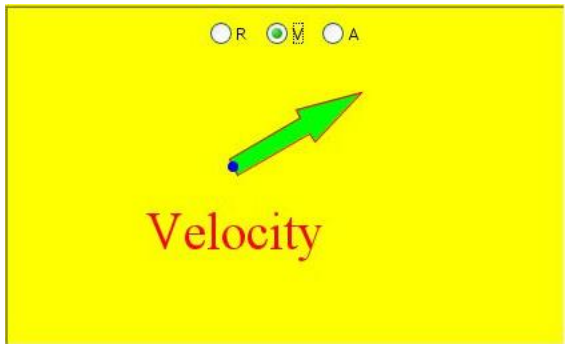

A. Up the page
B. Down the page
C. Toward the Finish
D. Away from the Finish
E. No way to predict

3.

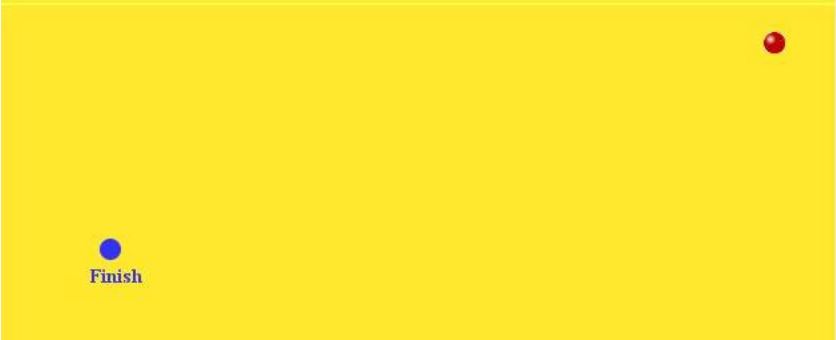

Which best describes how the red ball will move?

A. Up the page

B. Down the page

C. Toward the Finish

D. Away from the Finish

E. No way to predict

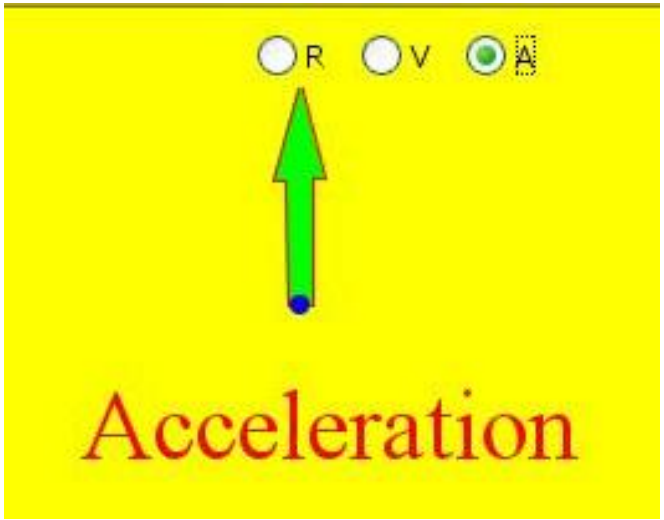

4.

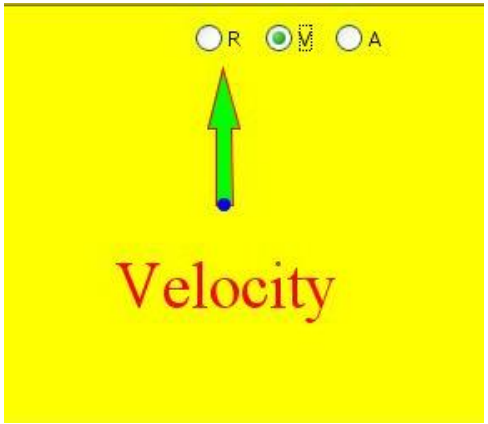

If you made the ball up down the page with this velocity vector, and the changed the acceleration to this vector, what would the ball do?

A. Change direction and go down the page immediately

B. Go up the page faster

C. Go up the page slower

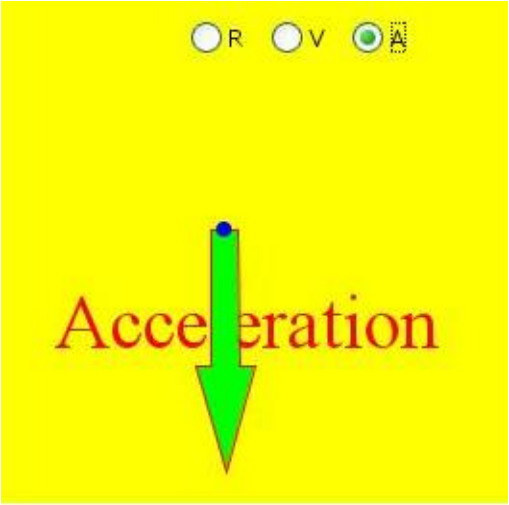

Pendulum Lab
Activity 1

Learning Goals: Students will be able to:

•Design experiments to describe how variables affect the motion of a pendulum.

•Use a photogate timer to determine quantitatively how the period of a pendulum depends on the variables you described.

I plan to have the sim open to demonstrate the answers, but I have included the results from the photogate timer just for precise evidence.

Trish Loeblein updated 7/20/2008

1.

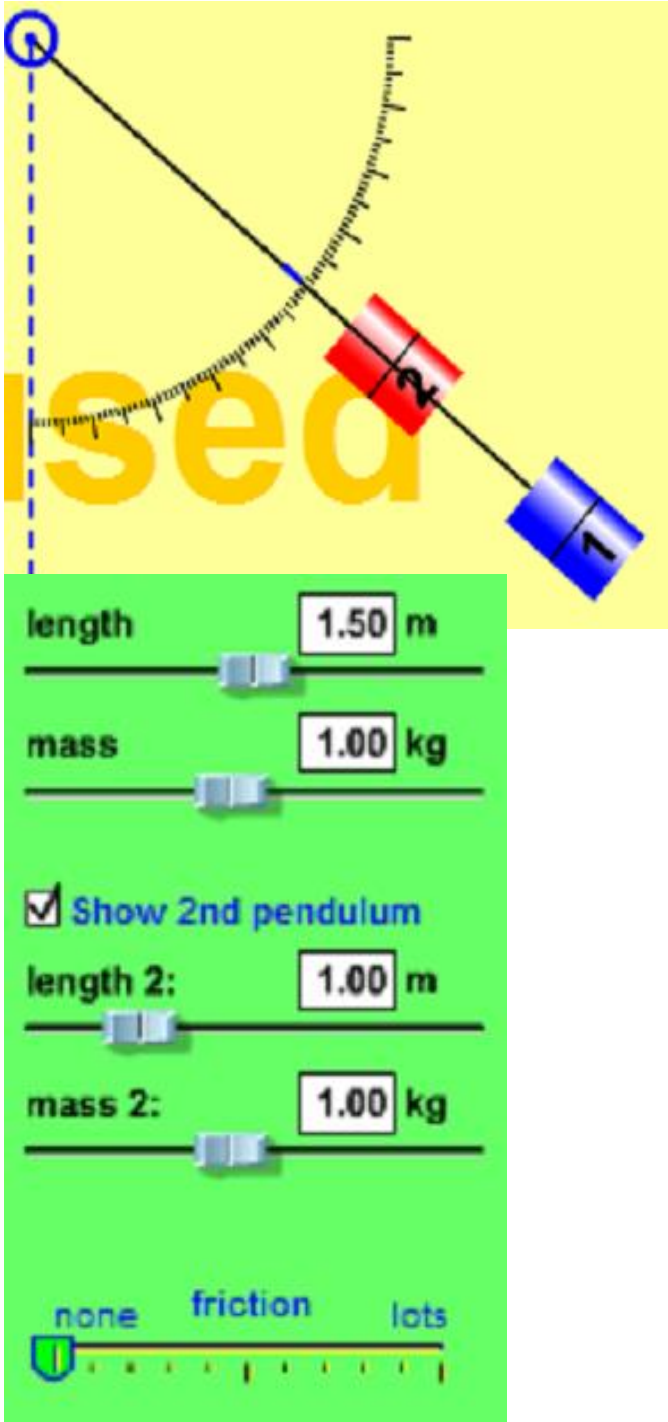

Which one swings faster?

A. They go the same speed

B. 1 is faster

C. 2 is faster

Answer to 1

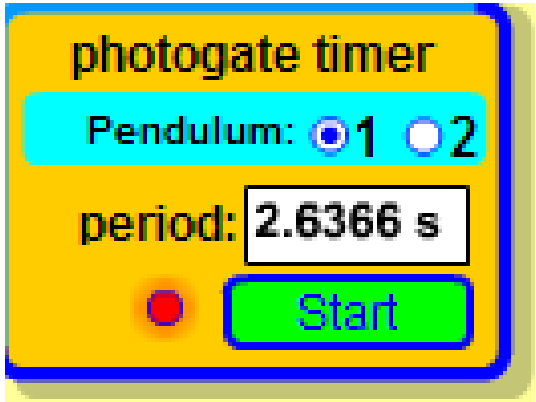
photogate timer
Pendulum: 1 2
period: 2.6366 s
Start

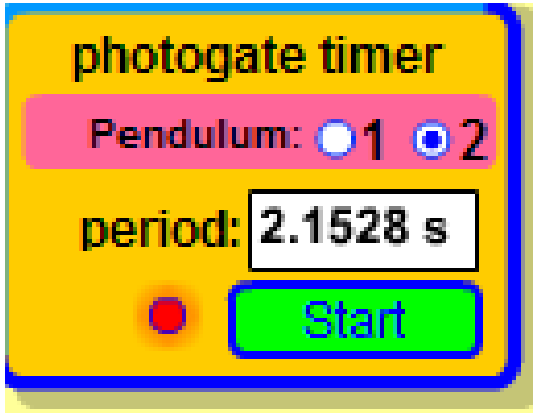
photogate timer
Pendulum: 1 2
period: 2.1528 s
Start

2.

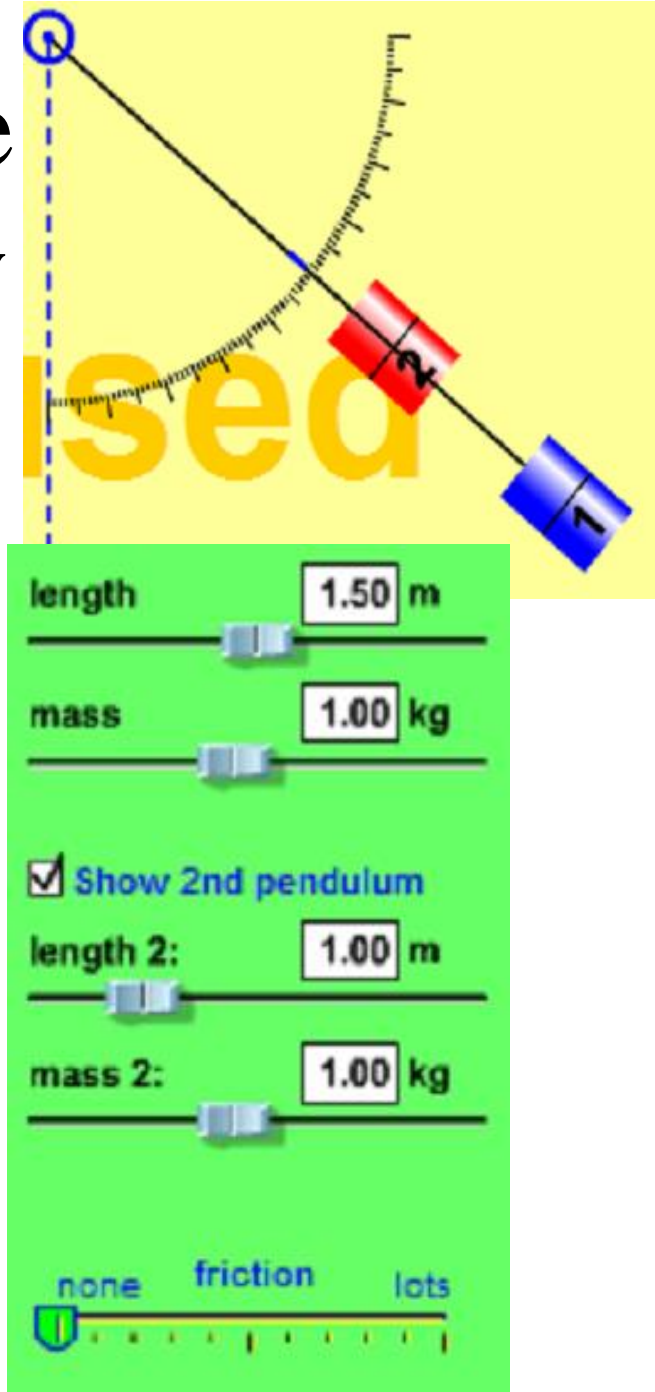

What is true about the maximum angle as they swing left?

A. They have the same max angle

B. 1 swings to a greater angle

C. 2 swings to a greater angle

3.

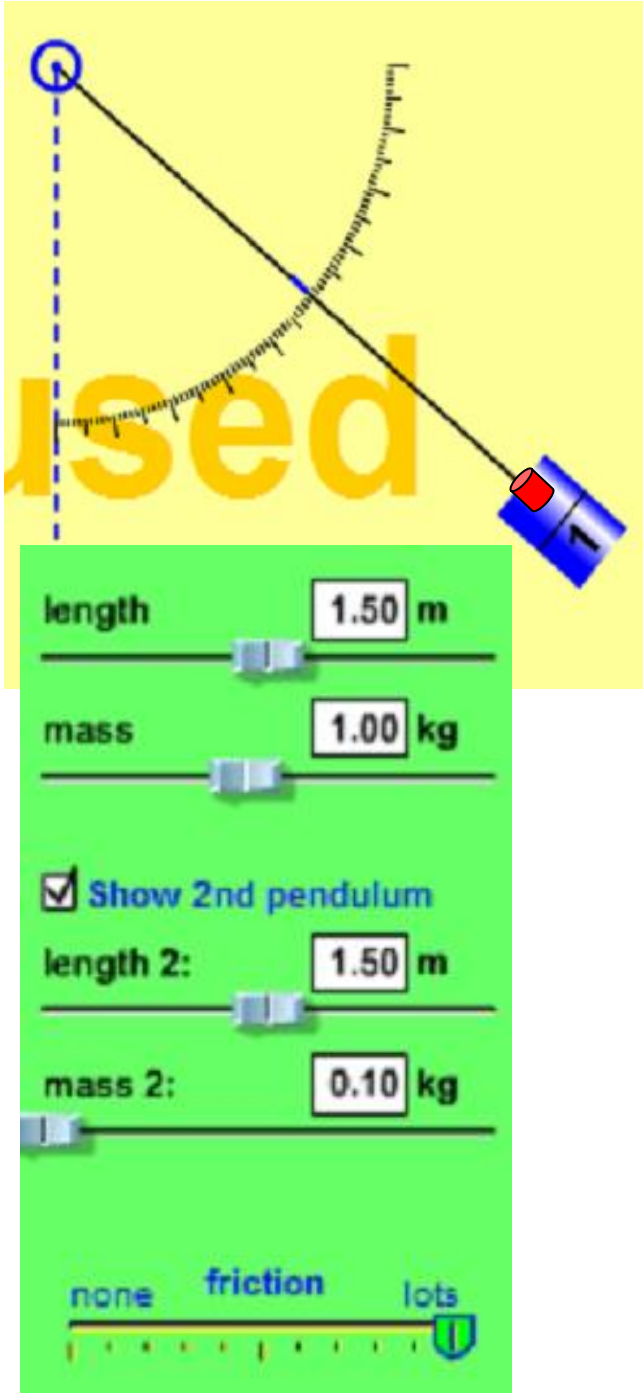

What will be the differences in the swinging patterns?

A. There are no differences

B. 1 swings higher; stops last

C. 1 swings higher; stops first

D. 1 swings lower; stops first

E. 1 swings lower; stops last

4.

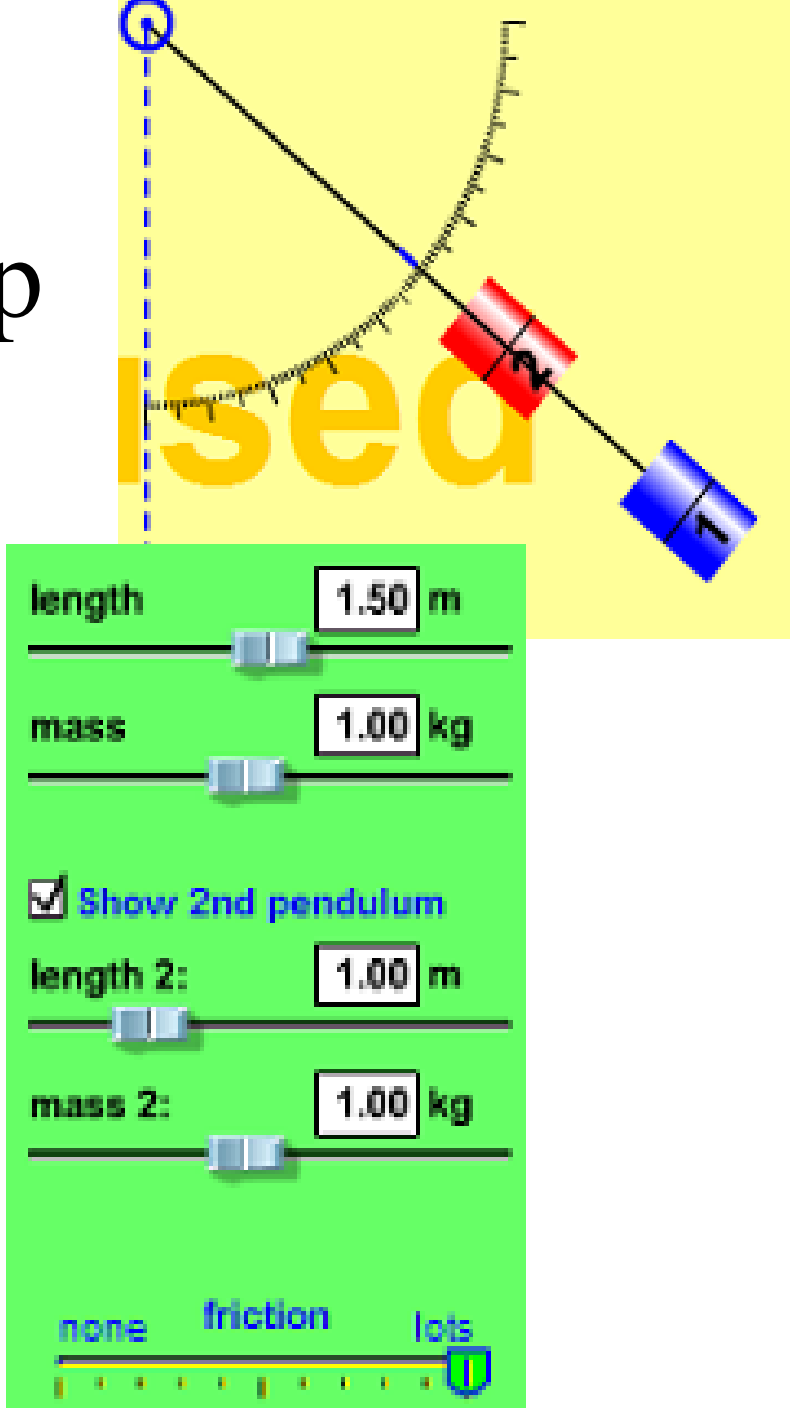

Which one will stop first?

A. They stop at the same time

B. 1 stops first

C. 2 stops first

5.

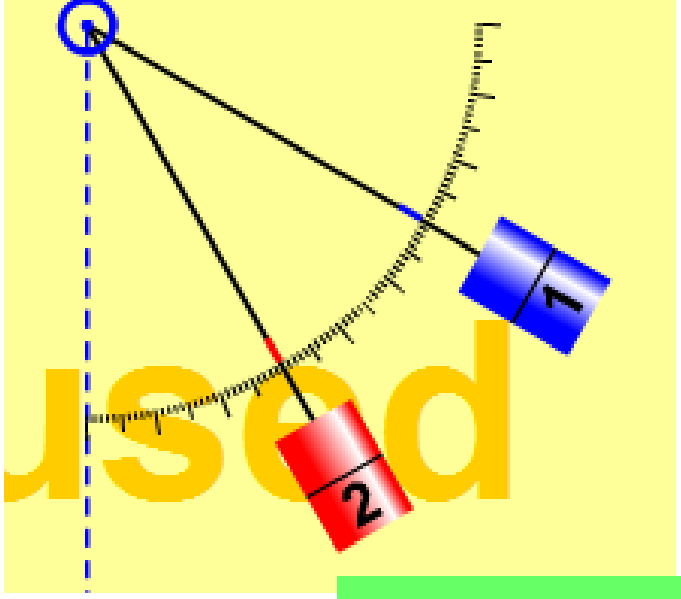

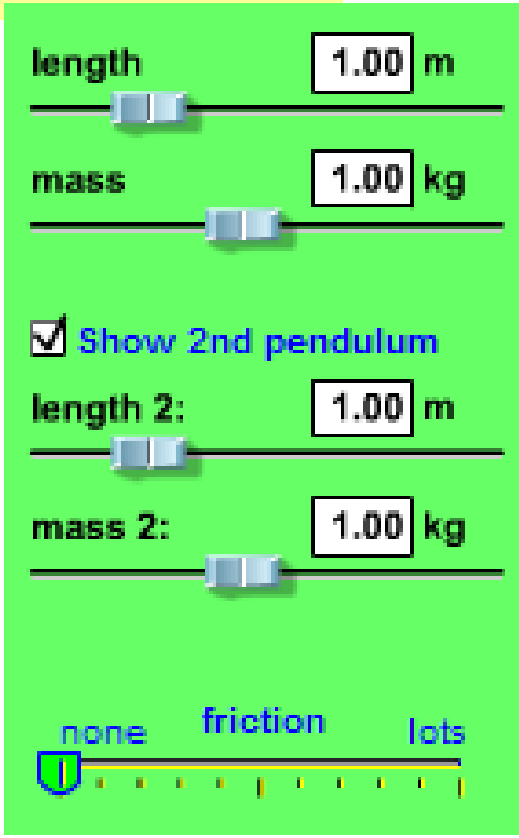

Which has the shortest period?

A. They have equal periods

B. 1 has a shorter period

C. 2 has a shorter period

Answer to 5

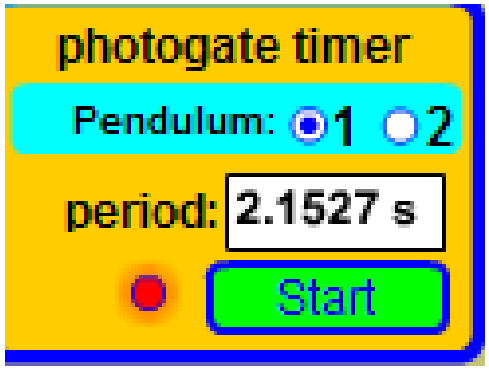
photogate timer
Pendulum: 1 2
period: 2.1527 s
Start

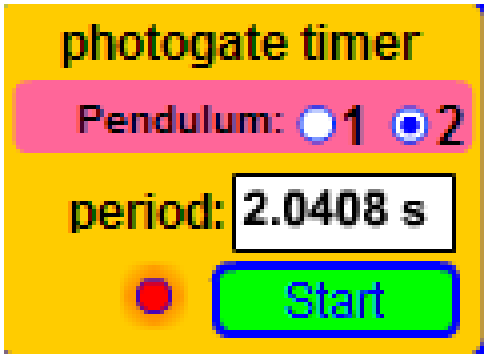
photogate timer
Pendulum: 1 2
period: 2.0408 s
Start

Balloons and Buoyancy Activity

Learning Goals: Students will be able on a molecular level to

1. Explain why a rigid sphere would float or sink.
2. Determine what causes helium balloon to rise up or fall down in the box.
3. Describe the differences between the hot air balloon, rigid sphere, and helium balloon.
4. Explain why a hot air balloon has a heater.

Teacher note: If you are going to use the simulation to demonstrate, remember that Reset only clears the box of particles, it does not change any settings.

Trish Loeblein phet.colorado.edu

Would you expect the rigid sphere to float or sink?

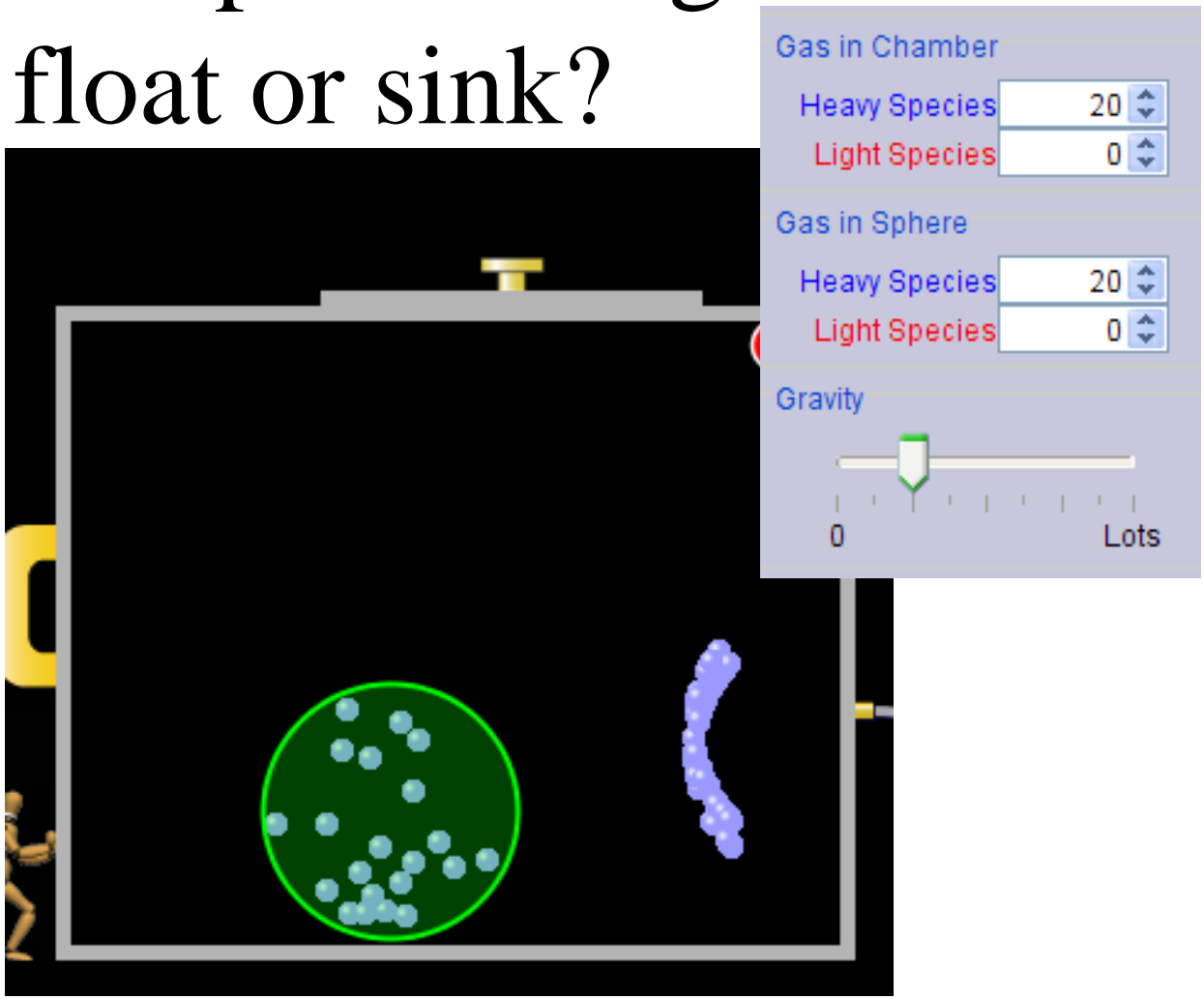

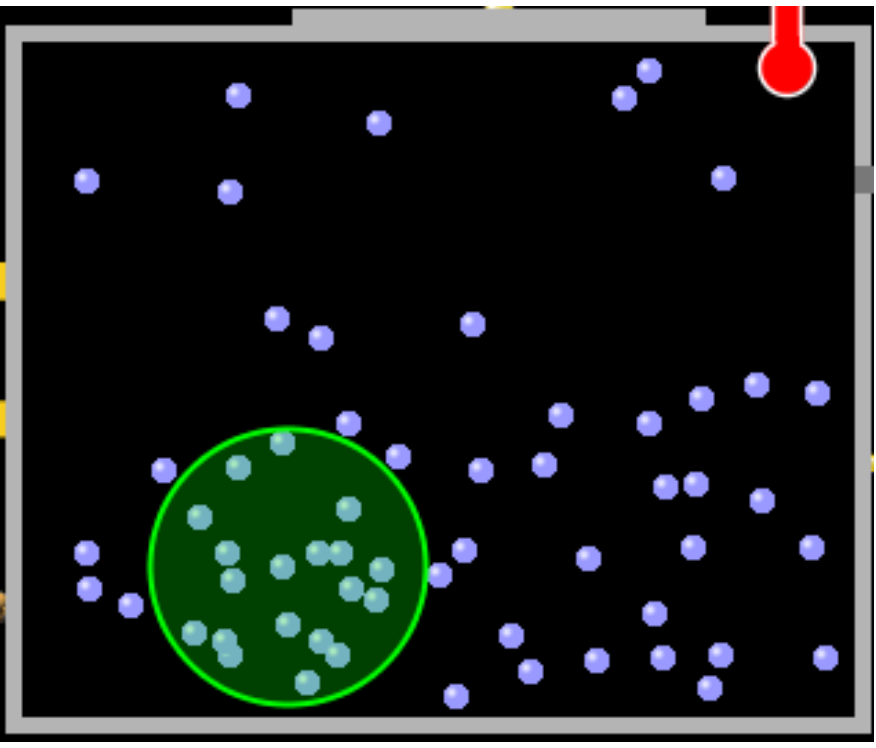

A. Sink

B. Float

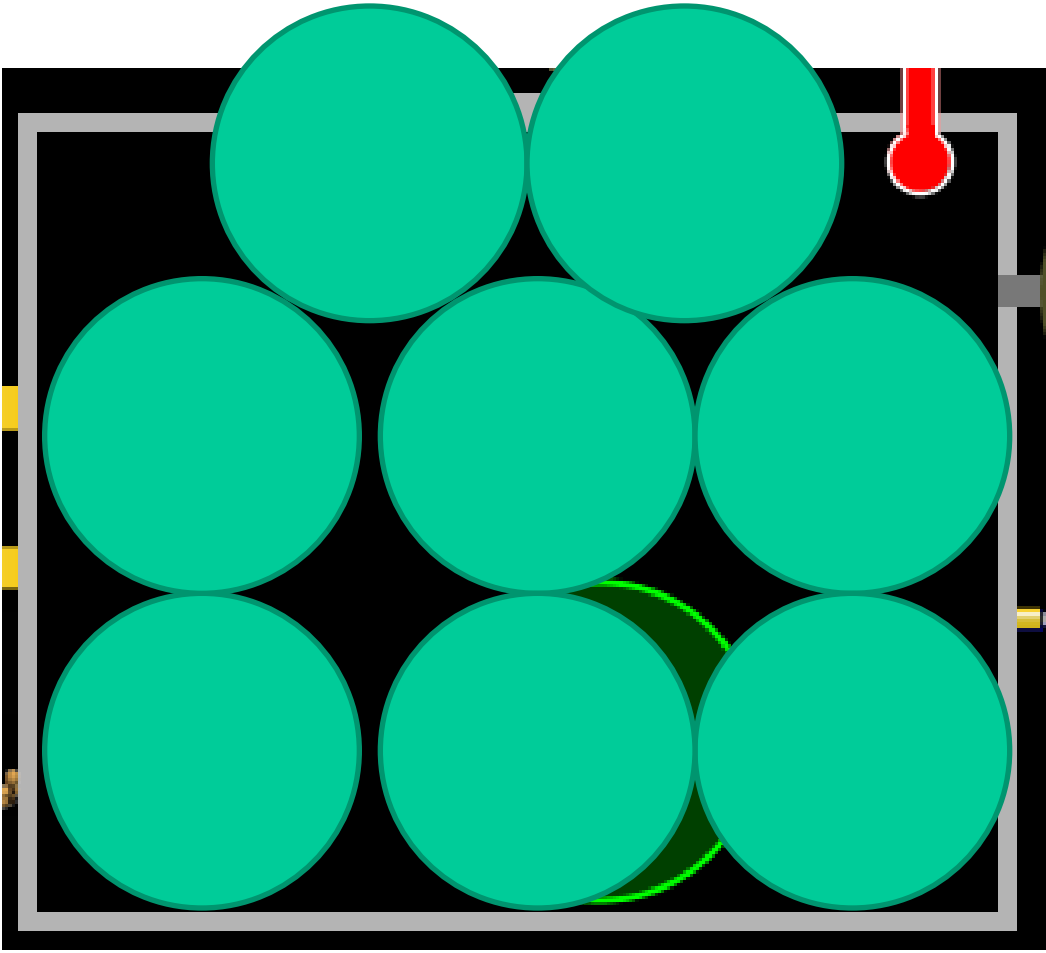

The container is about 8 times larger so the density is much greater in the sphere

Would you expect the rigid sphere to float or sink?

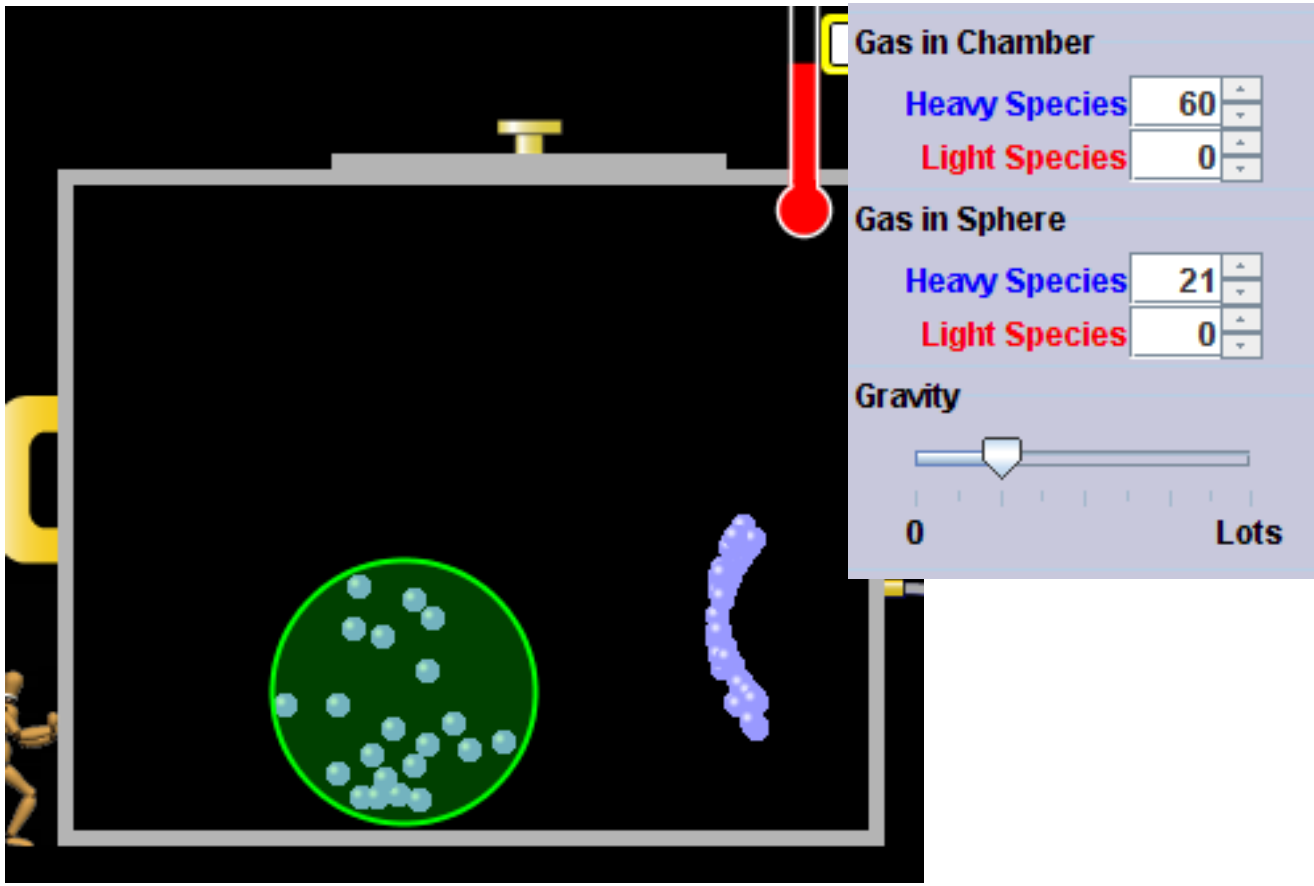

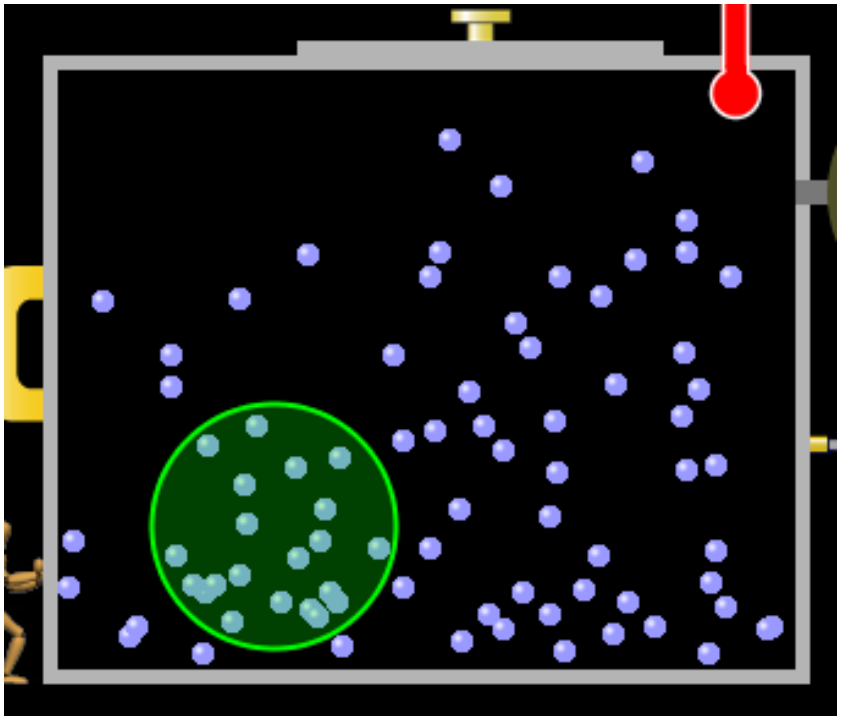

A. Sink

B. Float

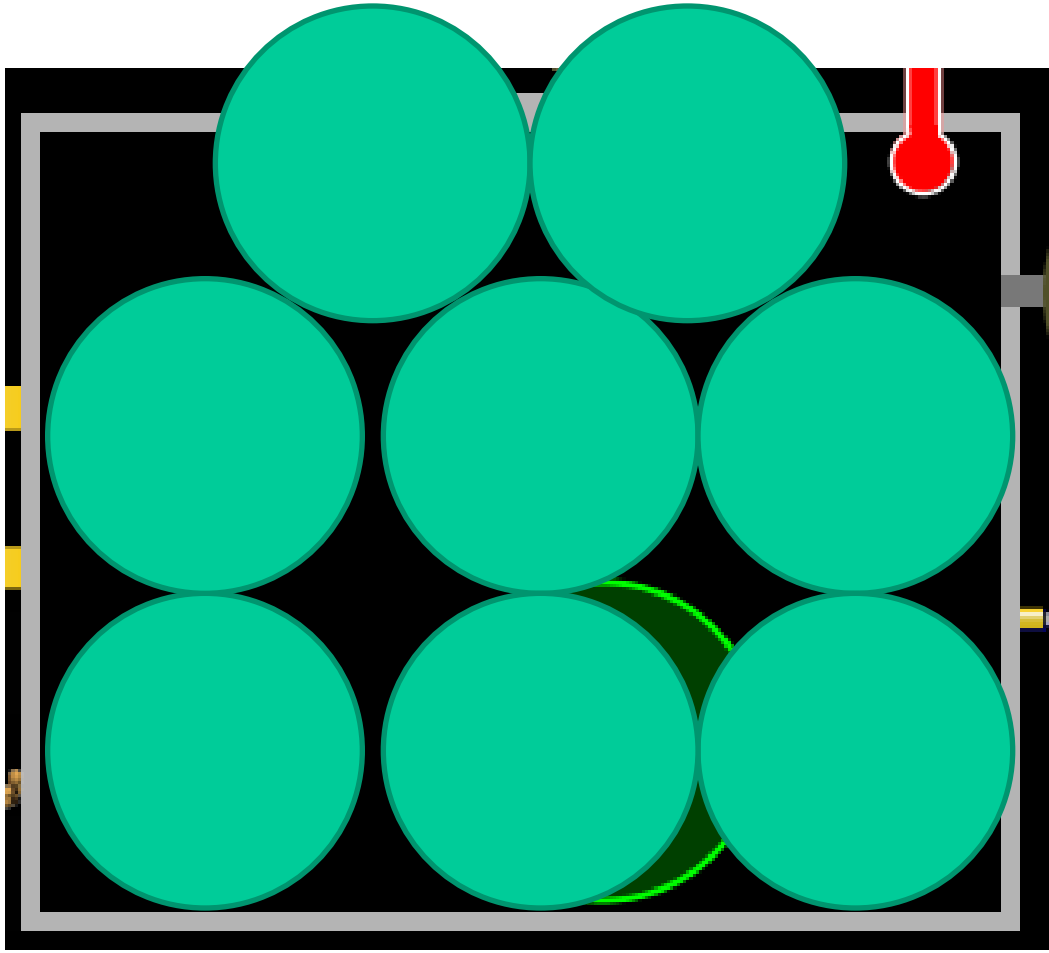

The container density would be about 60/8 = 7.5 and 20/1 because the box is about 8 times larger. The more dense sphere would sink

What will the hydrogen balloon do?

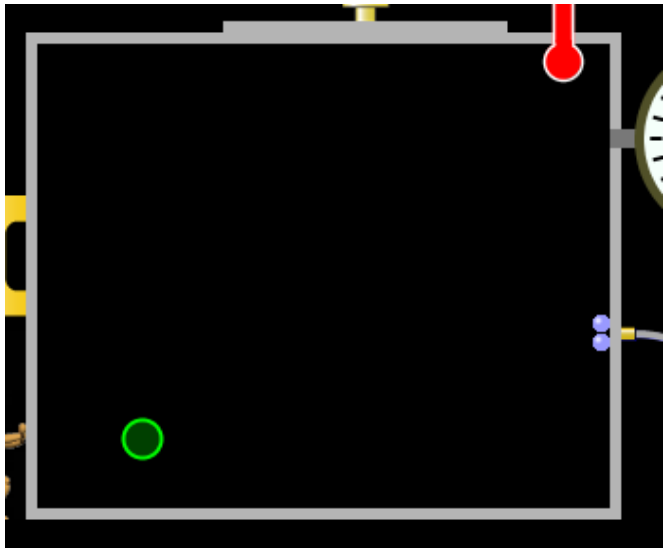

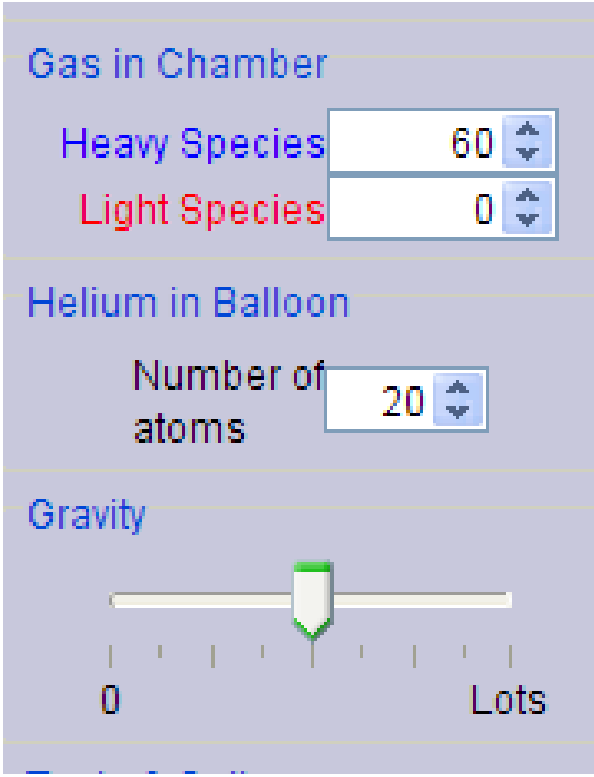

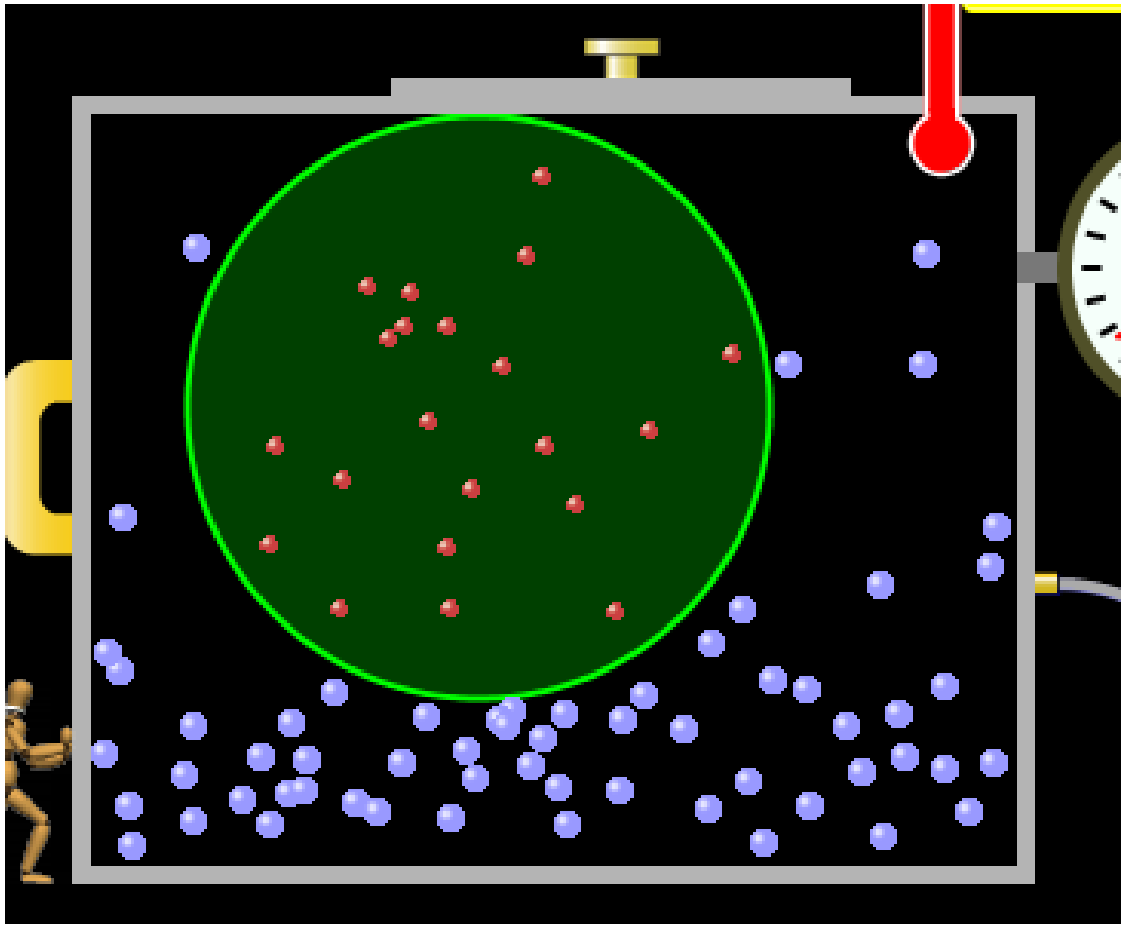

A. Expand and float

B. Expand and sink

C. Stay the same size and float

D. Stay the same size and sink

What will the hydrogen balloon do?

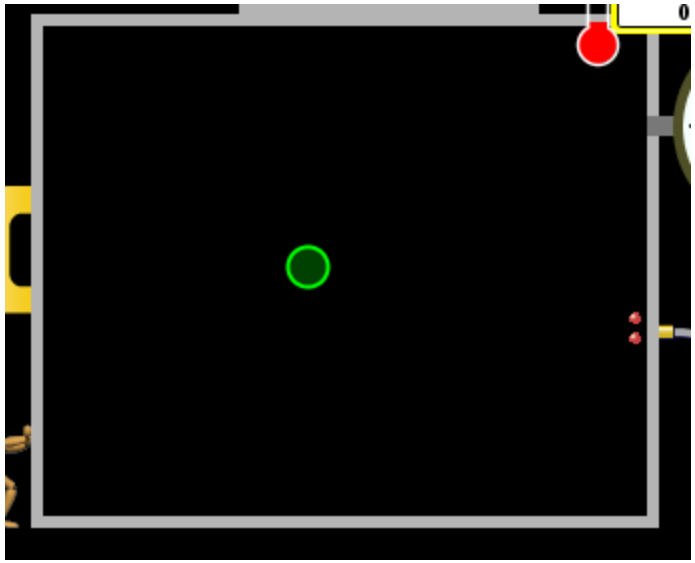

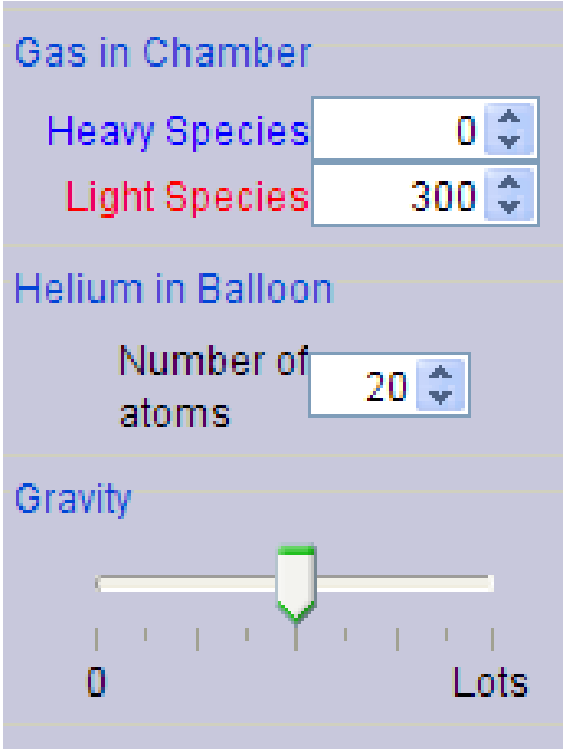

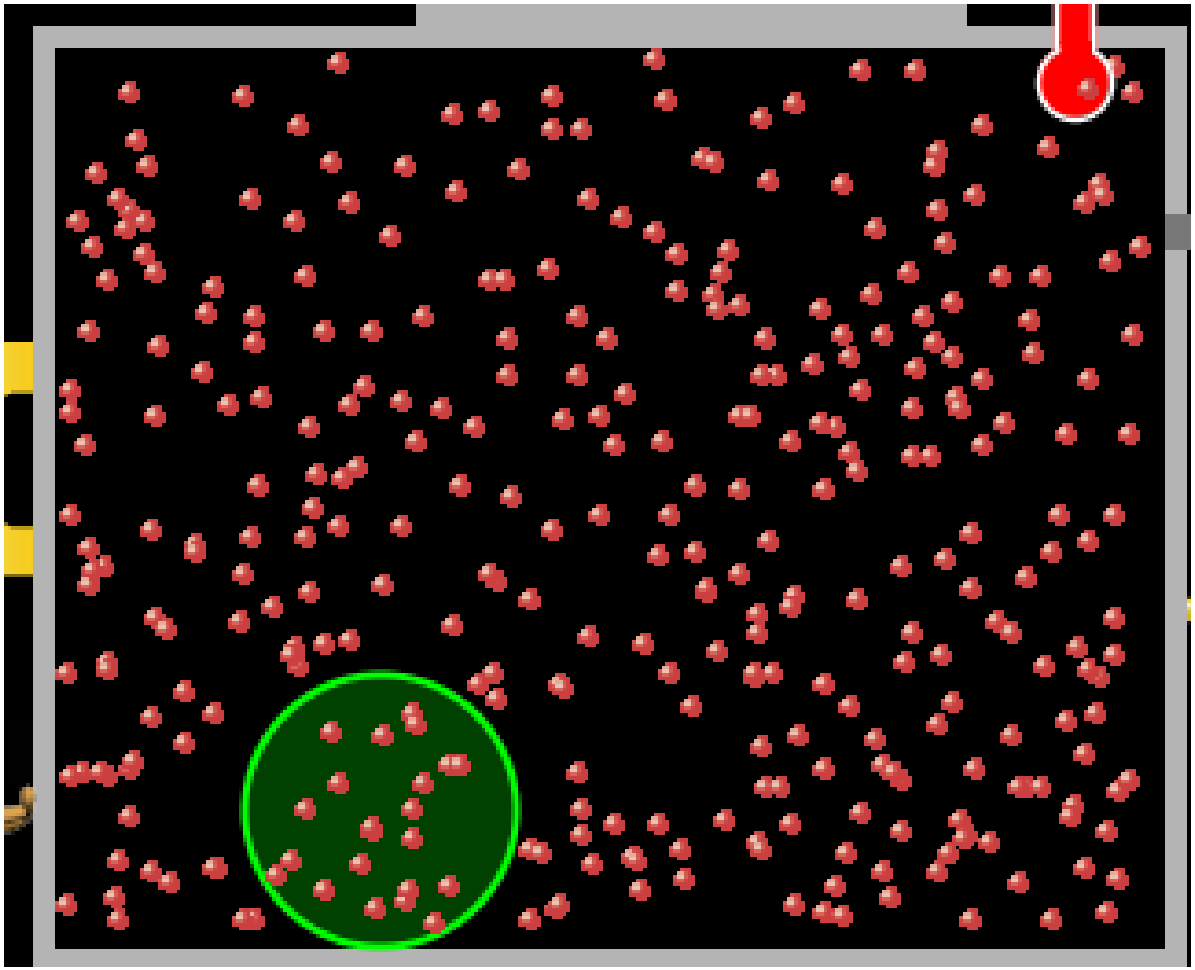

A. Expand and float

B. Expand and sink

C. Stay the same size and float

D. Stay the same size and sink

Discussion: Would the results be different if the outside molecules were the heavier species?

answer

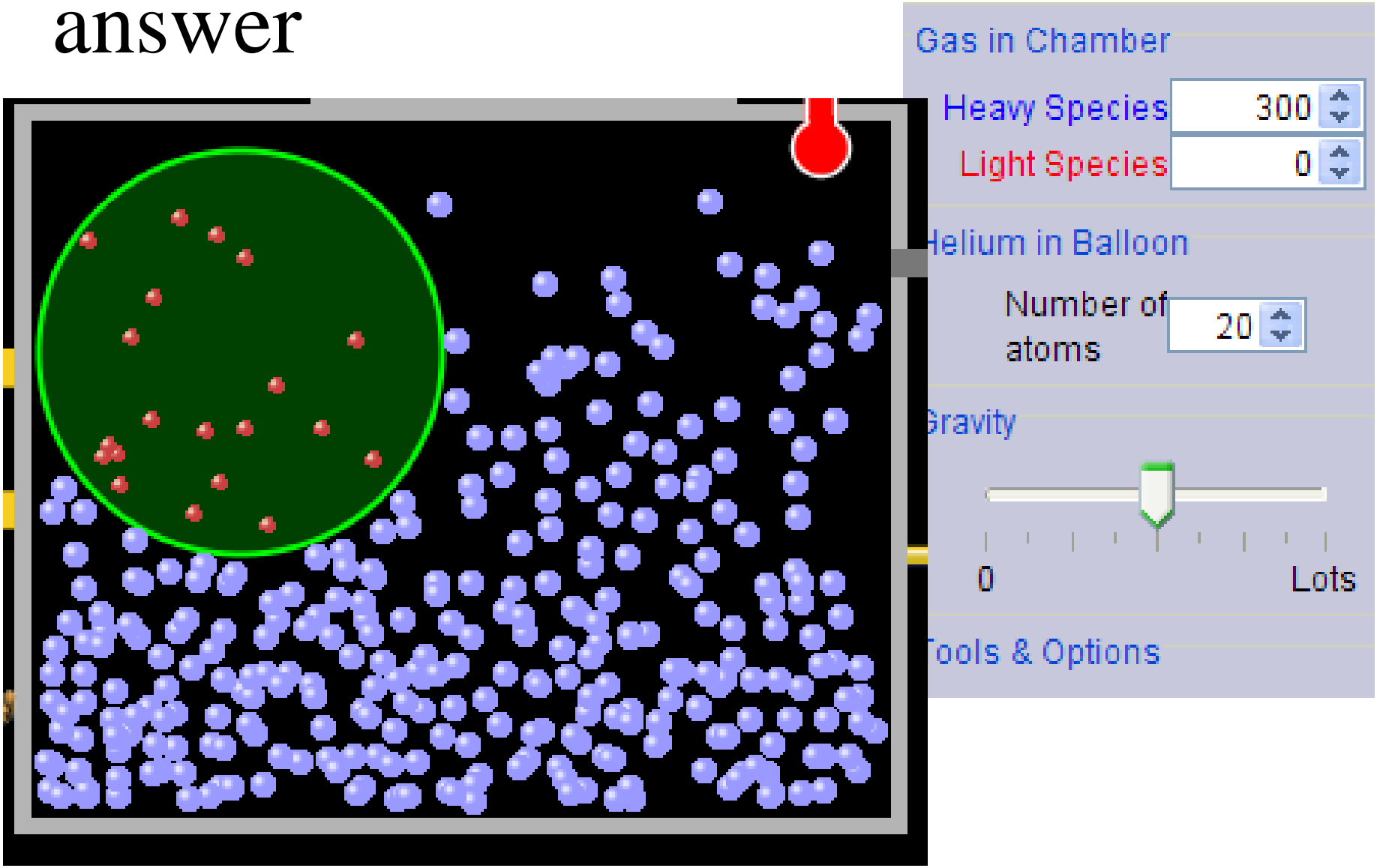
Gas in Chamber
Heavy Species
300
Light Species
0
Helium in Balloon
Number of atoms
20
Gravity
0
Lots
Tools & Options

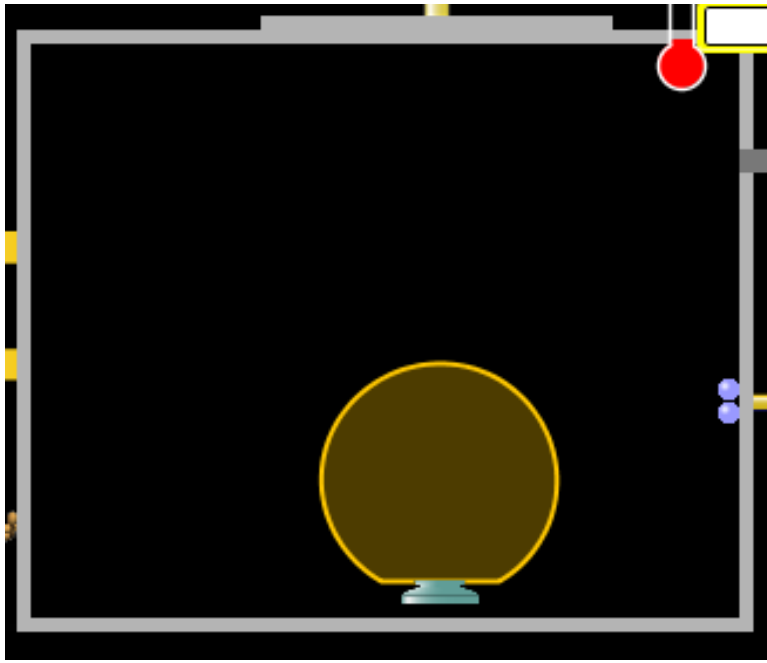

Would you expect the hot air balloon to float or sink?

A.Sink

B.Float

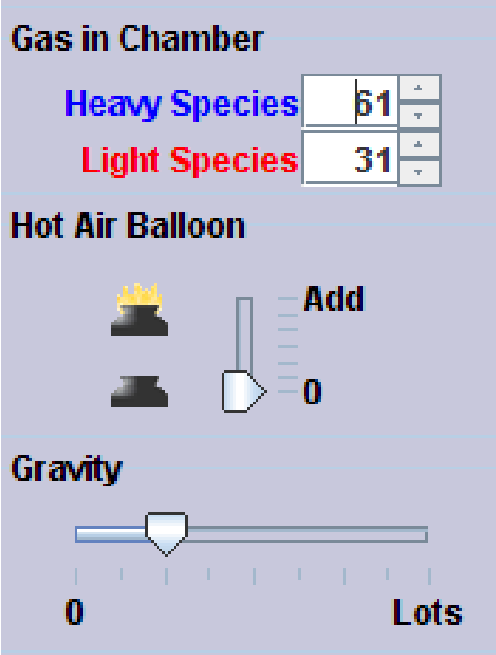

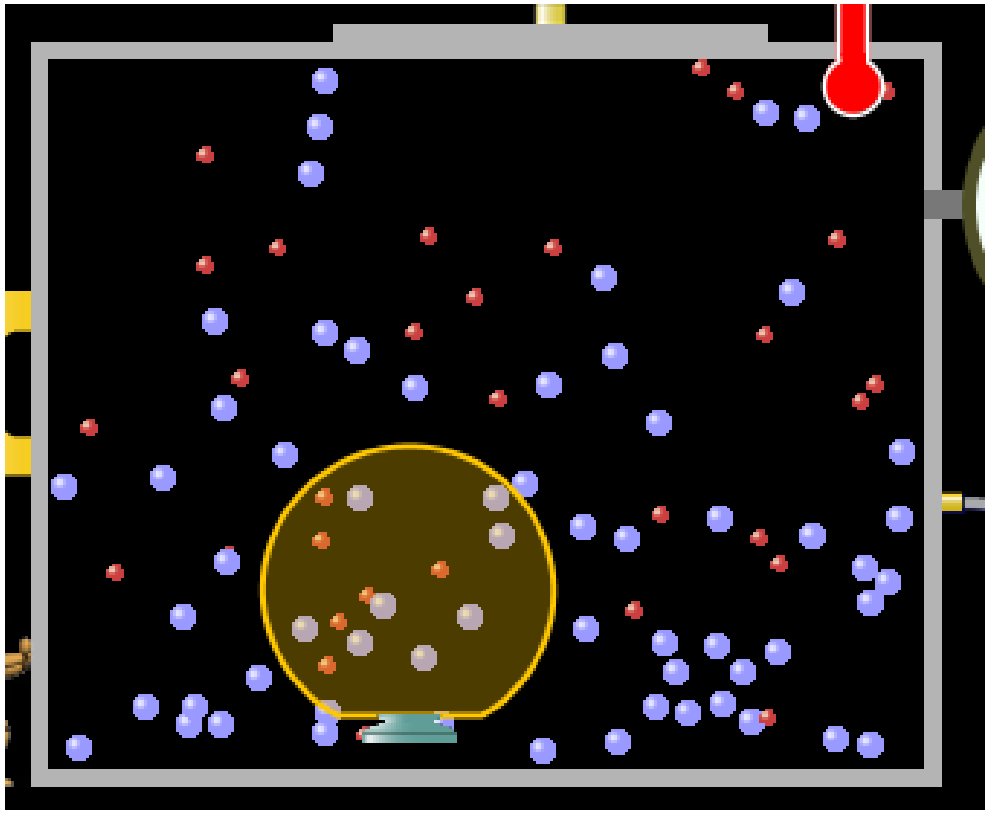

Discussion: Would there be a molecular combination that would allow the balloon to float?

Why did the hot air balloon float after the heater was used?

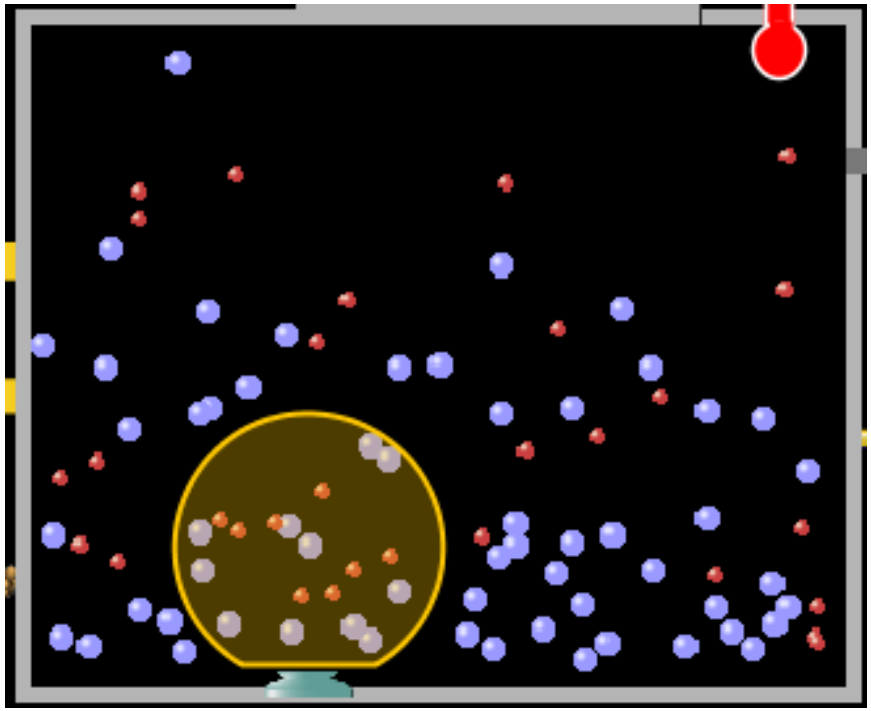

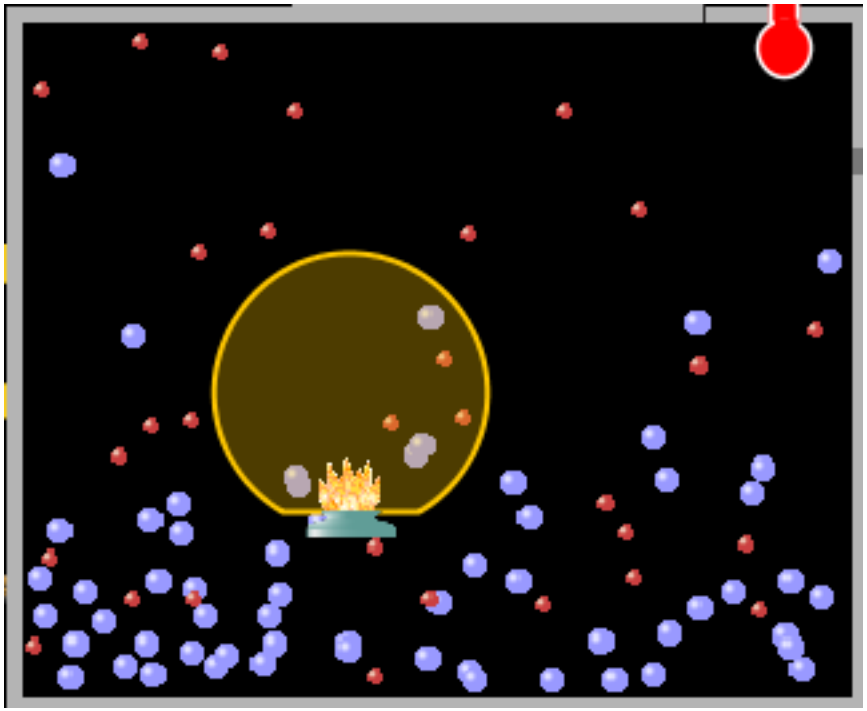

Discussion question

Ladybug Motion 2D Activity

Learning Goals: Students will be able to draw motion vectors (position, velocity, or acceleration) for an object is moving while turning.

Open ***Ladybug Motion 2D*** and ***Ladybug Revolution*** before starting the questions.

Trish Loeblein July 2009

phet.colorado.edu

1. What could the **position** and **velocity** vectors look like?

A. 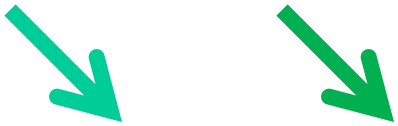

B. 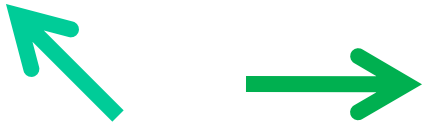

C. 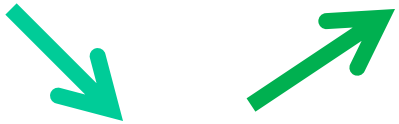

D. 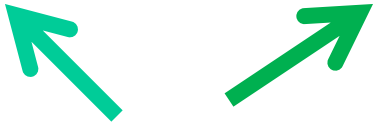

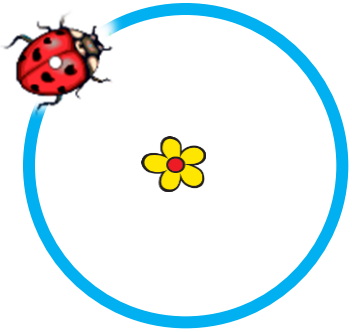

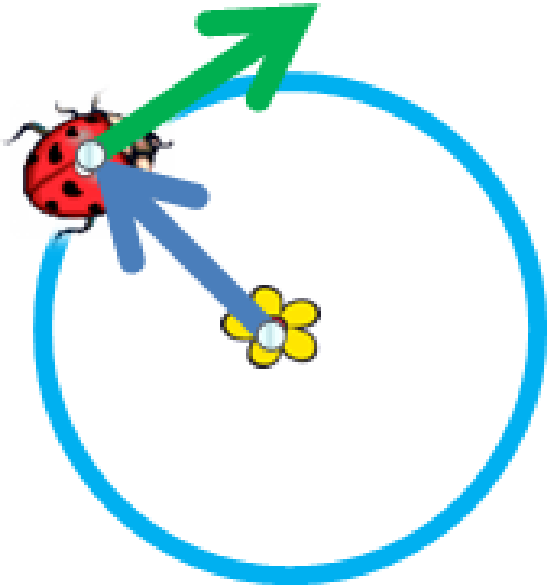

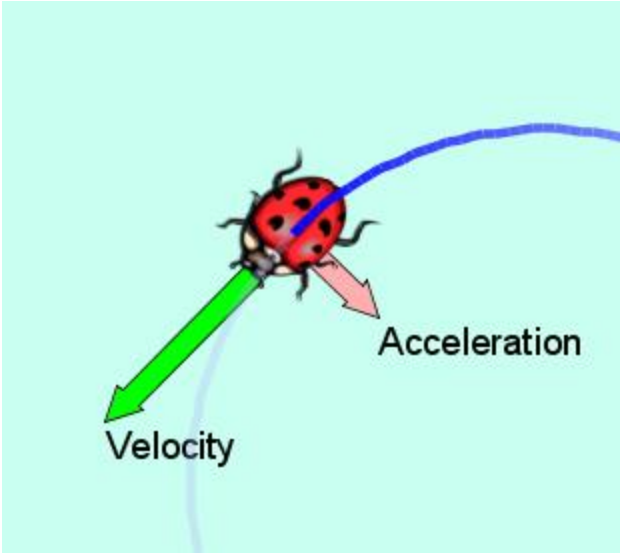

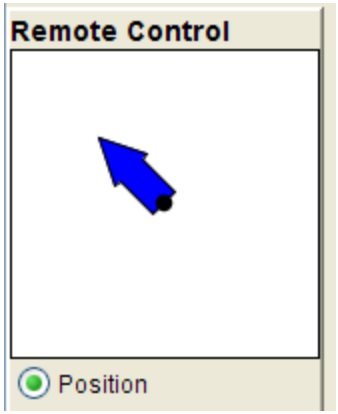

You could run the sim and discuss that in this situation the bug is traveling clockwise as opposed to counter clockwise in the sim. The velocity vector could be a different length depending on speed, but that the direction is correct.

2. What could the **acceleration** and **velocity** vectors look like?

A. 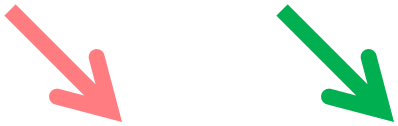

B. 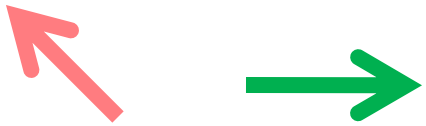

C. 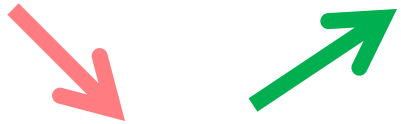

D. 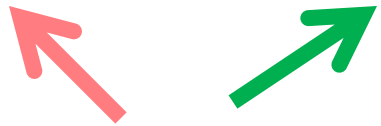

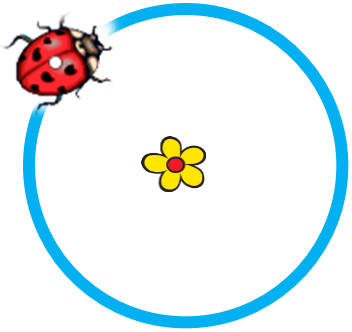

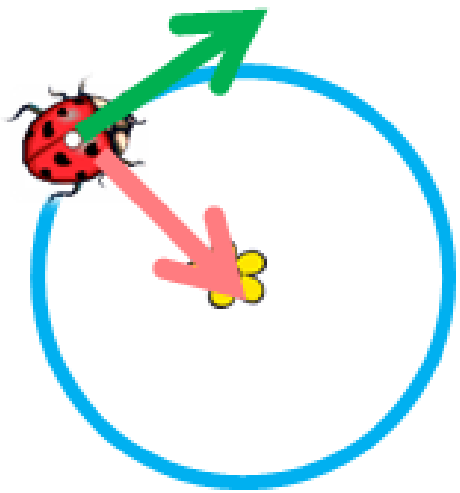

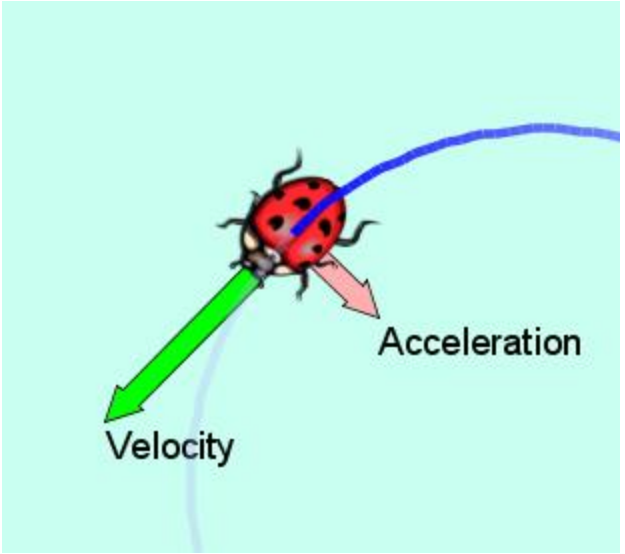

You could run the sim and discuss that in this situation the bug is traveling clockwise and that speed affects both velocity and acceleration vector length, but that the direction is correct.

3. What could the **position** & **acceleration** vectors look like?

A. 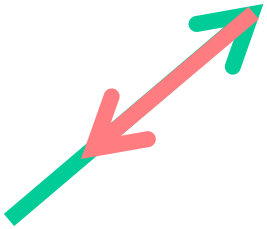

B. 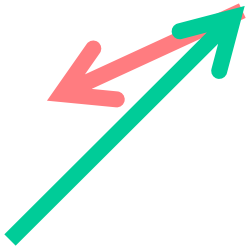

C. 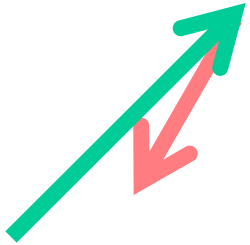

D. 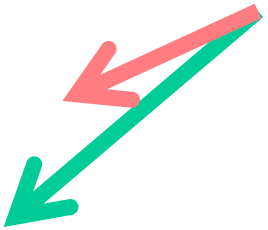

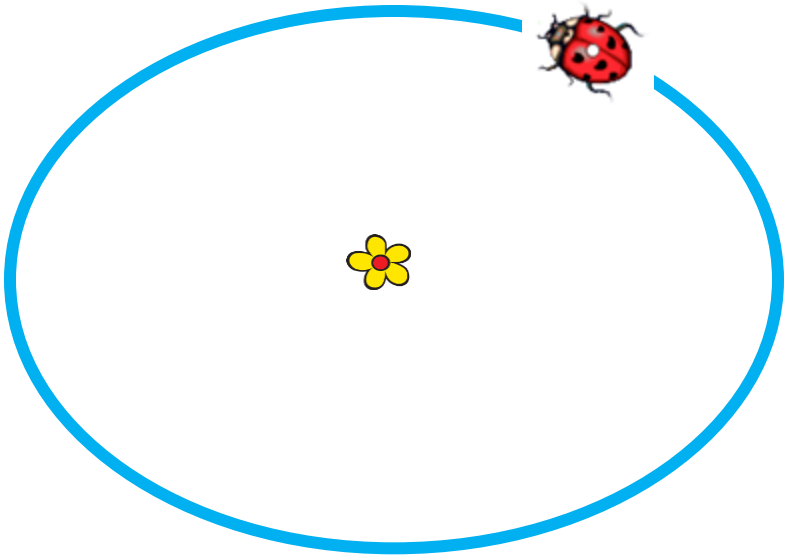

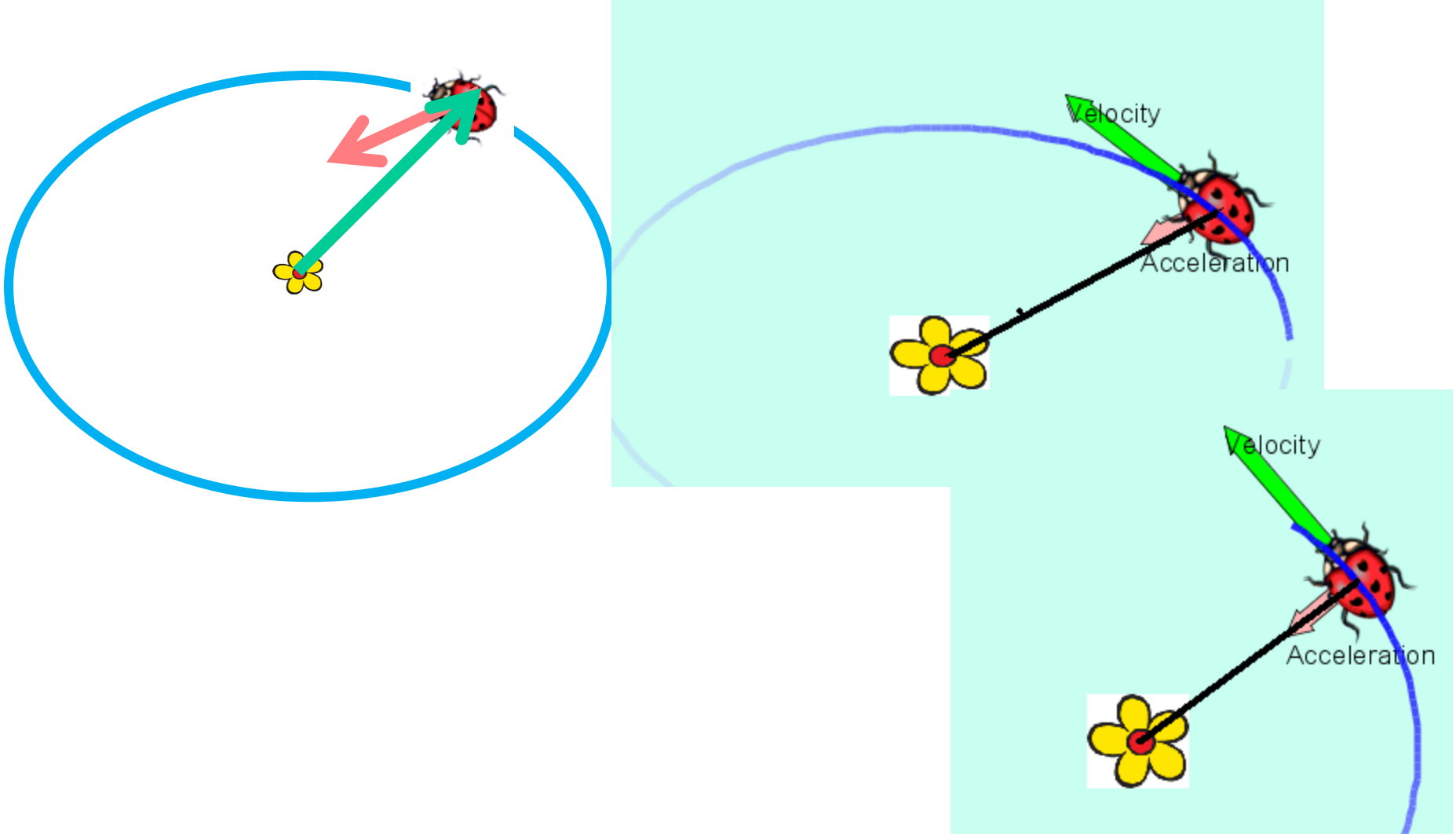

The acceleration would not be radial or the path would be circular. This is very difficult to see in the sim.

4. If you had two bugs moving in circles like this, what could the **velocity** vectors at point X vs point Y look like?

	X	Y
A	←	←
B	←	←
C	←	←
D	Any of the above	
E	None of the above are possible	

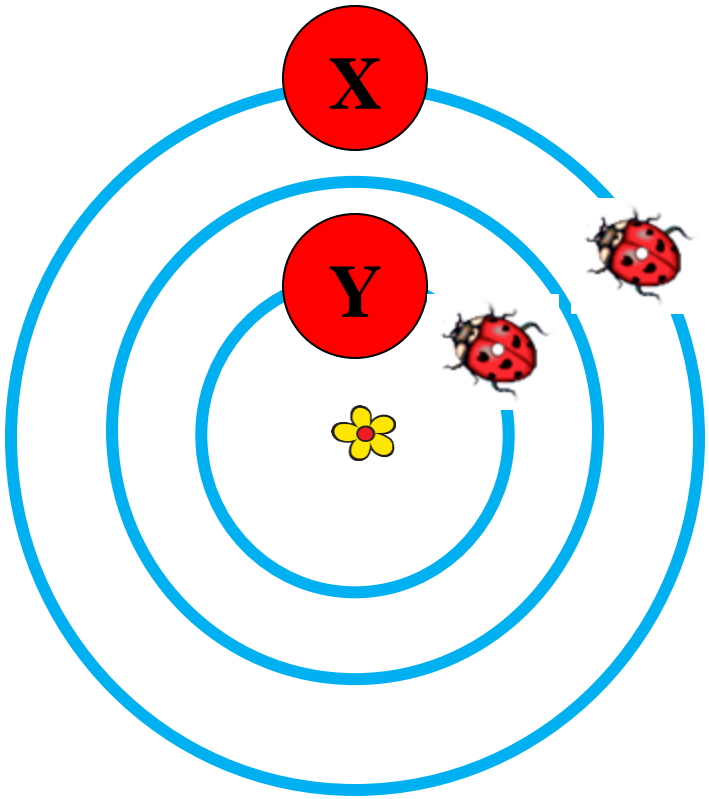

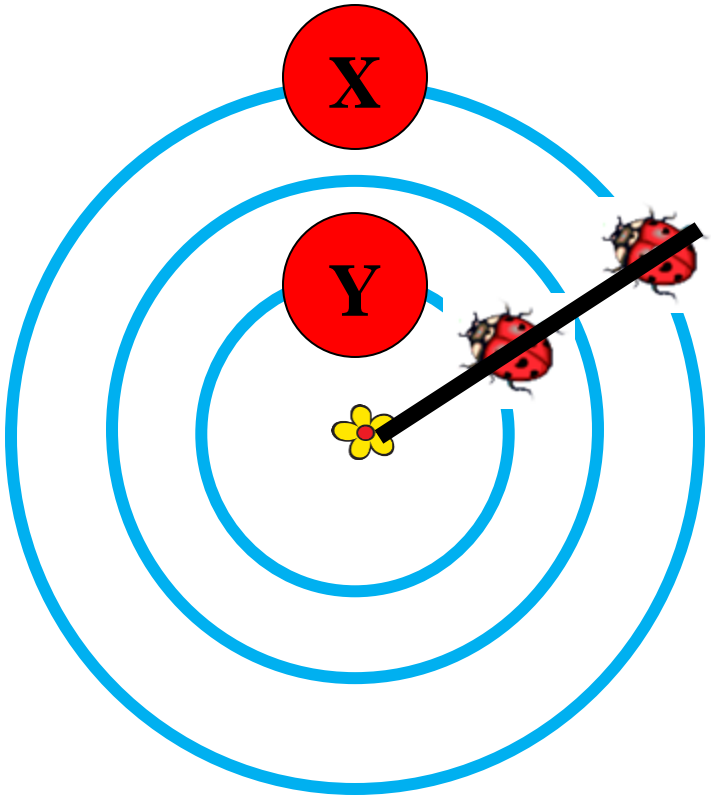

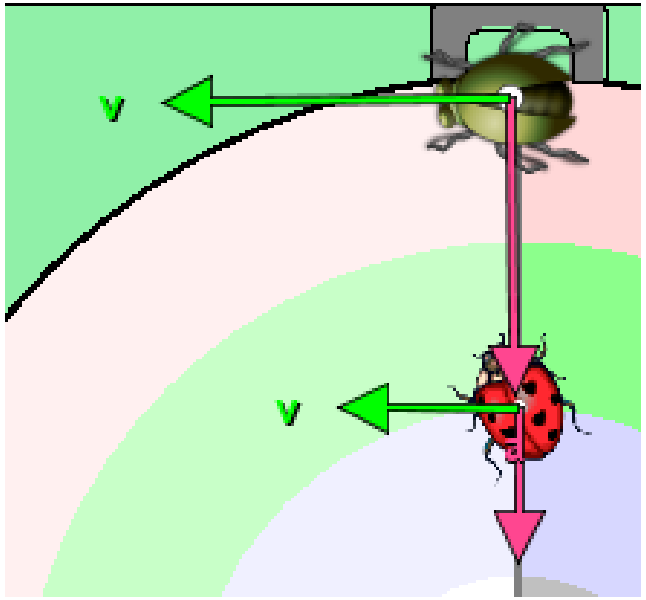

IF they were connected with a bar so they had to go around together, it would be like in Ladybug Revolution, but otherwise there is no way to know the vector length relationship, but the vectors would be parallel. I am thinking that the bugs might arrive at X and Y at different times.

Calculus Grapher for Physics Activity

Learning Goals: Students will be able to:

- Use the language of calculus to discuss motion
- Given a function sketch the derivative, or integral curves

Open ***Calculus Grapher and Moving Man before starting presentation***

Trish Loeblein July 2009

phet.colorado.edu

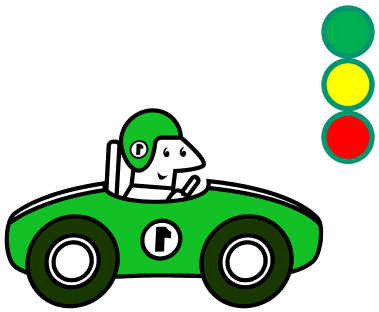

1. A car started from a stoplight, then sped up to a constant speed. This function graph describes his..

A. Position

B. Velocity

C. Acceleration

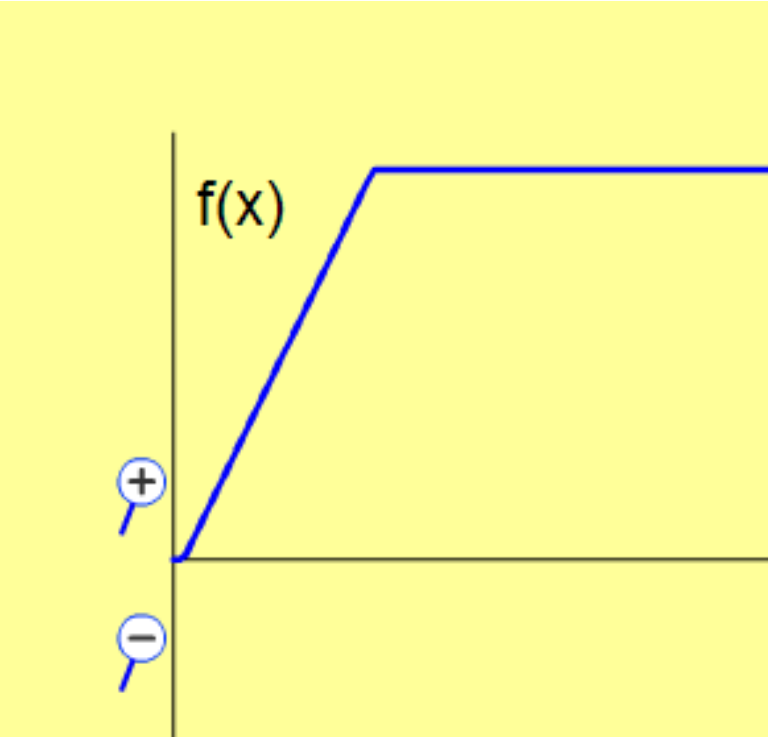

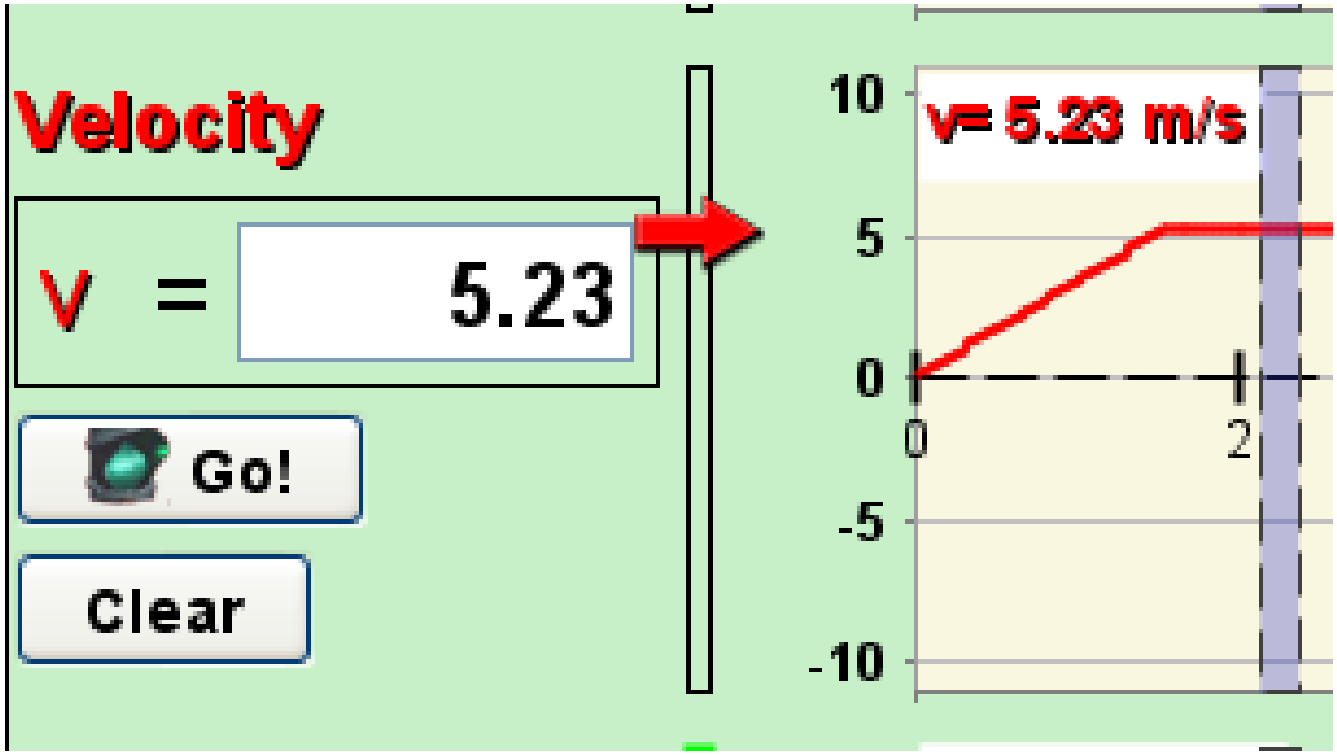

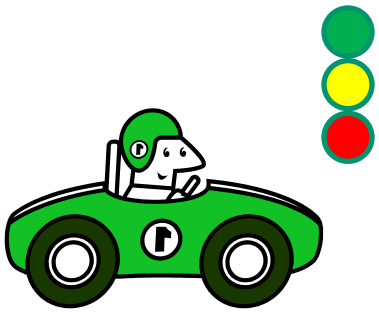

Use Moving man to show this: I set the acceleration at about 3 then paused the sim by the time the man got to the 4 spot, then I changed the acceleration to 0. If you have Moving man open with this type of scenario, you can use the grey bar to show that the speed was zero increasing and then constant.

2. To find out how far he traveled, you would use

A. Integral

B. Function

C. Derivative

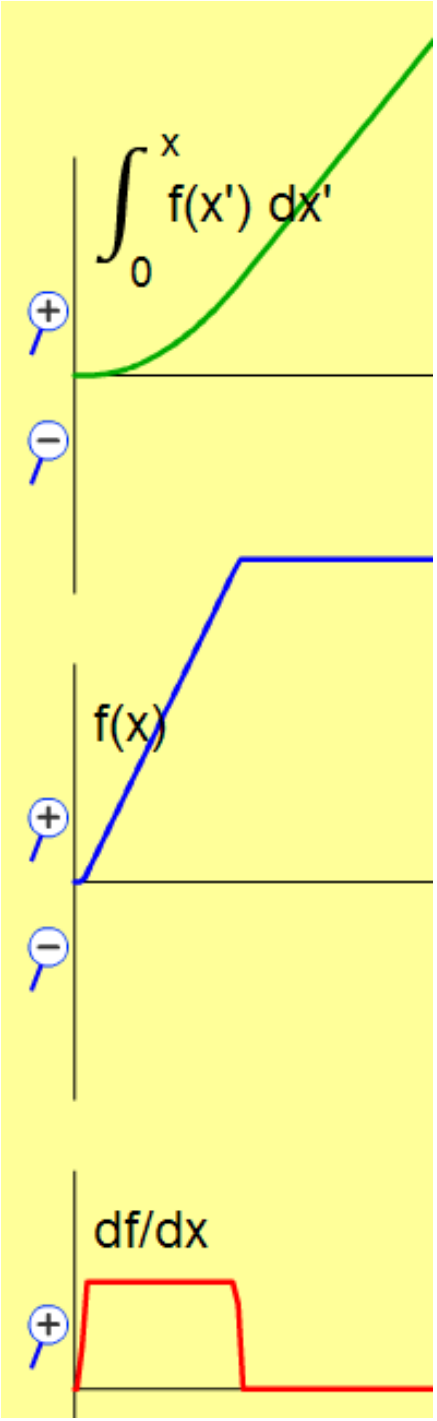

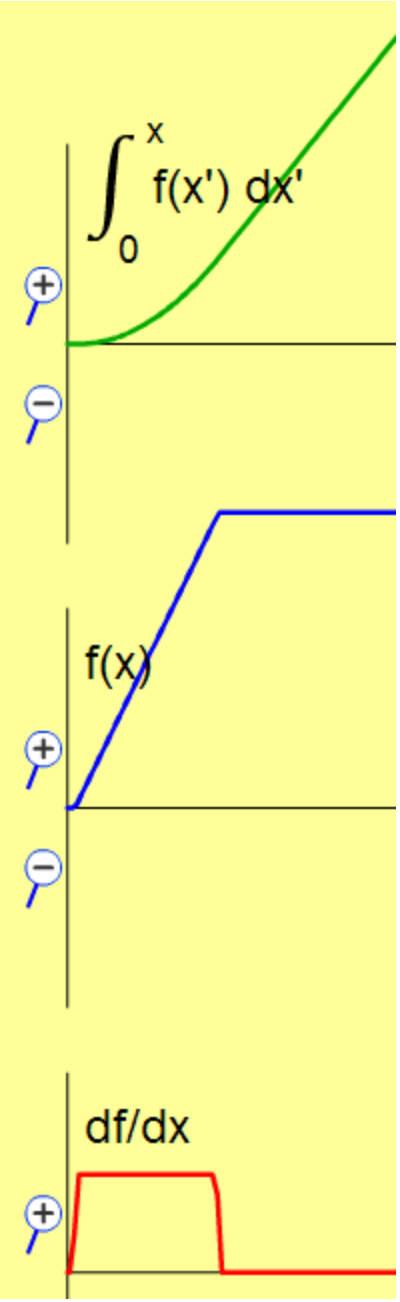

Use Moving Man **Replay** to show

Position is found by the integral curve

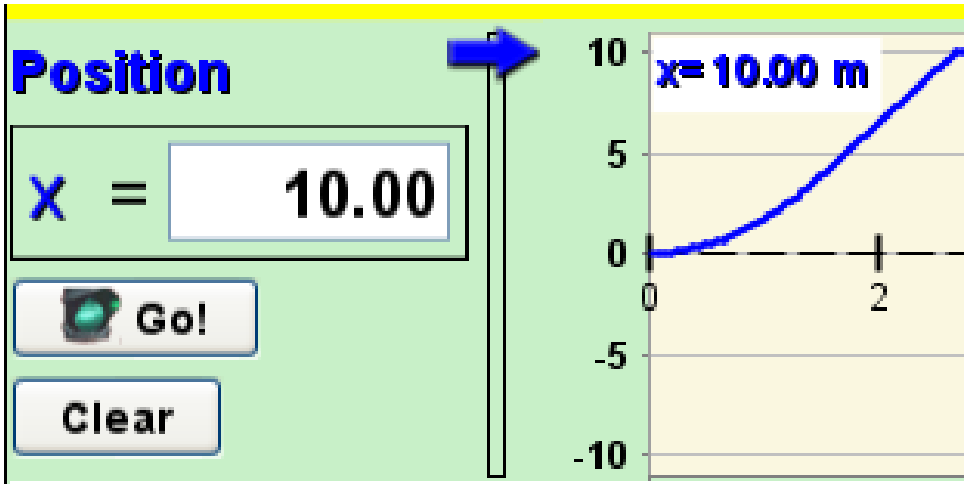

Derivative curve shows acceleration

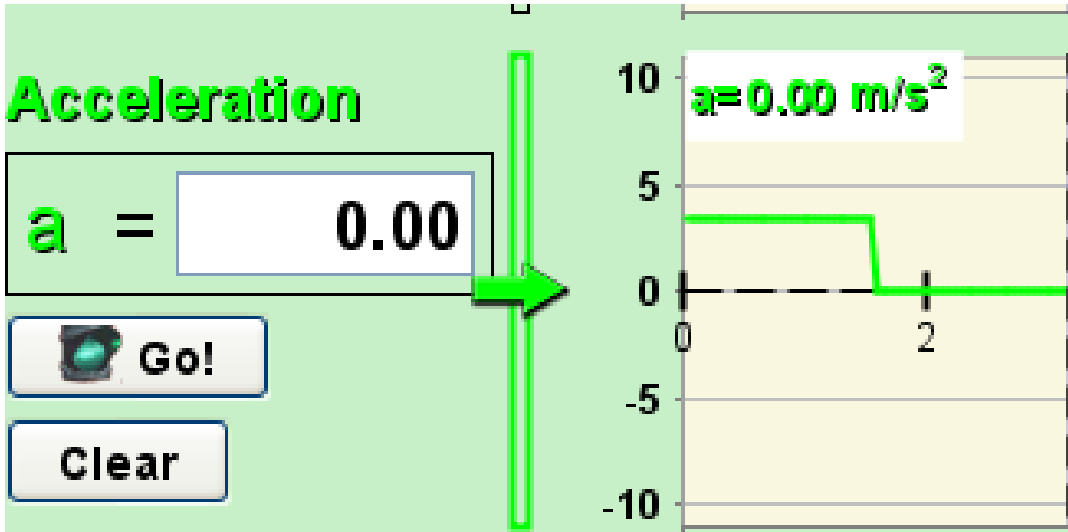

3. Your friend walks forward at a constant speed and then stops. Which graph matches her motion?

A. Position curve

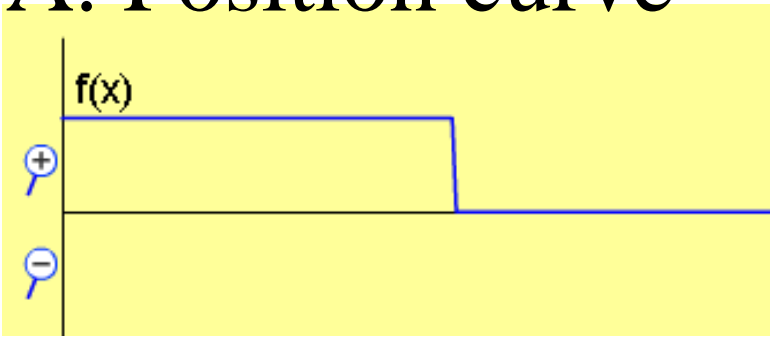

B. Velocity curve

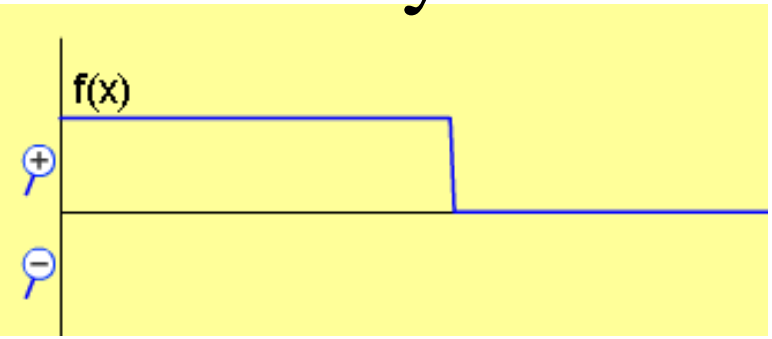

C. Position curve

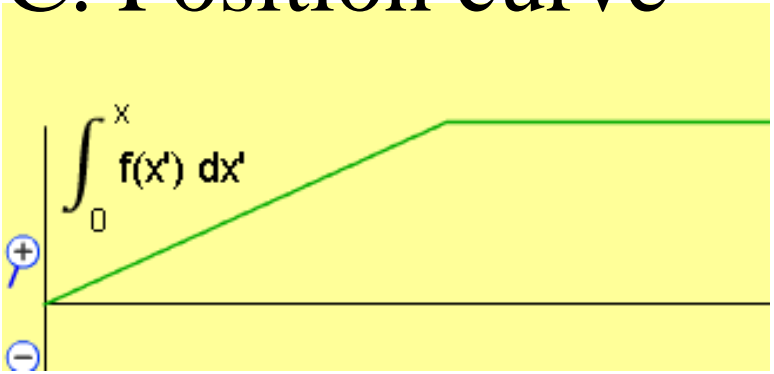

D. Acceleration curve

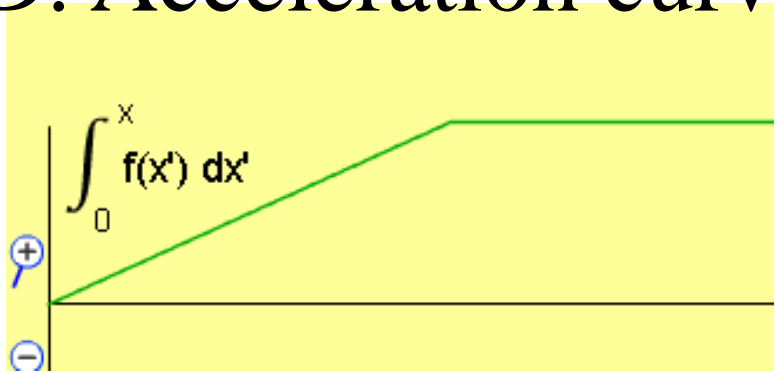

E. More than one of these

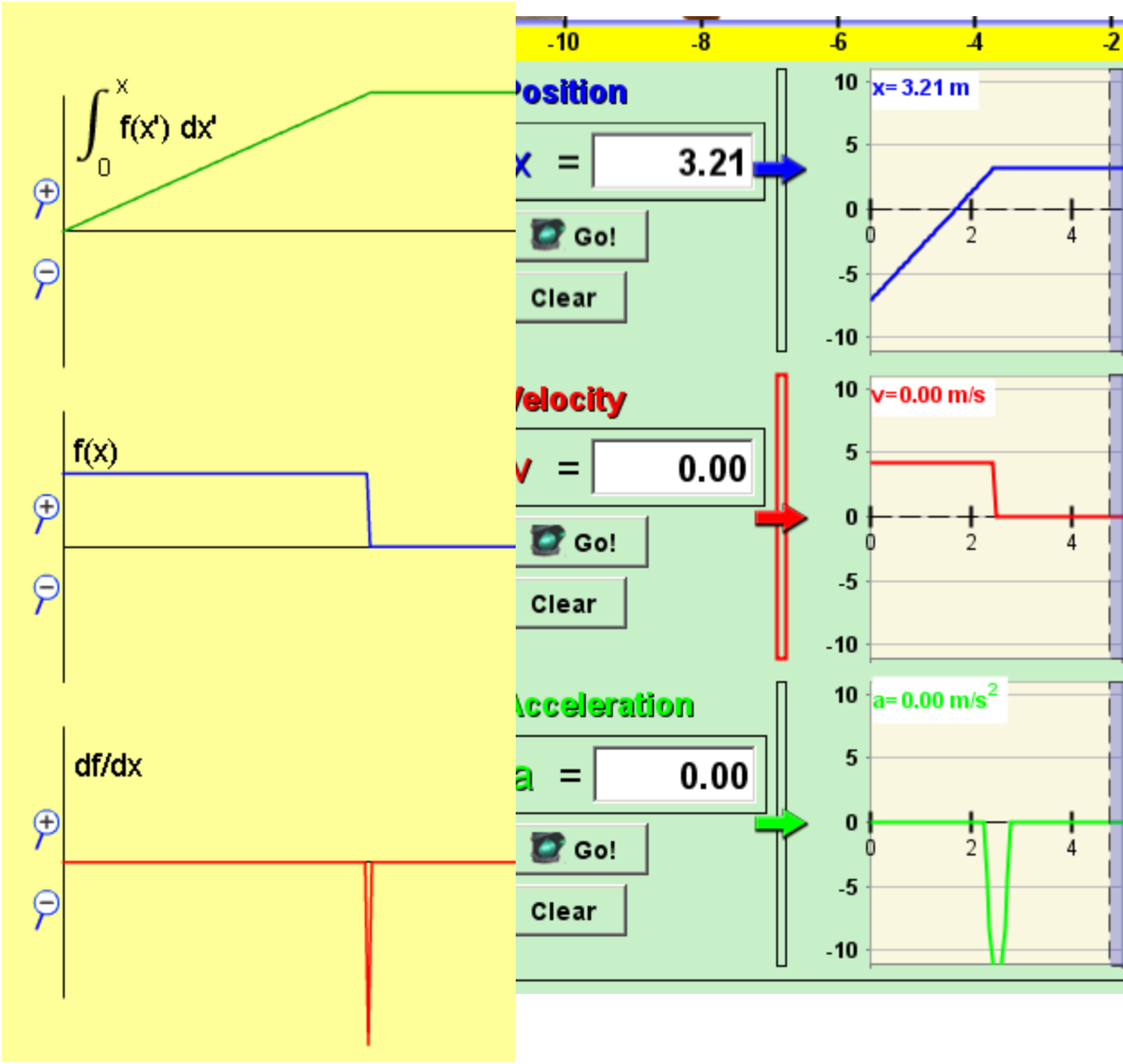

Use Moving man to show this: I set the Man at about -6 position, made the velocity about 4, then paused the sim by the time the man got to the 4 spot, then I changed the velocity to 0. If you have Moving man open with this type of scenario, you can use the grey bar to help.

4. Which could be the derivative curve?

F(x)

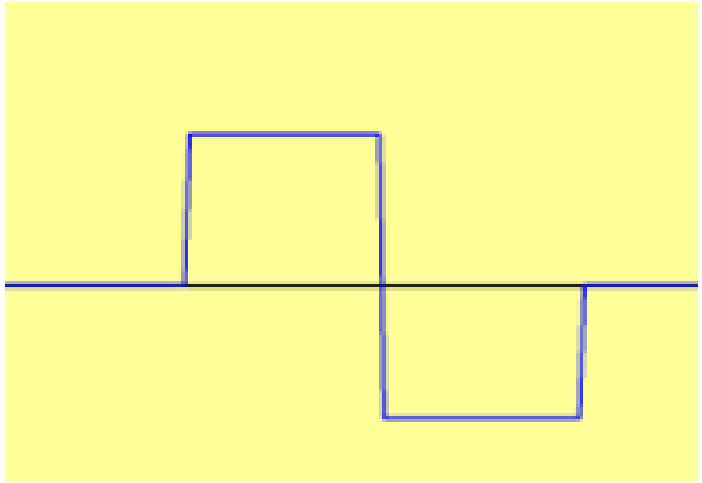

A

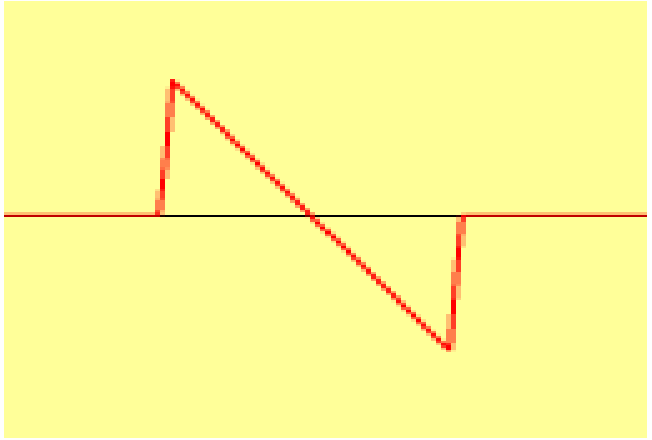

B

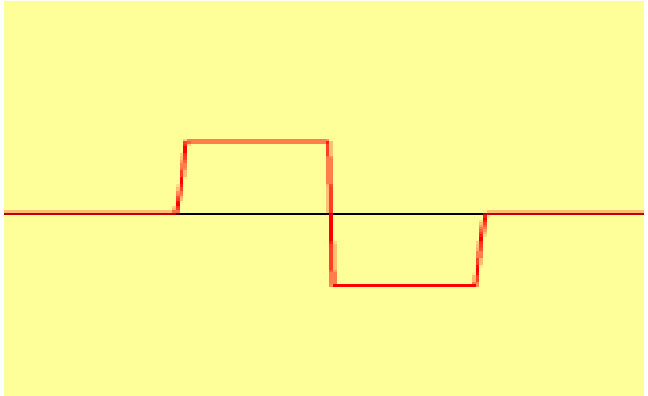

C

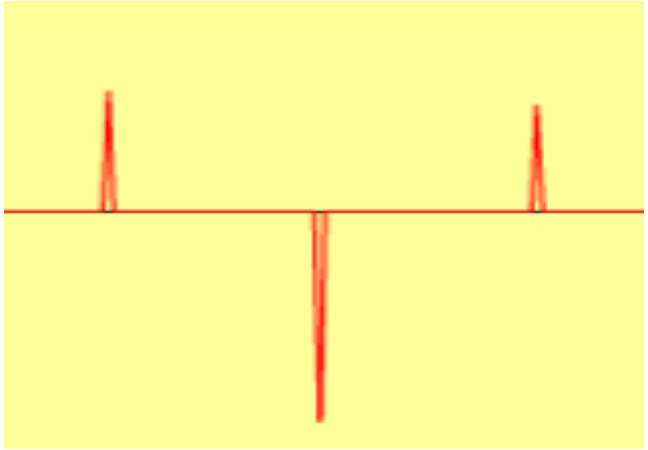

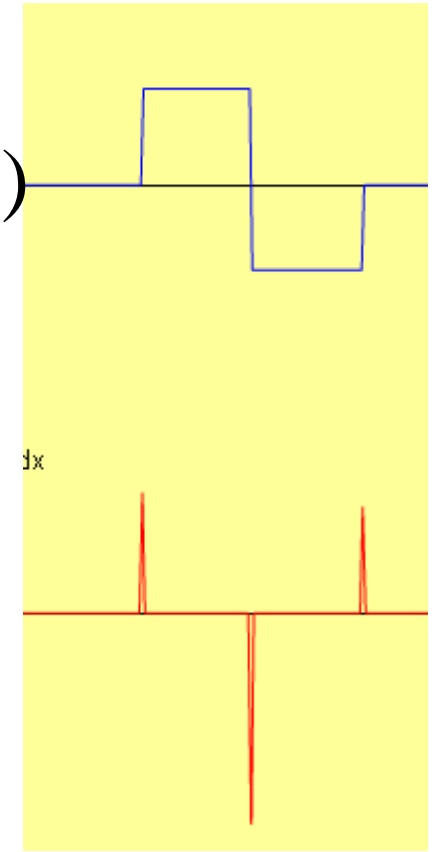

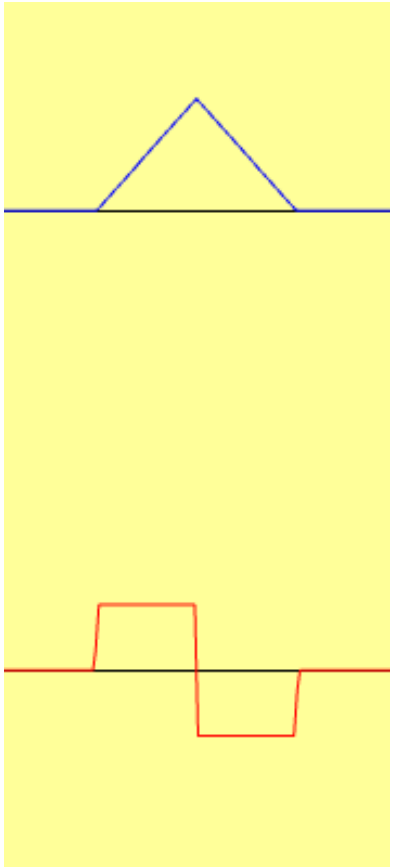

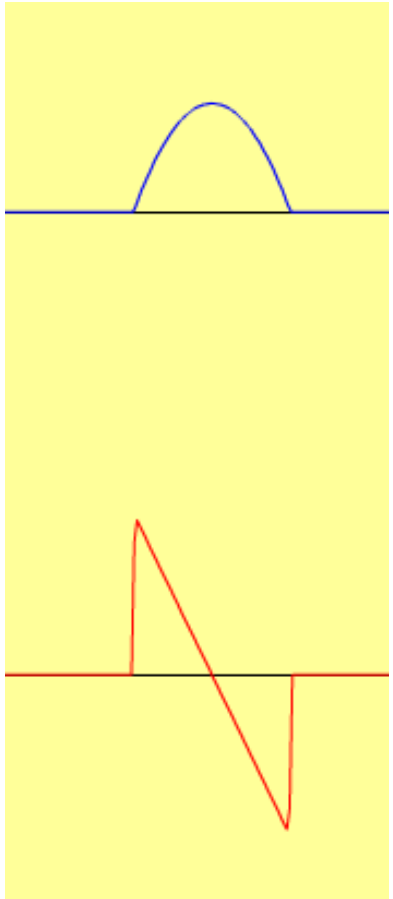

Pedestal Linear Parabola

F(x)

$\frac{df}{dx}$

For each case, if the function, F(x) is velocity, what could a possible story for the motion of a person walking?

5.

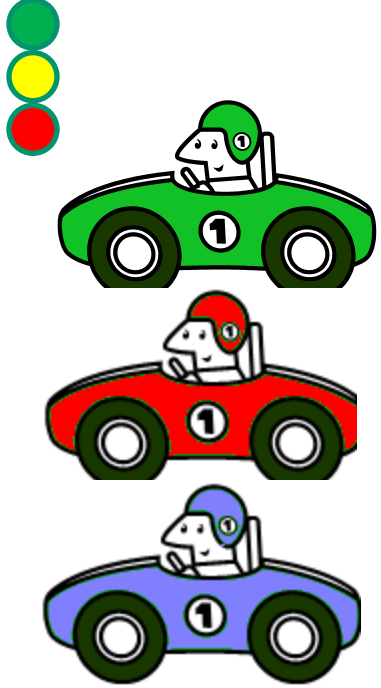

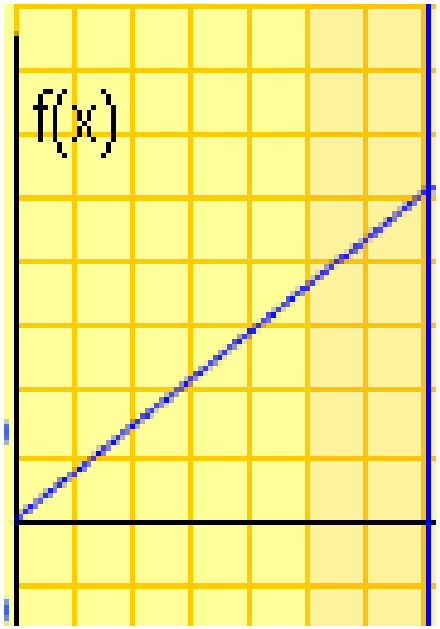

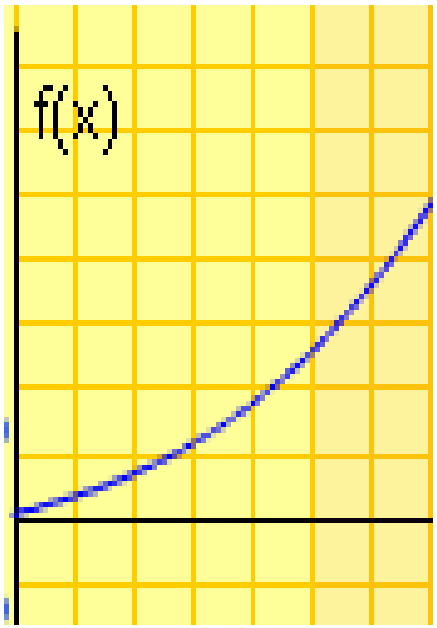

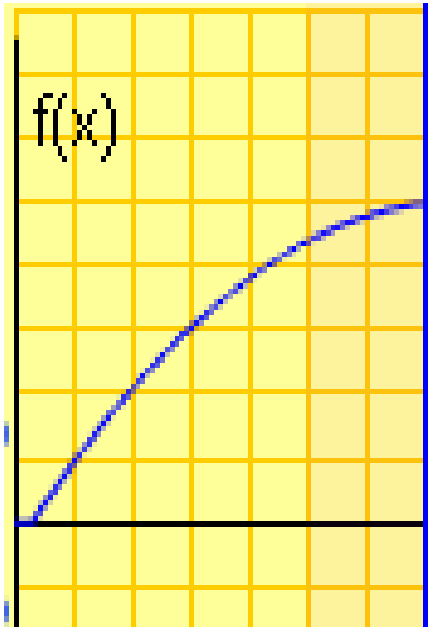

Three race cars have these velocity graphs. Which one probably wins?

A **B** **C** **D No way to tell**

Max value

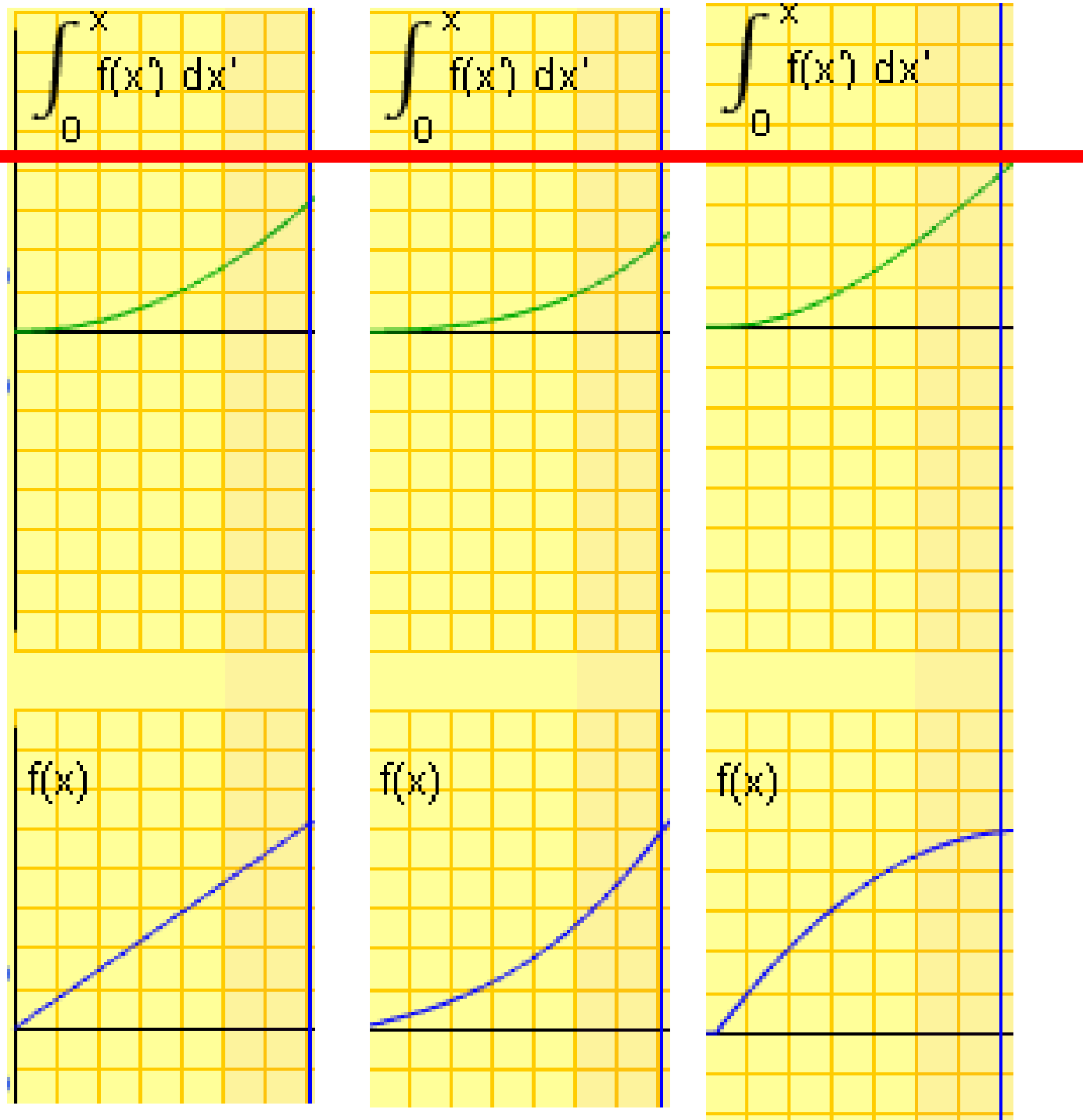

Use integral to tell that the parabolic one traveled farthest

Understanding KMT using *Gas Properties* and *States of Matter* Activity

Trish Loeblein phet.colorado.edu

Learning Goals: Students will be able to describe matter in terms of particle motion. The description should include

- **Diagrams to support the description.**
- **How the particle mass and temperature affect the image.**
- **How the size and speed of gas particles relate to everyday objects**
- **What are the differences and similarities between solid, liquid and gas particle motion**

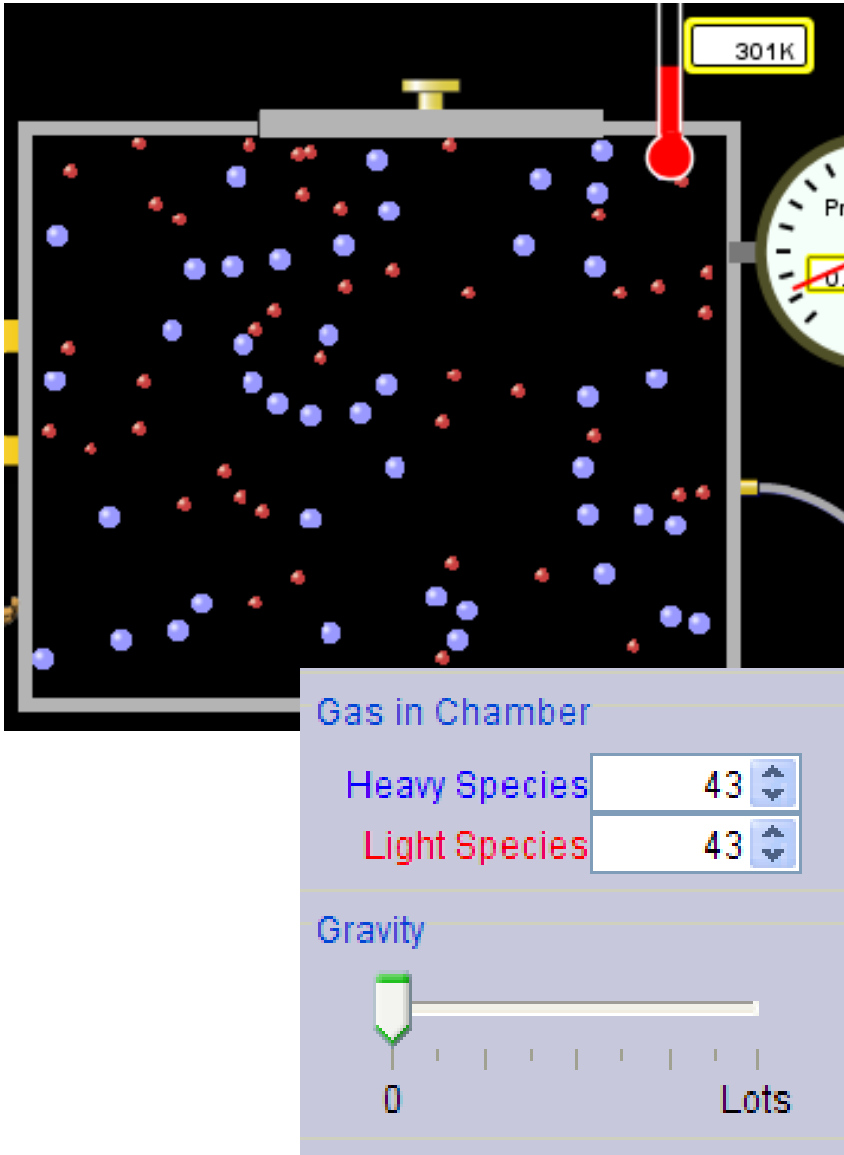

If you have a bottle with Helium & Nitrogen at room temperature, how do the speed of the particles compare?

A. All have same speed
B. The average speeds are the same
C. Helium particles have greater average speed
D. Nitrogen particles have greater average speed

Light and heavy gas at same temperature 300K

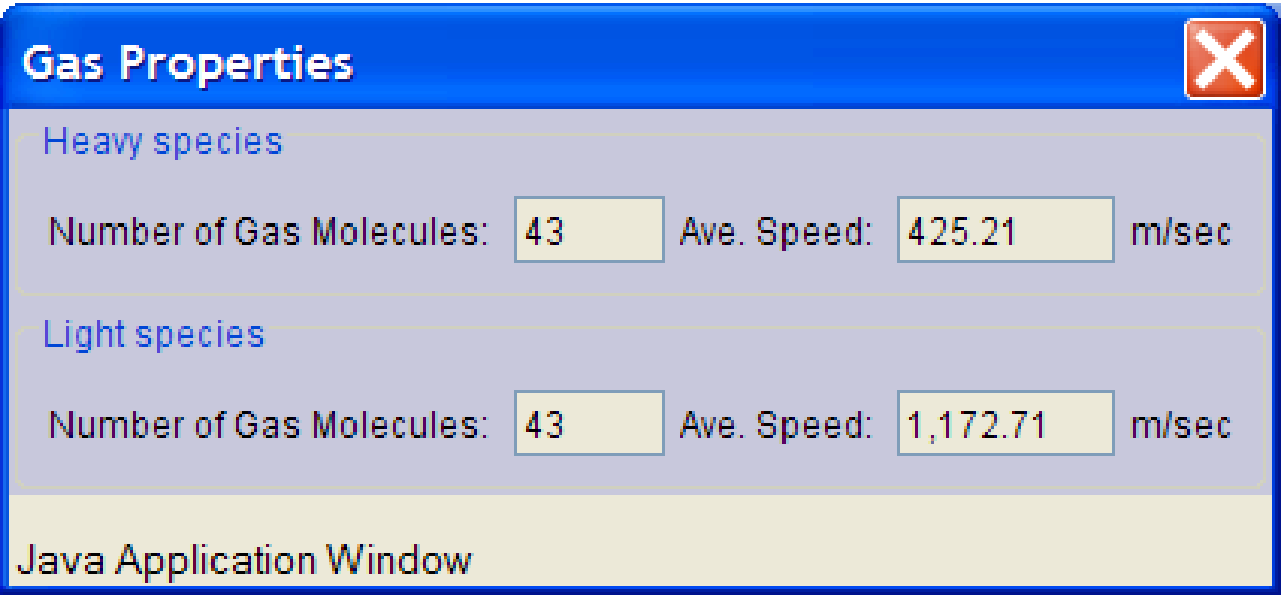

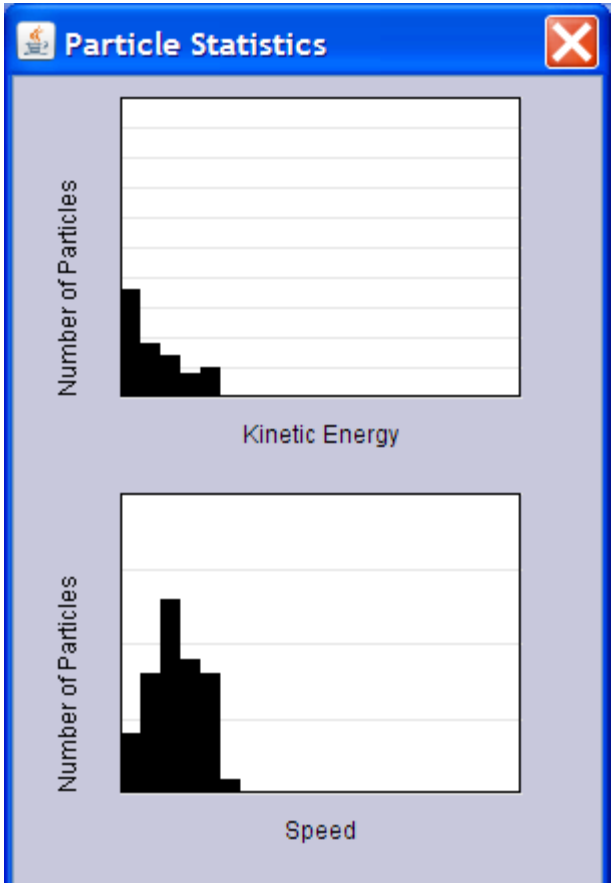

Speed of each particle varies!!

What happens if you add energy using the heater?

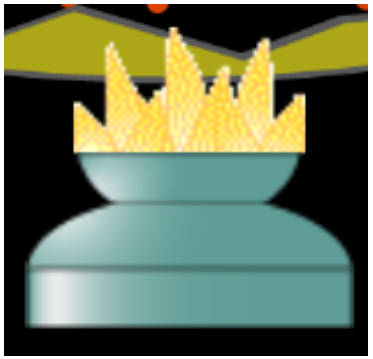

A. All atoms speed up
B. All atoms speed up about the same
C. The lighter ones speed up more
D. The heavier ones speed up more

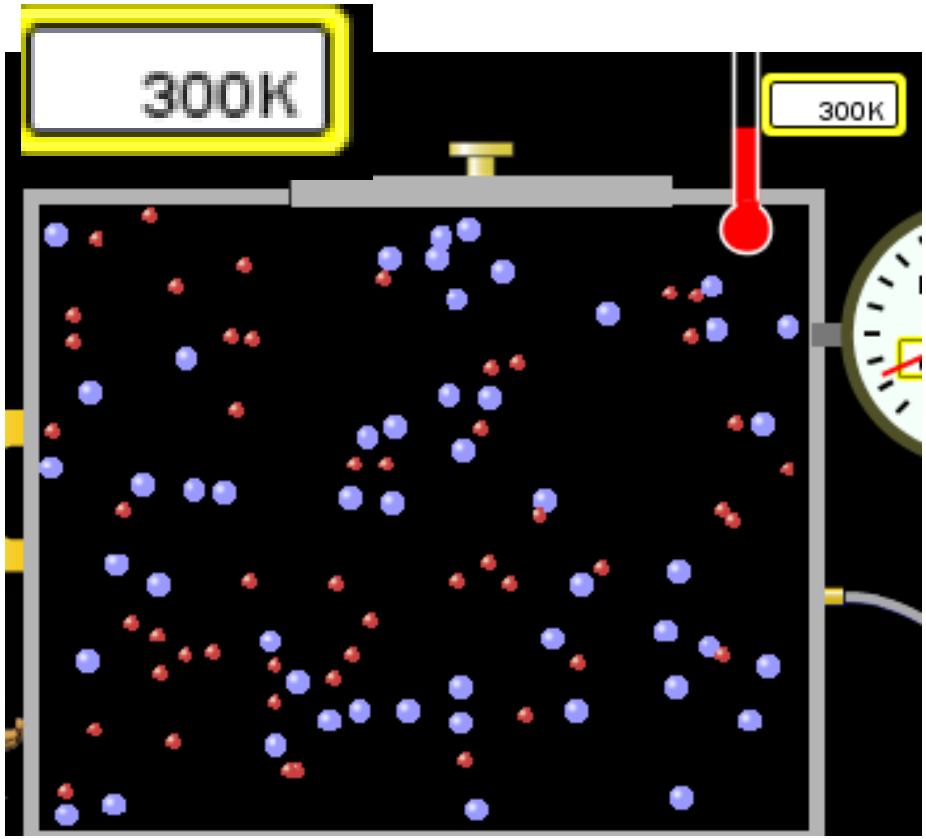

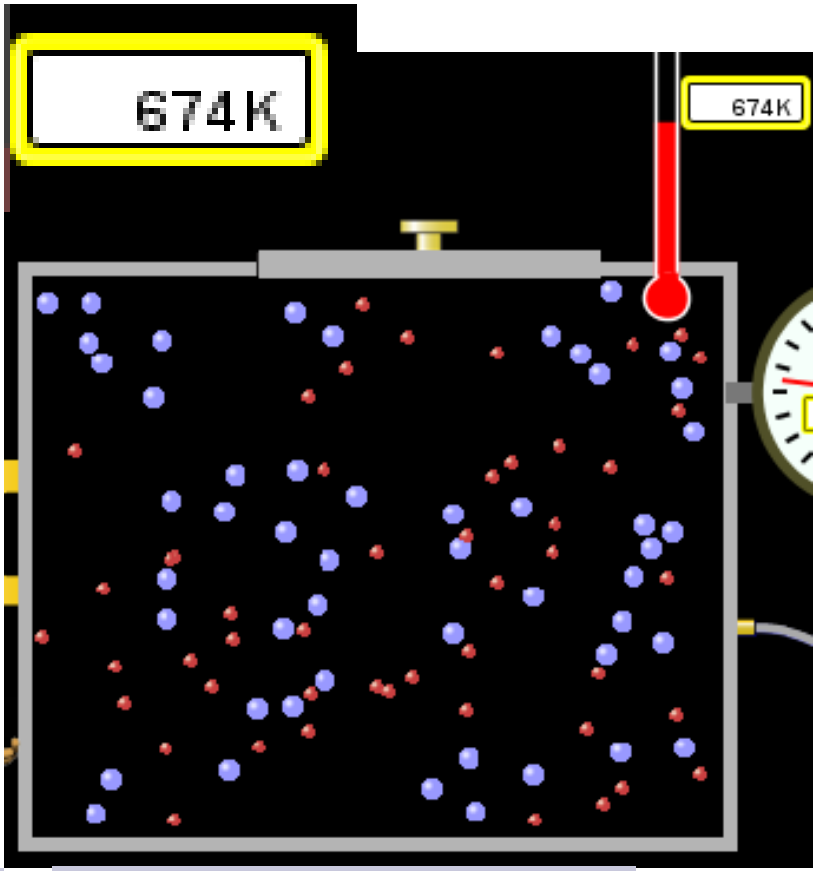

50	Ave. Speed:	411.96	m/sec	686.59	m/sec
50	Ave. Speed:	1,171.95	m/sec	1,516.18	m/sec

Which is most likely oxygen gas?

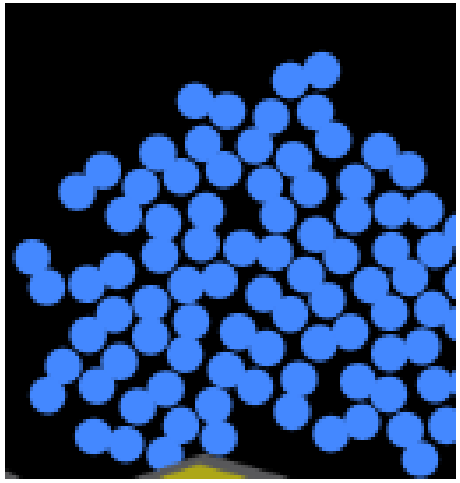

A

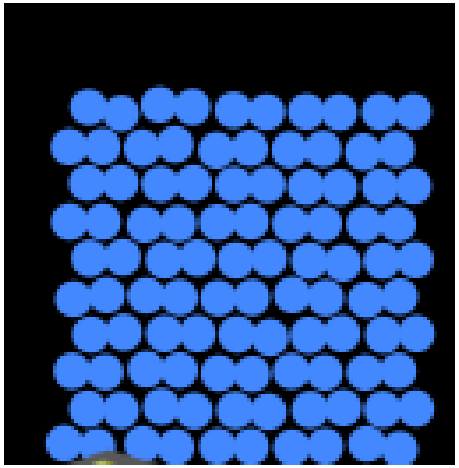

B

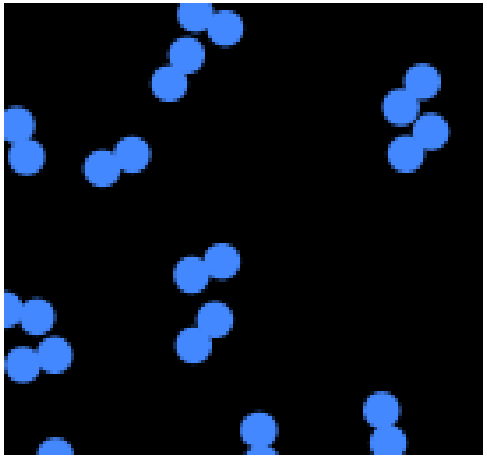

C

Which is most likely liquid water?

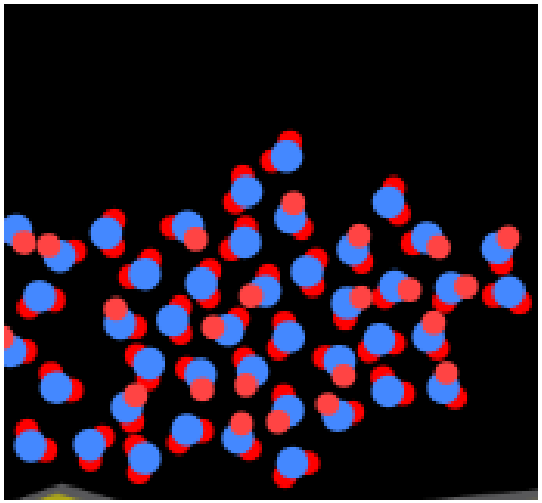

A

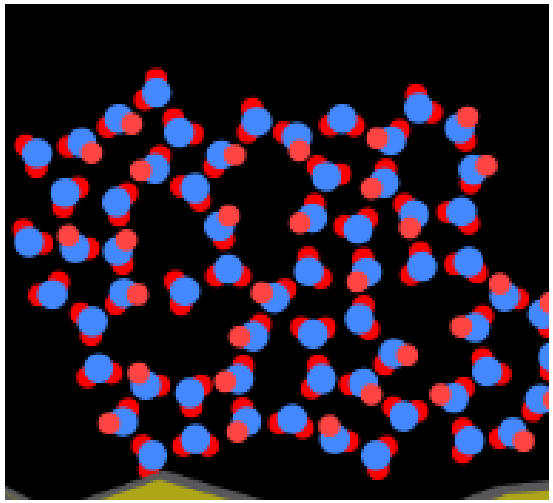

B

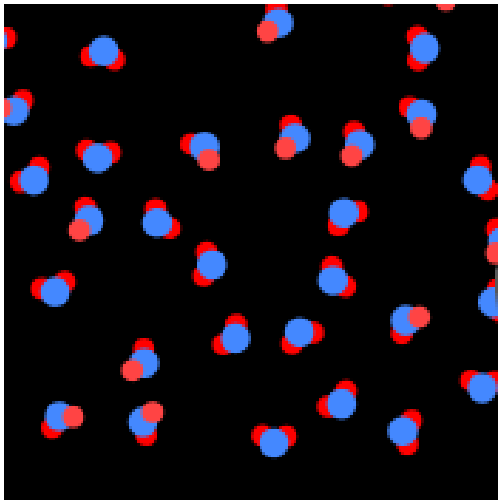

C

How many water molecules are in a raindrop(.5 cm diameter). *The molecules are about .1nm*

If we just look at how many are across .05m/.1E-9m = 5E7 or 50 million.

To show vibration

- http://chemeddl.org/collections/molecules/index.php
- Check **Spin Molecule** to see 3D rotation
- Show vibration under **Normal modes of vibration** (toggle down to see bond length changing)

KMT summary:

- Matter is made up of particles having negligible mass are in constant random motion (vibrate, rotate, translate)
- The particles are separated by great distances
- The particles collide perfectly elastically (there are no forces acting except during the collision)
- The temperature of a substance is related to the molecular velocity.

Circuit Construction Kit

Three activities by Trish Loeblein

phet.colorado.edu

1. **Introduction to Electrical circuits**
2. **Resistors in Series and Parallel Circuits**
3. **Combo Circuit Lab**

Introduction to Electrical circuits

Learning Goals: Students will be able to

1. **Discuss basic electricity relationships**
2. **Analyze the differences between real circuits and the simulated ones**
3. **Build circuits from schematic drawings**
4. **Use a multimeter to take readings in circuits.**
5. **Provide reasoning to explain the measurements and relationships in circuits.**

Trish Loeblein phet.colorado.edu

1.

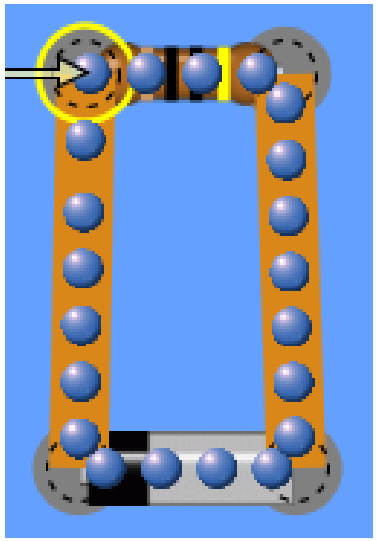

If you build this circuit with real equipment, how would you determine the resistance of the resistor?

A. Use the ohmmeter after connecting the battery.
B. Use the ohmmeter before connecting the battery.
C. Measure the current and voltage, then use Ohm's law
D. Two of the above.

2.

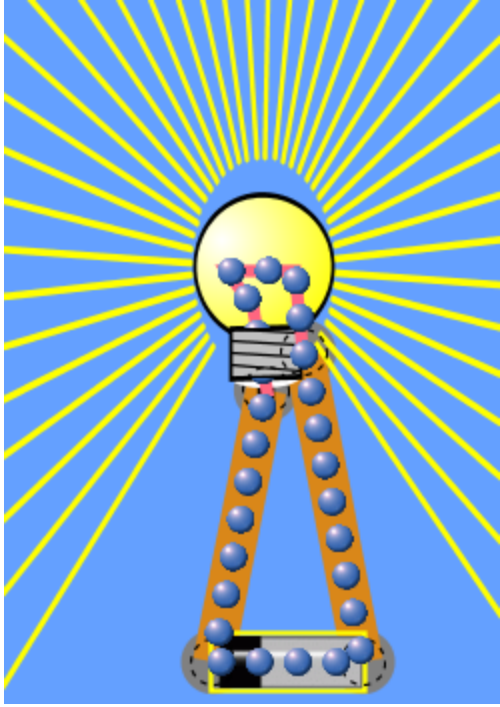

If you increase the voltage of the battery, how will the light bulb change?

A. It will be look brighter because the yellow lines are brighter and longer

B. It will be less bright because the yellow lines are less bright and shorter

C. There is no change because the bulb just uses the extra energy without changing brightness

3.

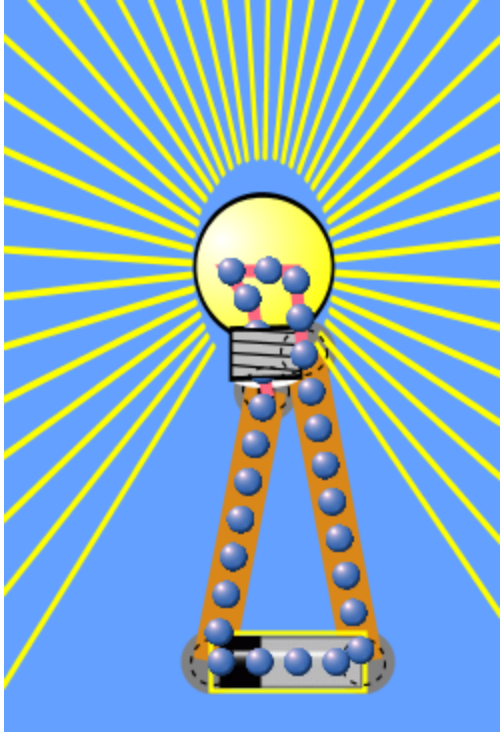

If you increase the voltage of the battery, how will the electron display change?

A. The blue dots will get bigger to show more energy is being used

B. The blue dots will move faster to show more energy is being used

C. There is no change

4. If you build circuit A and then add a resistor as in circuit B, the light will

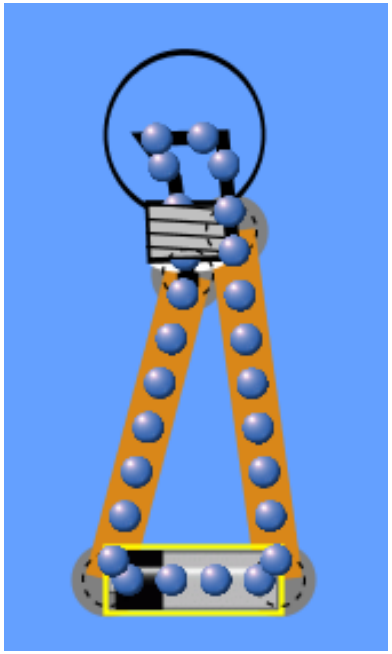

A

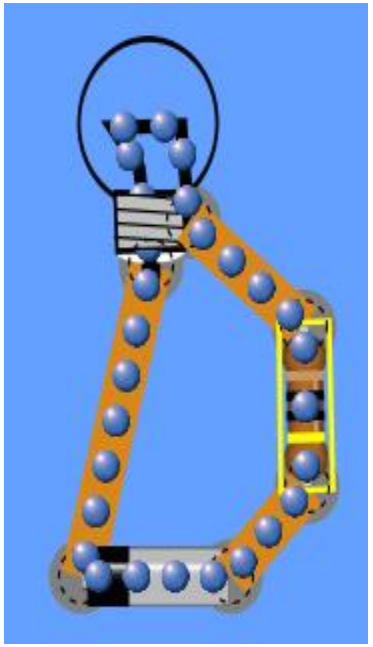

B

A. Look brighter

B. Look less bright

C. There will no change in brightness

Resistors in Series and Parallel Circuits

1. **Learning Goals: Students will be able to**
2. **Discuss basic electricity relationships in series and parallel circuits**
3. **Analyze the differences between real circuits and the simulated ones**
4. **Build circuits from schematic drawings**
5. **Use a multi-meter to take readings in circuits.**
6. **Provide reasoning to explain the measurements in circuits.**

Trish Loeblein phet.colorado.edu

1. Which shows the correct way to use an ammeter?

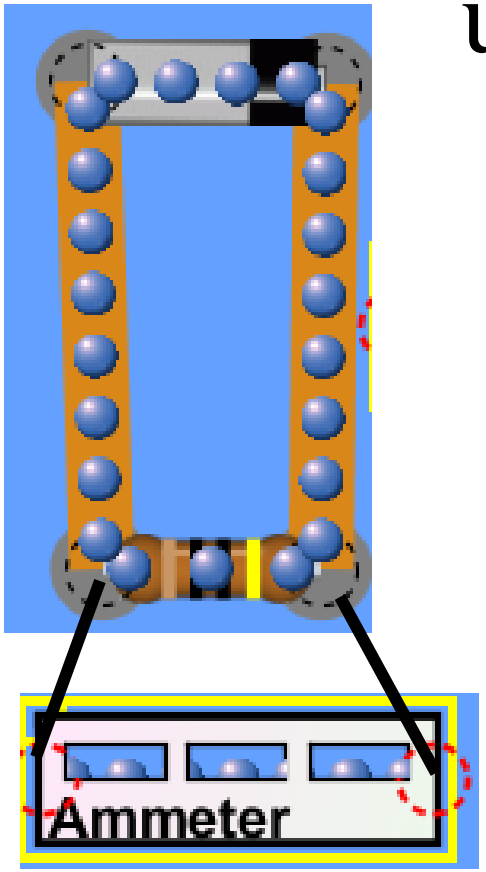

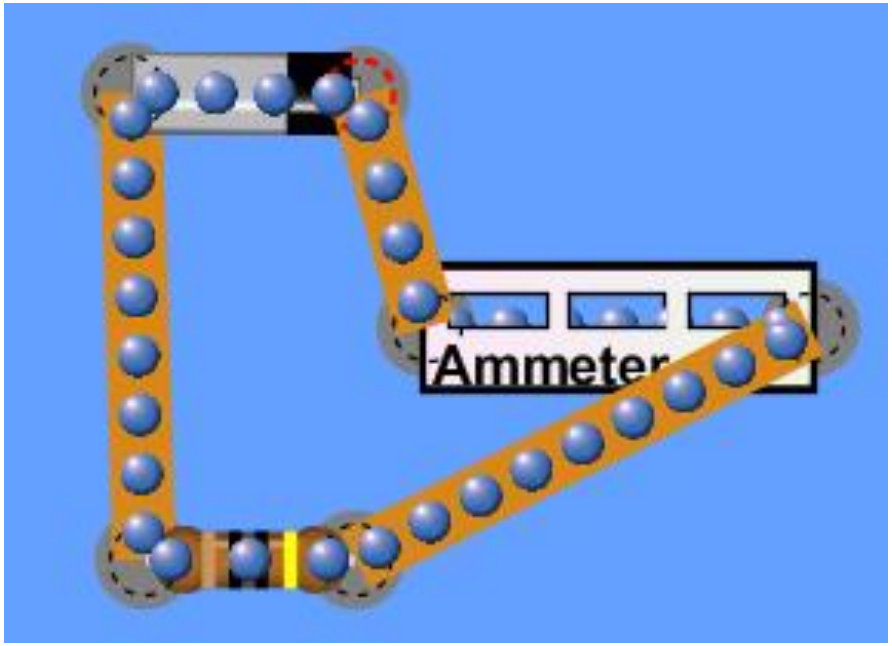

A **B**

2.

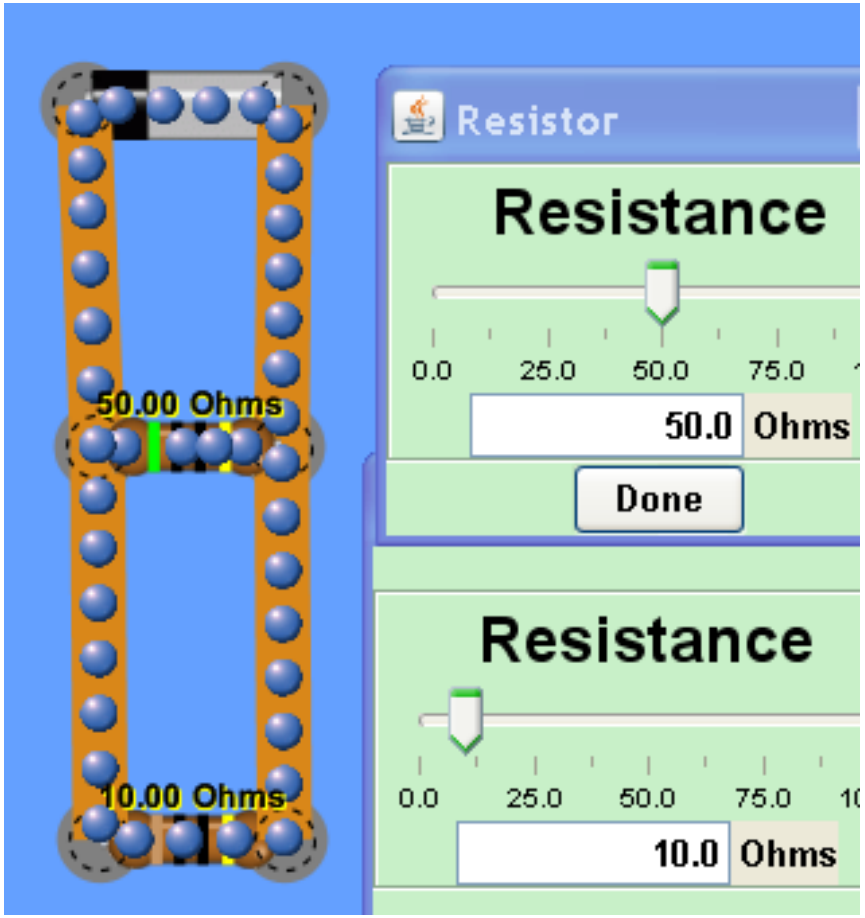

Which resistor will have the greatest current?

A. **50 Ω**

B. **10 Ω**

C. **They have the same current**

3. Which resistor will have the greatest current?

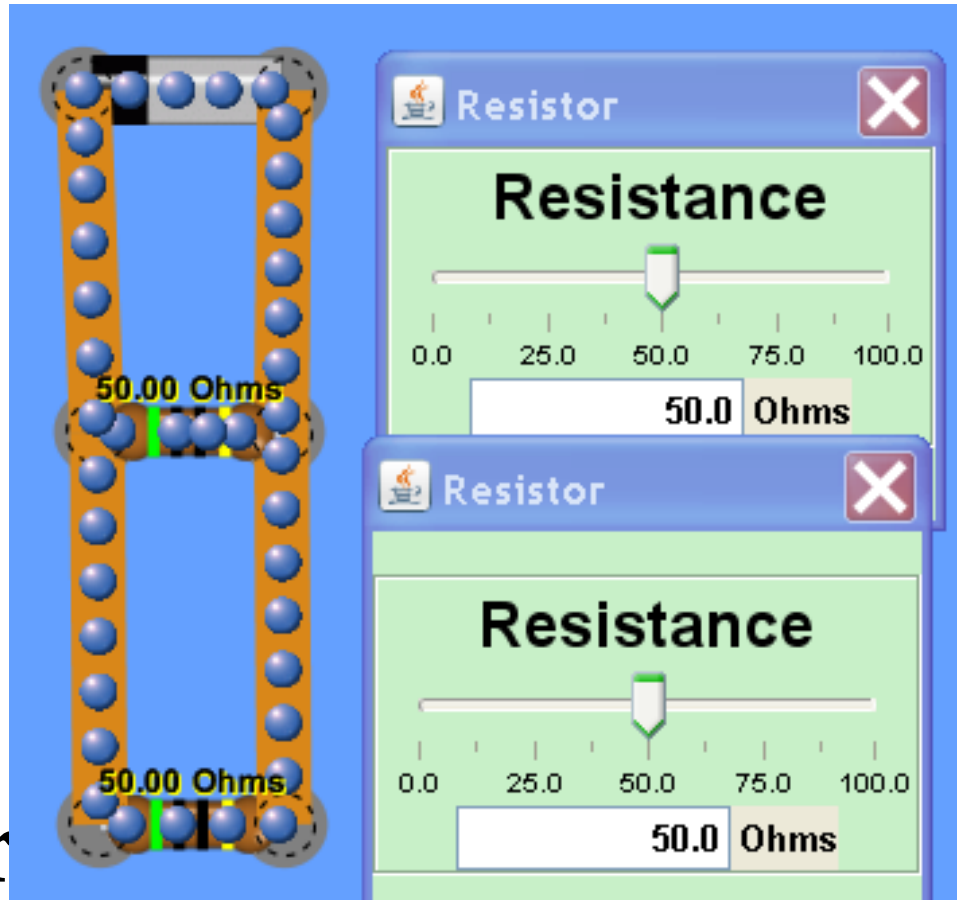

A. The top resistor

B. The lower resistor

C. They have the same current

4. Which resistor will have the greatest voltage?

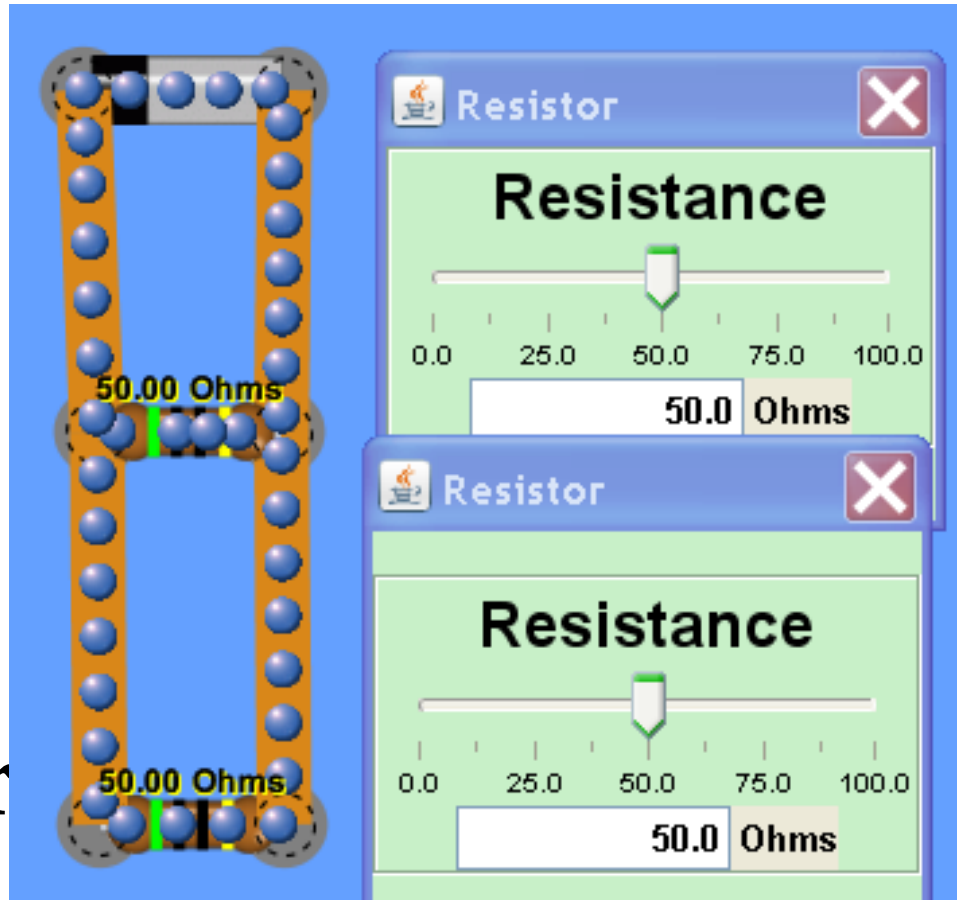

A. **The top resistor**

B. **The lower resistor**

C. **They have the same voltage**

5.

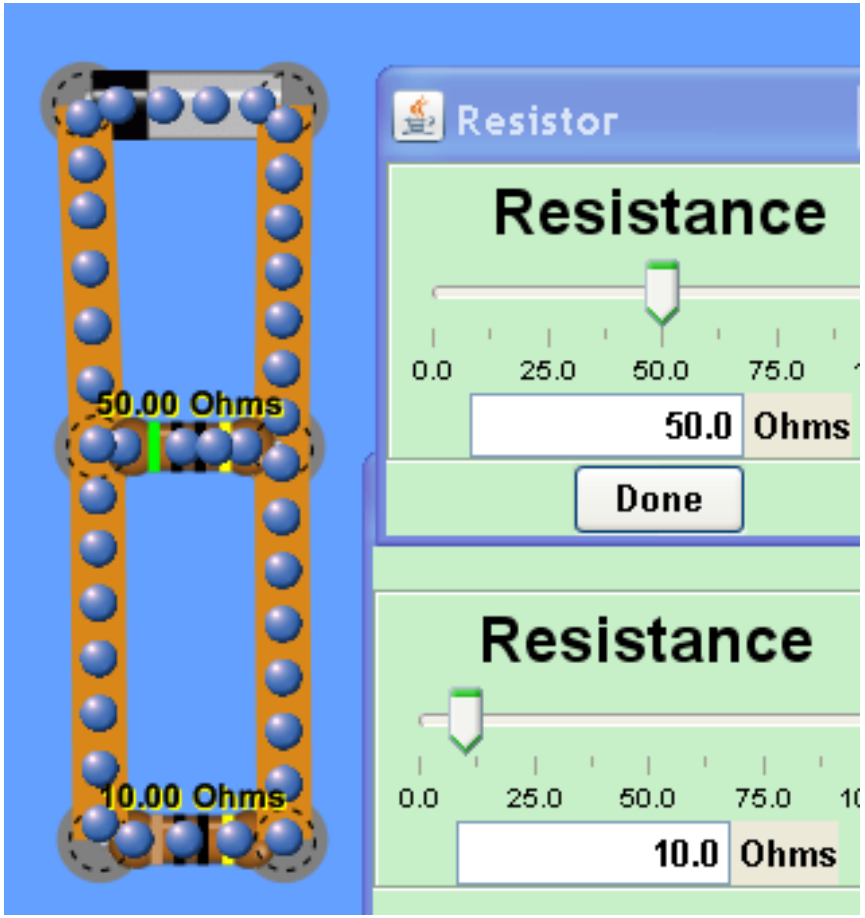

Which resistor will have the greatest voltage?

A. 50 Ω

B. 10 Ω

C. They have the same voltage

6.

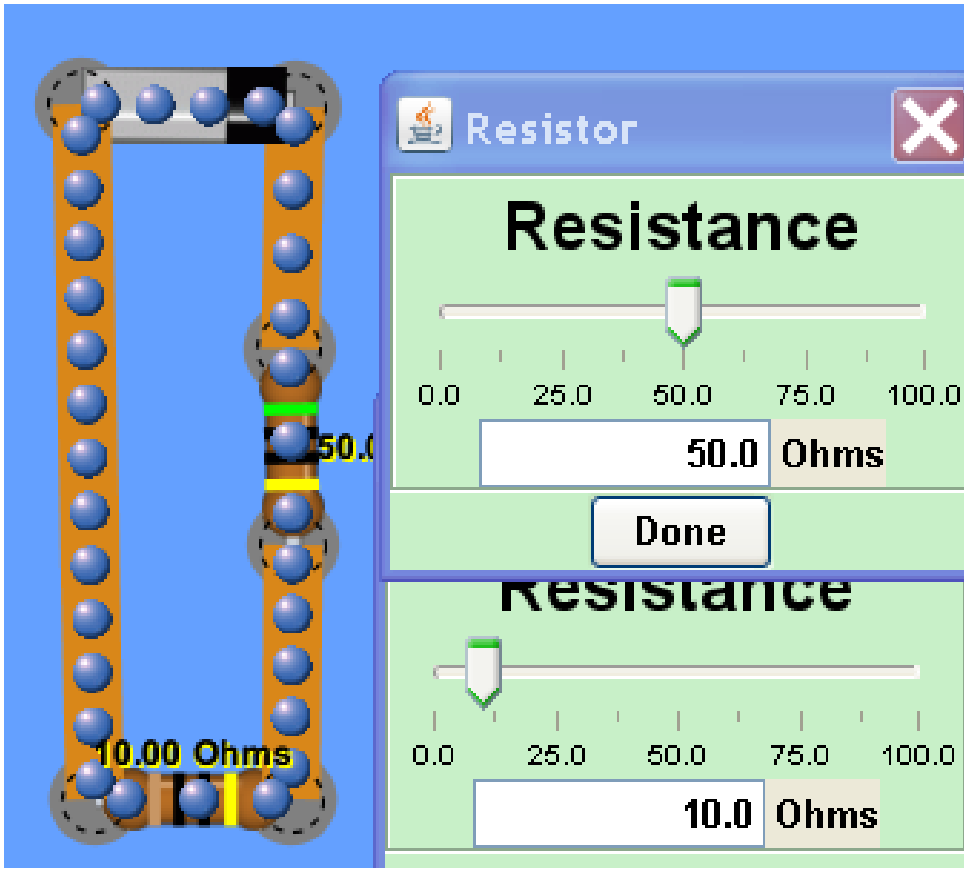

Which resistor will have the greatest voltage?

A. 50 Ω

B. 10 Ω

C. They have the same voltage

7.

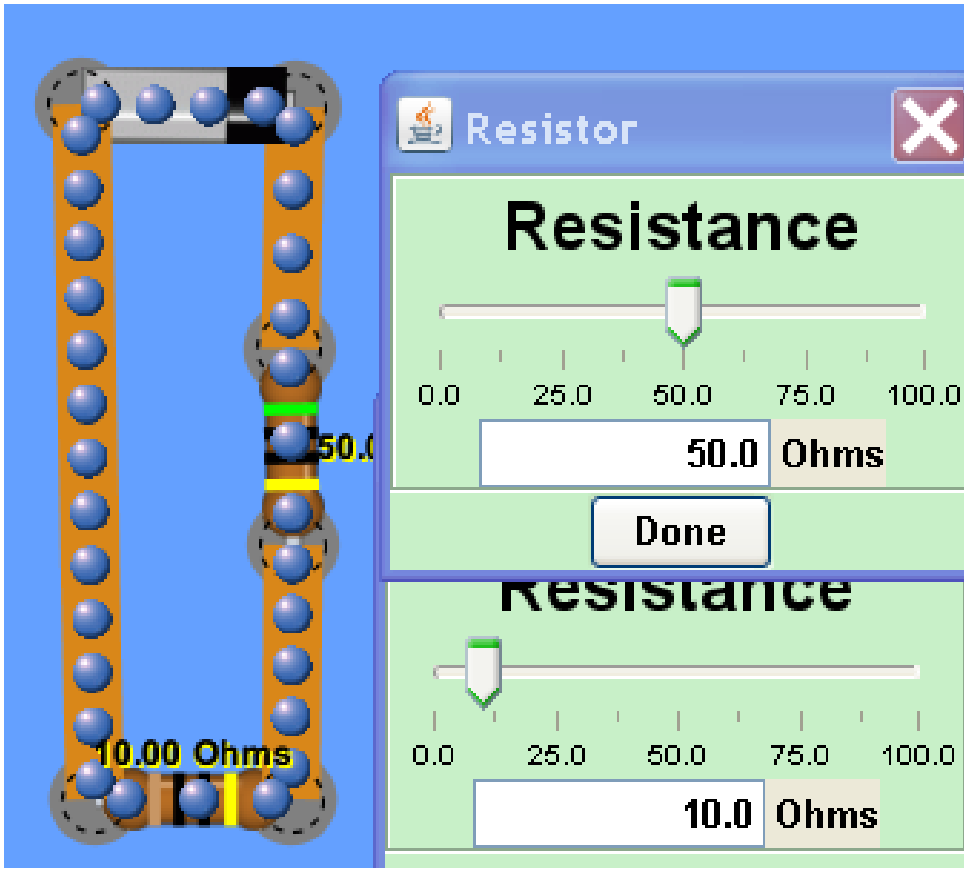

Which resistor will have the greatest current?

A. 50 Ω

B. 10 Ω

C. They have the same current

8. Which resistor will have the greatest voltage?

A. The top resistor

B. The lower resistor

C. They have the same voltage

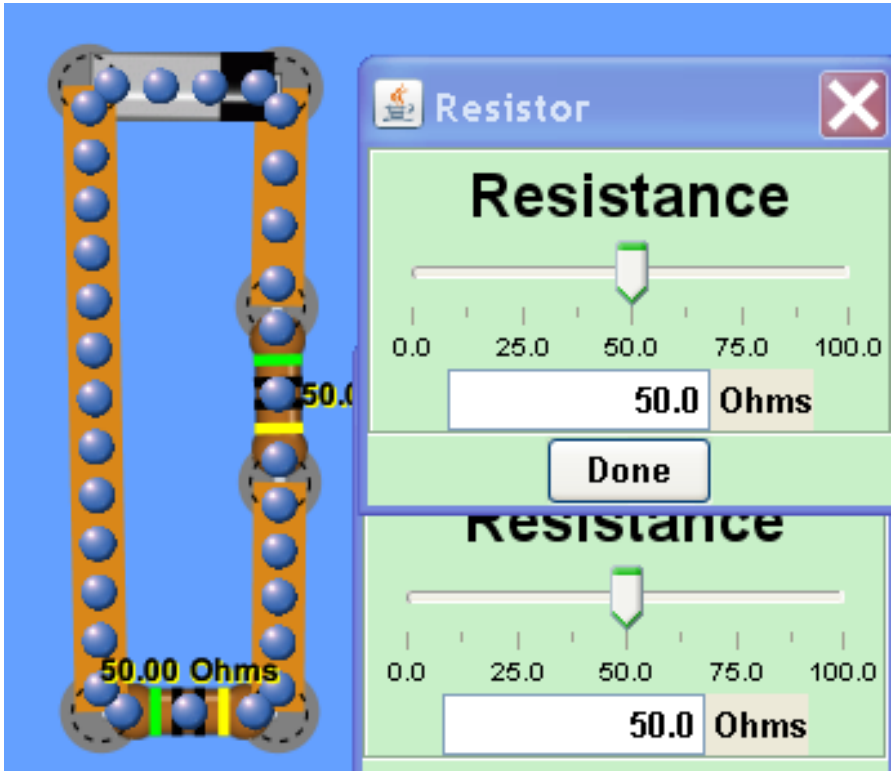

9. Which resistor will have the greatest current?

A. The top resistor

B. The lower resistor

C. They have the same current

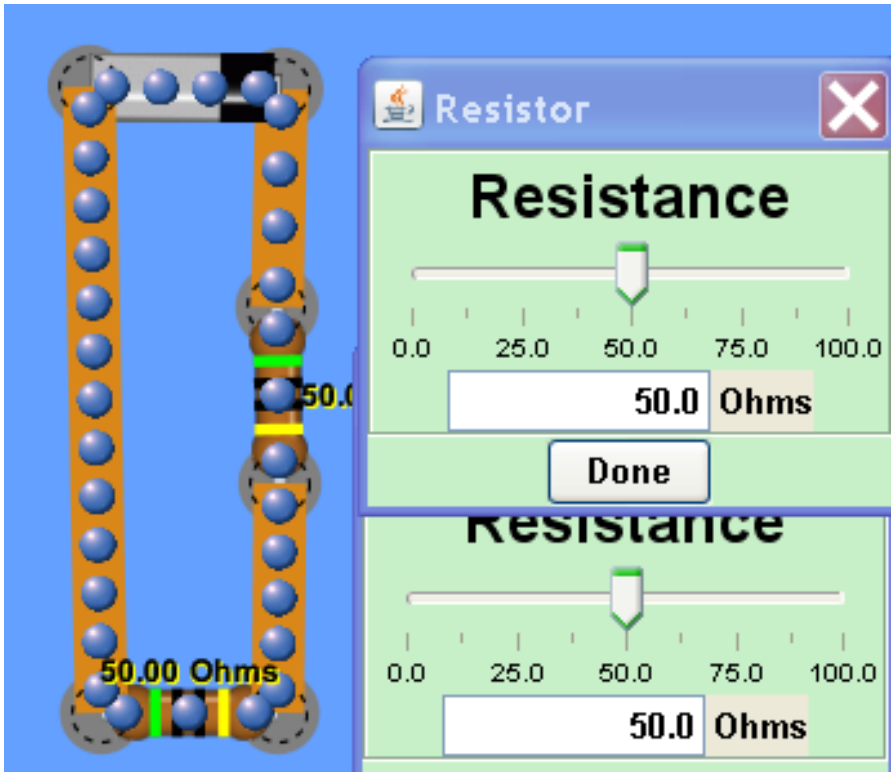

10. What will happen if the voltage of the battery is increased to 25 volts?

A. The voltage across the resistor will increase

B. The voltage across the resistor will decrease

C. The voltage of the resistor does not change

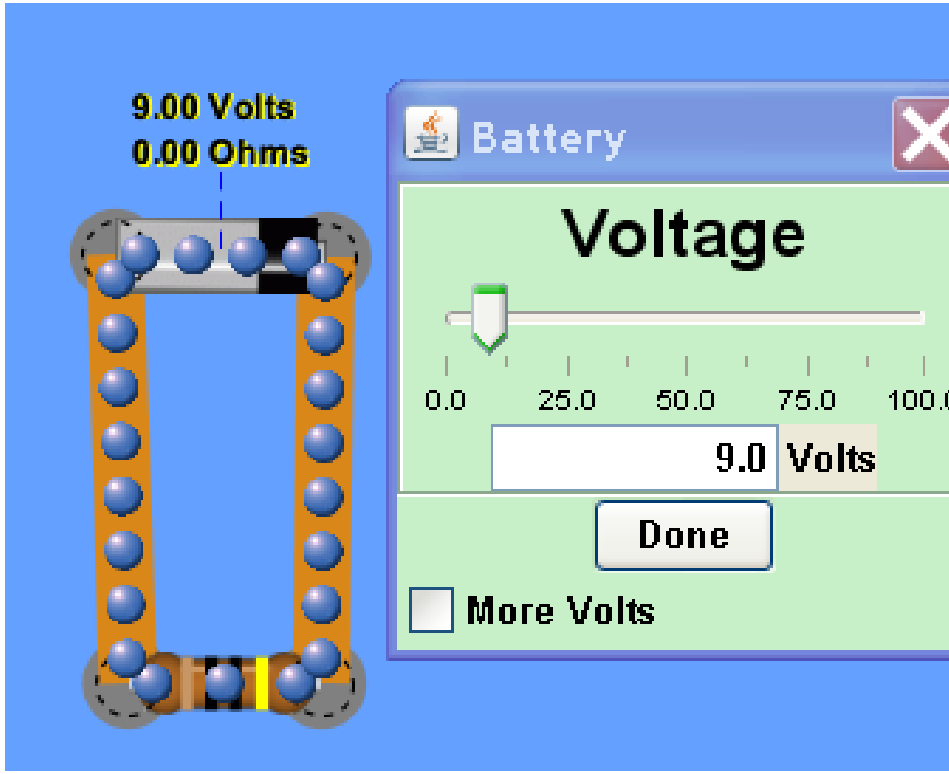

11. What will happen if the voltage of the battery is increased to 25 volts?

A. **The current through the resistor will increase**

B. **The current through the resistor will decrease**

C. **The current of the resistor does not change**

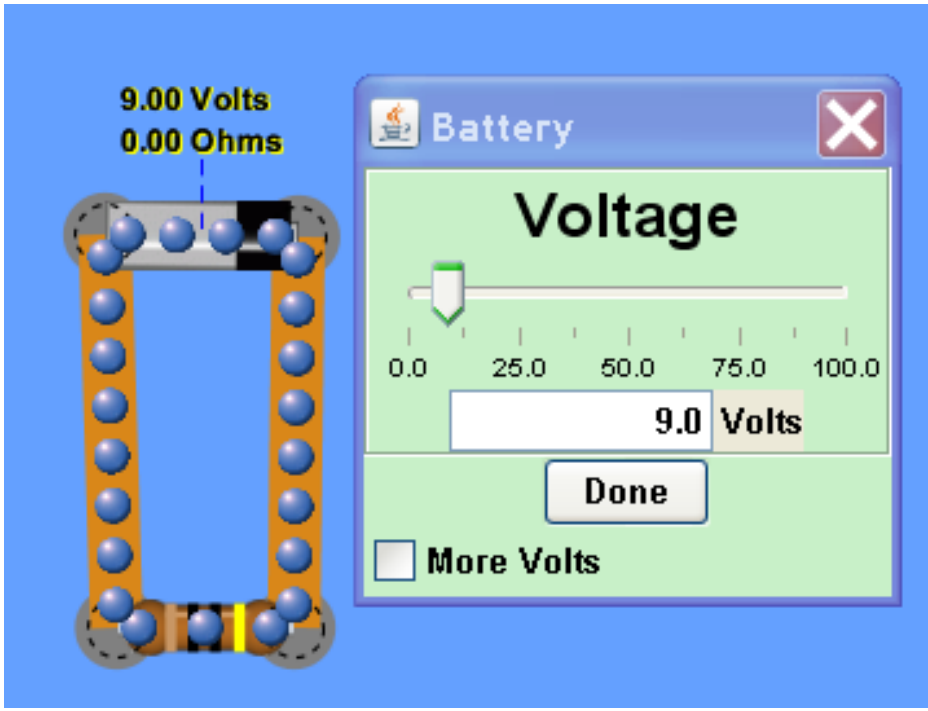

Combo Circuit Lab

Learning Goals: Students will be able to:

1. **Analyze the differences between real circuits and the ideal ones,**
2. **Build circuits from schematic drawings,**
3. **Use a multi-meter to take readings in circuits.**
4. **Provide reasoning to explain the measurements in circuits.**

Trish Loeblein phet.colorado.edu

12.

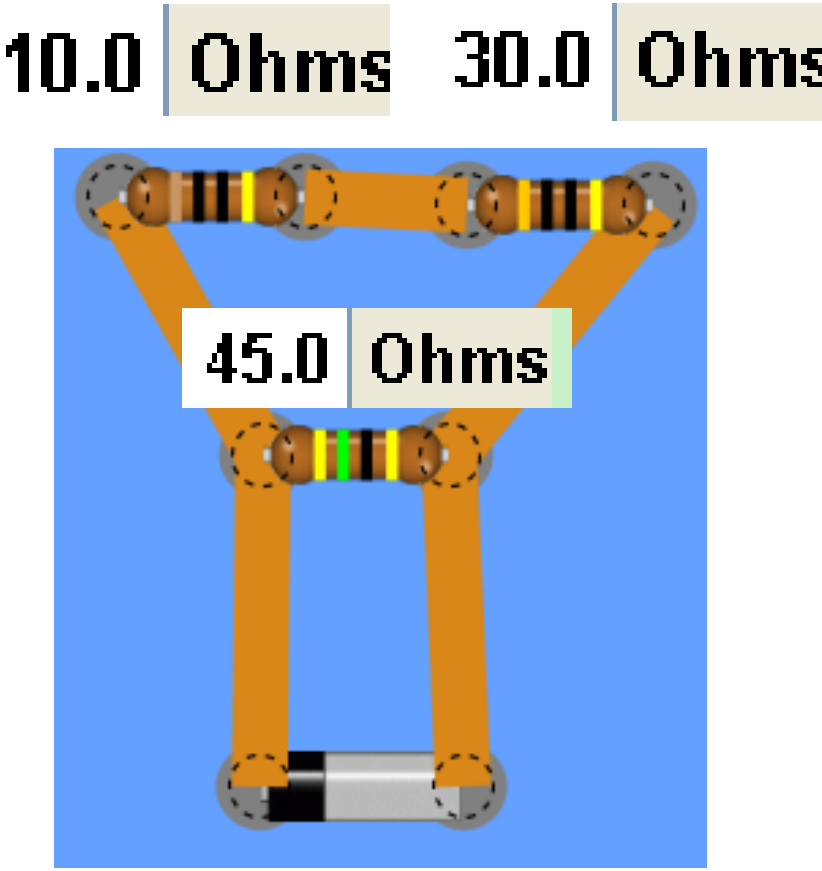

What is the total resistance in this circuit?

A. 6.4 Ω
B. 21 Ω
C. 38 Ω
D. 75 Ω

13.

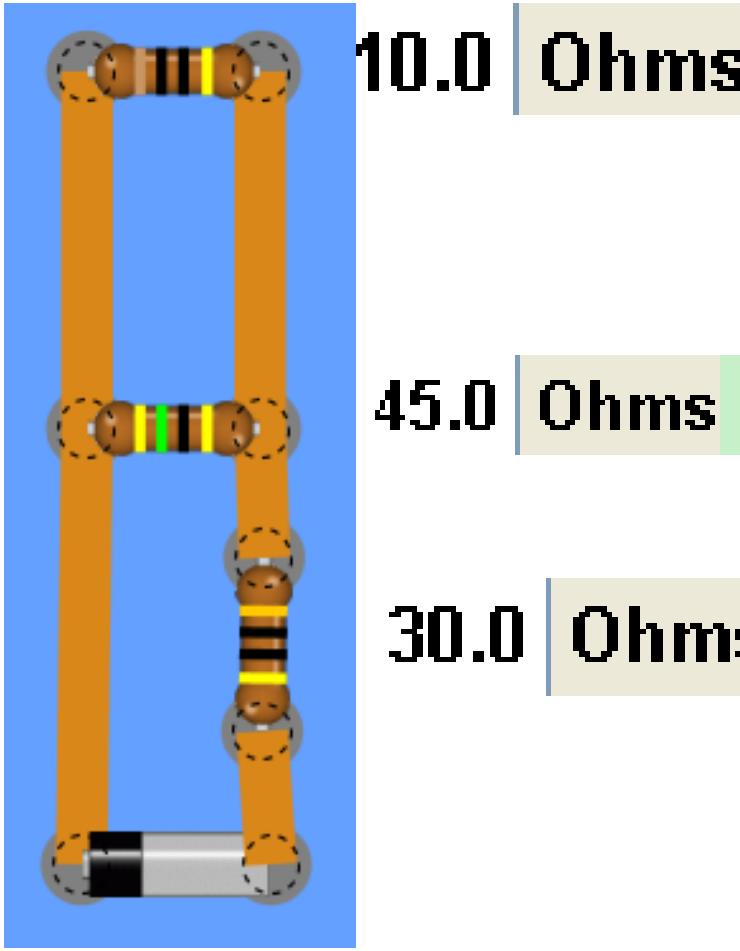

What is the total resistance in this circuit?

A. 6.4 Ω
B. 21 Ω
C. 38 Ω
D. 75 Ω

Faraday's Electromagnet Lab

by Trish Loeblein May 10, 2010

Learning Goals Activity 1: ***Students will be able to***

1. **Predict the direction of the magnet field for different locations around a bar magnet and electromagnet.**
2. **Compare and contrast bar magnets and electromagnets**
3. **Identify the characteristics of electromagnets that are variable and what effects each variable has on the magnetic field's strength and direction.**
4. **Relate magnetic field strength to distance quantitatively and qualitatively**
5. **Compare and contrast the fields of gravity and magnets qualitatively**

Learning Goals Activity 2: Students will be able to:

- **Identify equipment and conditions that produce induction**
- **Compare and contrast how both a light bulb and voltmeter can be used to show characteristics of the induced current**
- **Predict how the current will change when the conditions are varied.**

phet.colorado.edu

1.Which compass shows the correct direction of the magnet field at point A?

A. 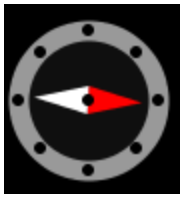

B. 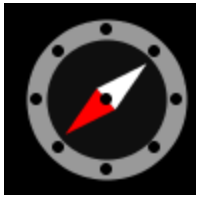

C. 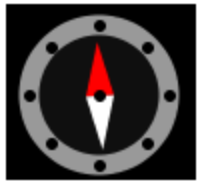

D. 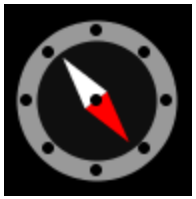

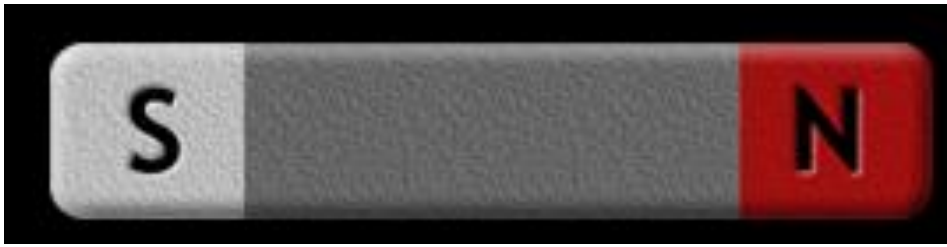

A

2.Which compass shows the correct direction of the magnet field at point A?

A. 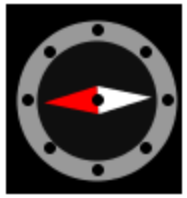

B. 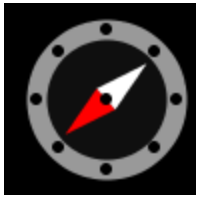

C. 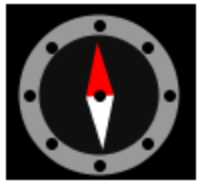

D. 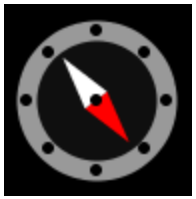

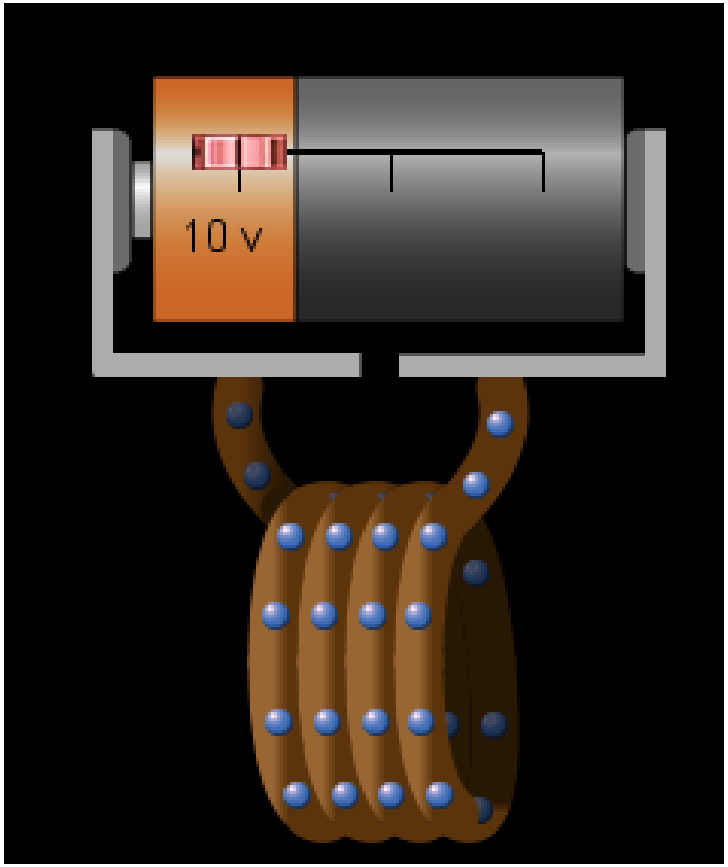

A

3.Which compass shows the correct direction of the magnet field at point A?

A. 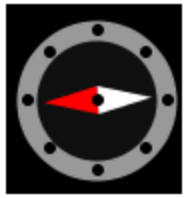

B. 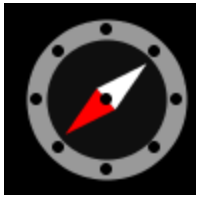

C. 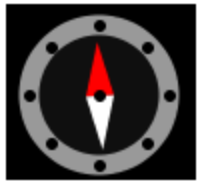

D. 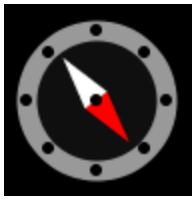

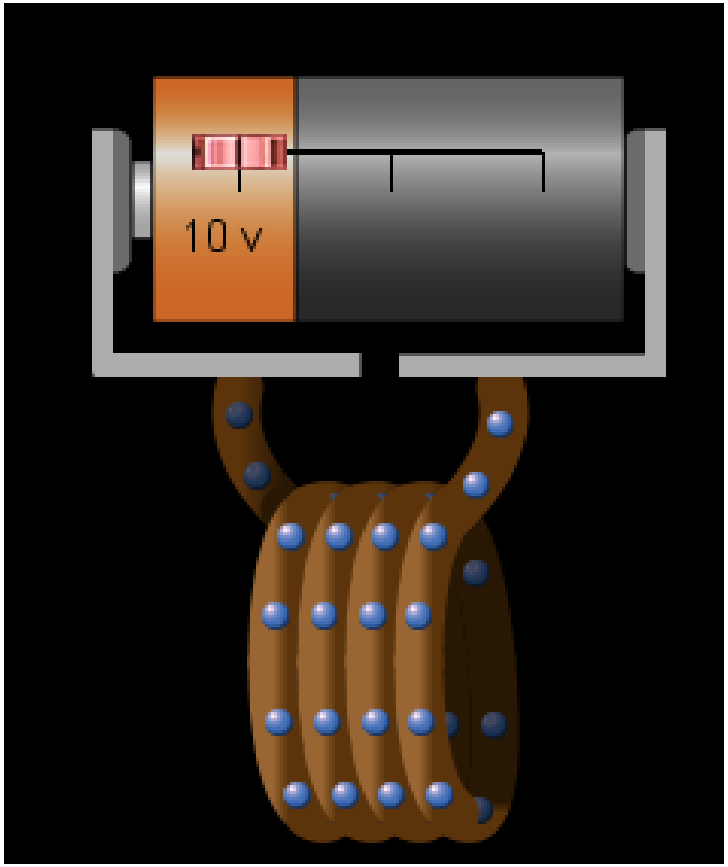

A

4.

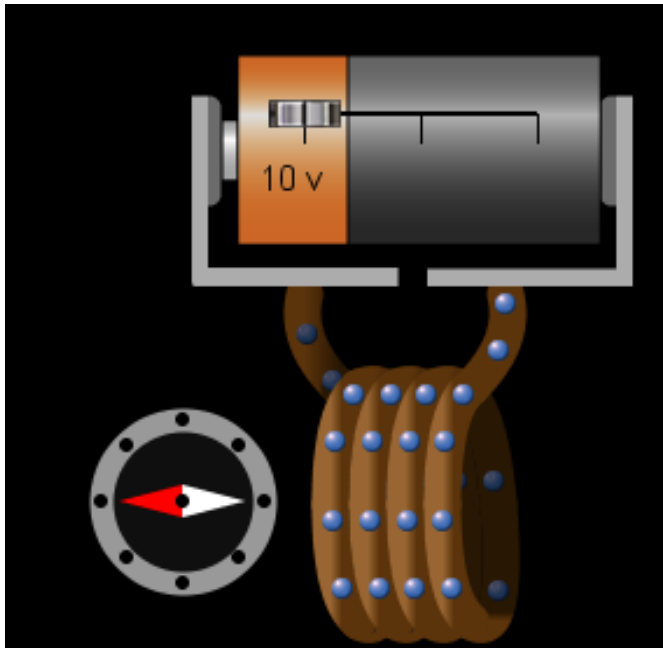

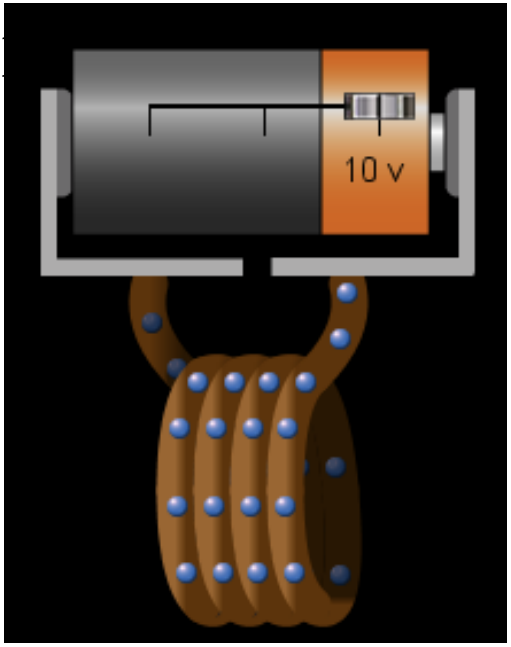

What will happen if you switch the battery so that the positive end is on the right?

A. The electrons will go faster

B.The electrons will go the slower

C.The compass will switch directions

D.The electrons will go the other direction

E.Two of the above.

5.

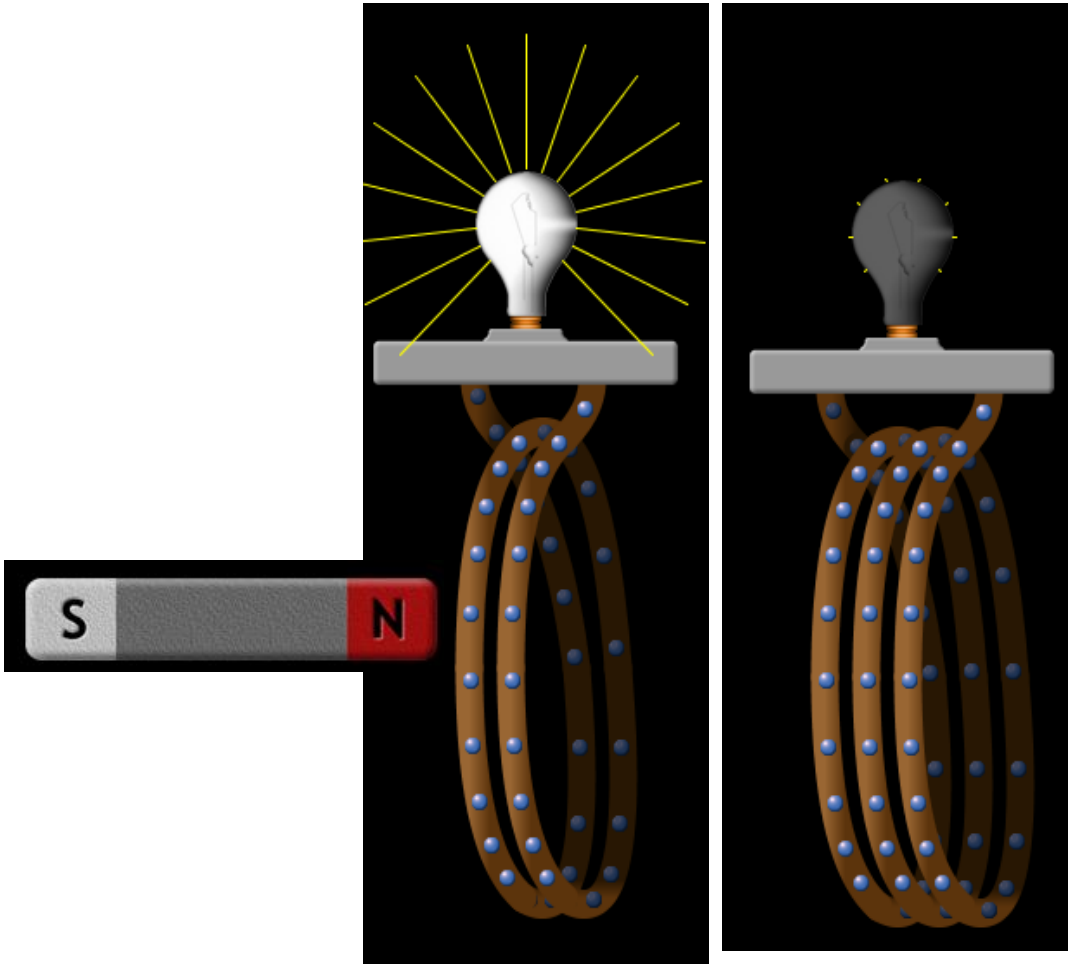

What would you expect the light to do if you change the coils from 2 to 3 and you move the magnet the same speed?

A. Show the same brightness

B. Show less brightness

C. Show more brightness

6.Which would be a more strong magnet?

A. A

B. B

C. They would be the same

D. Not enough information to decide

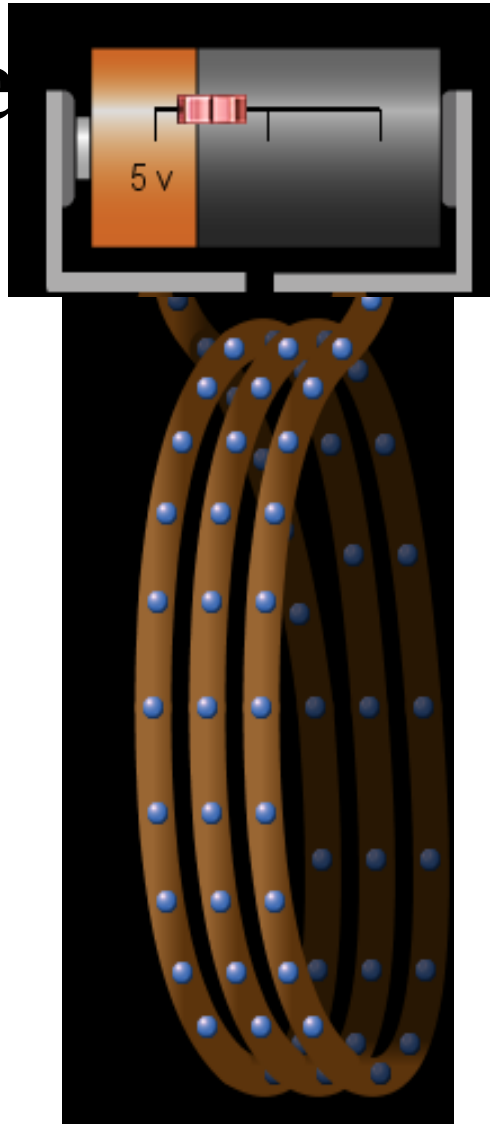

A

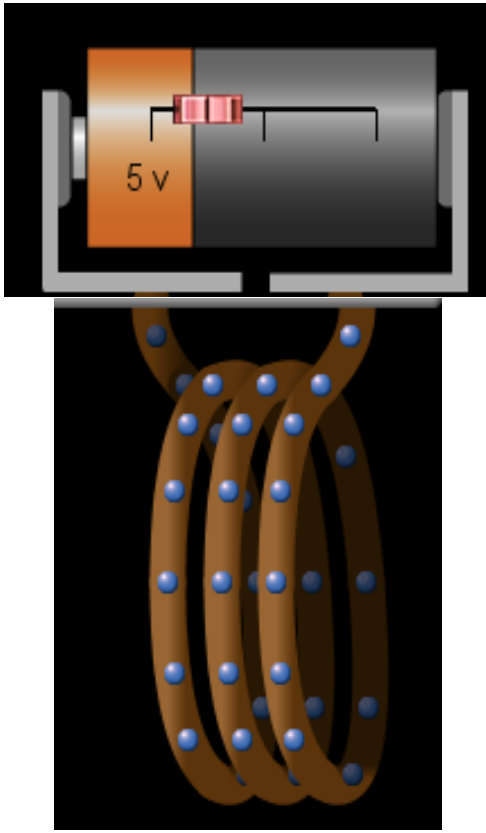

B

7.Which would be a more strong magnet?

A. A

B. B

C. They would be the same

D. Not enough information to decide

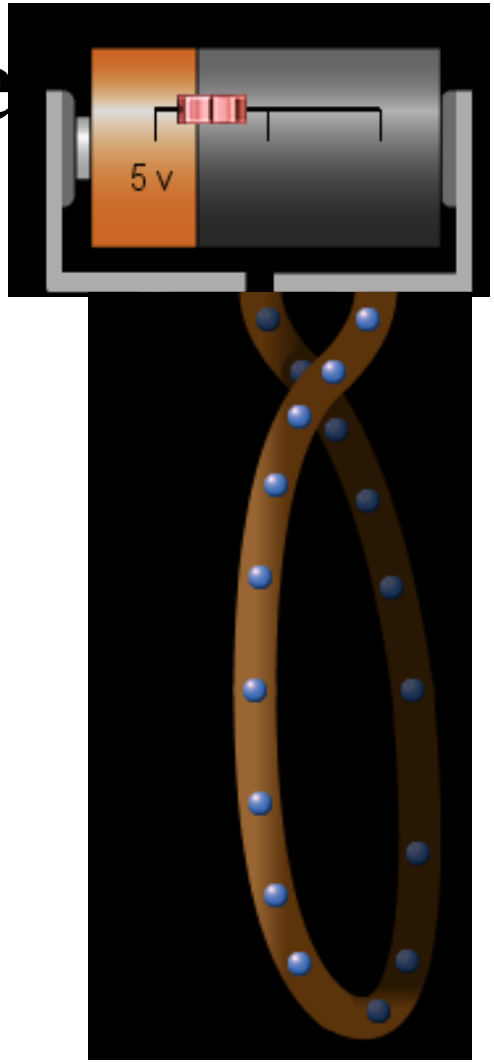

A

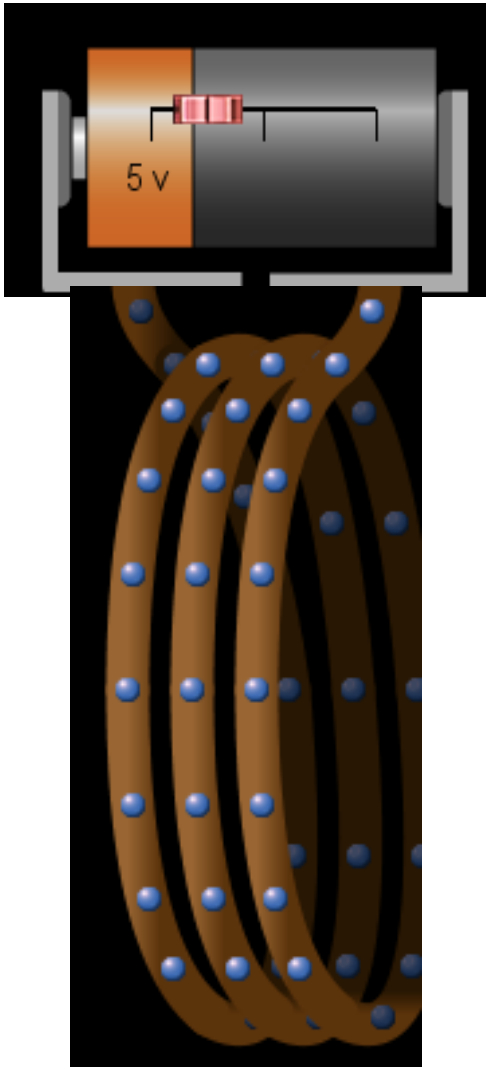

B

Gravity and Orbits Activity

Trish Loeblein 2/20/11

Learning Goals- Students will be able to

- Draw motion of planets, moons and satellites.
- Draw diagrams to show how gravity is the force that controls the motion of our solar system.
- Identify the variables that affect the strength of the gravity
- Predict how motion would change if gravity was stronger or weaker.

phet.colorado.edu

If our sun were twice as massive, how might the earth movement change?

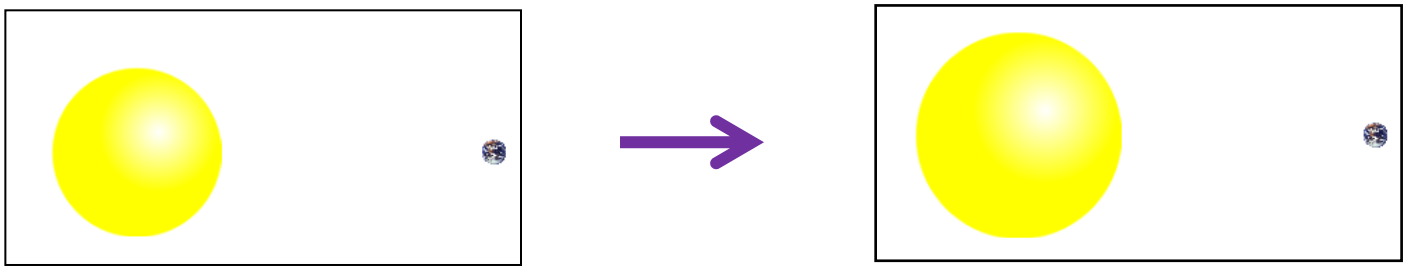

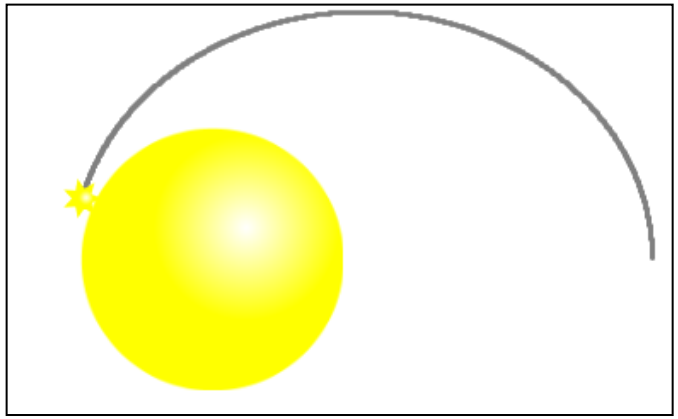

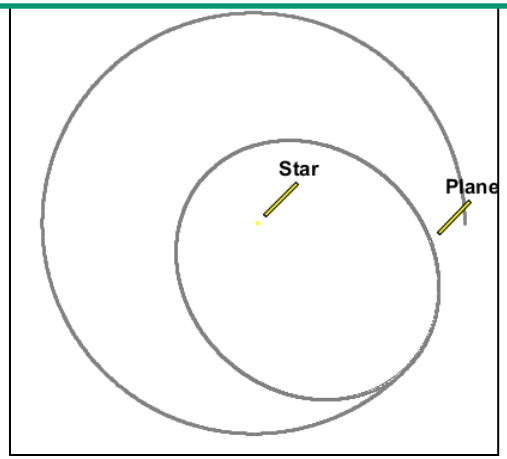

A. The earth would definitely crash into the sun

B. The path would be smaller

C. The path would not change

Which vector representation would show the moon between the earth and the sun? (black arrow Total Gravity Force moon)

A.

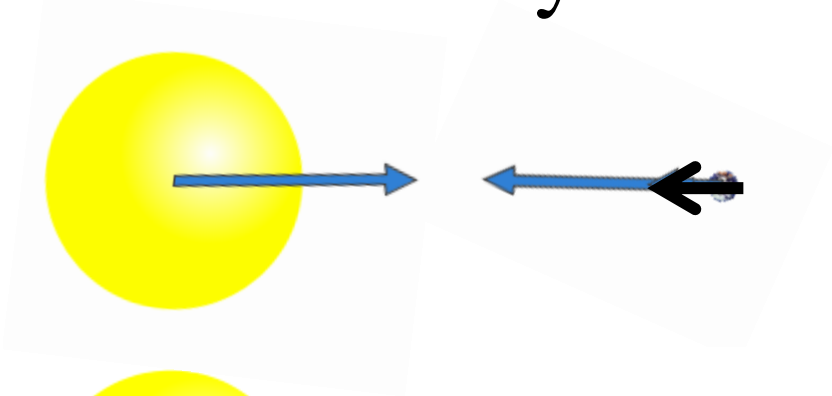

B.

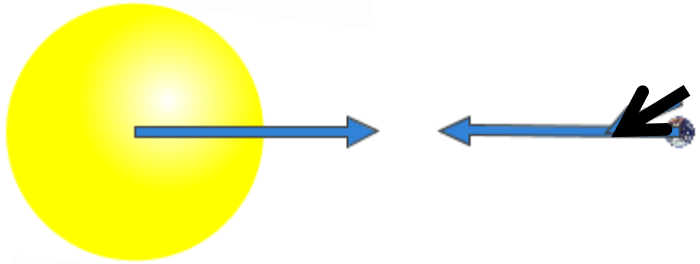

C.

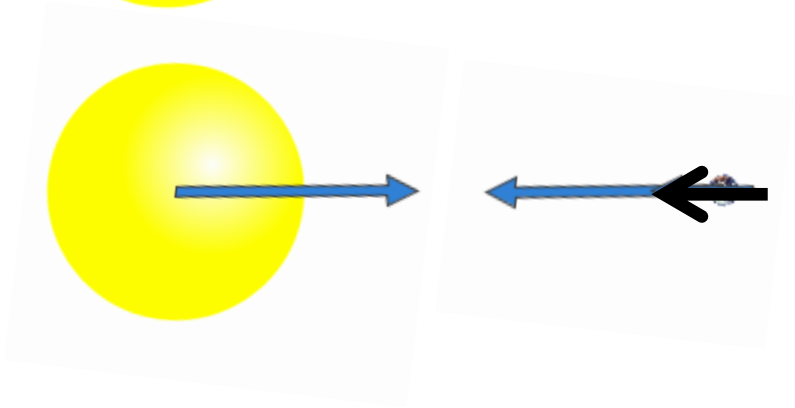

Use the simulation to show the path of the moon and the resulting vectors.

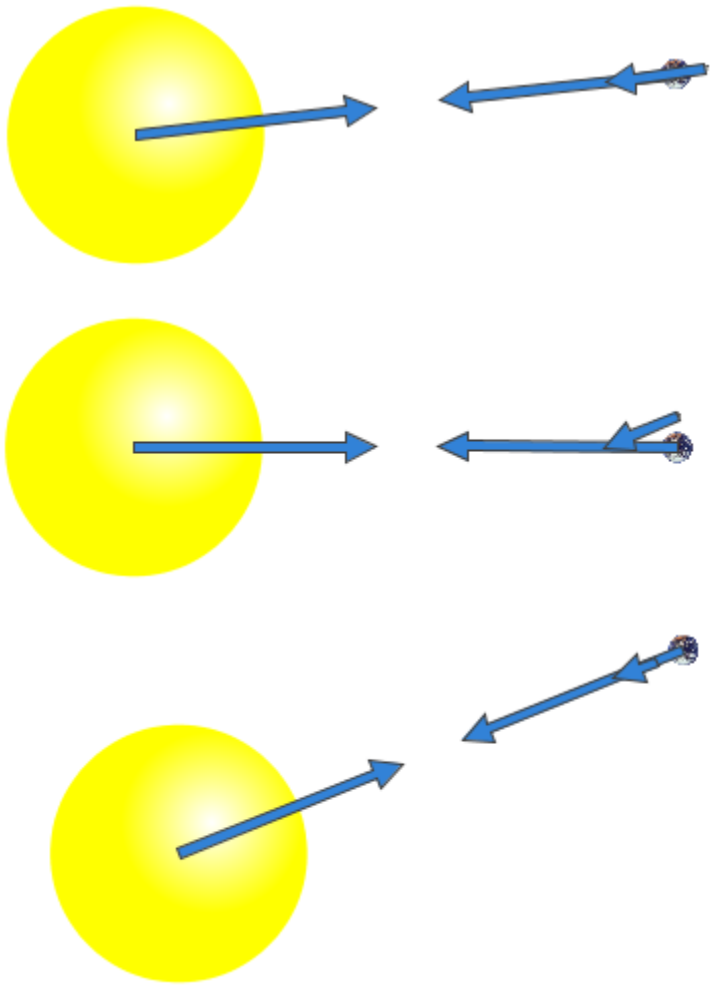

Remember that the placement of vectors in space is arbitrary. The point (0,0) can be anywhere.

Balloons and Static Electricity and *John Travoltage*

Activity link

Learning Goals: Students will be able to describe and draw models for common static electricity concepts. (transfer of charge, induction, attraction, repulsion, and grounding)

Trish Loeblein phet.colorado.edu

1.

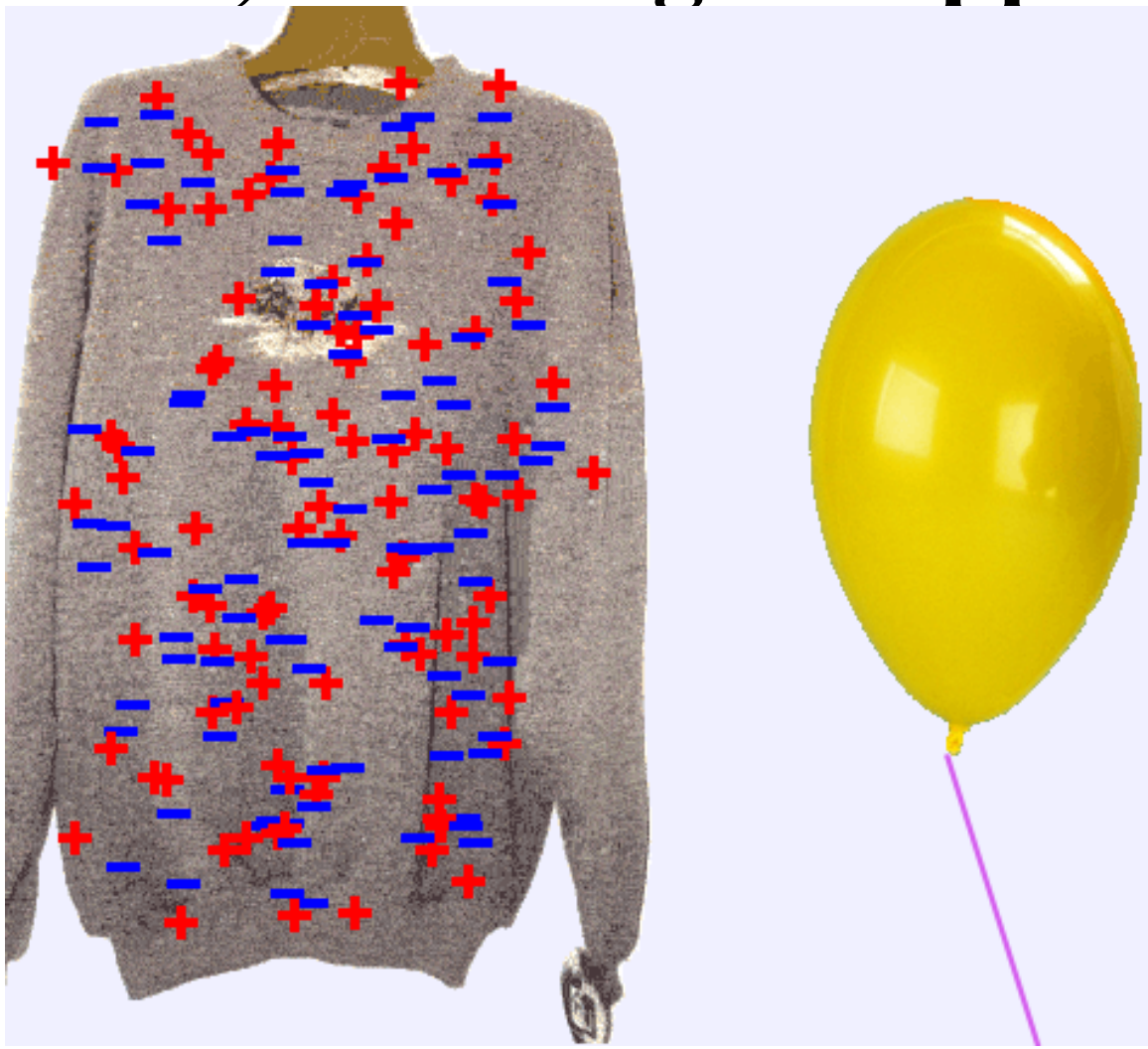

When the balloon is rubbed on the sweater, what might happen?

1. **When the balloon is rubbed on the sweater, what might happen?**

A. **Some positive charges in the sweater will move onto the balloon**

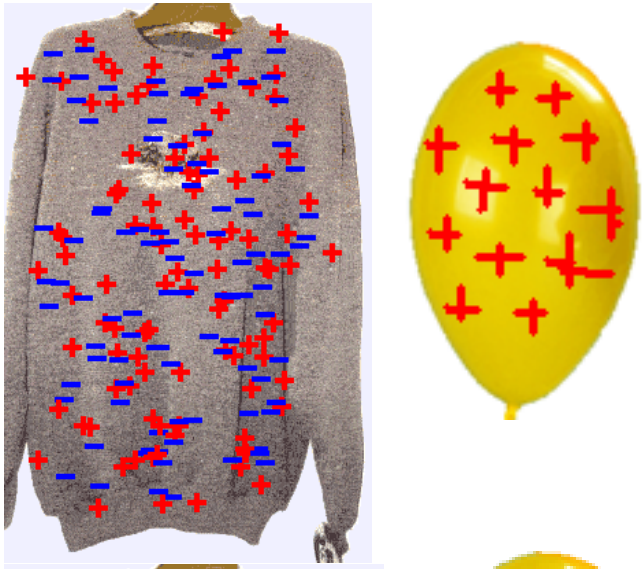

B. **Some negative charges in the sweater will move onto the balloon**

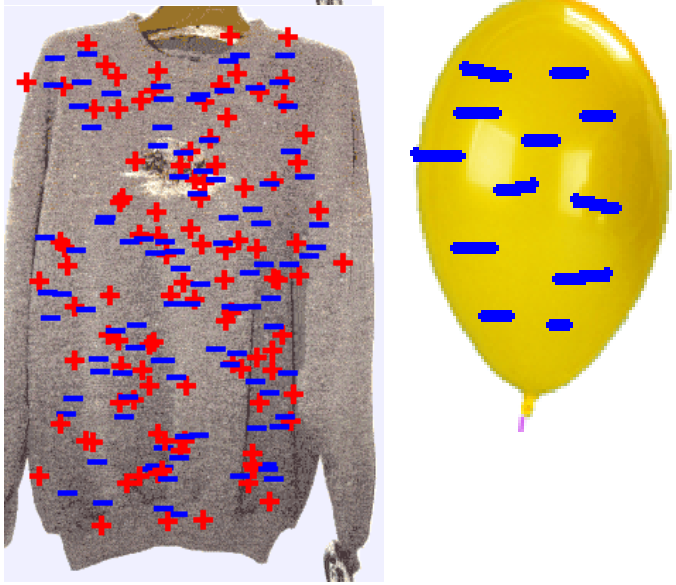

2.

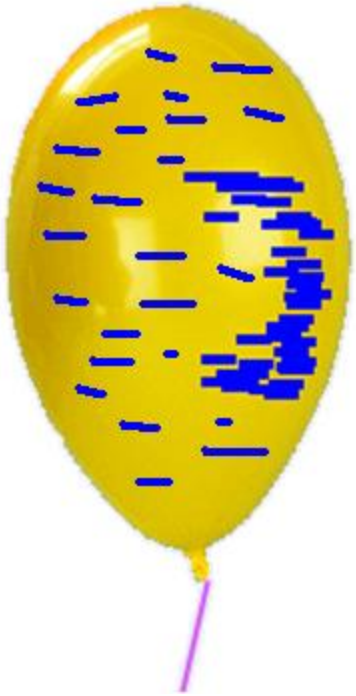

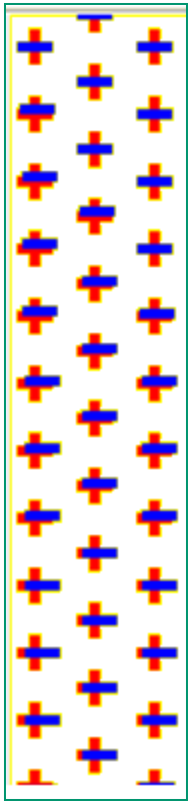

What do you think will happen when the balloon is moved closer to the wall?

Negatively charged balloon

Neutral wall

2. **What do you think will happen when the balloon is moved closer to the wall?**

A. Some positive charges in the wall will move towards the balloon

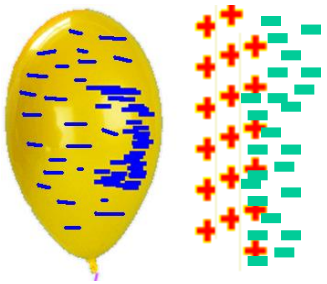

B. Some negative charges in the wall will move towards the balloon

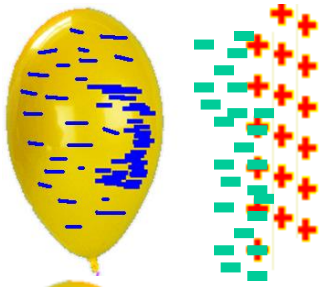

C. Some positive charges in the wall will go onto the balloon

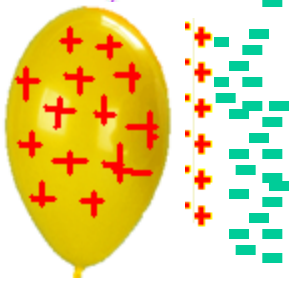

D. Some negative charges on the balloon will go to the wall

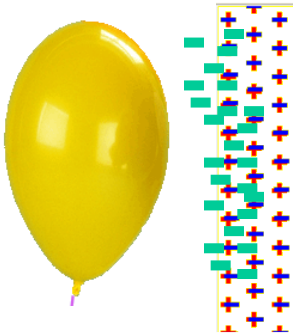

3.

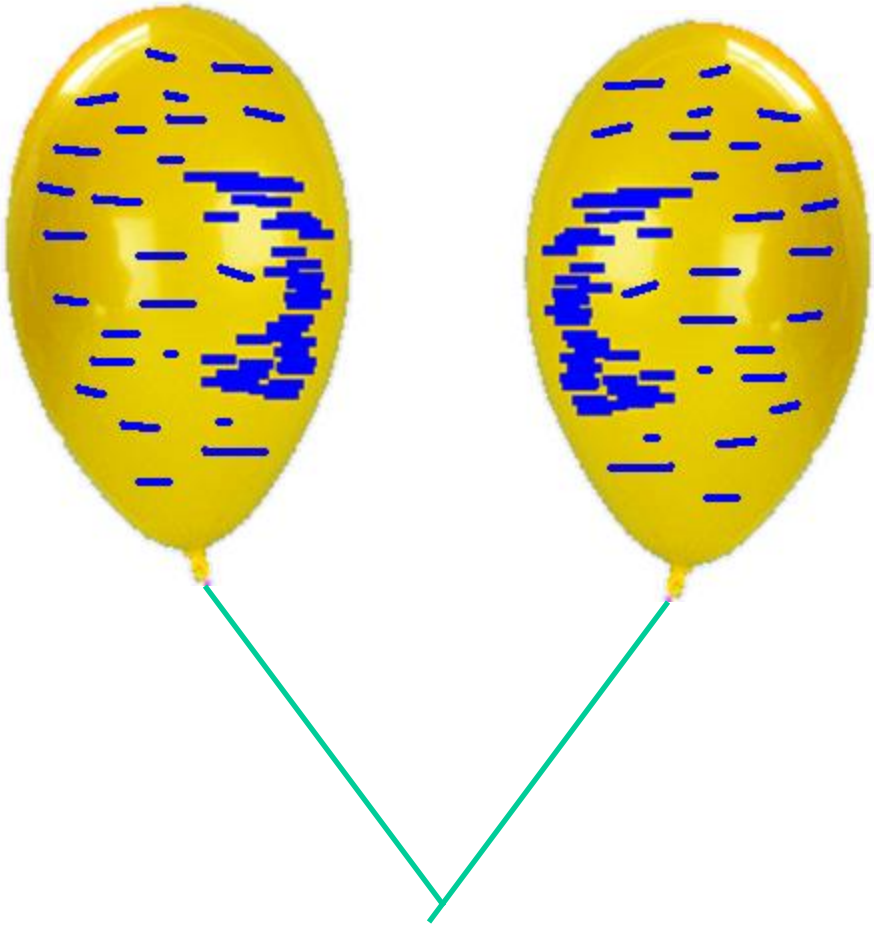

What do you think the balloons will do?

Negatively charged balloon

Negatively charged balloon

3. **What do you think the balloons will do?**

A. The balloons will move towards each other

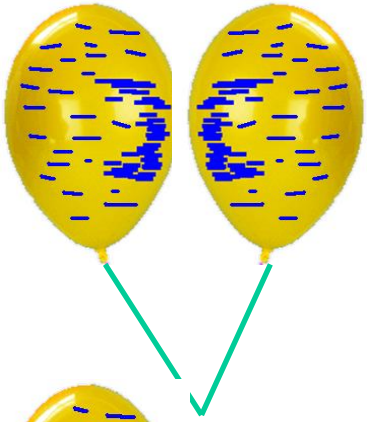

B. The balloons will move away from each other

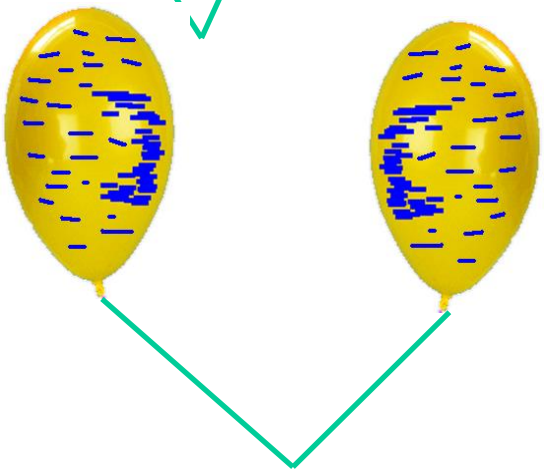

C. The balloons will not move.

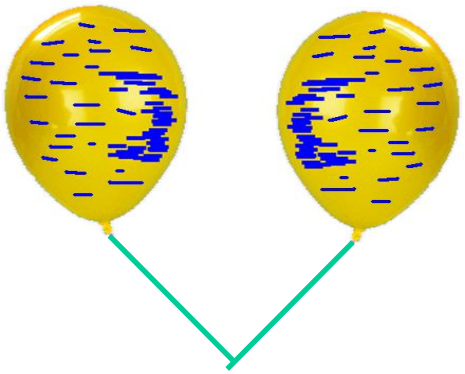

4.

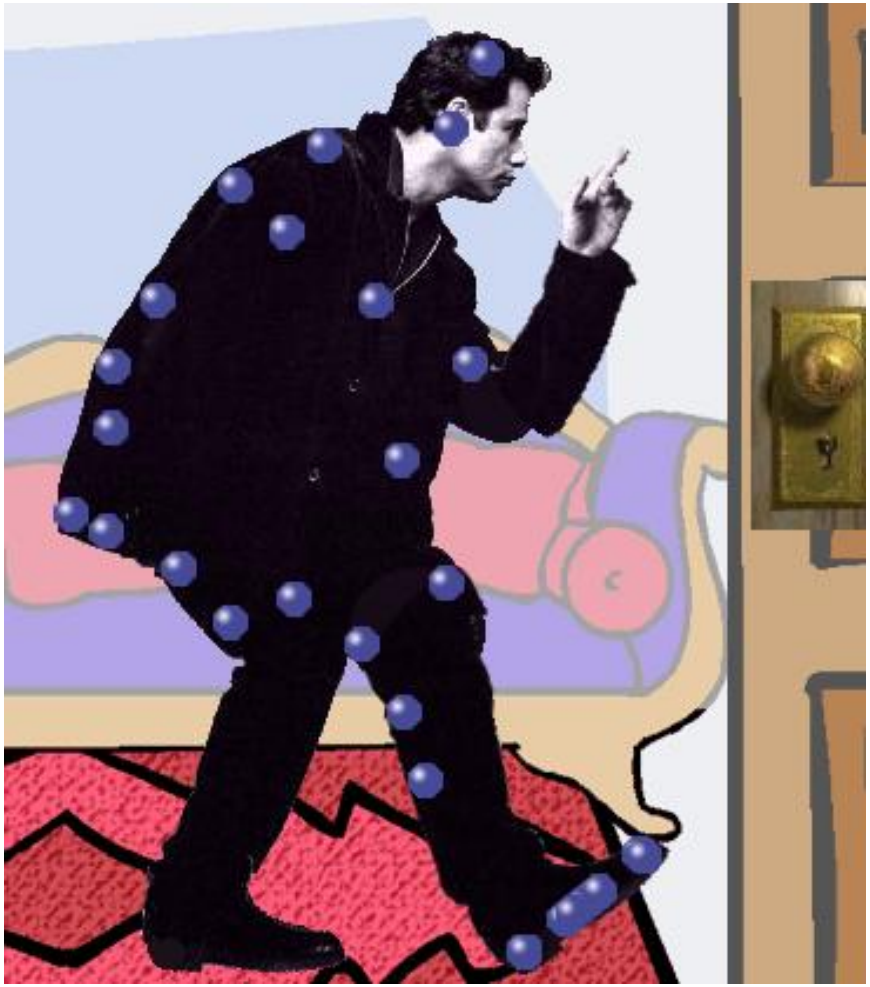

What might happen to the charge on the man when he touches the door knob?

4. **What might happen to the charge on the man when he touches the door knob?**

A. Most electrons will go into the knob and down to the earth.

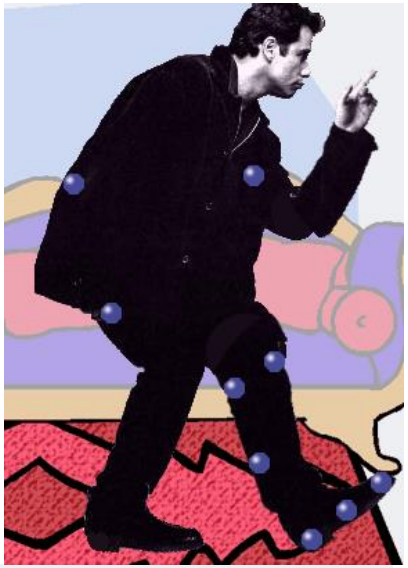

B. Some electrons will go from the earth through the knob and into the man.

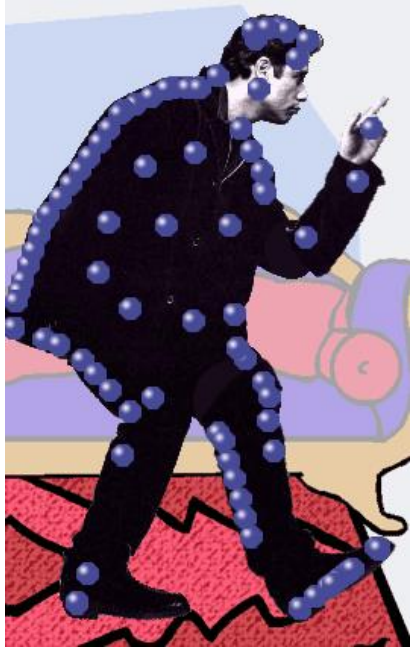

Wave Interference Activity is a demo that uses three simulations: *Waves on a String, Wave Interference, and Sound*.

Trish Loeblein phet.colorado.edu

Learning Goals: Students will be able to

- Predict the pattern of a reflected wave
- Relate two dimensional representations of waves to three dimensional waves
- Explain wave patterns from interfering waves *(Apply the superposition principle to water, sound and light)*
- Recognize the Doppler effect and predict the change in frequency that occurs.

1.

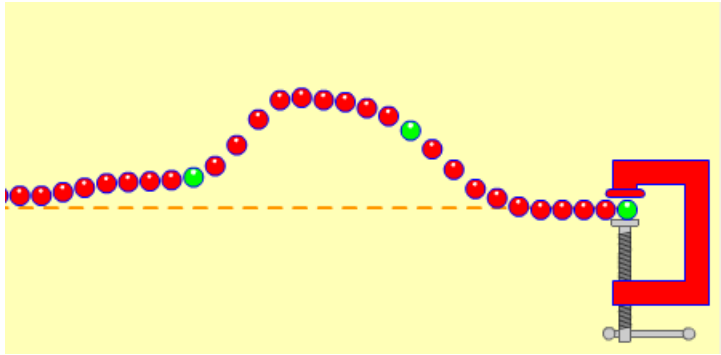

What will this wave look like after it reflects?

Fixed end

A.

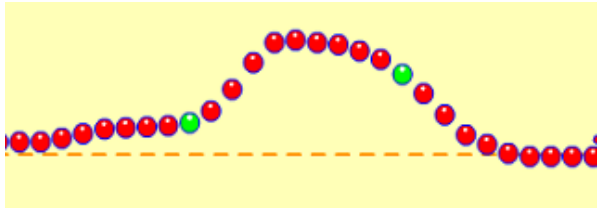

B.

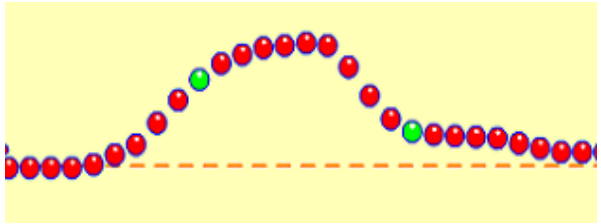

C.

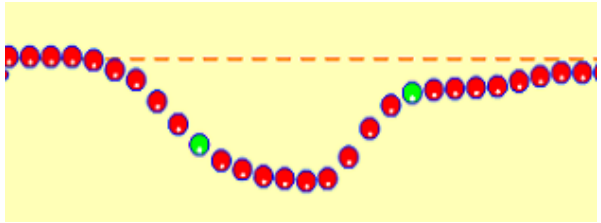

D.

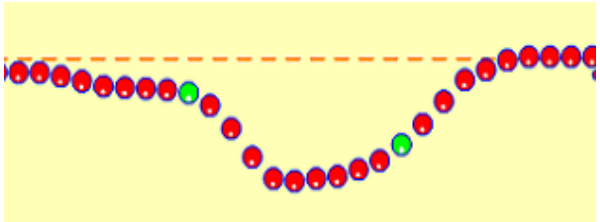

2.

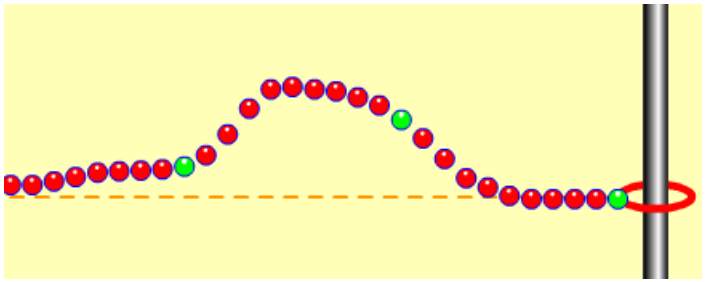

What will this wave look like after it reflects?

Loose end

A.

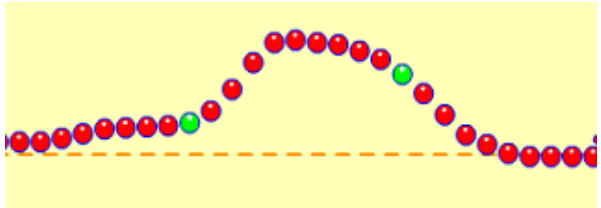

B.

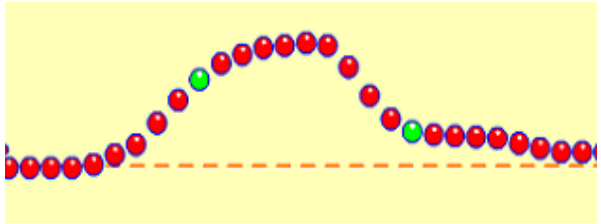

C.

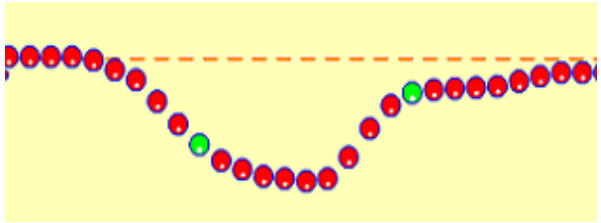

D.

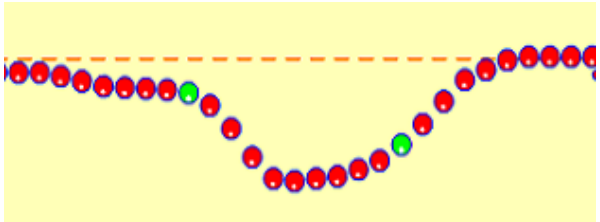

Draw what you think this wave will look like after reflecting off the barrier.

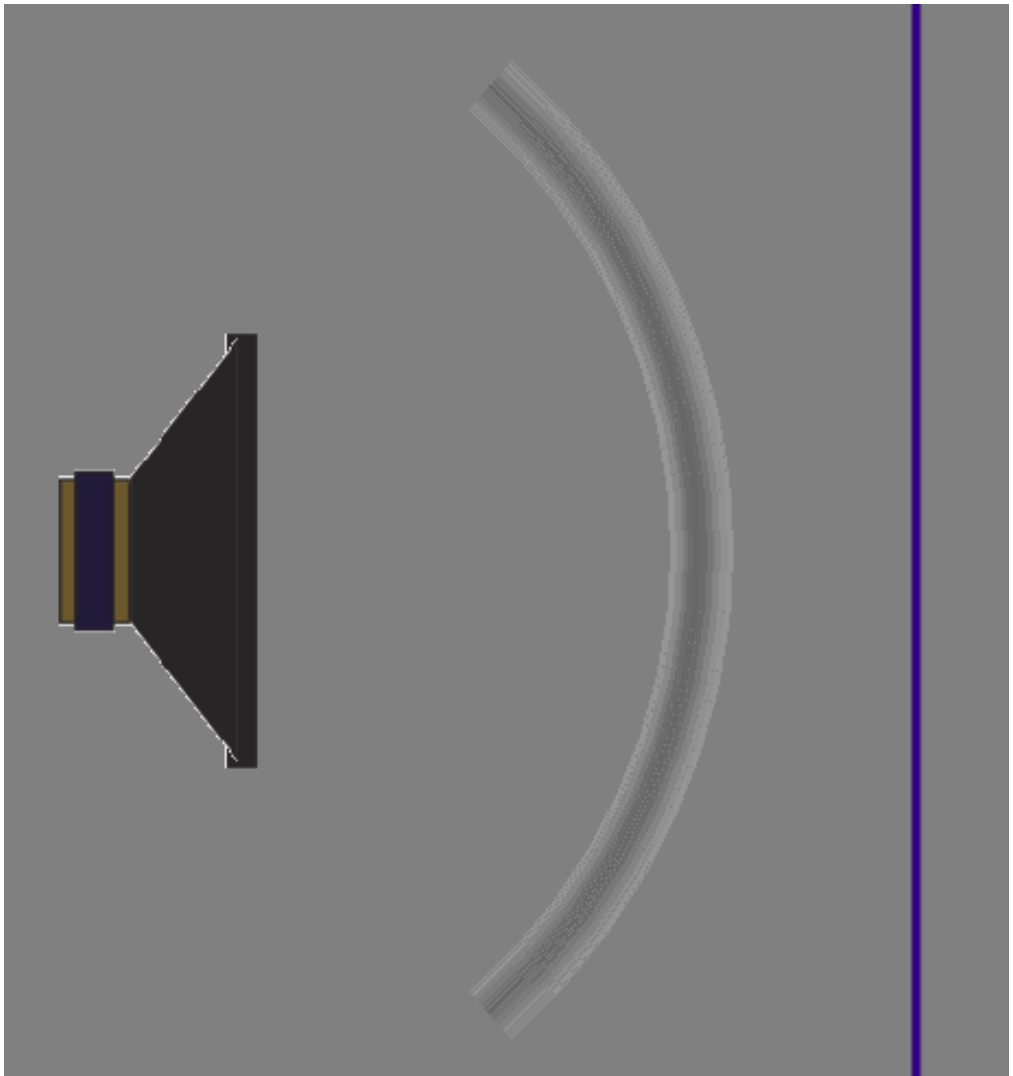

3. Which one is the reflection pattern?

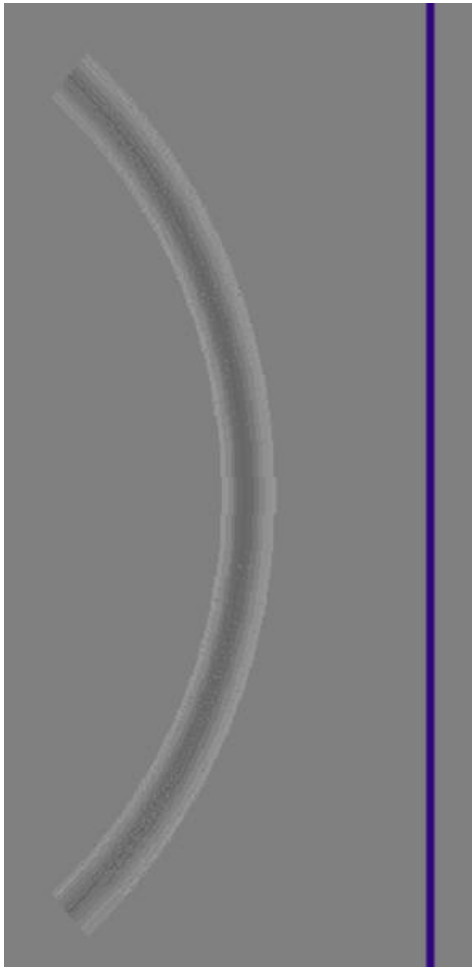

Wave pulse from speaker

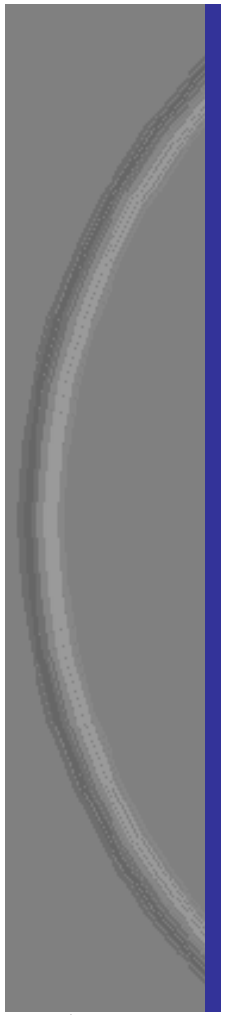

A

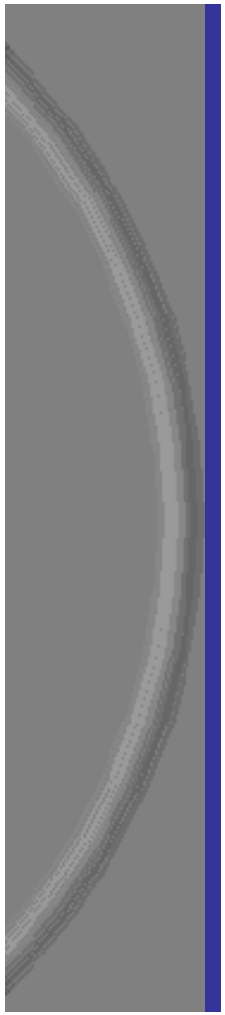

B

“Sound waves are three dimensional.”

Talk to your partner:

- What evidence you have that supports this.
- How the wave could be represented
- How would reflection change?

Sketch what you think the pattern will look like

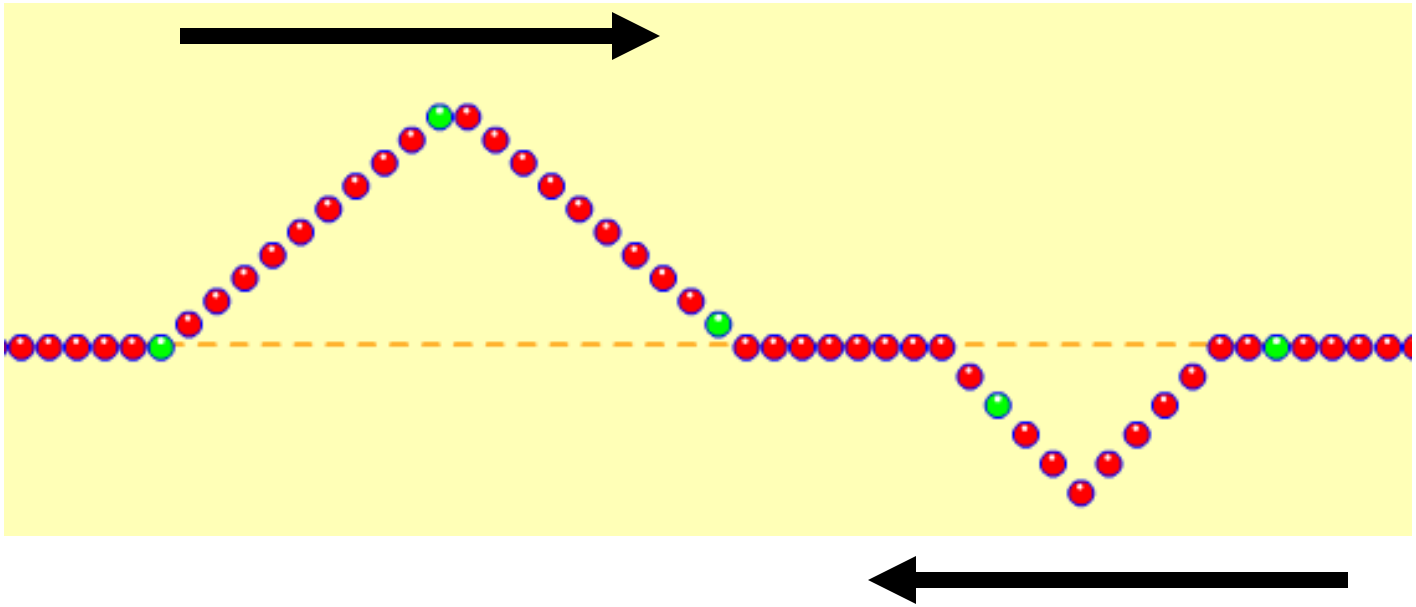

Measurements

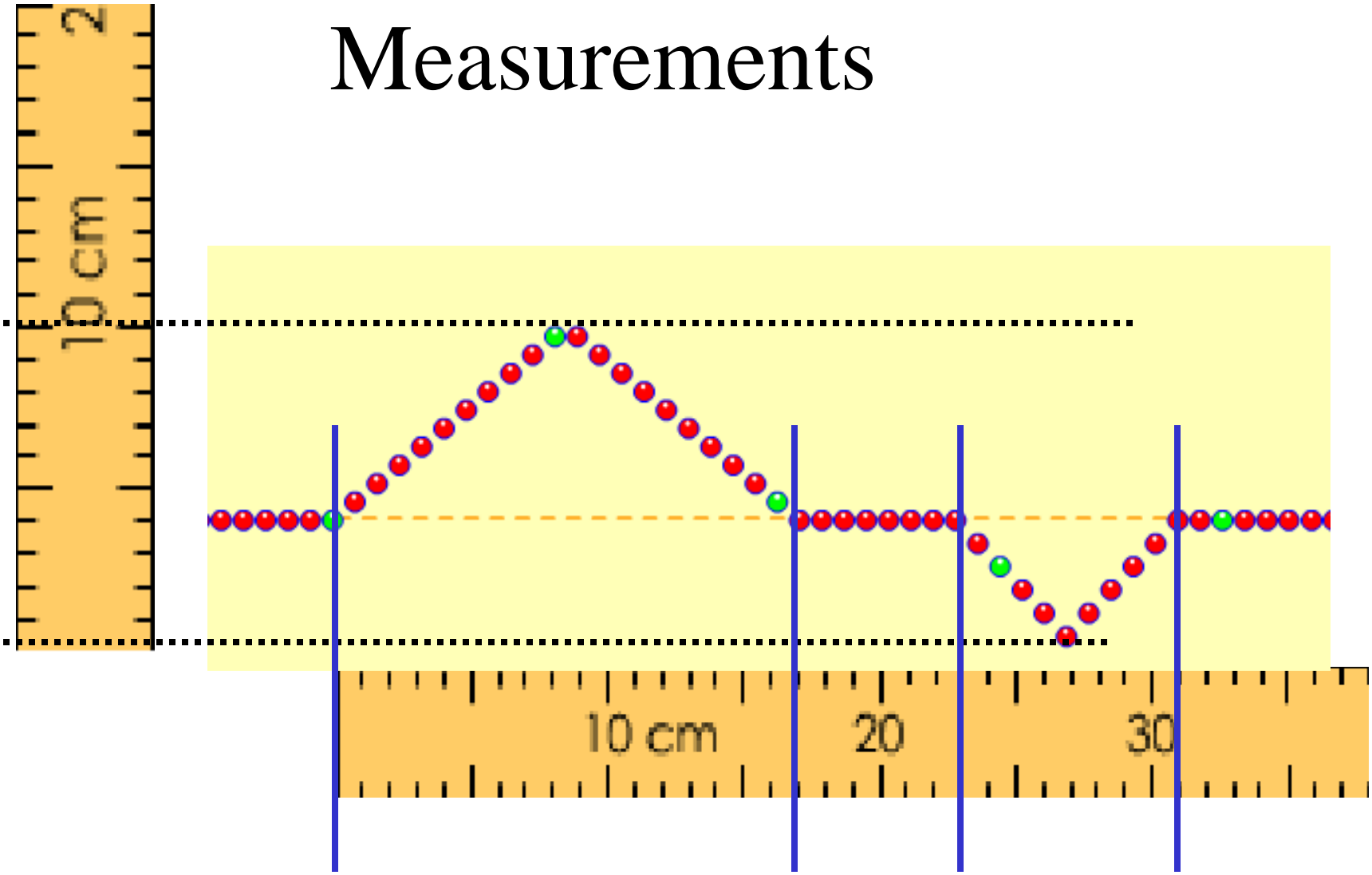

Paused clips

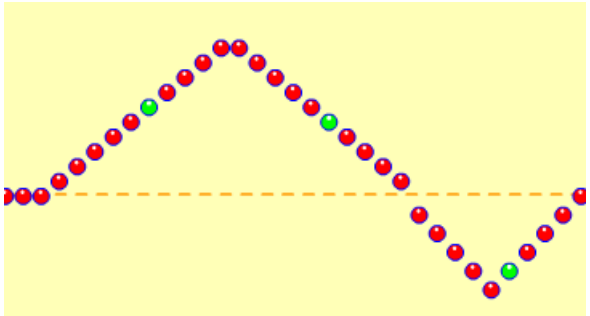

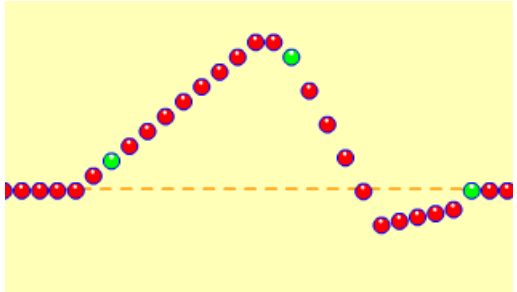

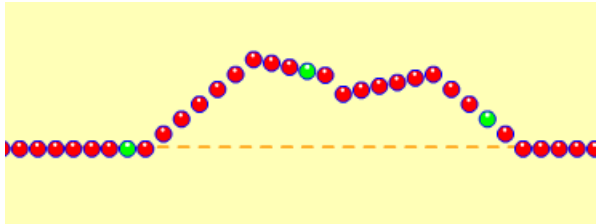

Resonance

Activity

by Trish Loeblein and Mike Dubson

Learning Goals: Students will be able to:

1. Describe what resonance means for a simple system of a mass on a spring.
2. Identify, through experimentation, cause and effect relationships that affect natural resonance of these systems.
3. Give examples of real-world systems to which the understanding of resonance should be applied and explain why. (not addressed in CQ's)

1.

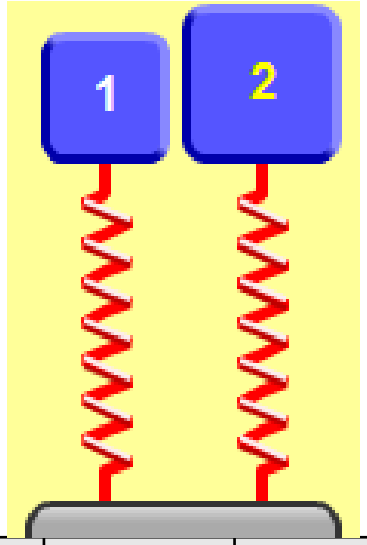

Which system will have the lower resonant frequency?

Mass (kg)	**2.5**	**5.0**
Spring constant (N/m)	**100**	**100**

A) 1 B) 2 C) Same frequency

2.

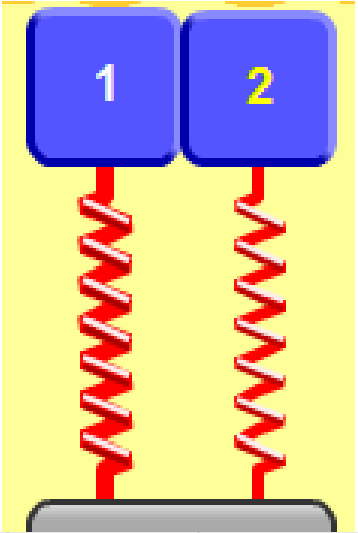

Which system will have the lower resonany frequency?

Mass (kg)	**5.0**	**5.0**
Spring constant (N/m)	**200**	**100**

A) 1 B) 2 C) Same frequency.

3.

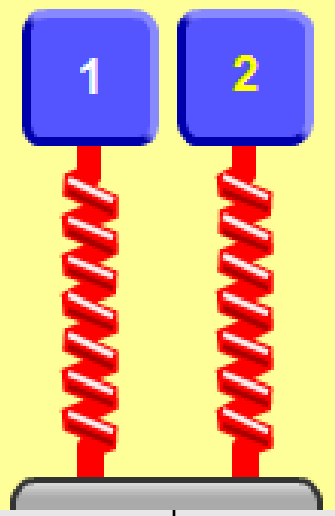

Which system will have the lower resonance frequency?

Mass (kg)	**3.0**	**3.0**
Spring constant (N/m)	**400**	**400**
Driver Amplitude (cm)	**0.5**	**1.5**

A) 1 B) 2 C) Same frequency.

4.

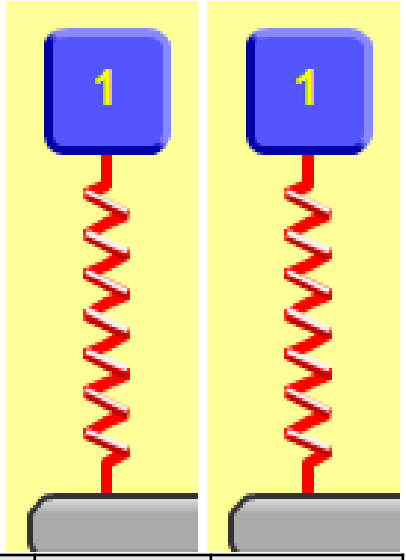

Which best describes how the motion of the masses vary?

A. Less driver amplitude results in greater max height & faster oscillation

B. More driver amplitude results in greater max height & faster oscillation

C. Less driver amplitude results in greater max height

D. More driver amplitude results in greater max height

Mass (kg)	**3.0**	**3.0**
Spring constant (N/m)	**400**	**400**
Driver Amplitude (cm)	**0.5**	**1.5**

4.

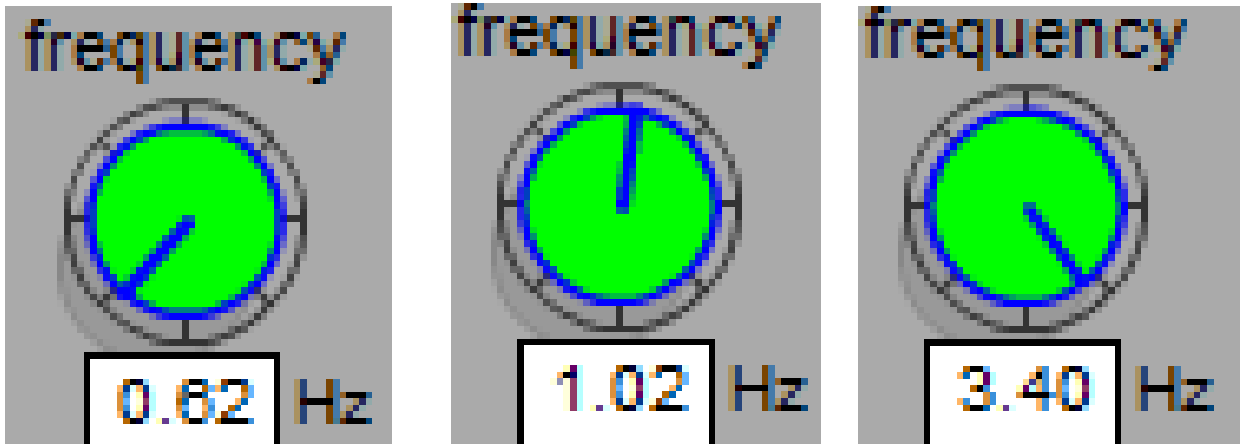

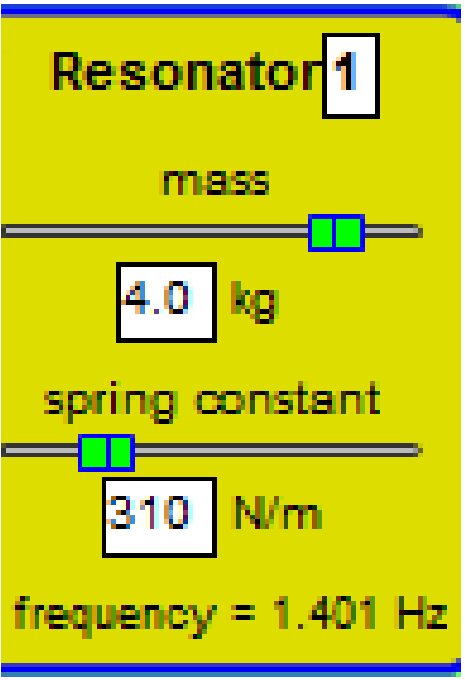

If the frequency f of the driver is not the same as the resonant frequency, which statement is most accurate?

The steady-state amplitude is ..

a) **smallest at the highest driver f.**

b) **largest at the highest driver f.**

c) **is largest at driver f nearest the resonant frequency.**

d) **is independent of driver f.**

Under Pressure (also Fluid Pressure Flow- Pressure tab) Activity

by Trish Loeblein June 2012

Learning goals:

Students will be able to

1. **Investigate how pressure changes in air and water.**
2. **Discover how you can change pressure.**
3. **Predict pressure in a variety of situations**

phet.colorado.edu

1.

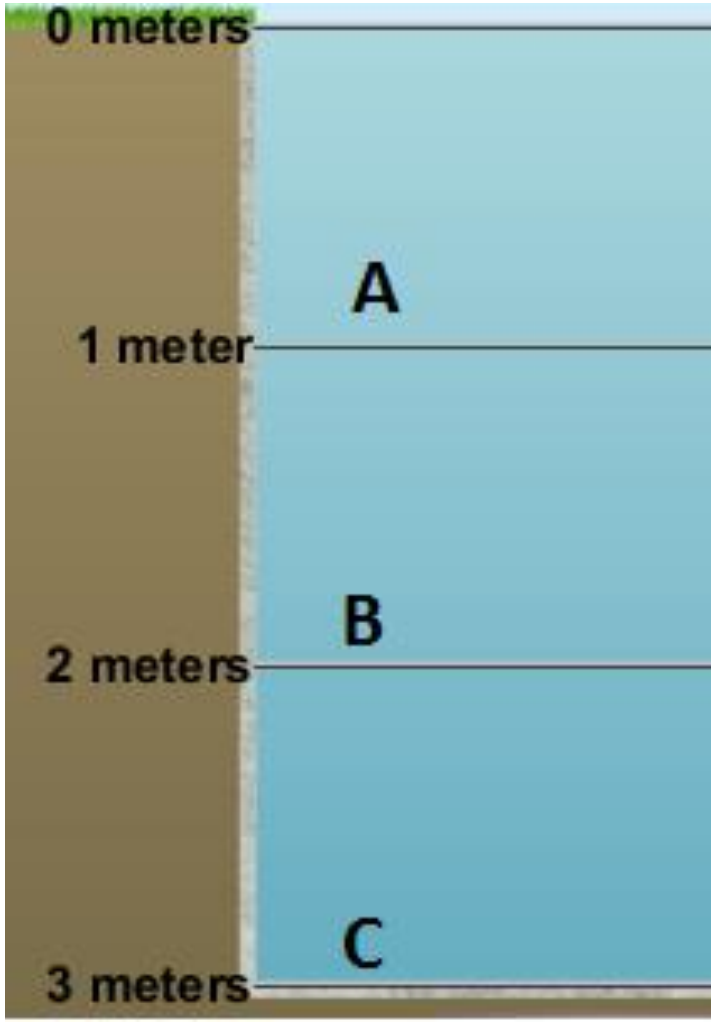

Order from lowest to highest pressure.

A. A<B<C

B. C<B<A

C. all are equal

2. Look at the markers. Order from lowest to highest pressure.

X

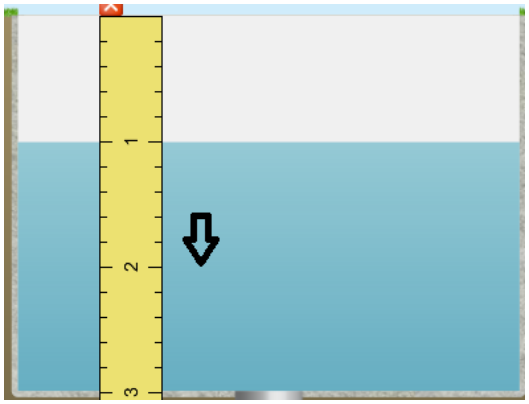

Y

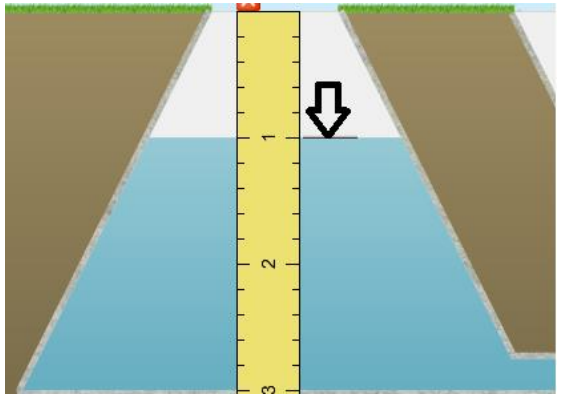

Z

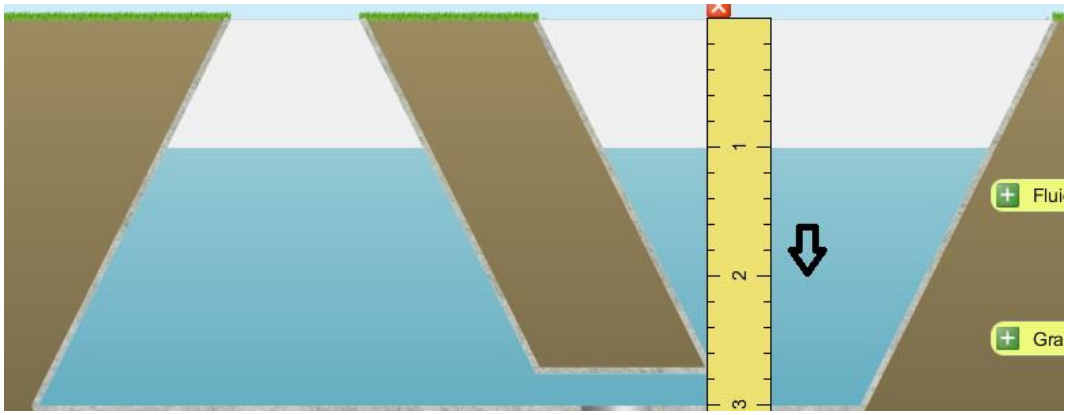

A. Y<Z<X
B. Y<X<Z
C. Z<X<Y
D. X<Z<Y
E. two are equal

3.

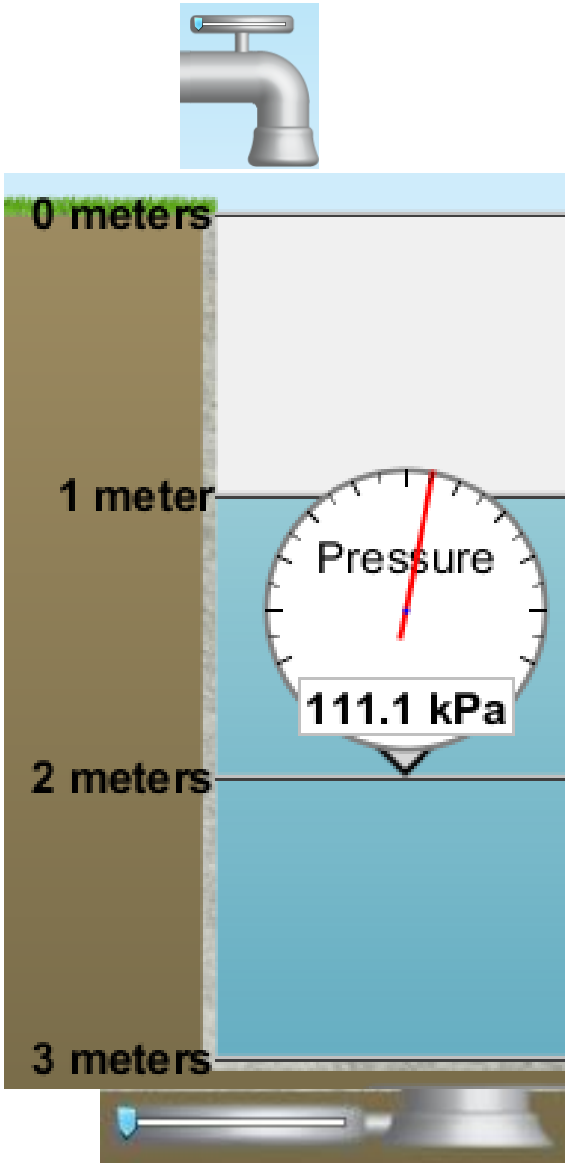

What will happen to the pressure if more water is added?

A. increase

B. decrease

C. stay the same

4.

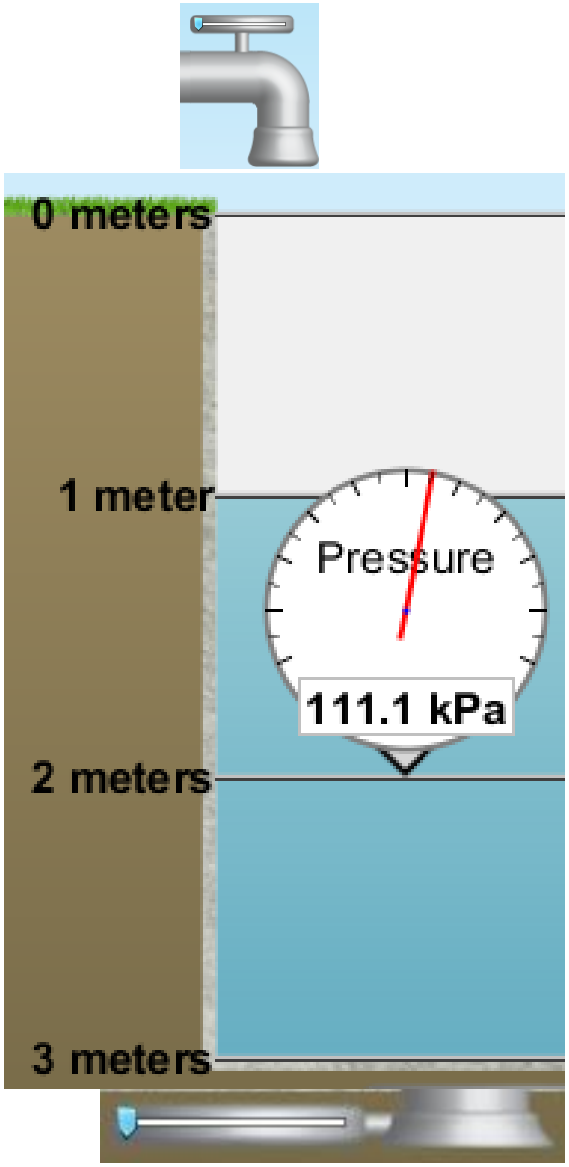

What will happen to the pressure if more water is added while the same amount is removed?

A. increase

B. decrease

C. stay the same

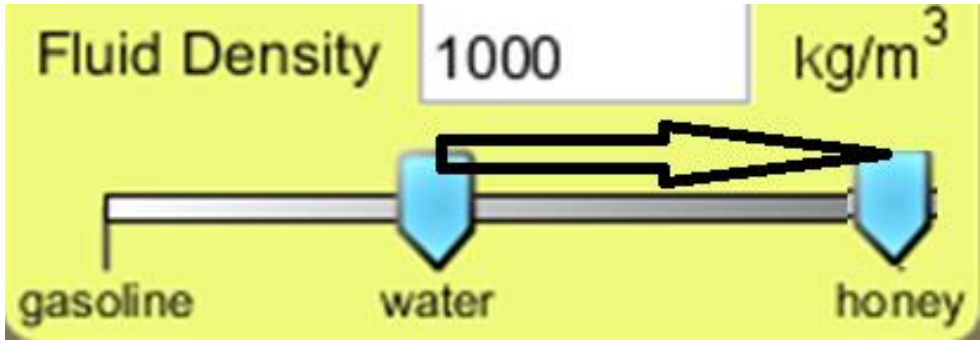

5.

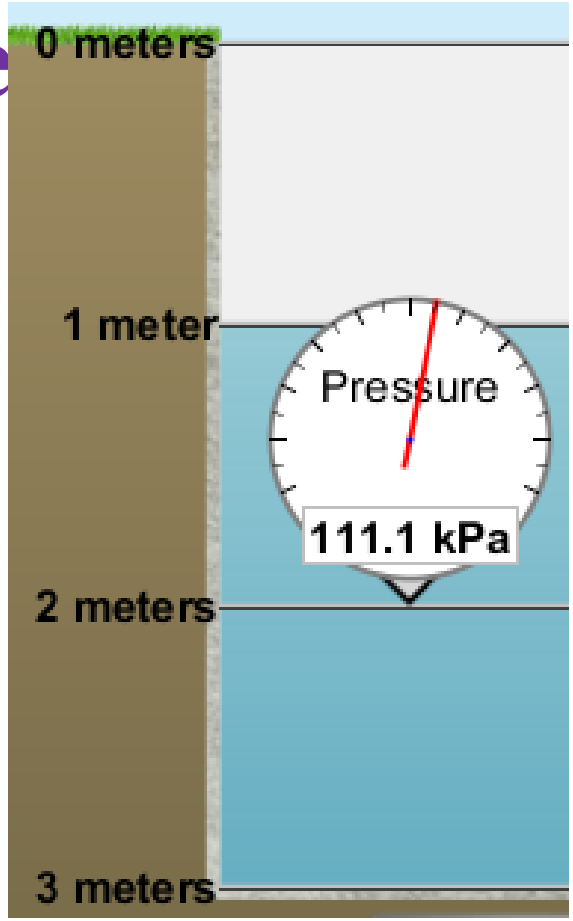

What will happen to the pressure if the fluid were changed to honey?

A. increase

B. decrease

C. stay the same

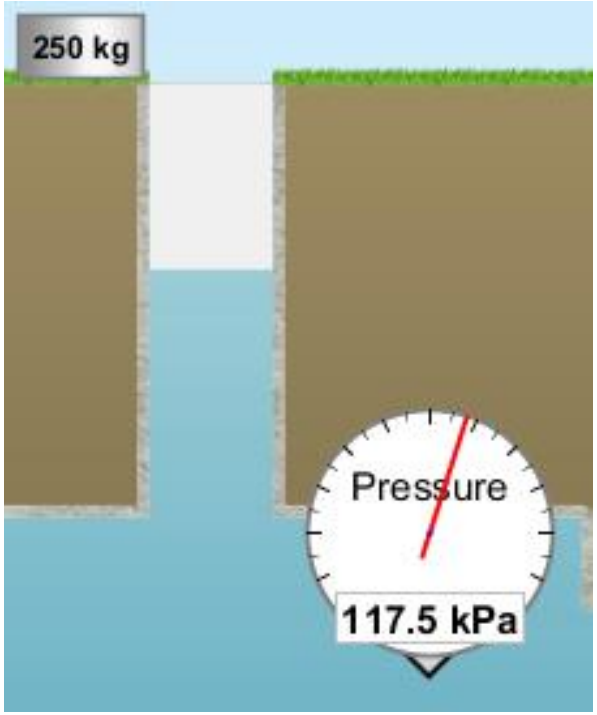

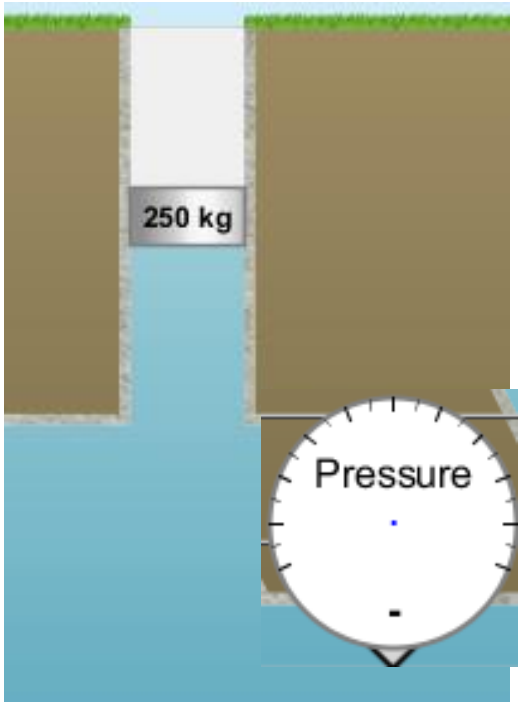

6. If the 250 kg mass was put on the water column, what will happen to the pressure?

A. increase
B. decrease
C. stay the same

7.

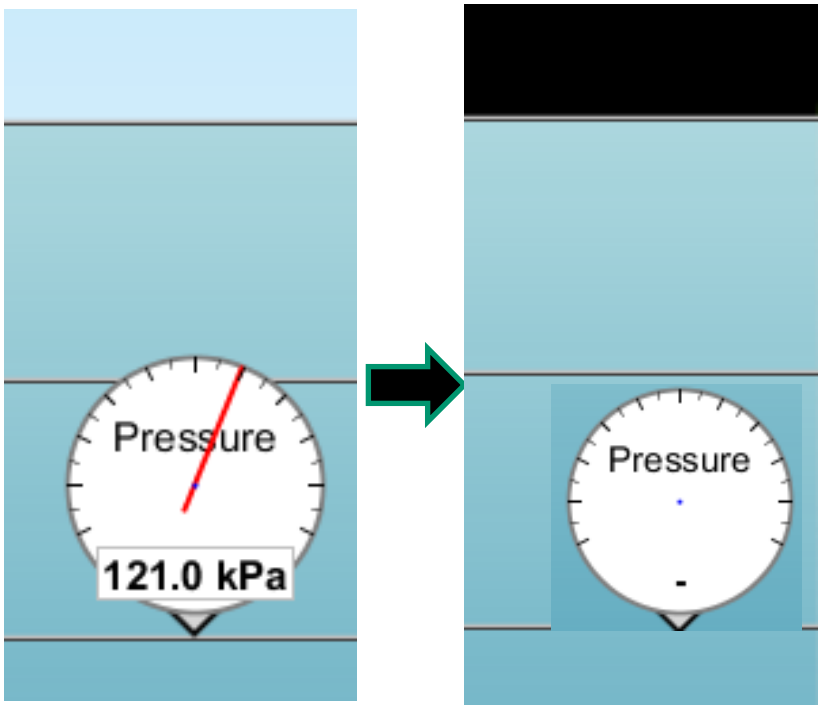

If the only change was to remove the air pressure , what will happen to the pressure?

A. increase by 101.3 kPa
B. decrease by 101.3 kPa
C. stay the same
D. Something else

8.

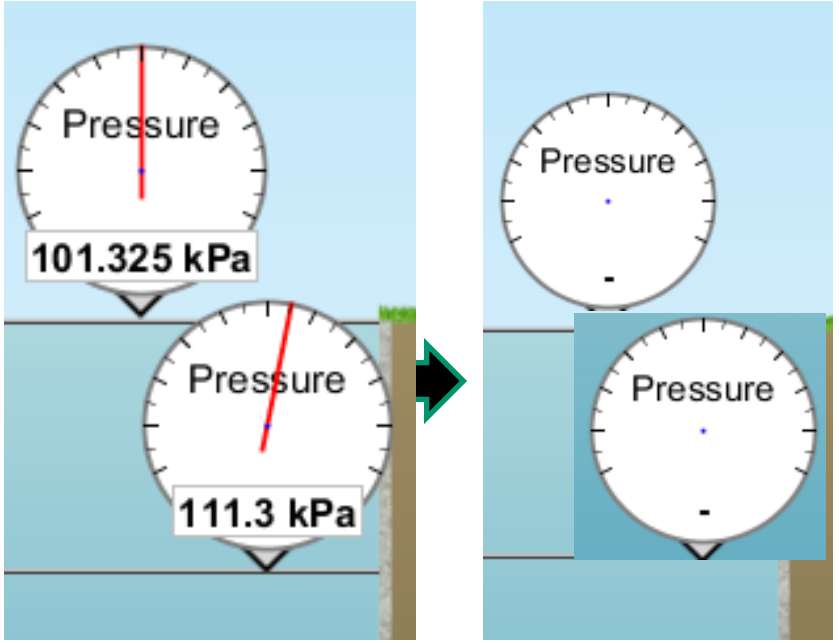

If the only change was to go to a place where the gravity was doubled, what will happen to the pressure?

A. Both pressures would double
B. Only the air pressure would double
C. The air pressure would double, and the water pressure would increase some
D. Something else

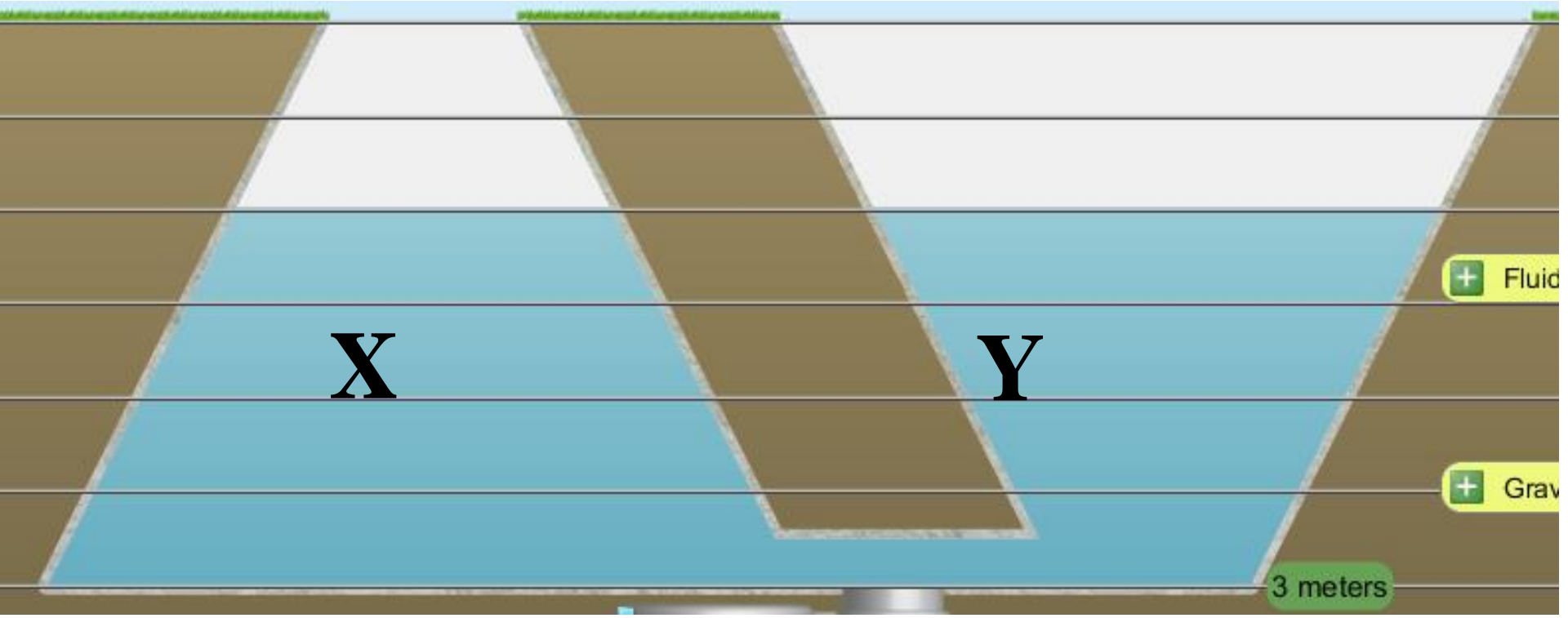

9. How do the pressures at the two locations compare?

A. X>Y
B. Y>X
C. They are the same

Density

by Trish Loeblein

used with Density Activity

Learning Goals:

Students will be able to use macroscopic evidence to:

- Measure the volume of an object by observing the amount of fluid it displaces or can displace.
- Provide evidence and reasoning for how objects of similar:
  - mass can have differing volume
  - volume can have differing mass.
- Identify the unknown materials by calculating density using displacement of fluid techniques and reference tables provided in the simulation.

1.

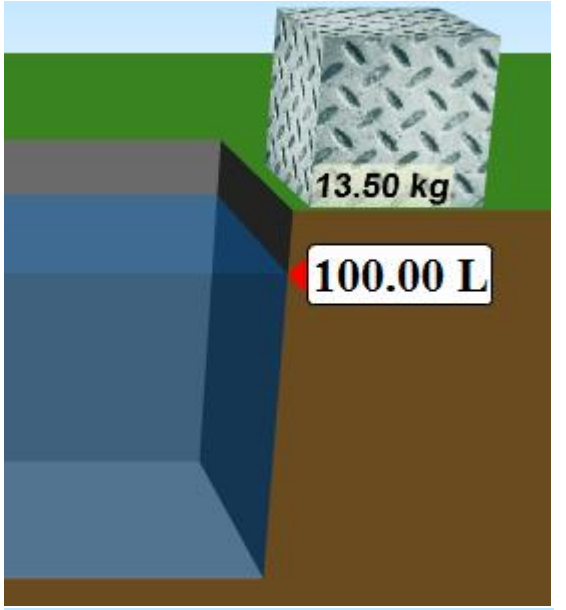

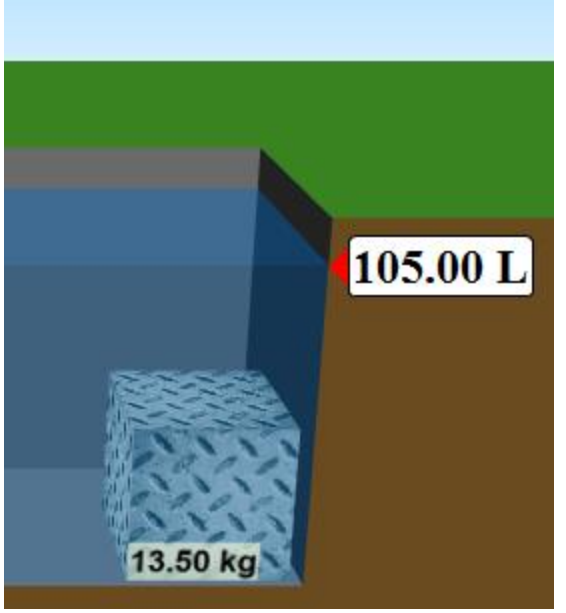

You put in a pool with 100 L of water. Then you drop an aluminum block in and the volume rises to 105 L. What is the volume of the block?

A.5L

B.105 L

C.Depends on block shape

D.Not enough information

2.

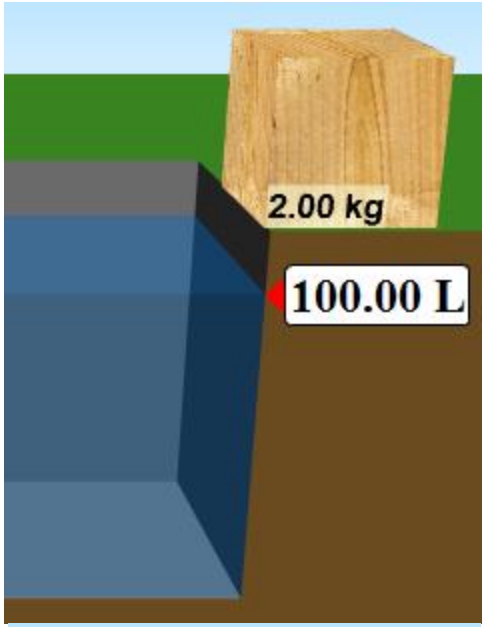

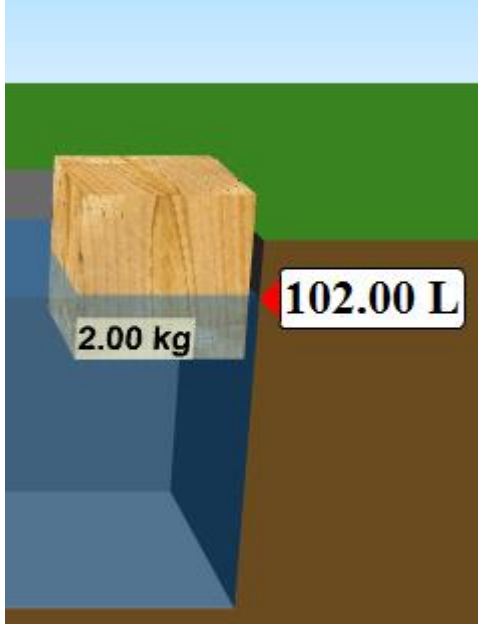

You put in a pool with 100 L of water. Then you drop an wood block in and the volume rises to 102 L. What is the volume of the block?

A.5L

B.105 L

C.Depends on block shape

D.Not enough information

3.

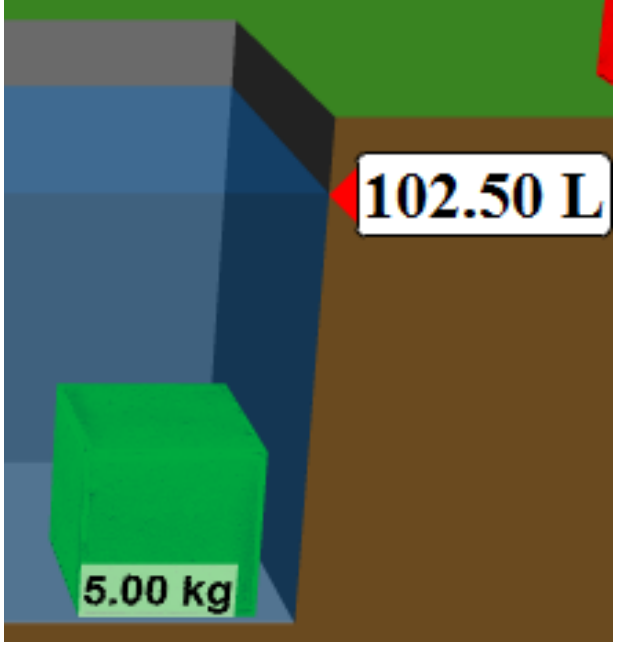

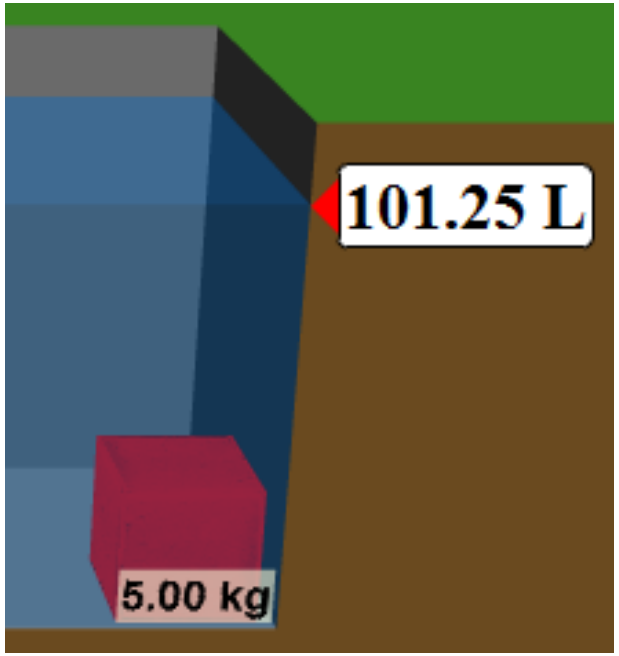

Two different blocks, both with a mass of 5 kg have different volumes. How is it possible?

A. One is more dense

B. They are made of the same material

C. They are made of different material

D. More than one of these

E. None of the above

4.

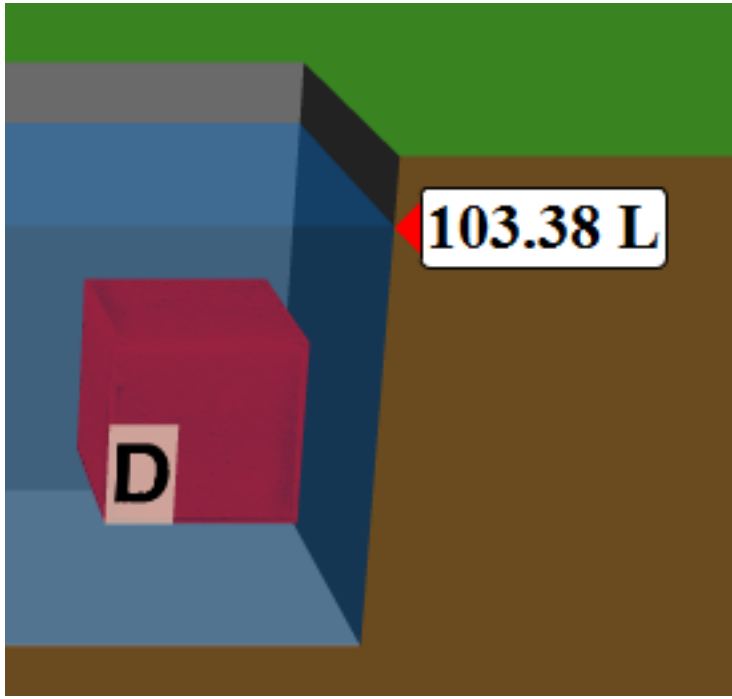

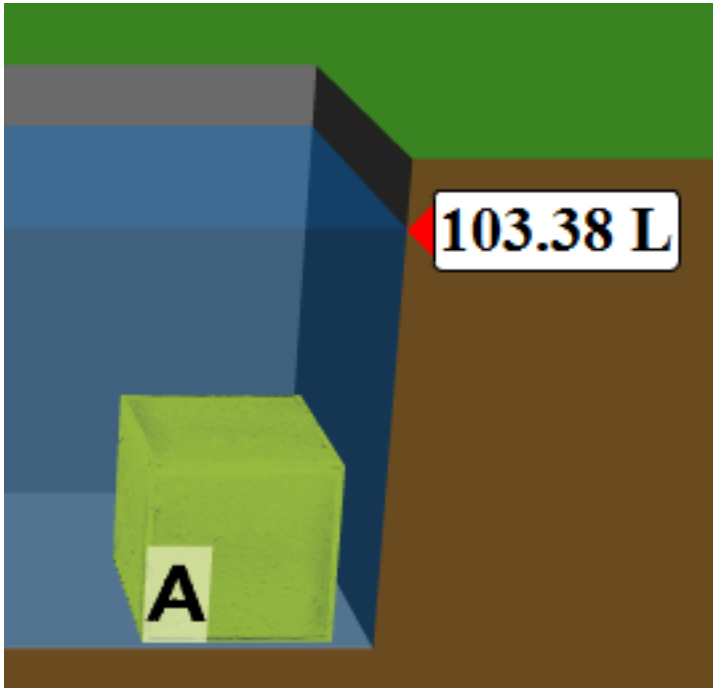

Two different blocks, both with a volume of 3.38L have different mass. What would be a good explanation?

A. A is more dense

B. D is more dense

C. A sinks

D. D floats

E. More than one of these

Some information for 4

Volume changes when *submersed*

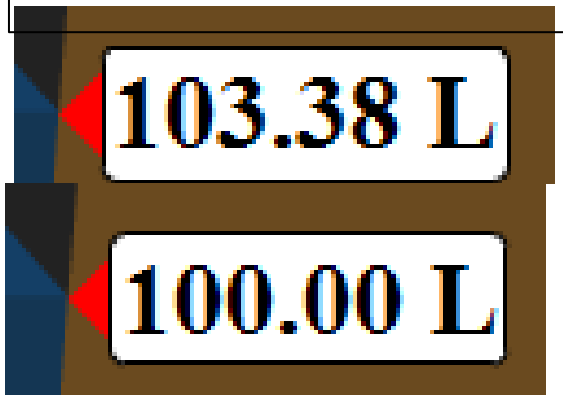

Mass found using scale

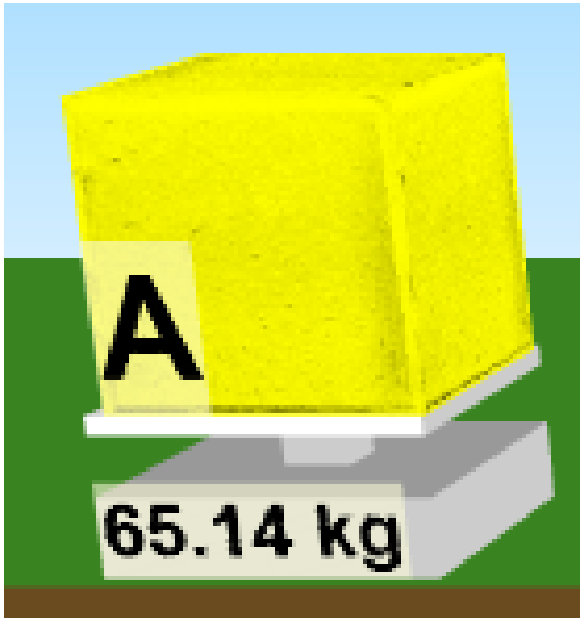

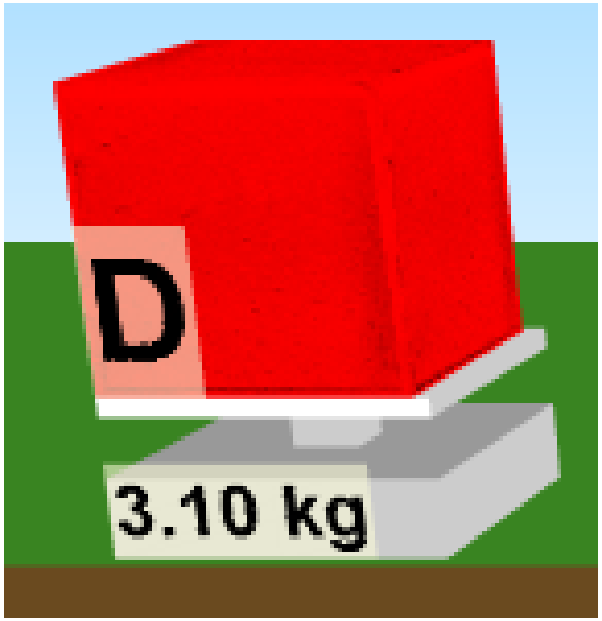

It is true that D floats, but it is irrelevant to question. The important thing is that A is more dense – it's mass is greater even though volume is the same.

5.

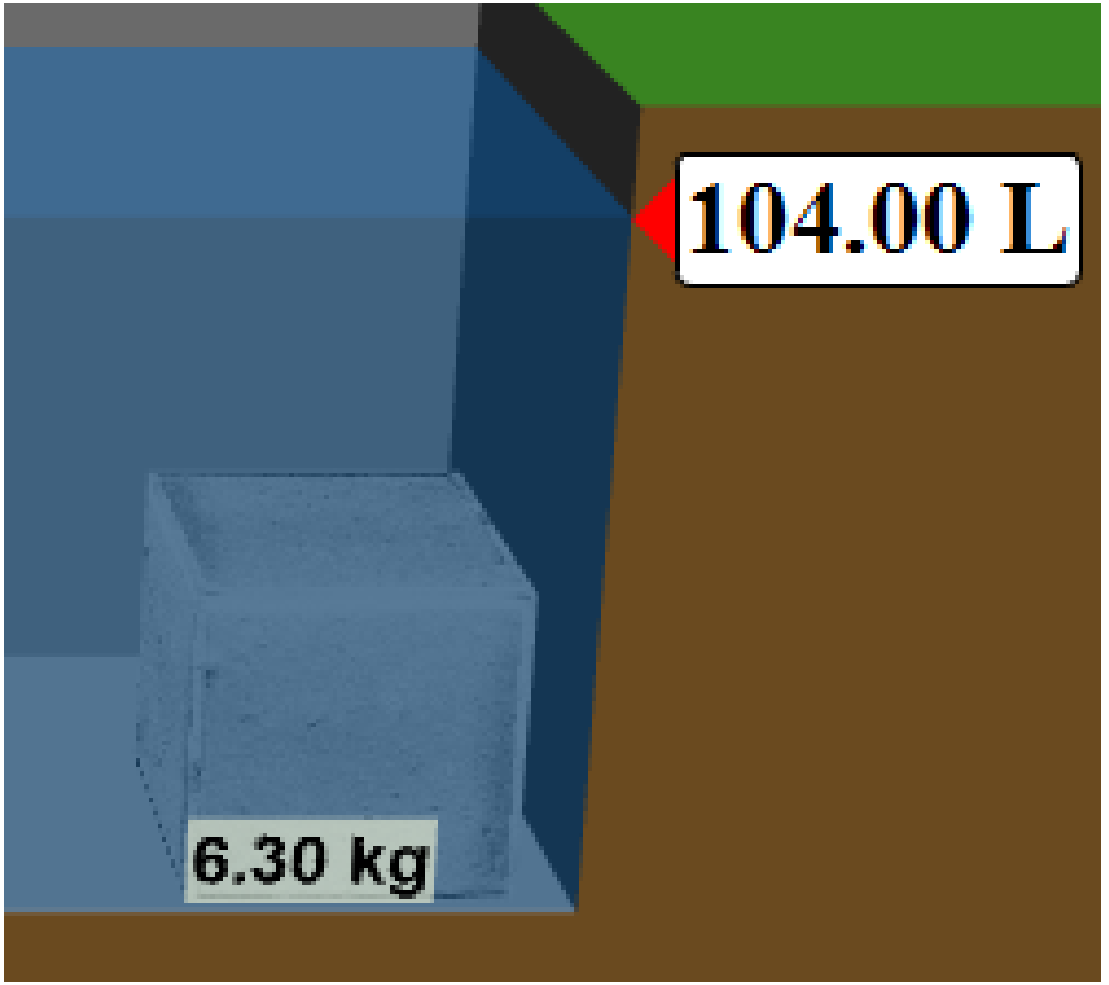

What is the density of the block?

A. 0.63 L/kg

B. 1.6 L/kg

C. 0.63 kg/L

D. 1.6 kg/L

6. **Joe was doing a lab. He massed an object and then pushed it into some water. He recorded- 3.5 kg and 5 L. What might the object be?**

	Material	Density (kg/L
A.	Wood	0.40
B.	Apple	0.64
C.	Gasoline	0.70
D.	Diamond	3.53
E.	Lead	11.3

7.

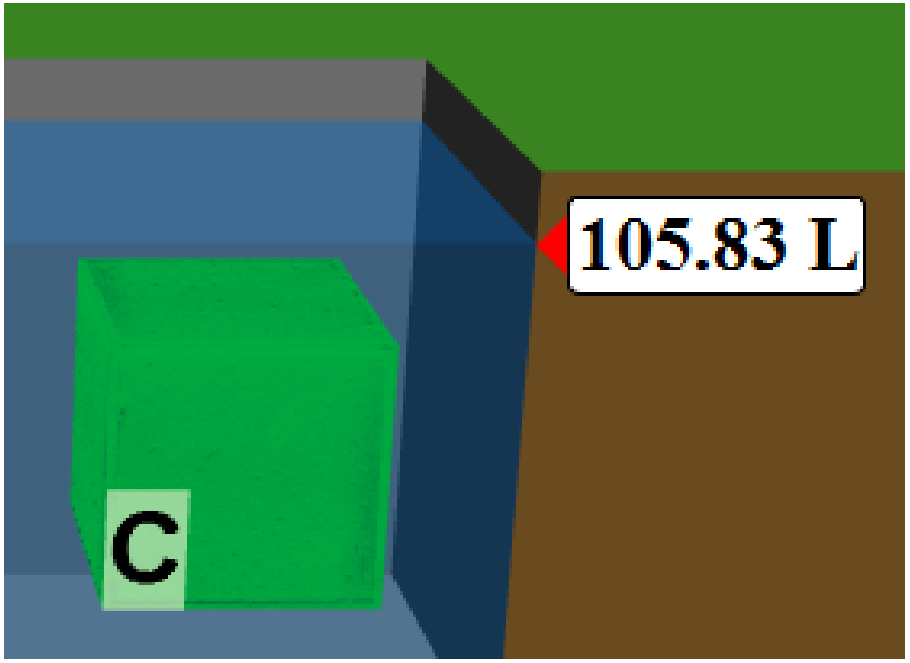

What is the mass of the block if it has a density of 0.86?

A. 5.0 kg

B. 91 kg

C. 0.15 kg

D. 6. kg